Muscle Identification Activity

Name: _____ Period:_____ Date: _____

Directions: Identify and label the following muscles

A. _____

C. _____

D. _____

G. _____

H. _____

I. _____

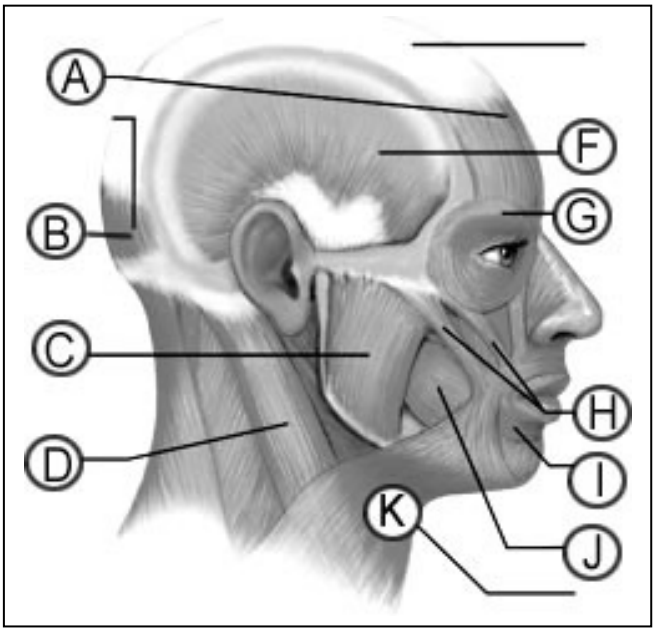

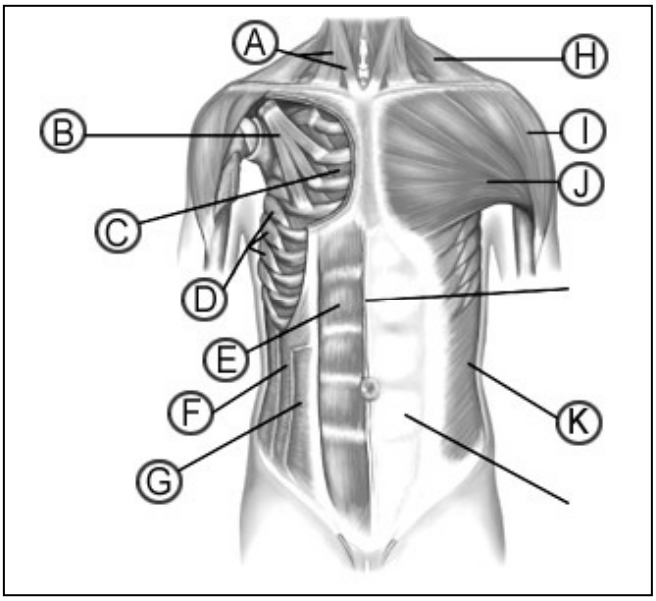

On the picture, circle where the *orbicularis oris* is located.

A. _____

C. _____

D. _____

E. _____

F. _____

G. _____

H. _____

I. _____

J. _____

K. _____

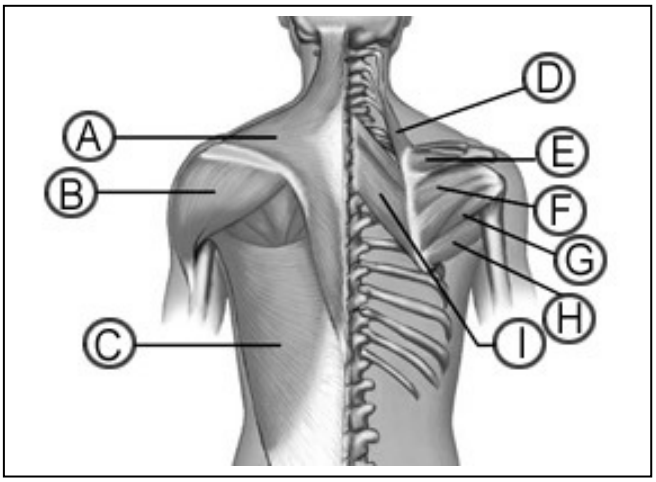

A. _____

B. _____

C. _____

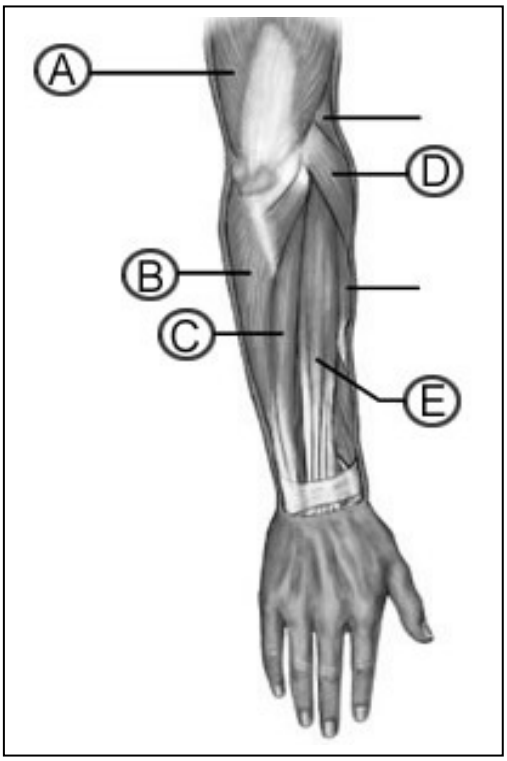

A. _____

C. _____

D. _____

B. _____

C. _____

D. _____

G. _____

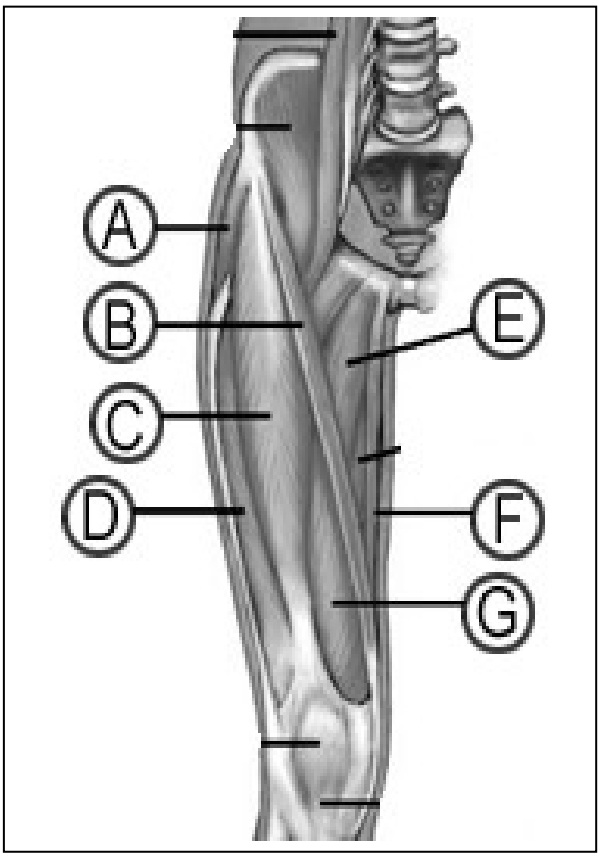

Describe where the vastus intermedius is located.

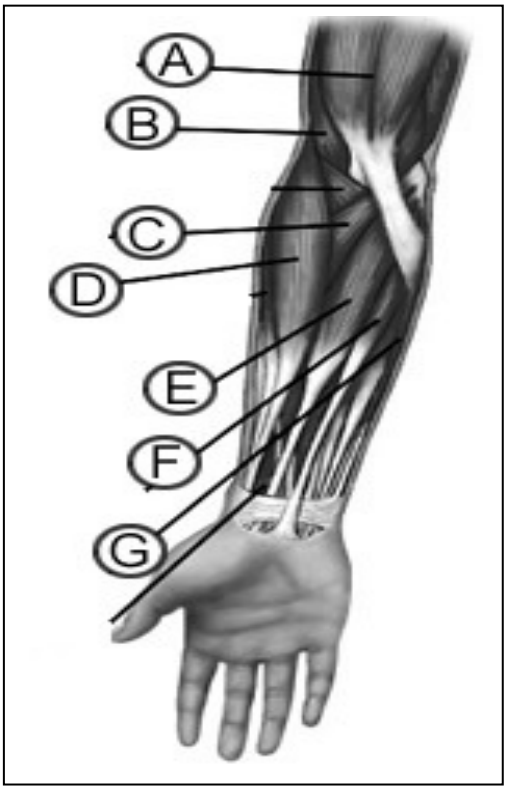

A. _____

E. _____

F. _____

G. _____

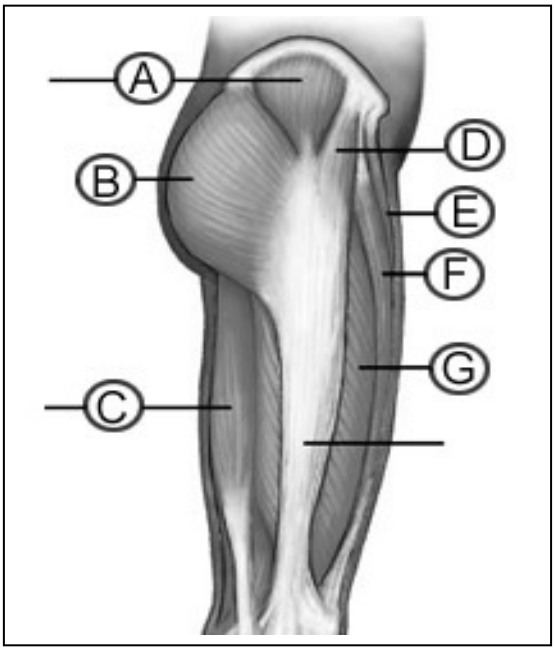

B. _____

C. _____

F. _____

G. _____

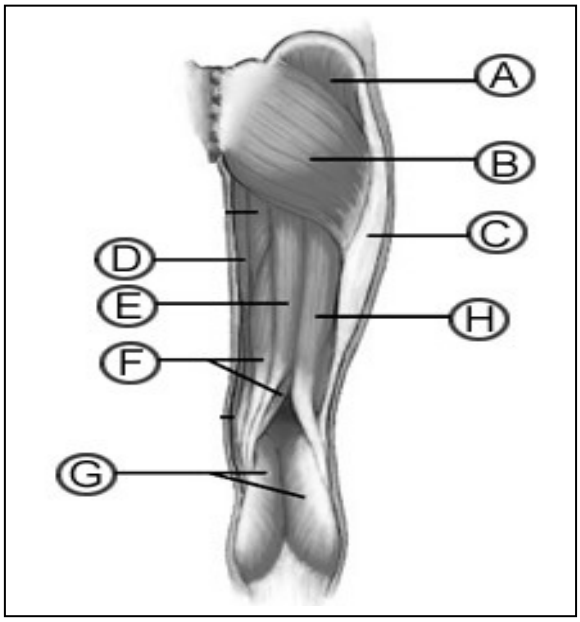

B. _____

E. _____

F. _____

G. _____

H. _____

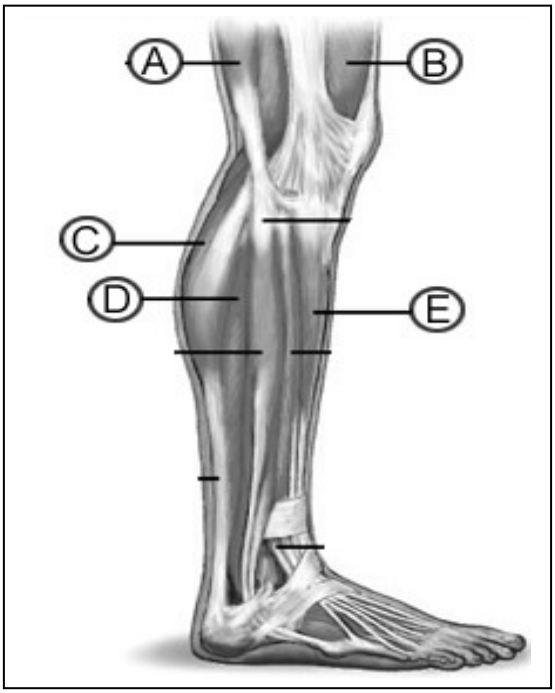

A. _____

B. _____

C. _____

D. _____

E. _____

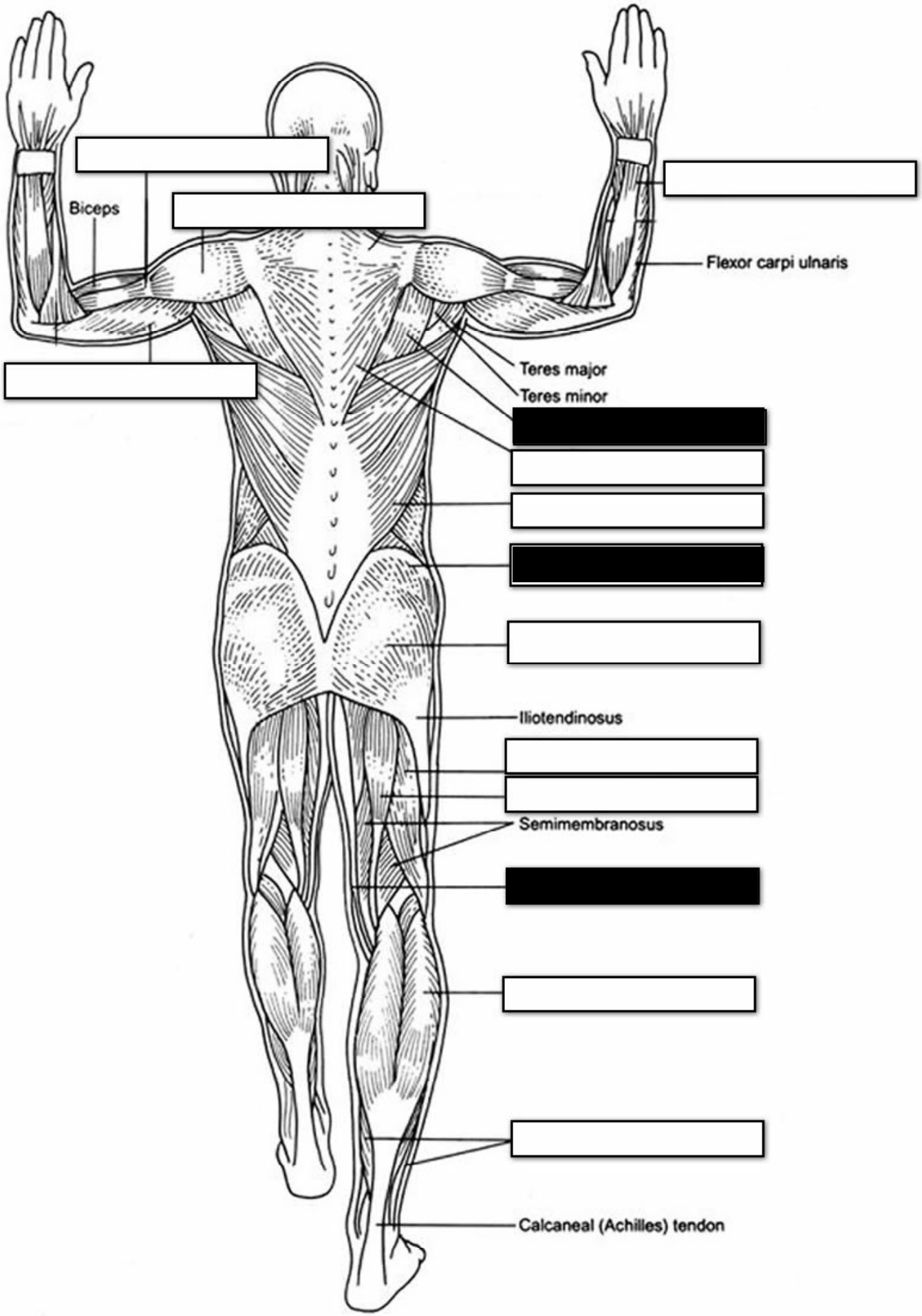
Biceps
Flexor carpi ulnaris
Teres major
Teres minor
Iliotendinosus
Semimembranosus
Calcaneal (Achilles) tendon

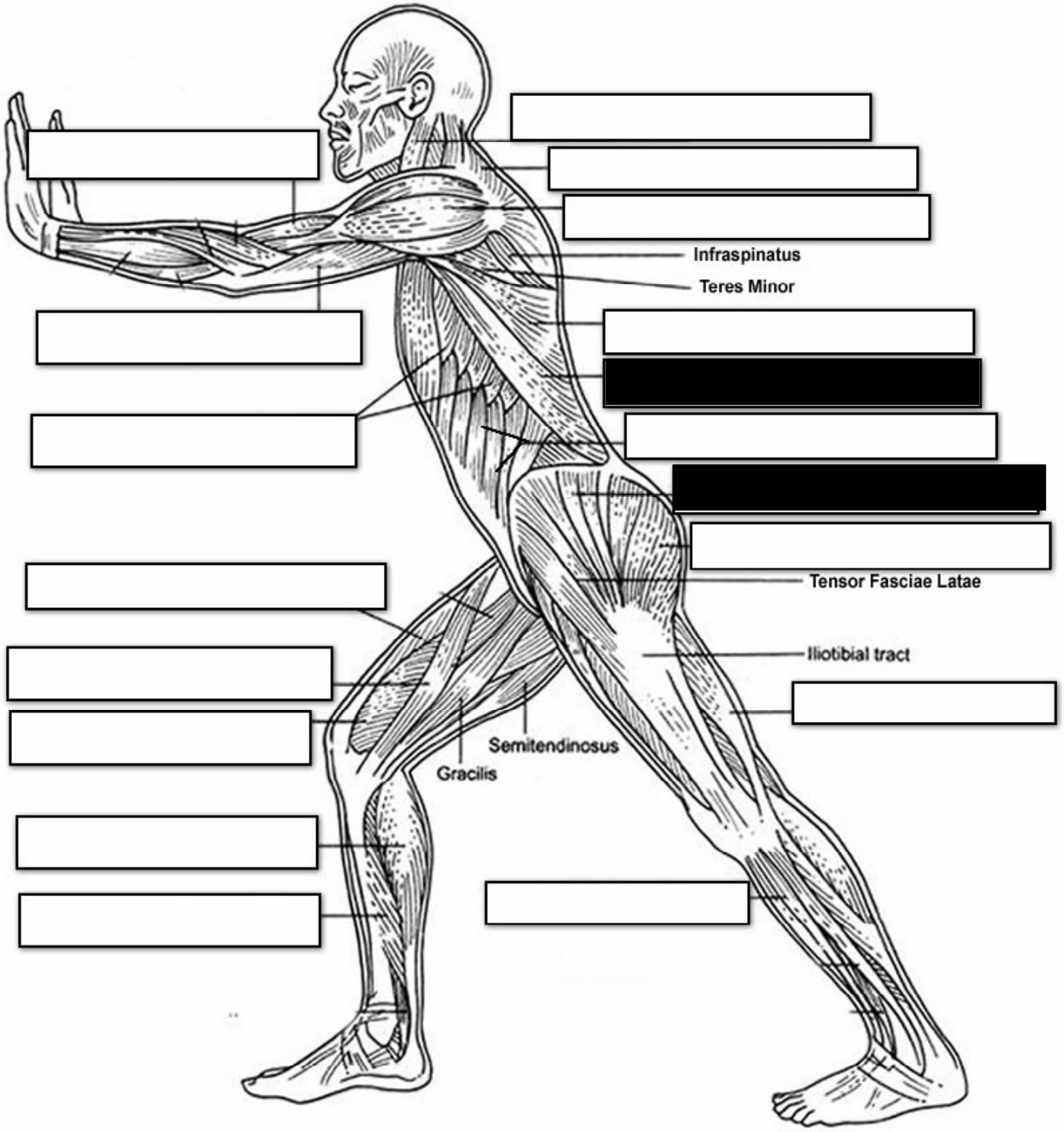
Infraspinatus
Teres Minor
Tensor Fasciae Latae
Iliotibial tract
Semitendinosus
Gracilis

Muscle Identification Activity

Name: _____ Period:_____ Date: _____

Directions: Identify and label the following muscles

A. _____

C. _____

D. _____

G. _____

H. _____

I. _____

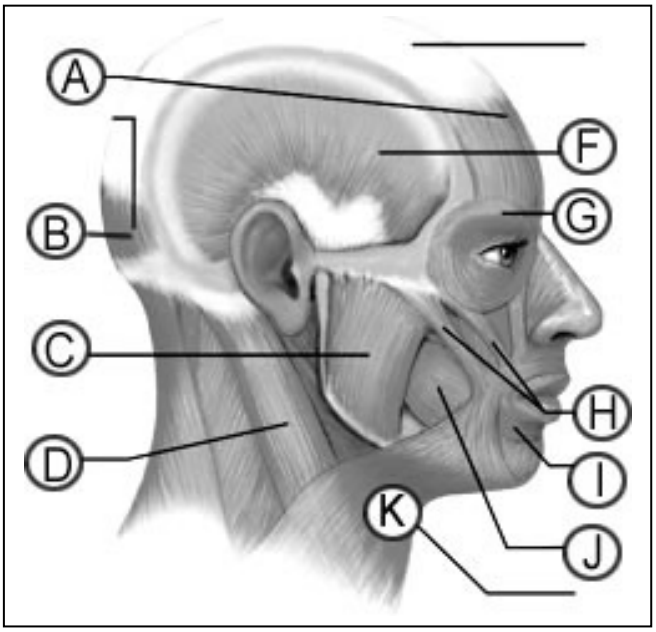

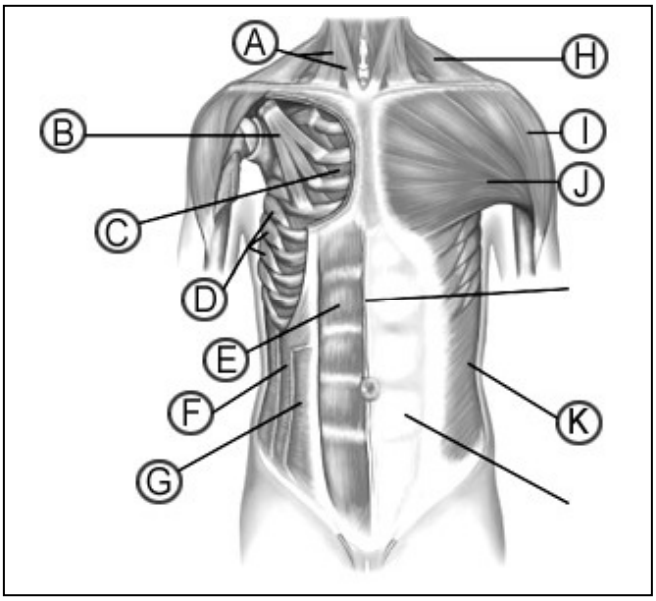

On the picture, circle where the *orbicularis oris* is located.

A. _____

C. _____

D. _____

E. _____

F. _____

G. _____

H. _____

I. _____

J. _____

K. _____

A. _____

B. _____

C. _____

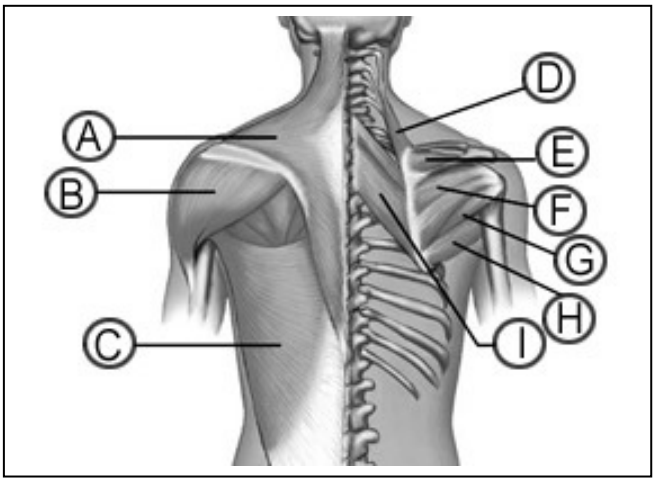

A. _____

C. _____

D. _____

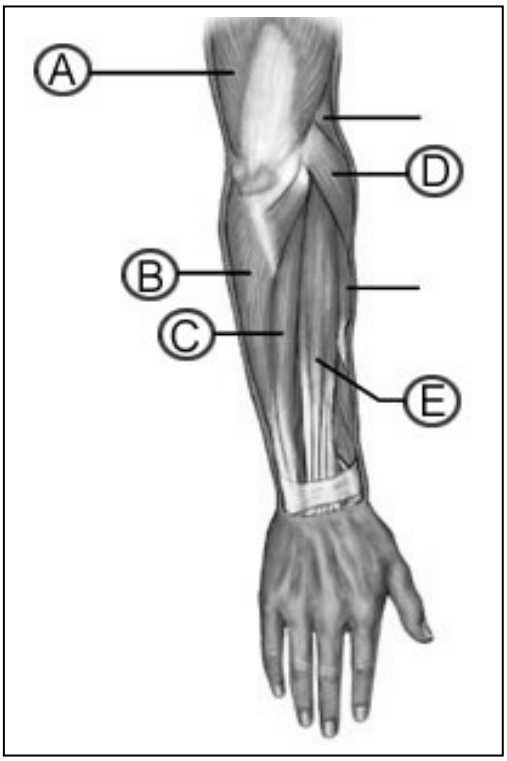

B. _____

C. _____

D. _____

G. _____

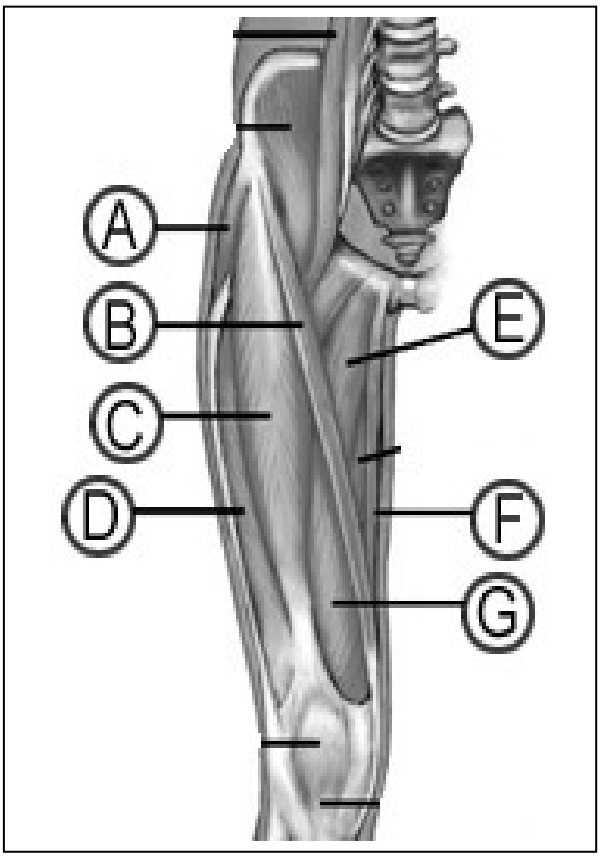

Describe where the vastus intermedius is located.

A. _____

E. _____

F. _____

G. _____

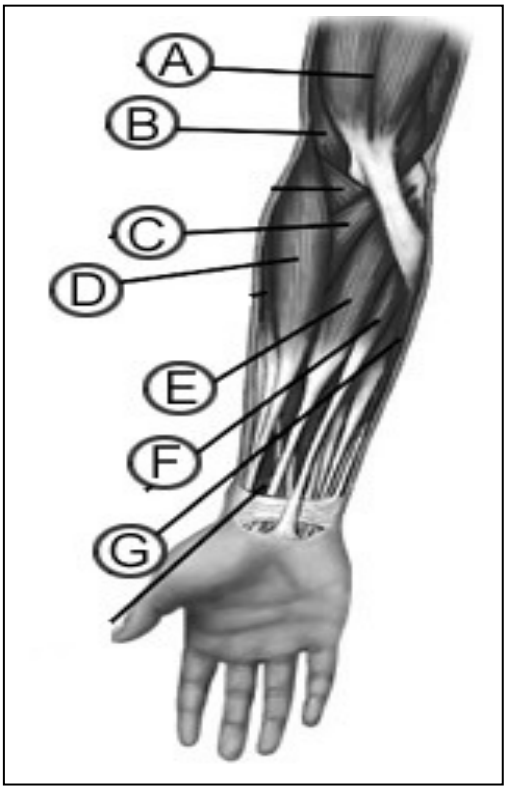

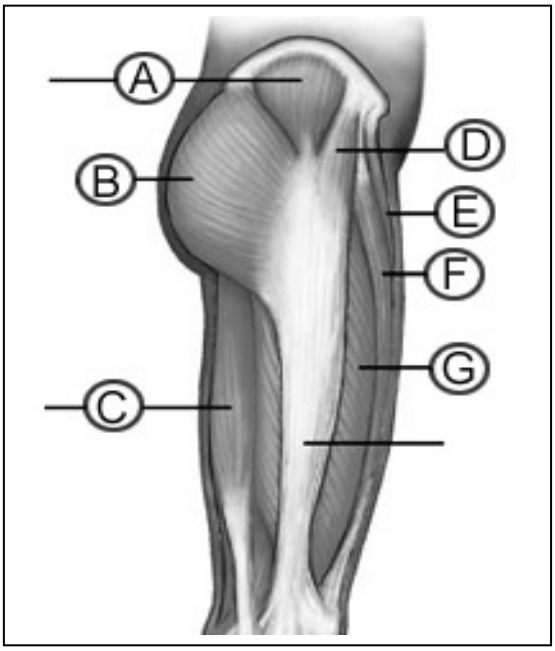

B. _____

C. _____

F. _____

G. _____

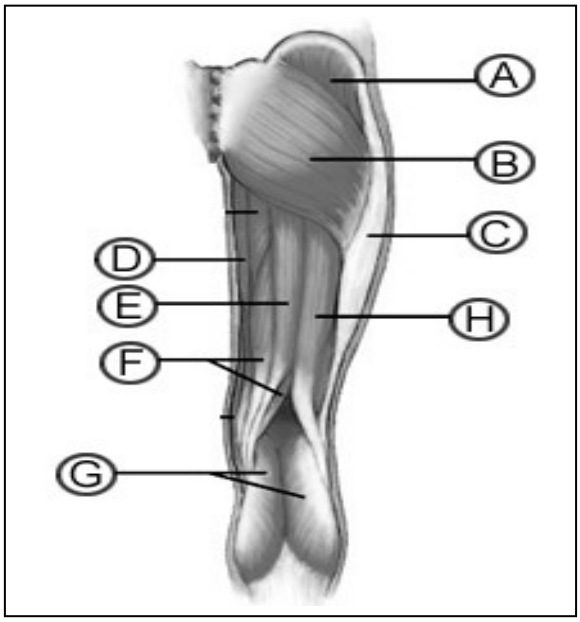

B. _____

E. _____

F. _____

G. _____

H. _____

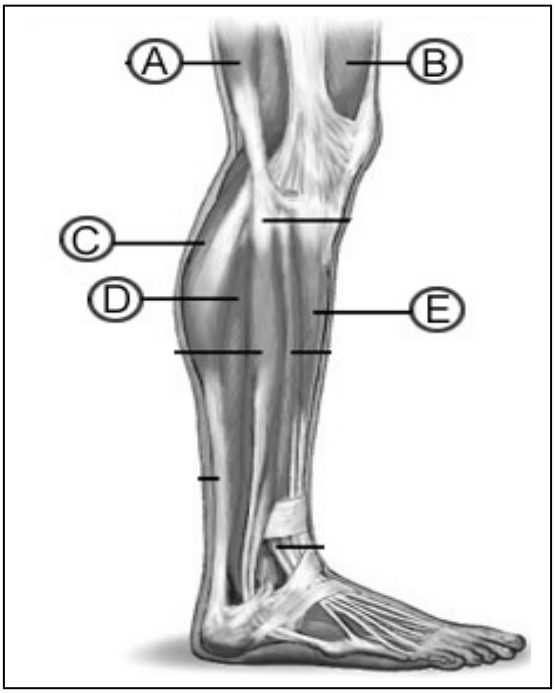

A. _____

B. _____

C. _____

D. _____

E. _____

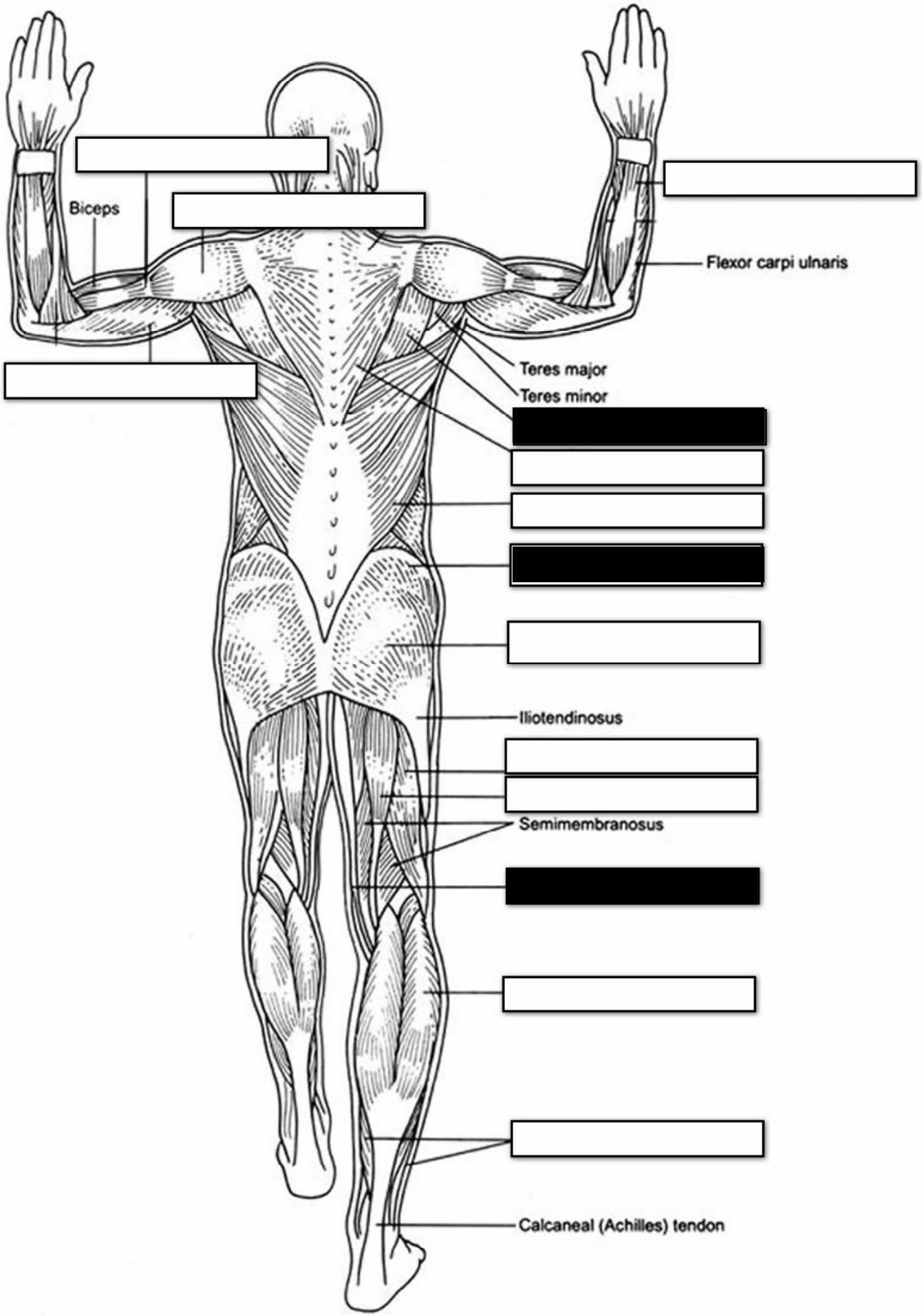
Biceps
Flexor carpi ulnaris
Teres major
Teres minor
Iliotendinosus
Semimembranosus
Calcaneal (Achilles) tendon

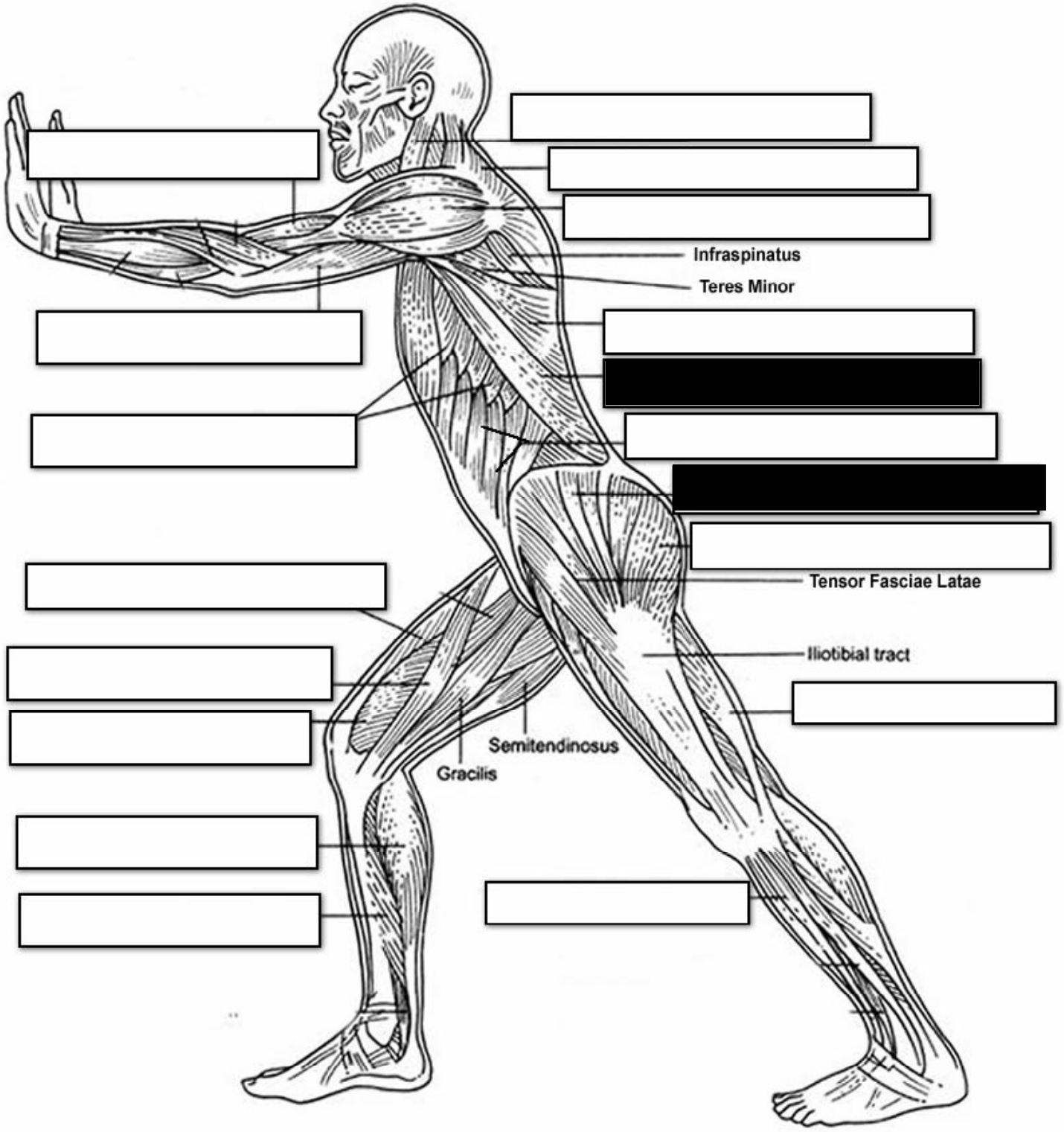
Infraspinatus
Teres Minor
Tensor Fasciae Latae
Iliotibial tract
Semitendinosus
Gracilis

Muscle Identification Activity

Name: _____ Period:_____ Date: _____

Directions: Identify and label the following muscles

A. _____

C. _____

D. _____

G. _____

H. _____

I. _____

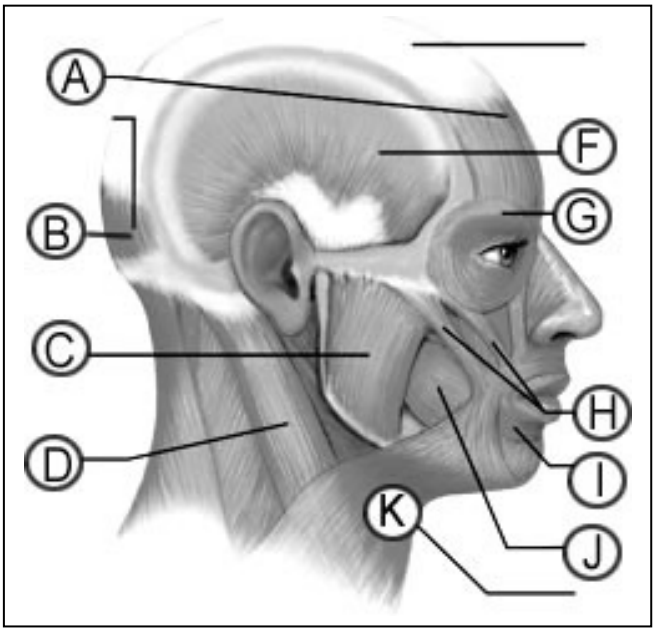

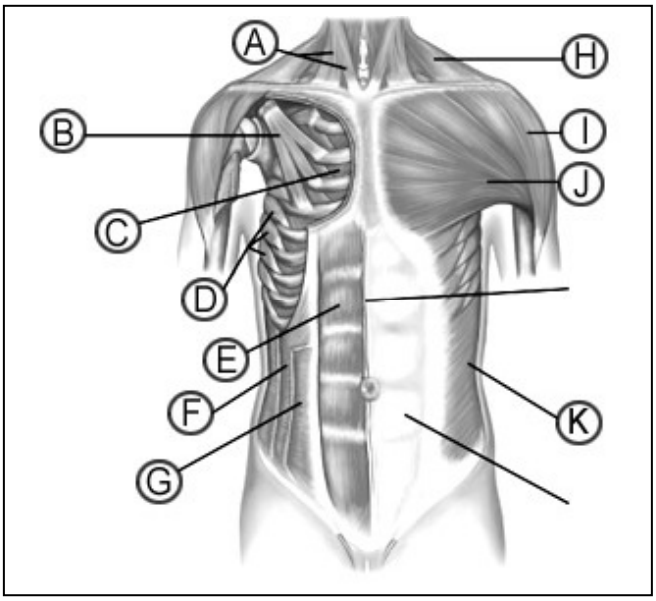

On the picture, circle where the *orbicularis oris* is located.

A. _____

C. _____

D. _____

E. _____

F. _____

G. _____

H. _____

I. _____

J. _____

K. _____

A. _____

B. _____

C. _____

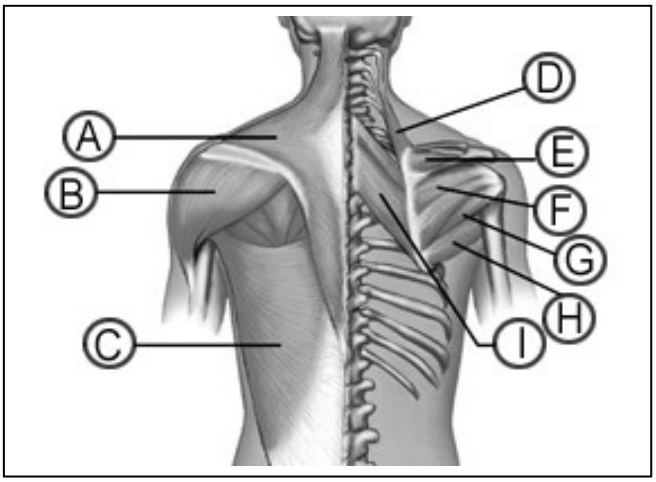

A. _____

C. _____

D. _____

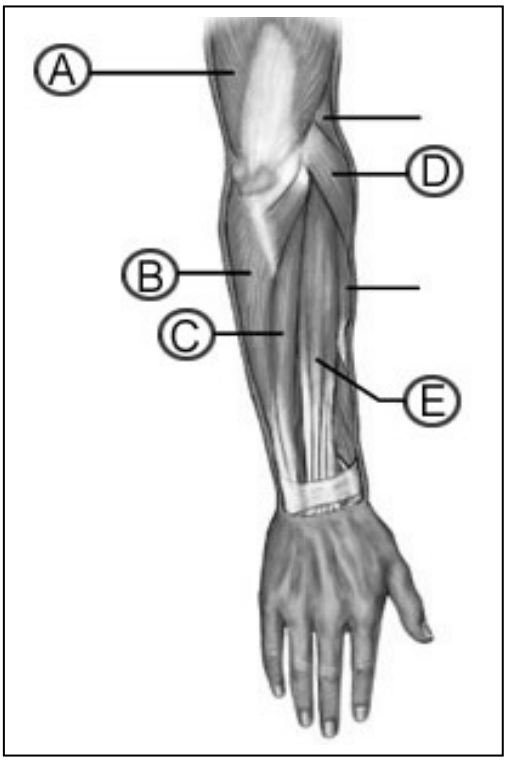

B. _____

C. _____

D. _____

G. _____

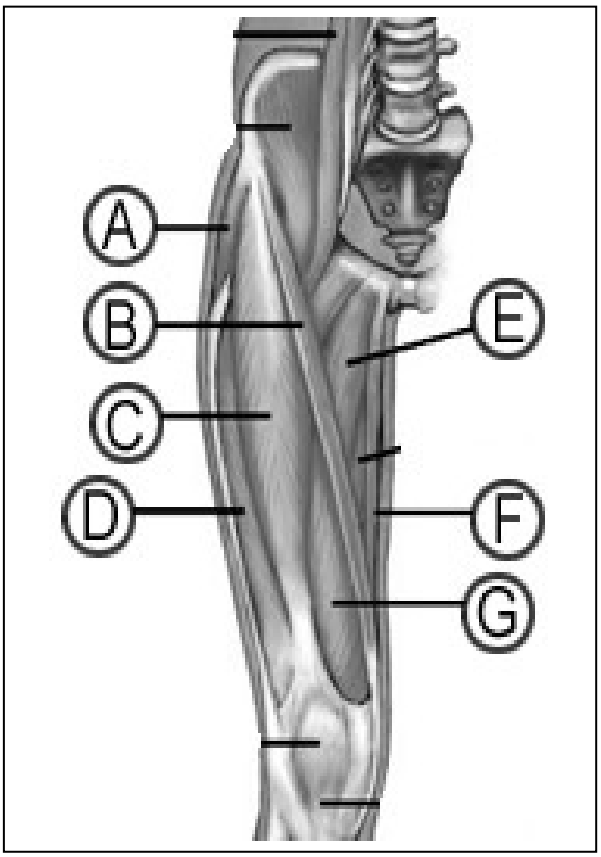

Describe where the vastus intermedius is located.

A. _____

E. _____

F. _____

G. _____

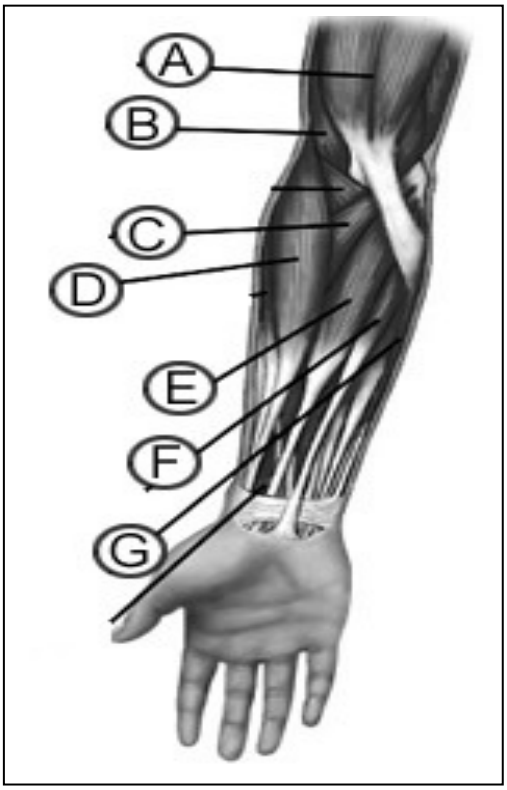

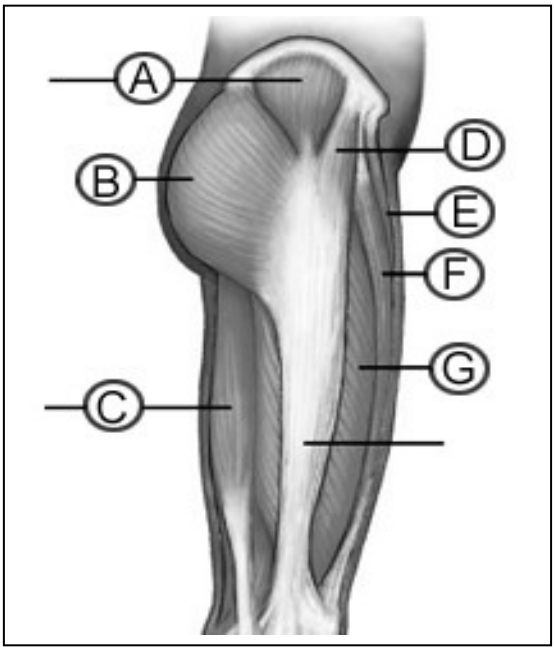

B. _____

C. _____

F. _____

G. _____

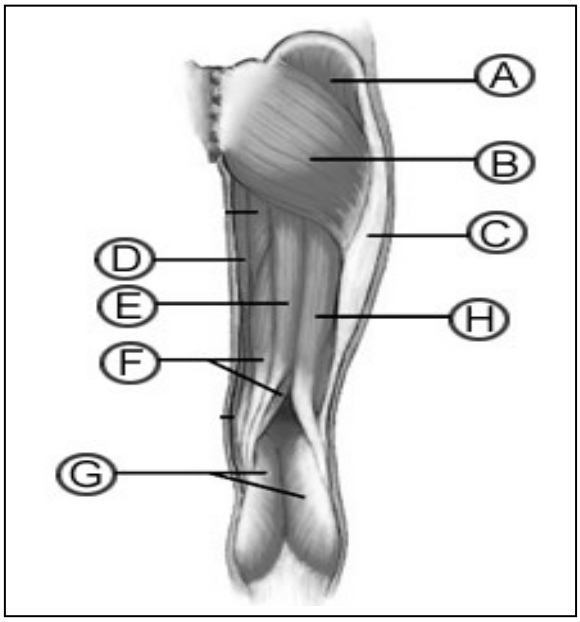

B. _____

E. _____

F. _____

G. _____

H. _____

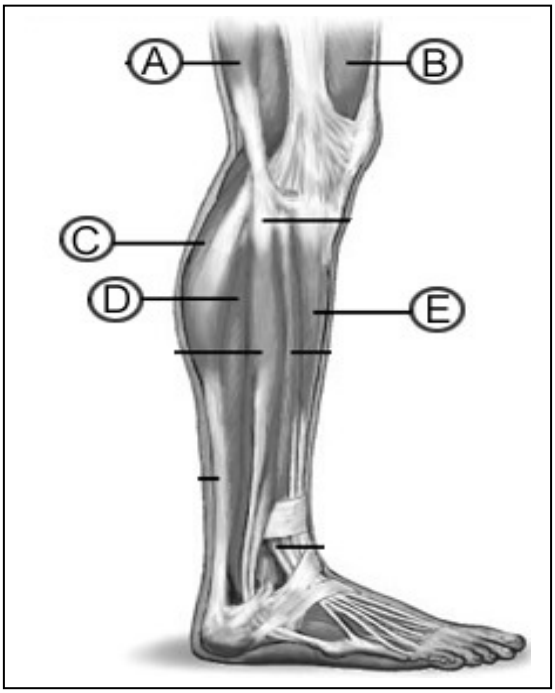

A. _____

B. _____

C. _____

D. _____

E. _____

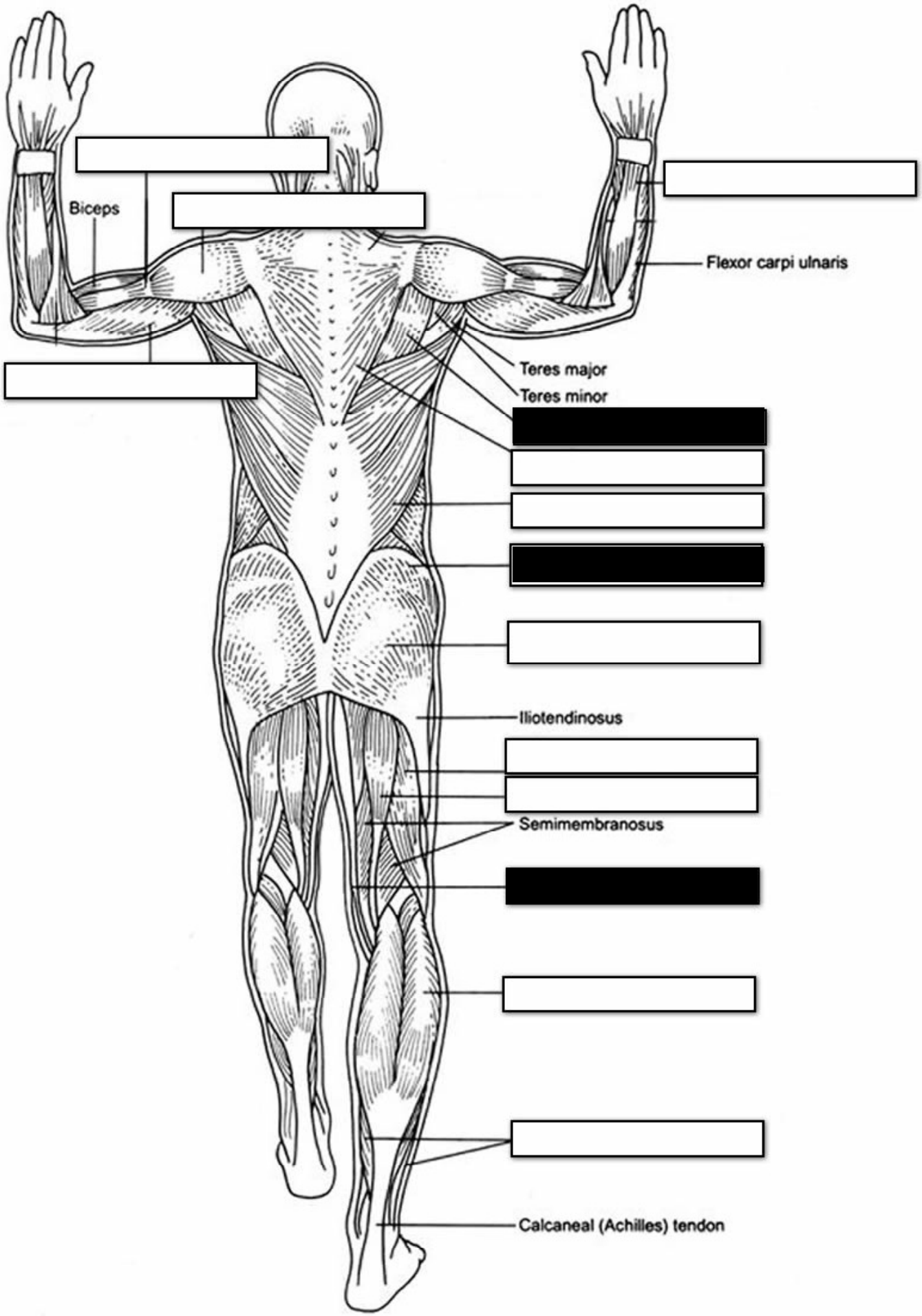
Biceps
Flexor carpi ulnaris
Teres major
Teres minor
Iliotendinosus
Semimembranosus
Calcaneal (Achilles) tendon

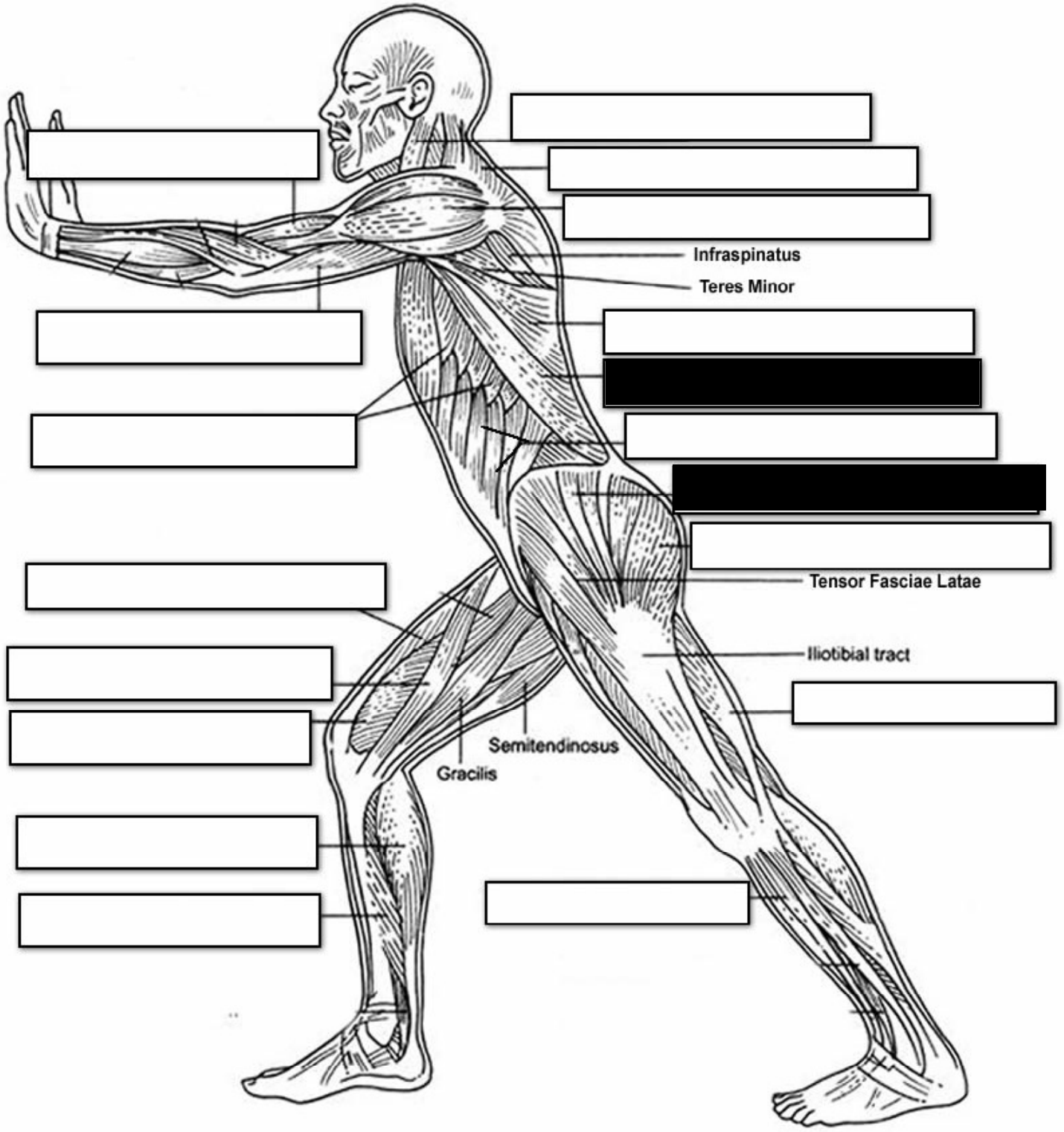
Infraspinatus
Teres Minor
Tensor Fasciae Latae
Iliotibial tract
Semitendinosus
Gracilis

Muscle Identification Activity

Name: _____ Period:_____ Date: _____

Directions: Identify and label the following muscles

A. _____

C. _____

D. _____

G. _____

H. _____

I. _____

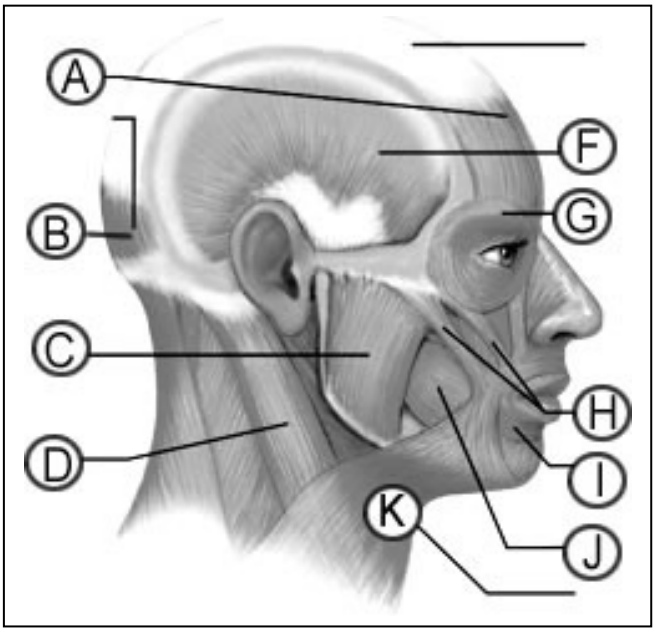

On the picture, circle where the *orbicularis oris* is located.

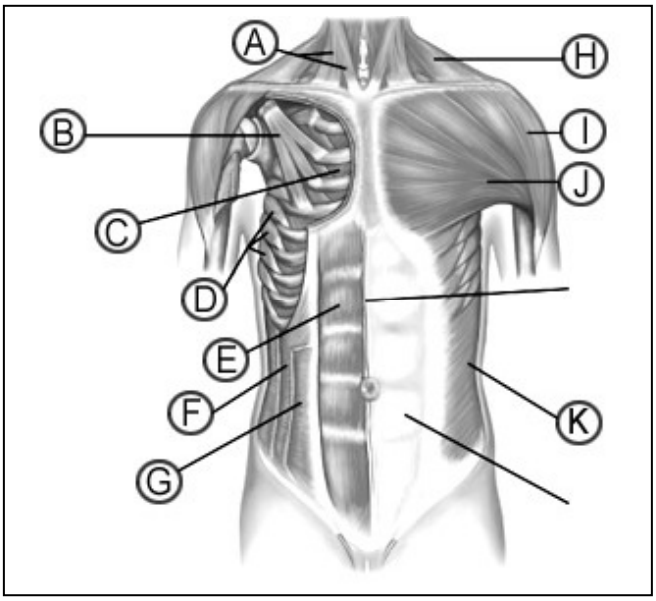

A. _____

C. _____

D. _____

E. _____

F. _____

G. _____

H. _____

I. _____

J. _____

K. _____

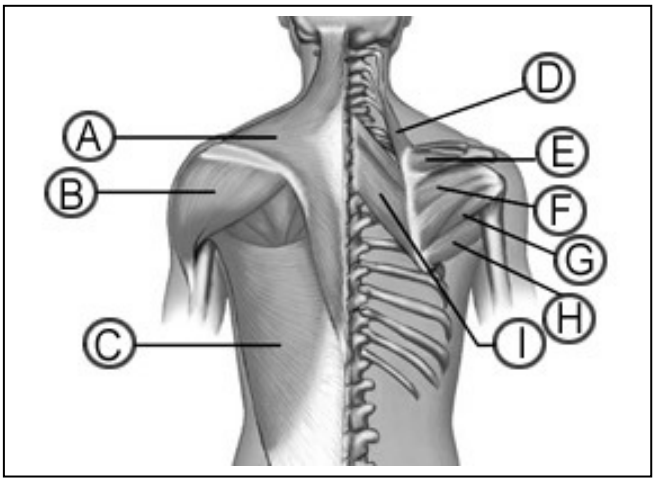

A. _____

B. _____

C. _____

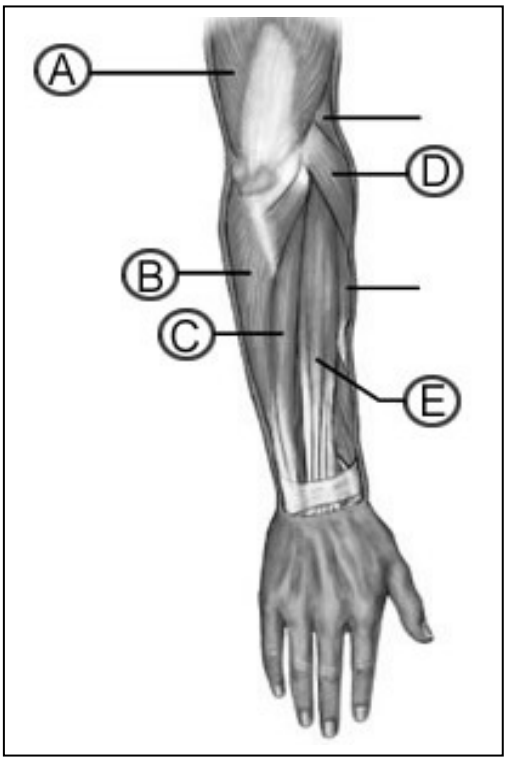

A. _____

C. _____

D. _____

B. _____

C. _____

D. _____

G. _____

Describe where the vastus intermedius is located.

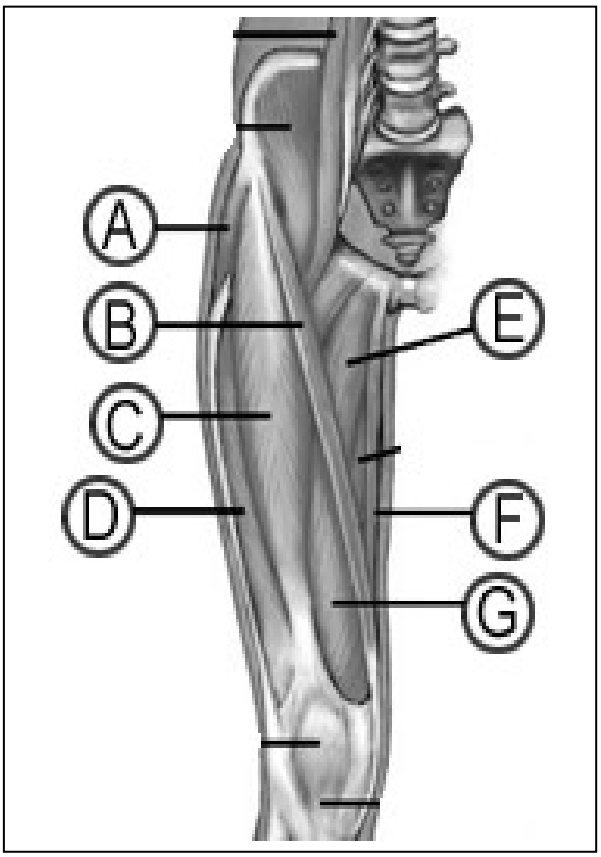

A. _____

E. _____

F. _____

G. _____

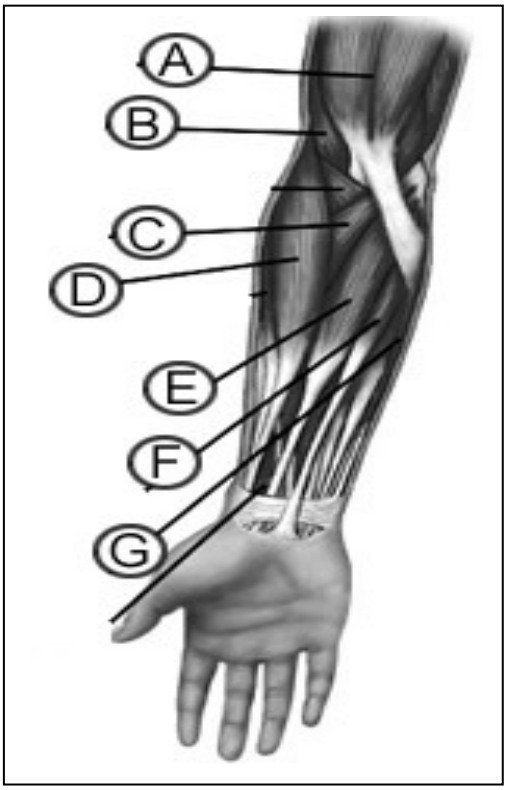

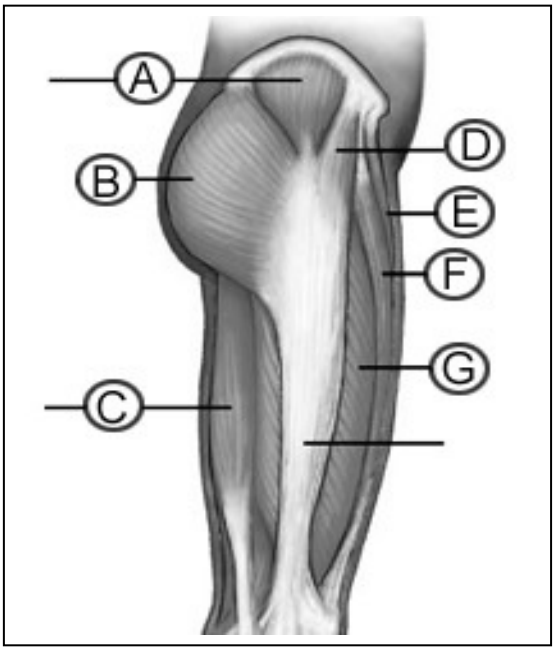

B. _____

C. _____

F. _____

G. _____

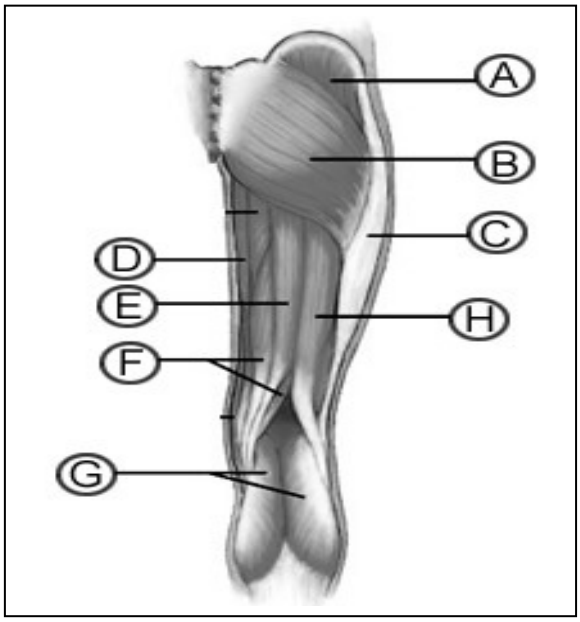

B. _____

E. _____

F. _____

G. _____

H. _____

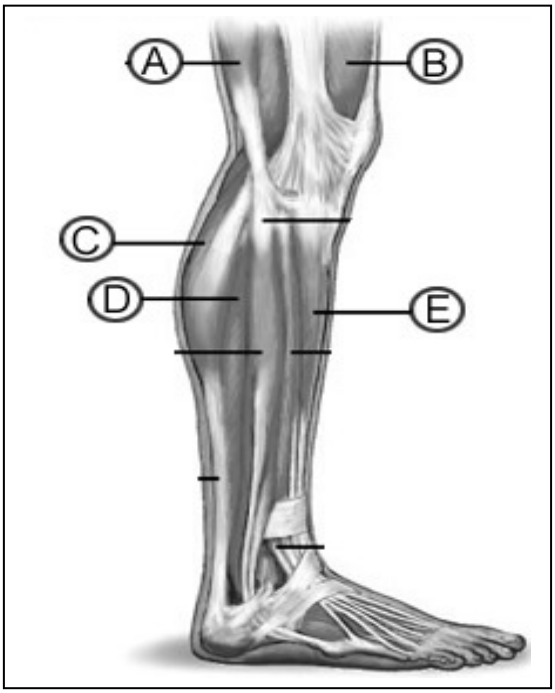

A. _____

B. _____

C. _____

D. _____

E. _____

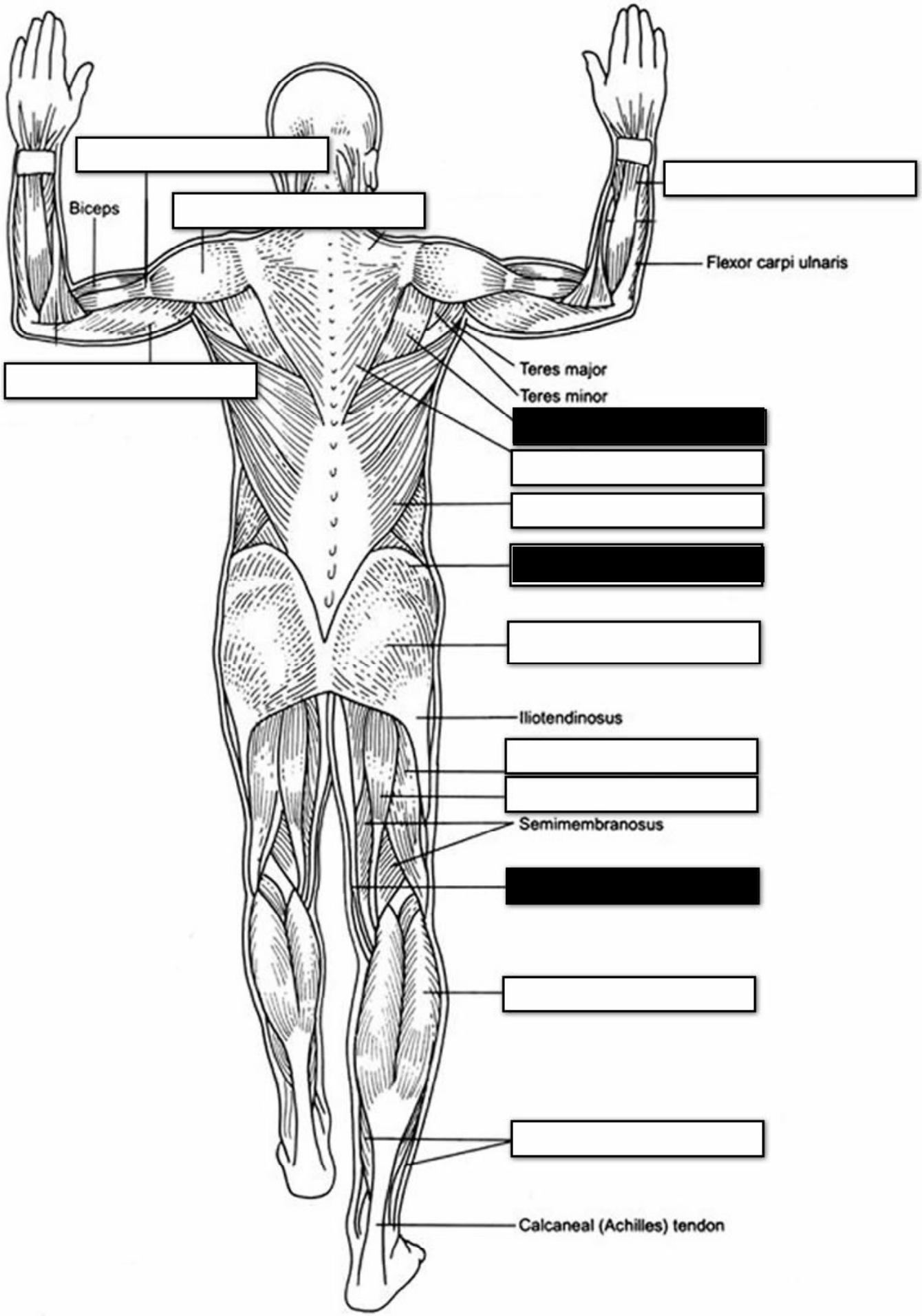
Biceps
Flexor carpi ulnaris
Teres major
Teres minor
Iliotendinosus
Semimembranosus
Calcaneal (Achilles) tendon

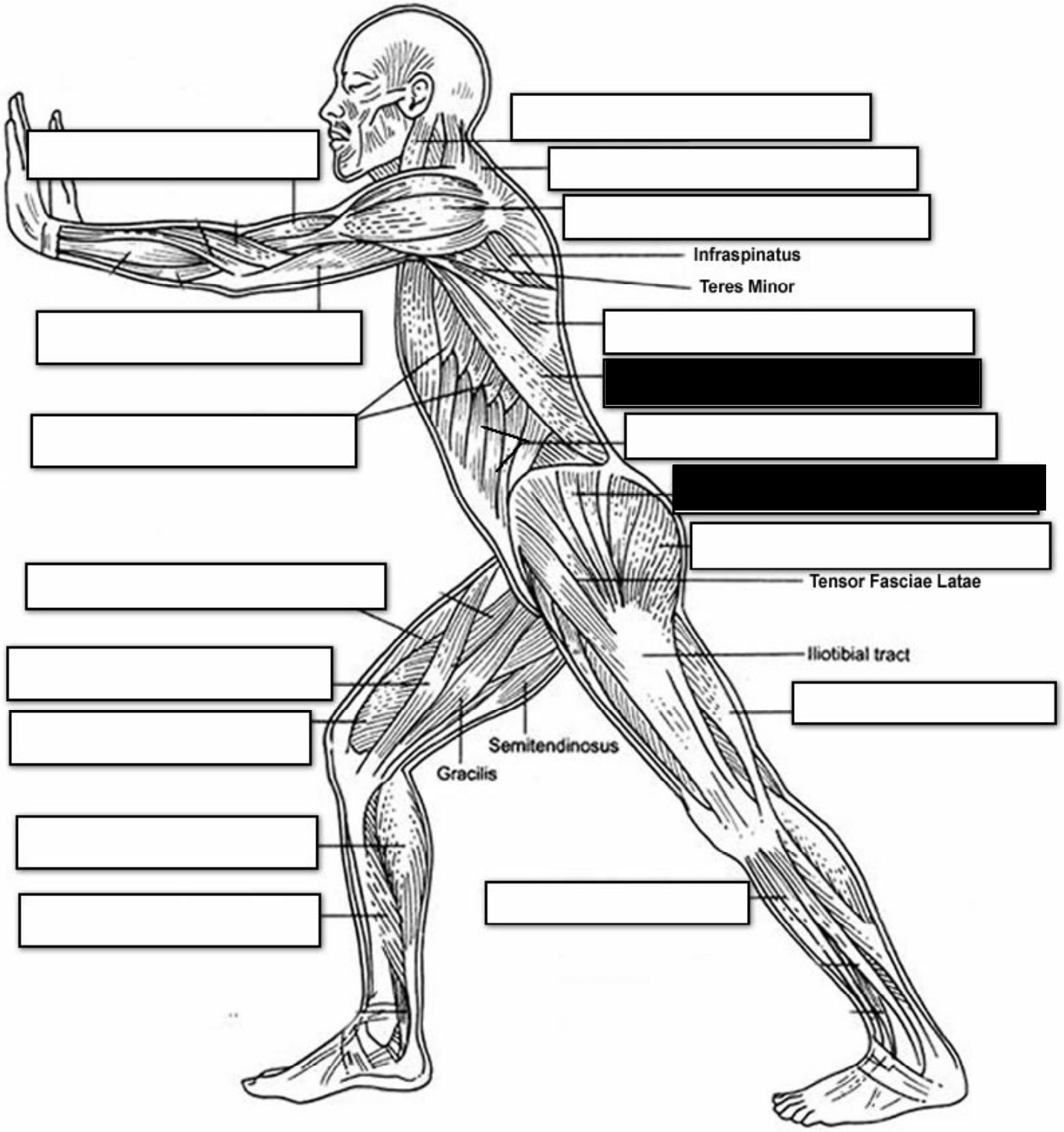
Infraspinatus
Teres Minor
Tensor Fasciae Latae
Iliotibial tract
Semitendinosus
Gracilis

Muscle Identification Activity

Name: _____ Period:_____ Date: _____

Directions: Identify and label the following muscles

A. _____

C. _____

D. _____

G. _____

H. _____

I. _____

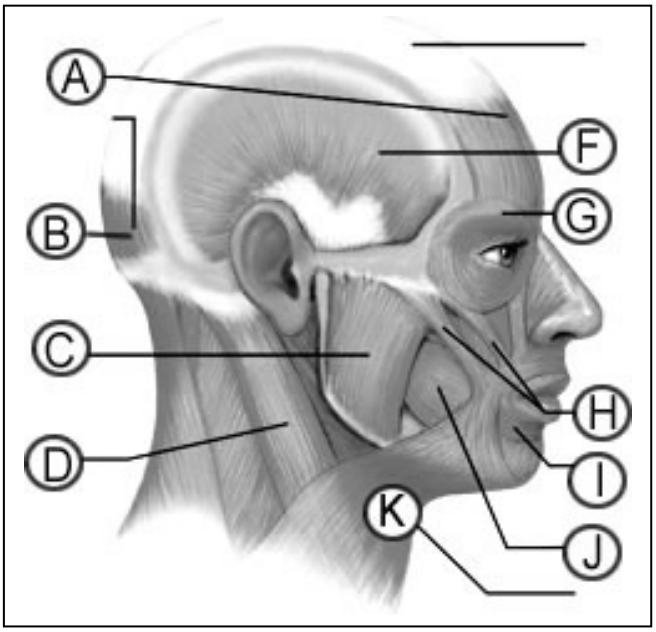

On the picture, circle where the *orbicularis oris* is located.

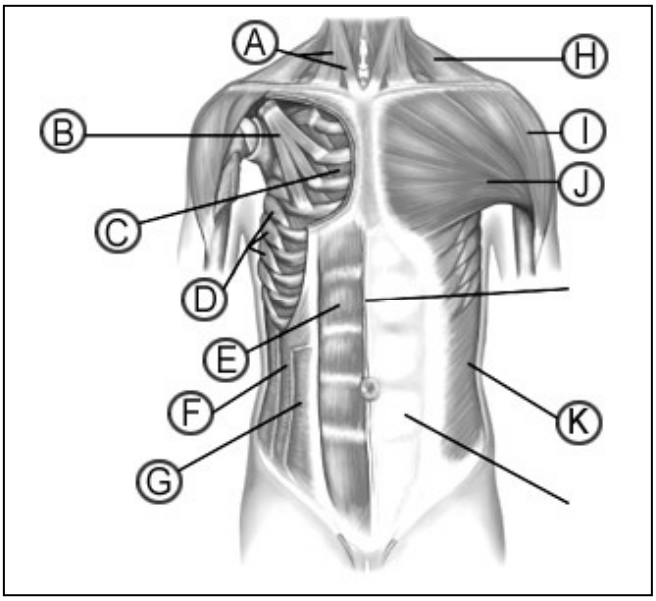

A. _____

C. _____

D. _____

E. _____

F. _____

G. _____

H. _____

I. _____

J. _____

K. _____

A. _____

B. _____

C. _____

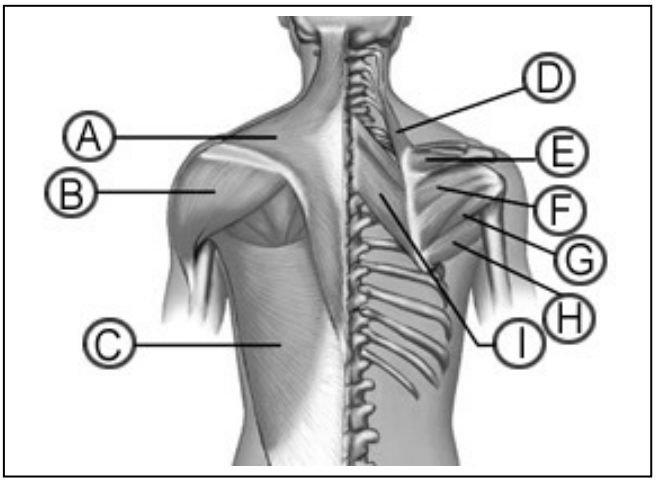

A. _____

C. _____

D. _____

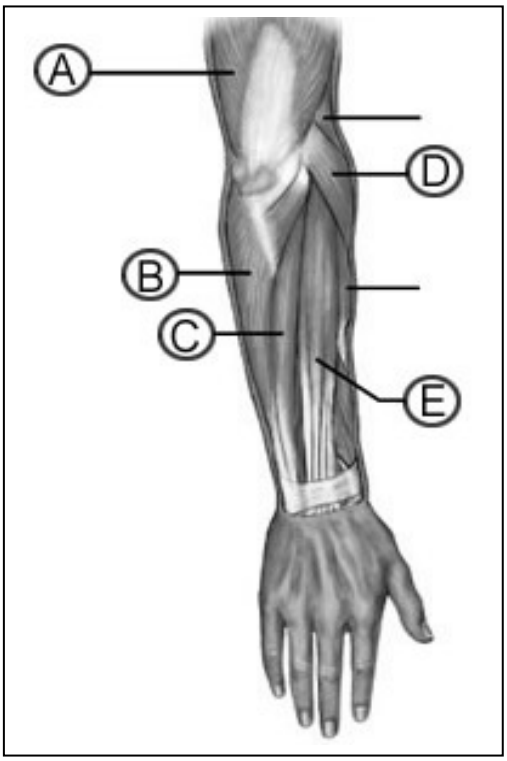

B. _____

C. _____

D. _____

G. _____

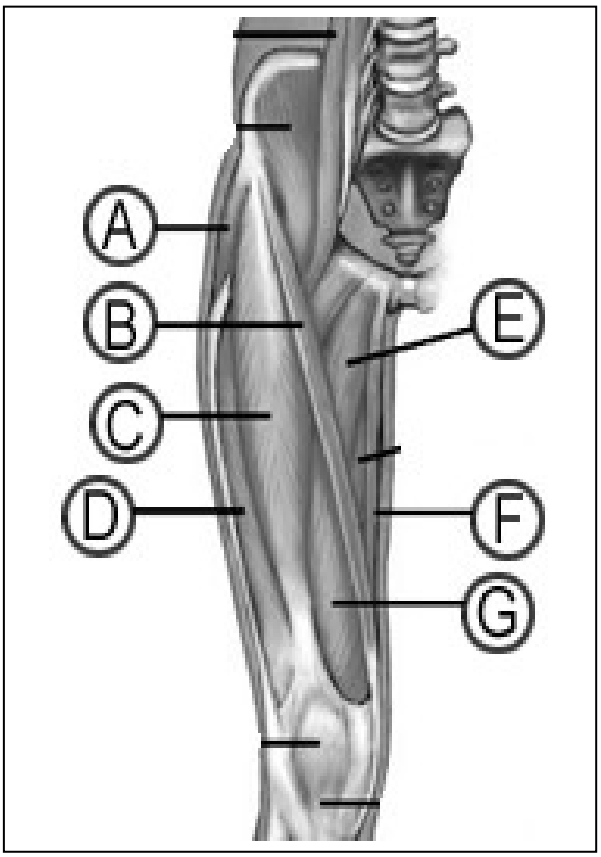

Describe where the vastus intermedius is located.

A. _____

E. _____

F. _____

G. _____

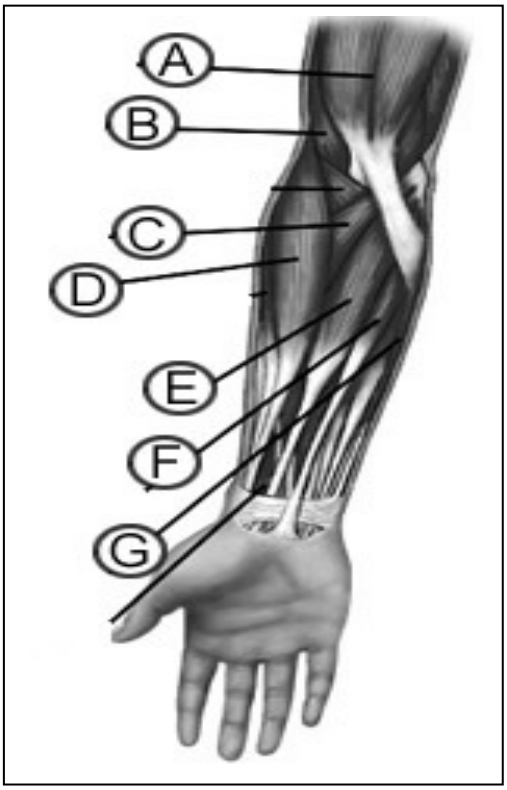

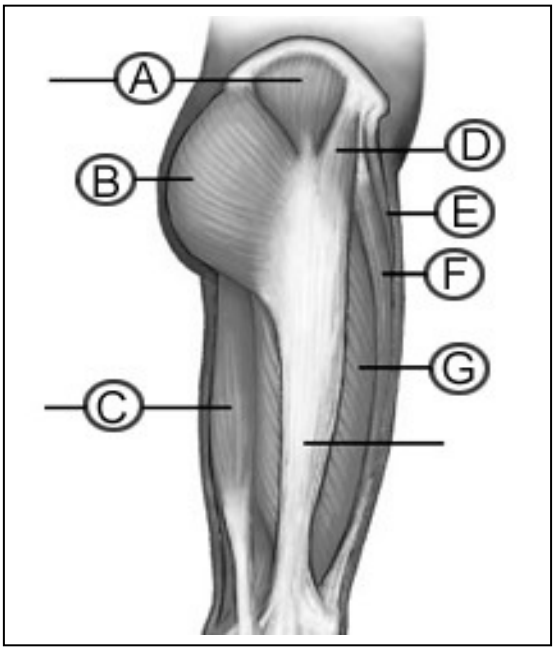

B. _____

C. _____

F. _____

G. _____

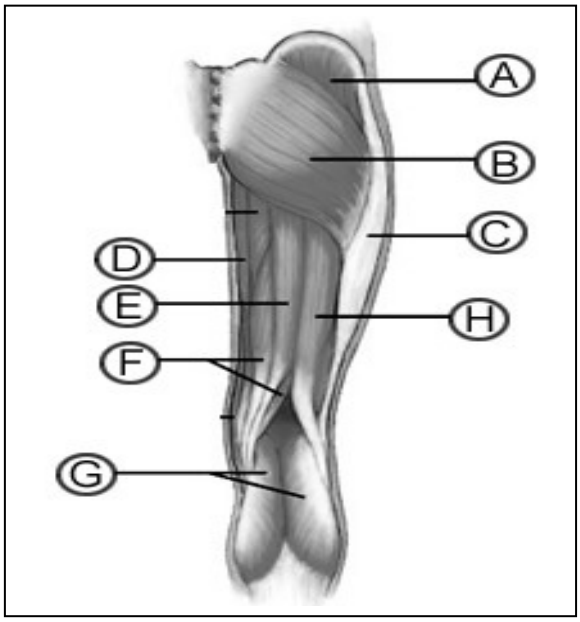

B. _____

E. _____

F. _____

G. _____

H. _____

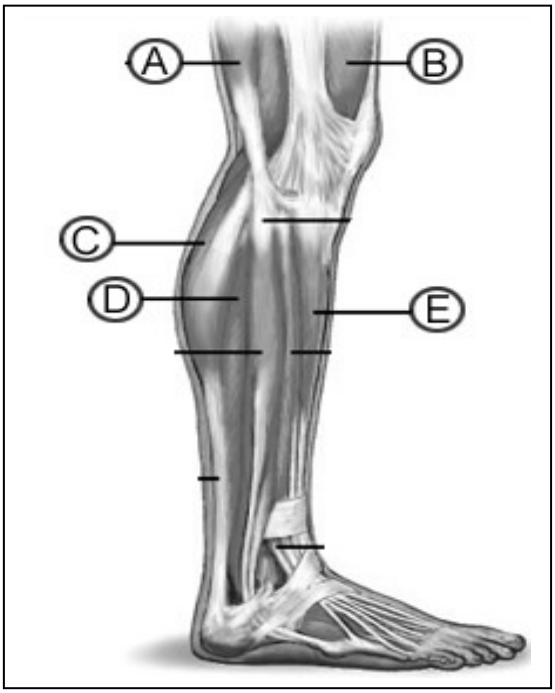

A. _____

B. _____

C. _____

D. _____

E. _____

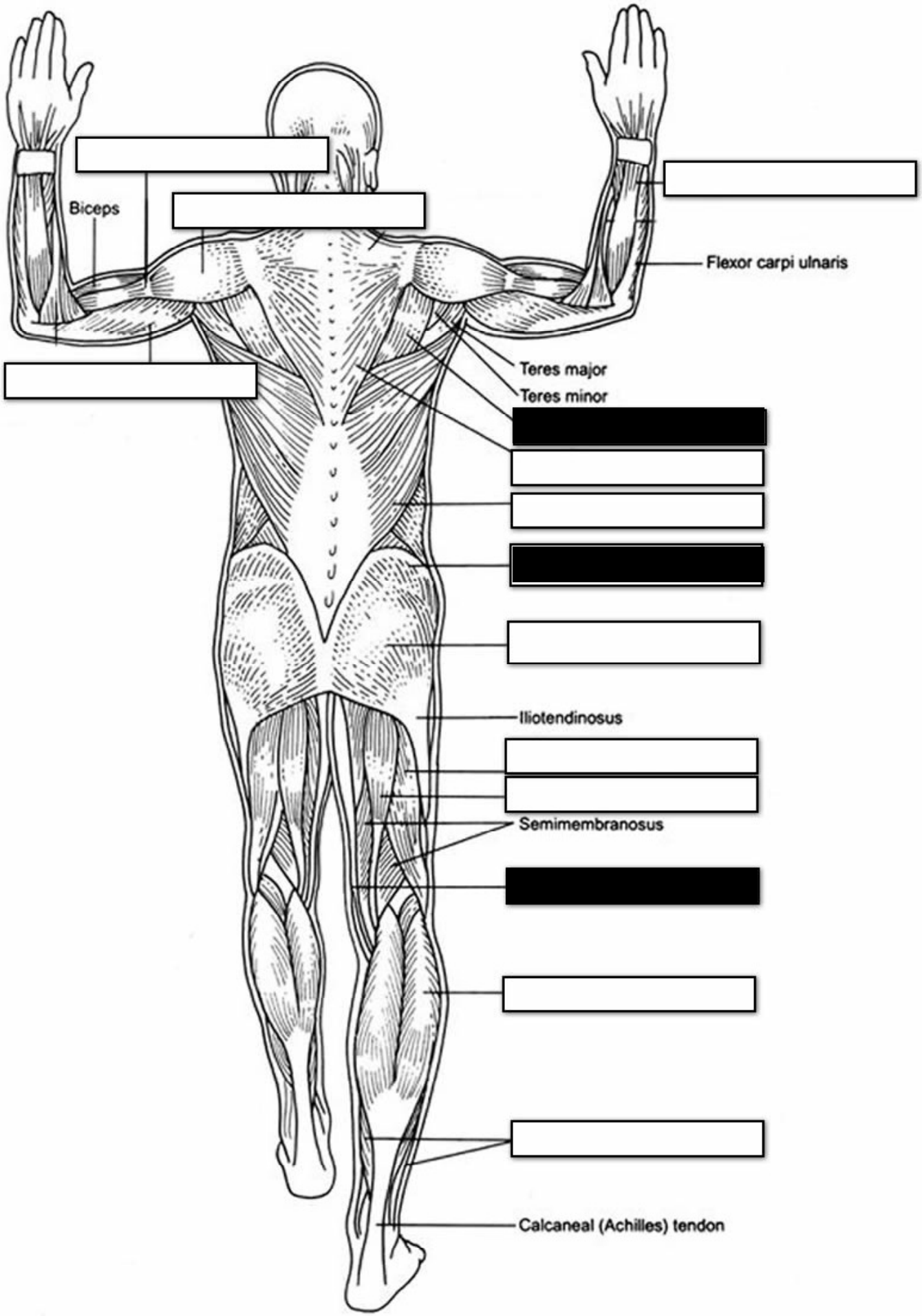
Biceps
Flexor carpi ulnaris
Teres major
Teres minor
Iliotendinosus
Semimembranosus
Calcaneal (Achilles) tendon

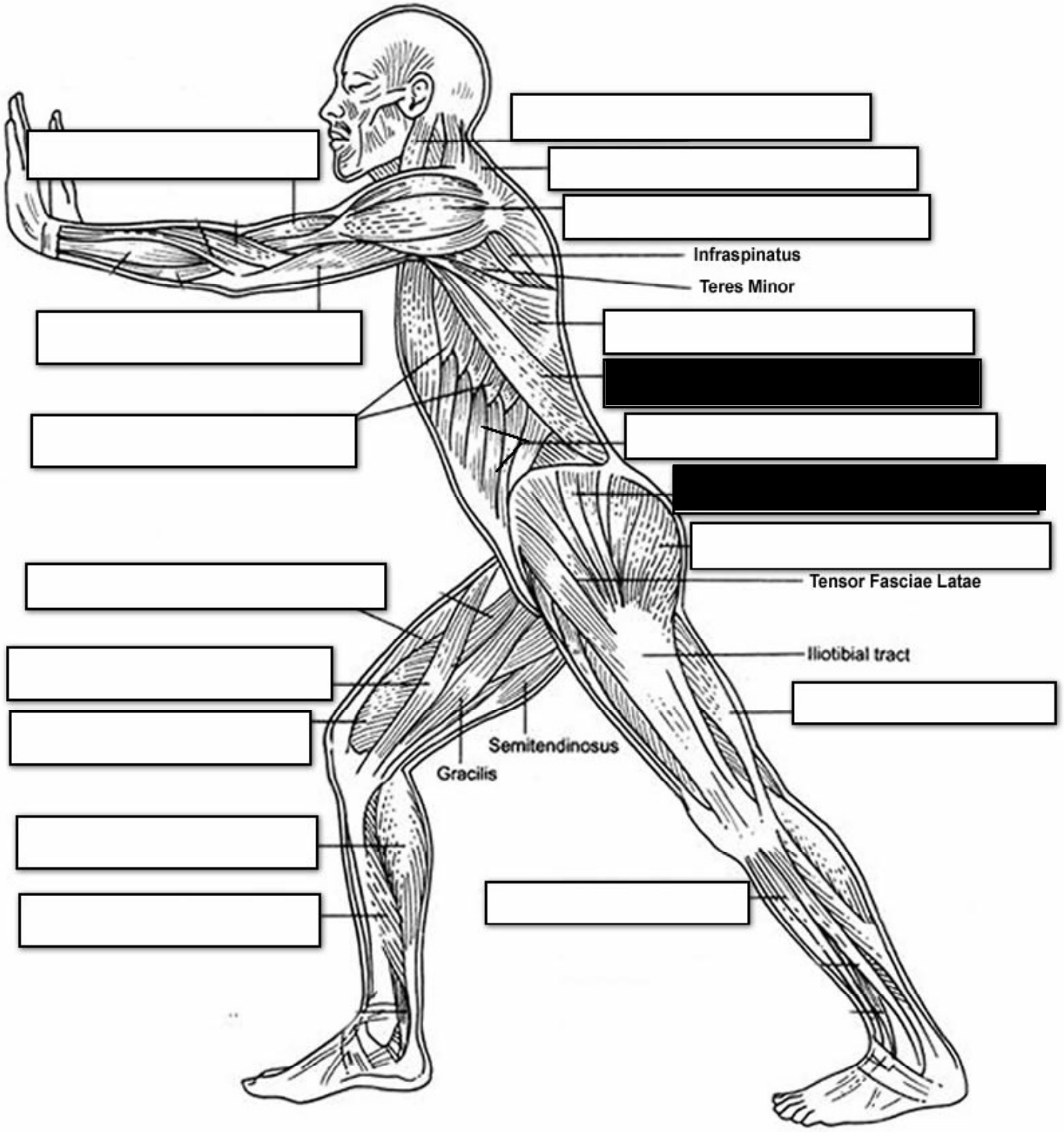
Infraspinatus
Teres Minor
Tensor Fasciae Latae
Iliotibial tract
Semitendinosus
Gracilis

Muscle Identification Activity

Name: _____ Period:_____ Date: _____

Directions: Identify and label the following muscles

A. _____

C. _____

D. _____

G. _____

H. _____

I. _____

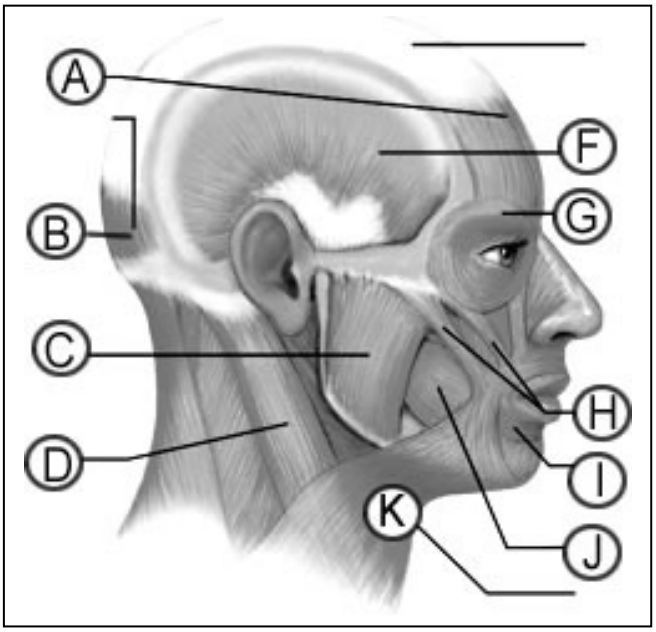

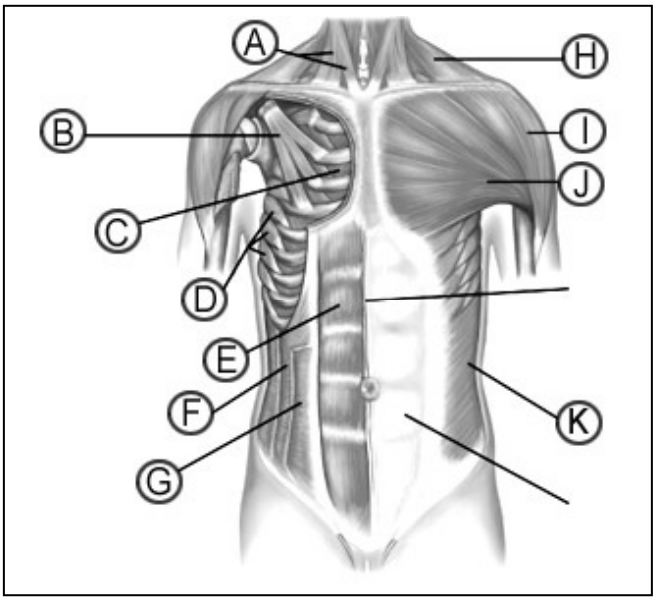

On the picture, circle where the *orbicularis oris* is located.

A. _____

C. _____

D. _____

E. _____

F. _____

G. _____

H. _____

I. _____

J. _____

K. _____

A. _____

B. _____

C. _____

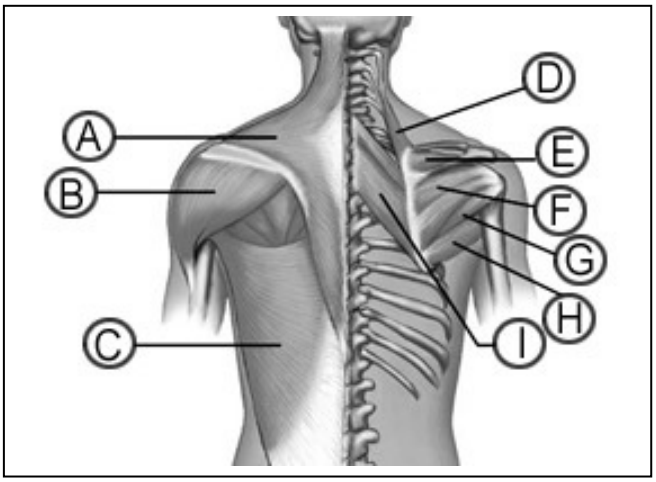

A. _____

C. _____

D. _____

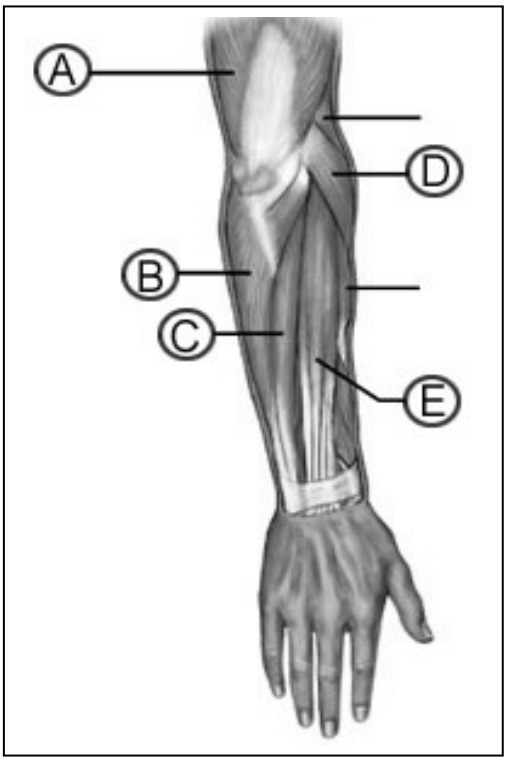

B. _____

C. _____

D. _____

G. _____

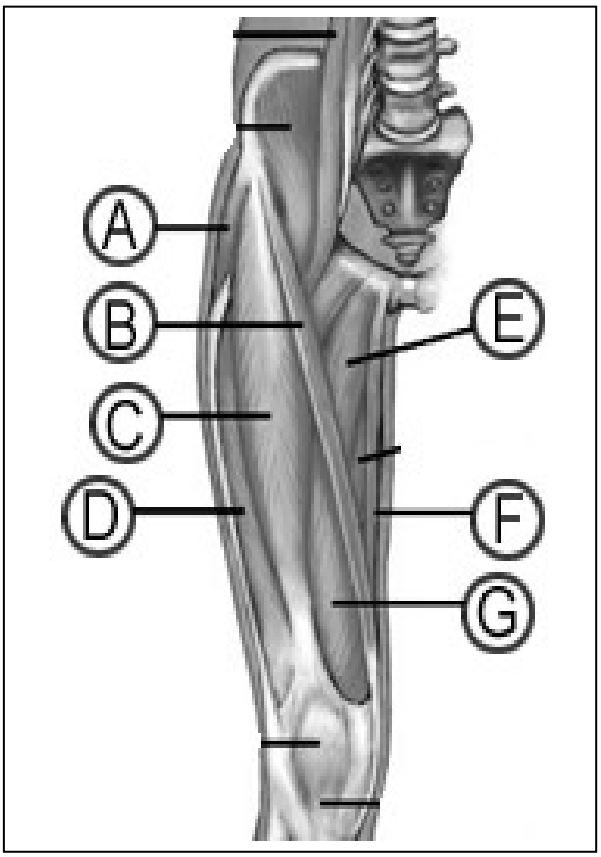

Describe where the vastus intermedius is located.

A. _____

E. _____

F. _____

G. _____

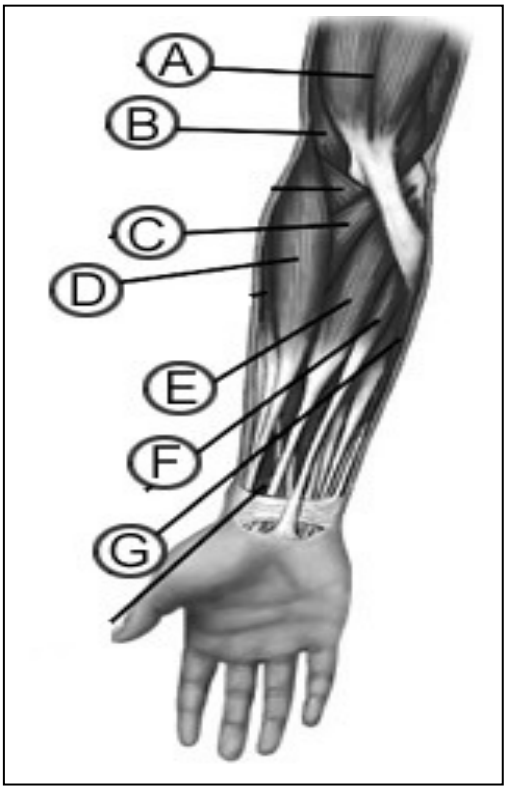

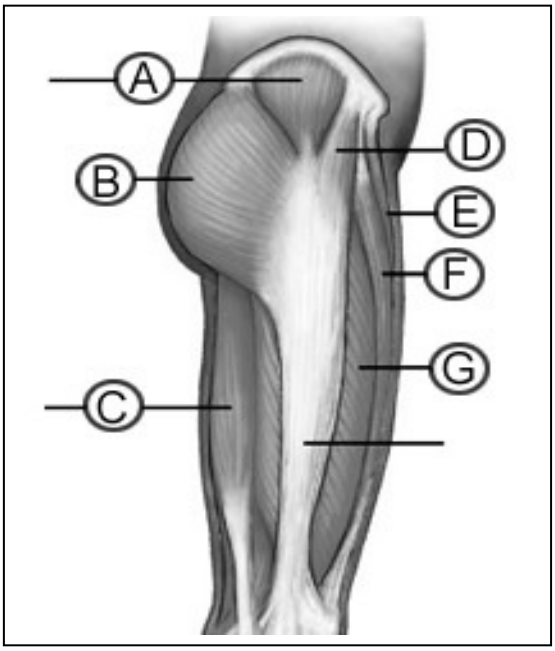

B. _____

C. _____

F. _____

G. _____

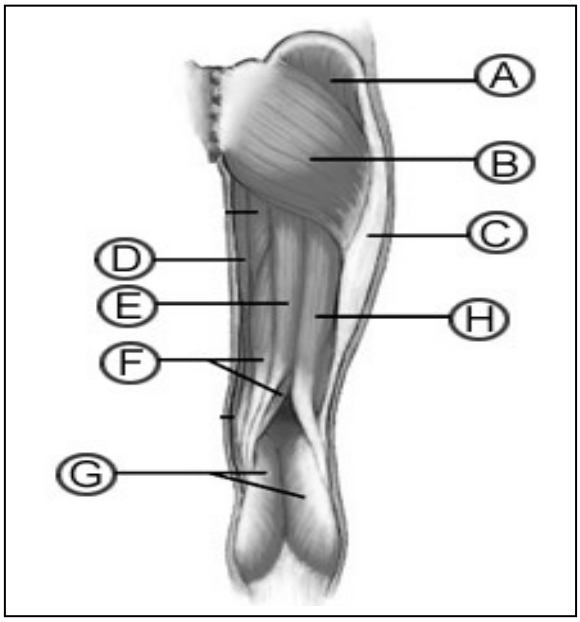

B. _____

E. _____

F. _____

G. _____

H. _____

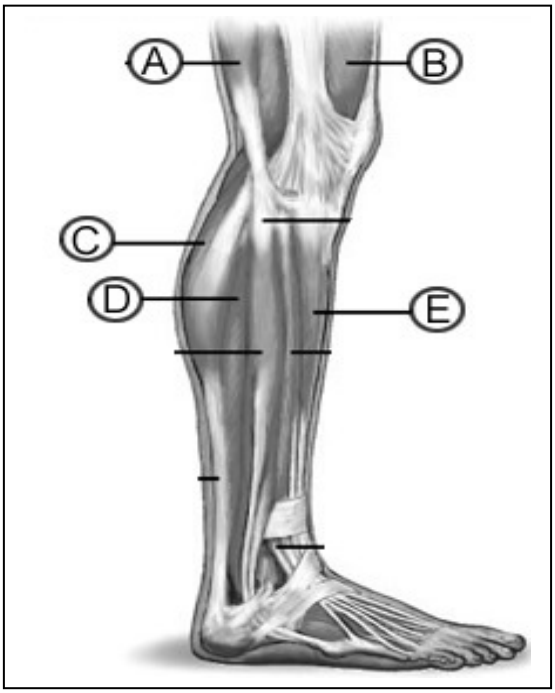

A. _____

B. _____

C. _____

D. _____

E. _____

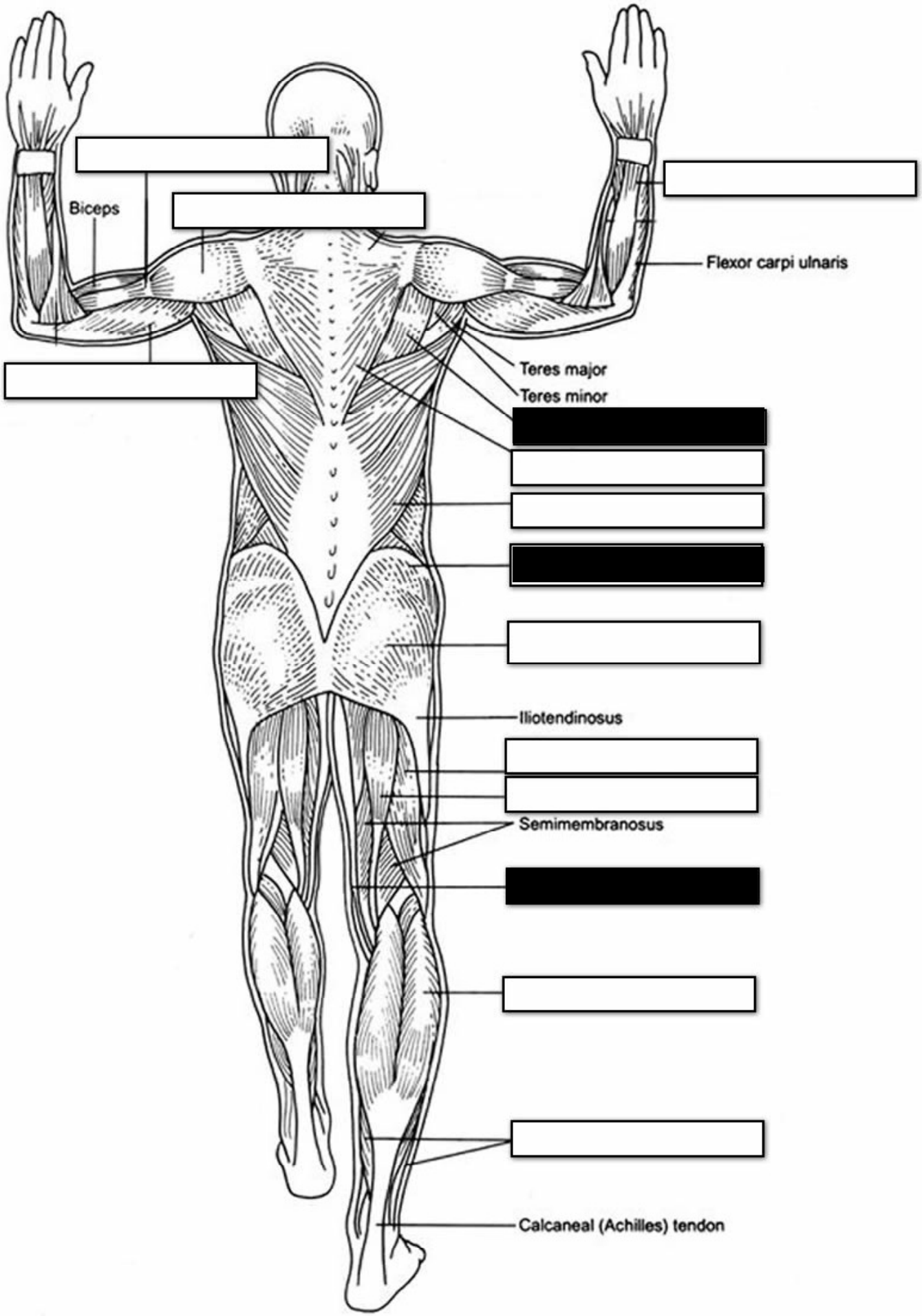
Biceps
Flexor carpi ulnaris
Teres major
Teres minor
Iliotendinosus
Semimembranosus
Calcaneal (Achilles) tendon

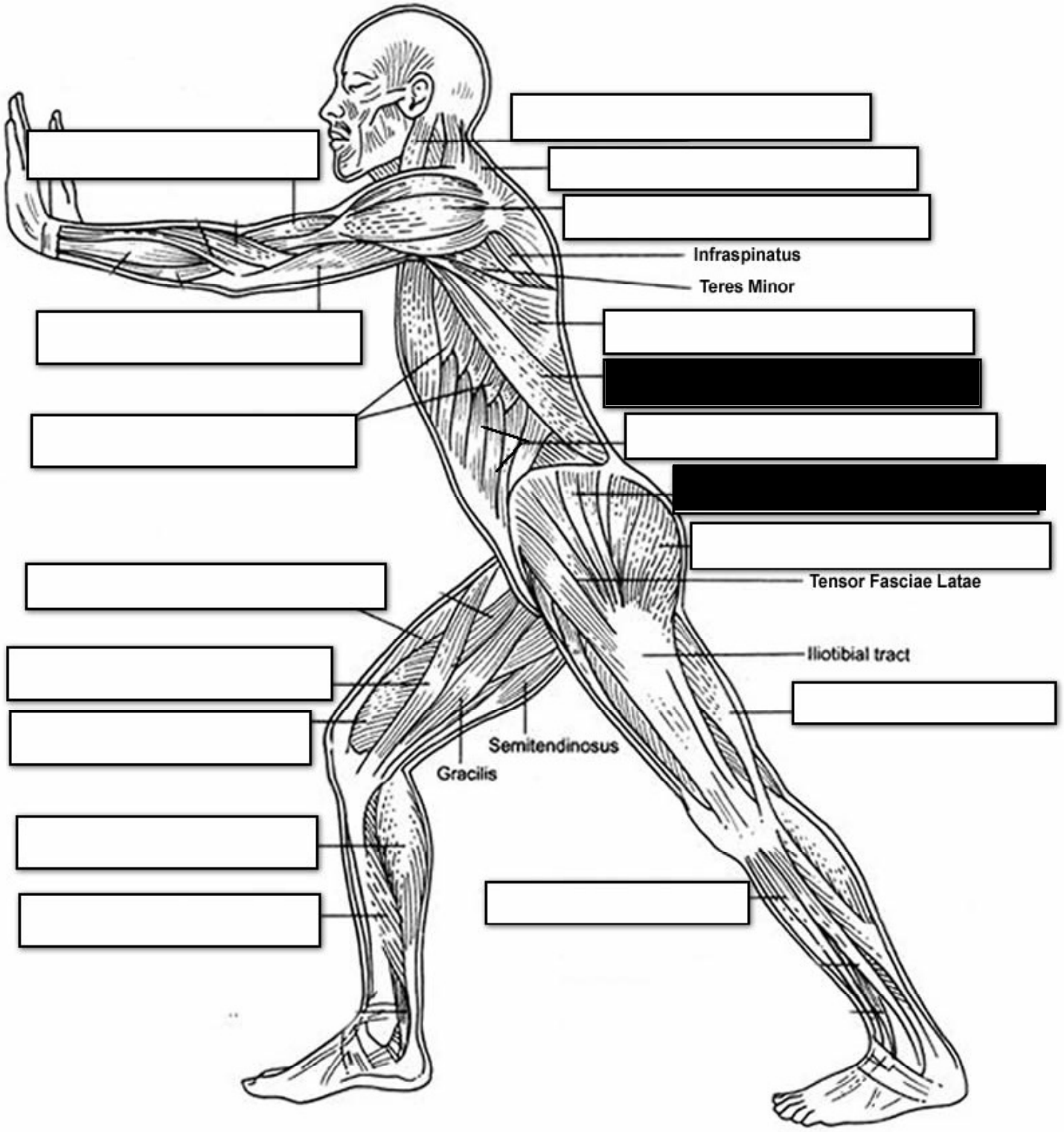
Infraspinatus
Teres Minor
Tensor Fasciae Latae
Iliotibial tract
Semitendinosus
Gracilis

Muscle Identification Activity

Name: _____ Period:_____ Date: _____

Directions: Identify and label the following muscles

A. _____

C. _____

D. _____

G. _____

H. _____

I. _____

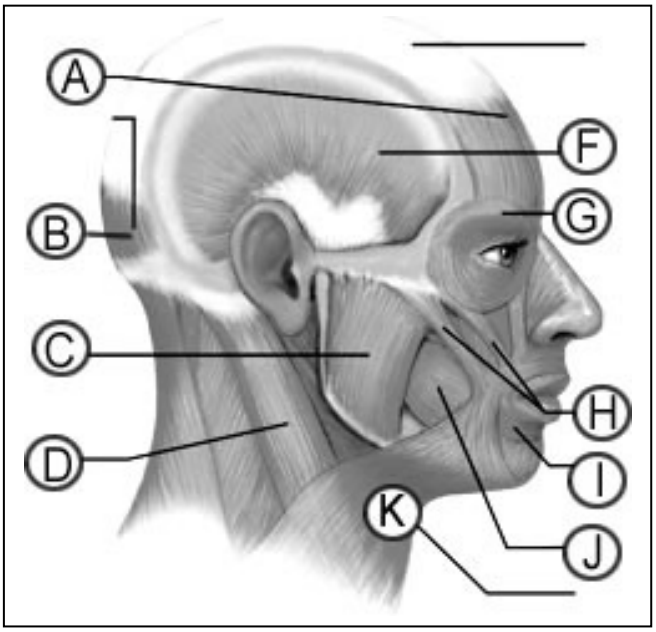

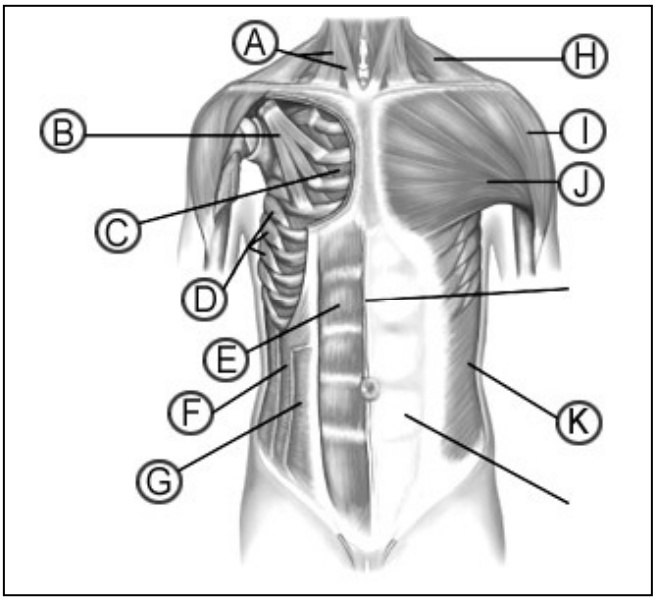

On the picture, circle where the *orbicularis oris* is located.

A. _____

C. _____

D. _____

E. _____

F. _____

G. _____

H. _____

I. _____

J. _____

K. _____

A. _____

B. _____

C. _____

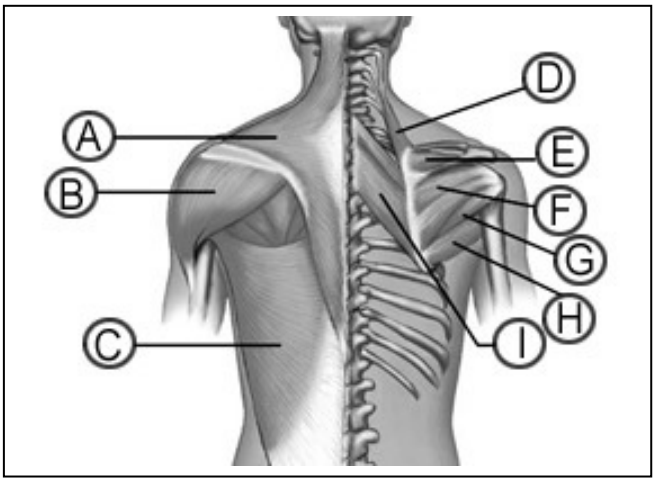

A. _____

C. _____

D. _____

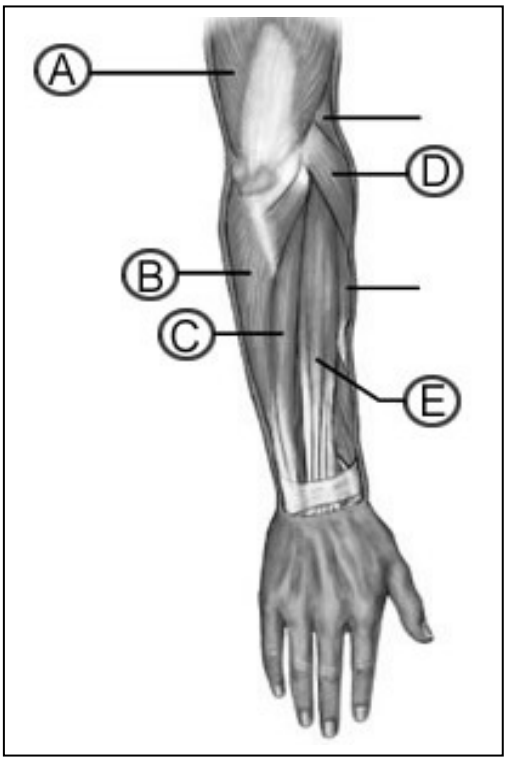

B. _____

C. _____

D. _____

G. _____

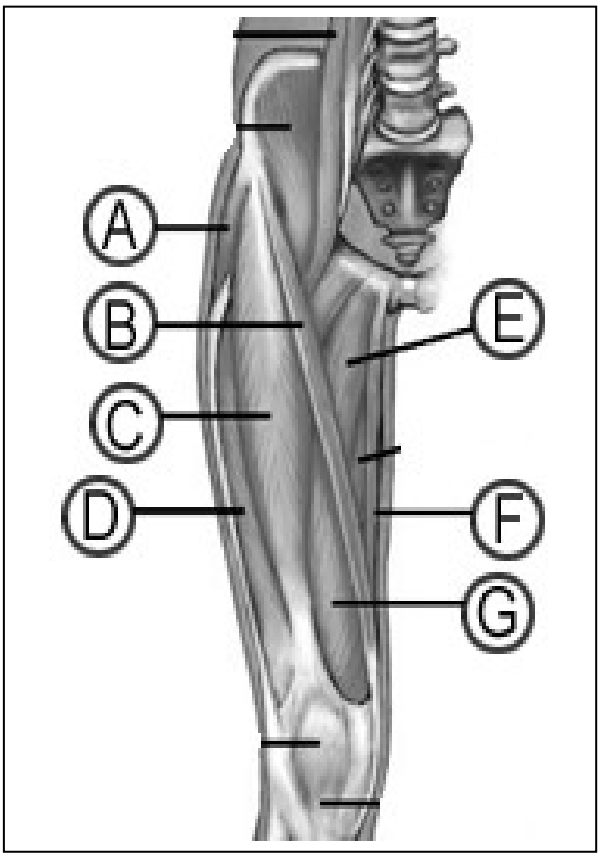

Describe where the vastus intermedius is located.

A. _____

E. _____

F. _____

G. _____

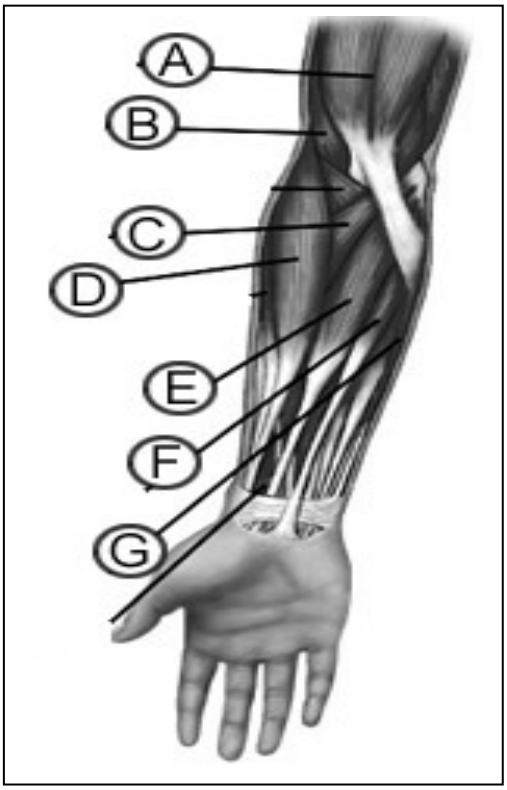

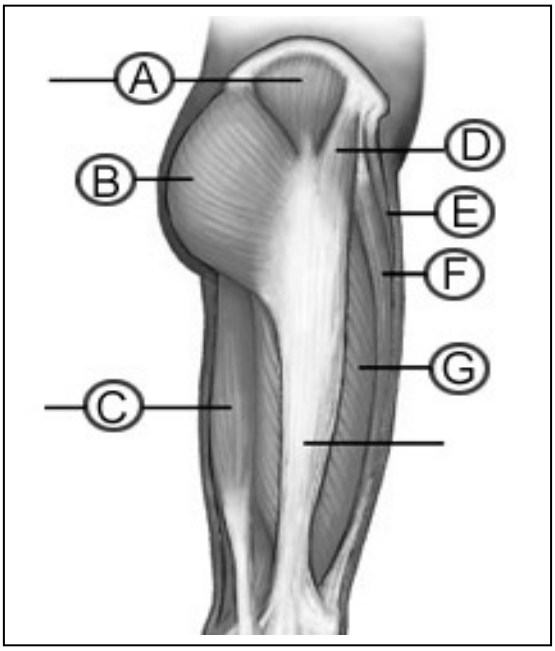

B. _____

C. _____

F. _____

G. _____

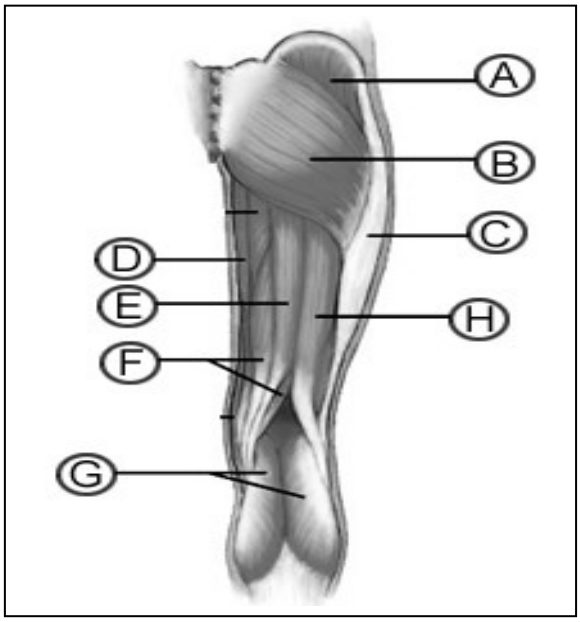

B. _____

E. _____

F. _____

G. _____

H. _____

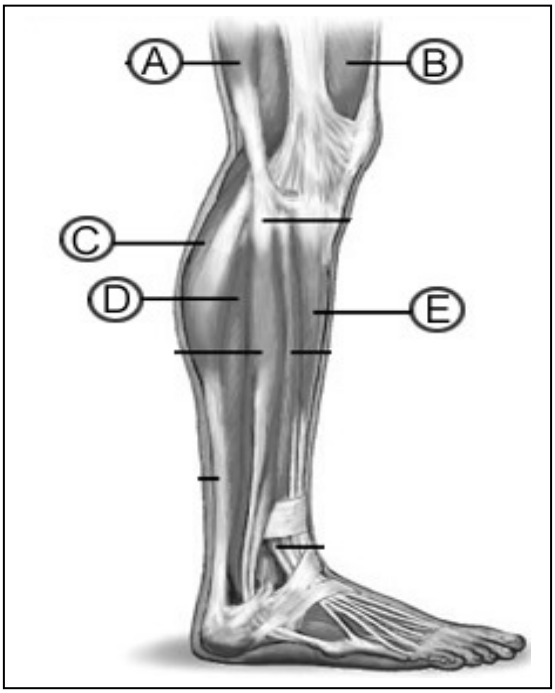

A. _____

B. _____

C. _____

D. _____

E. _____

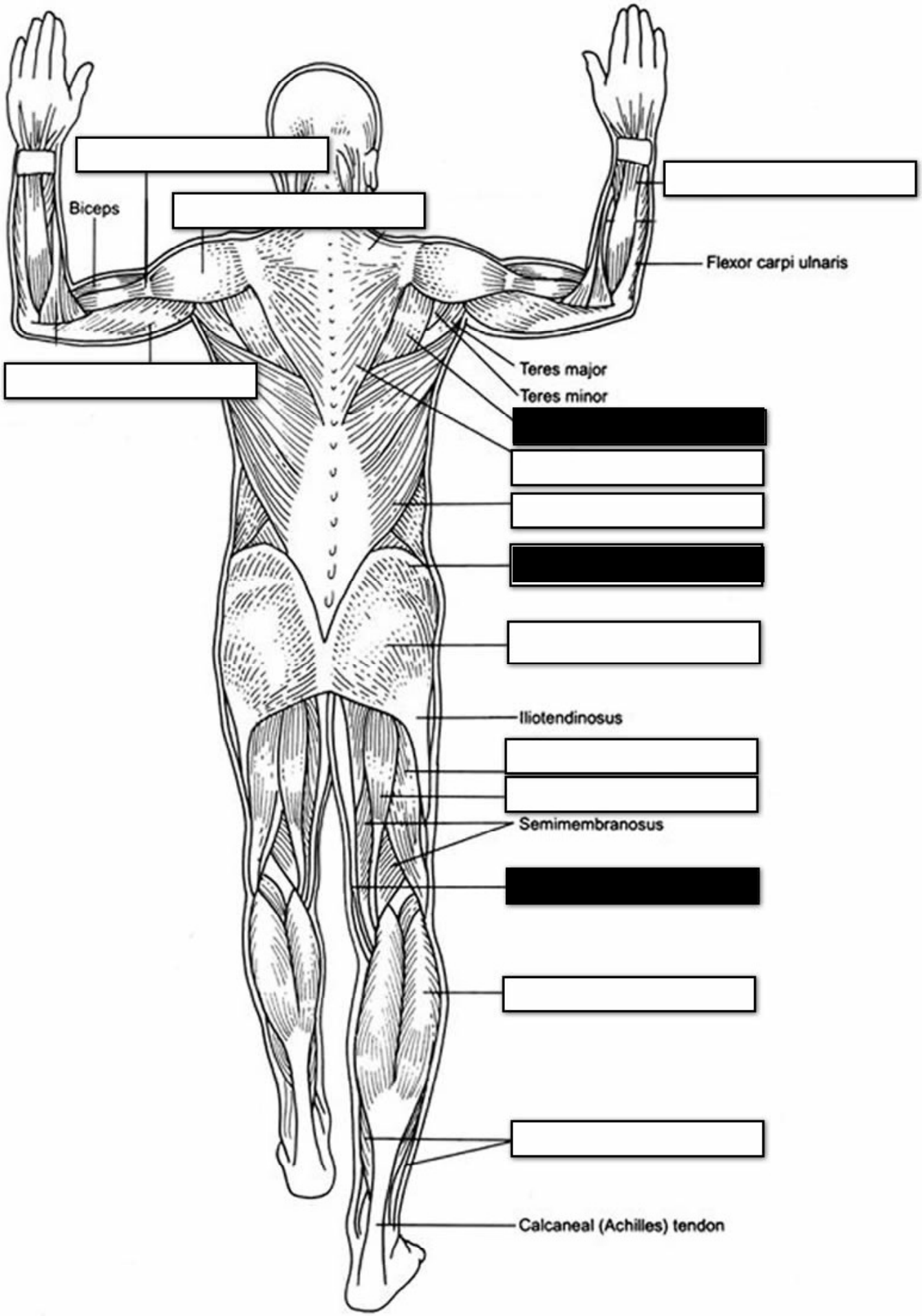
Biceps
Flexor carpi ulnaris
Teres major
Teres minor
Iliotendinosus
Semimembranosus
Calcaneal (Achilles) tendon

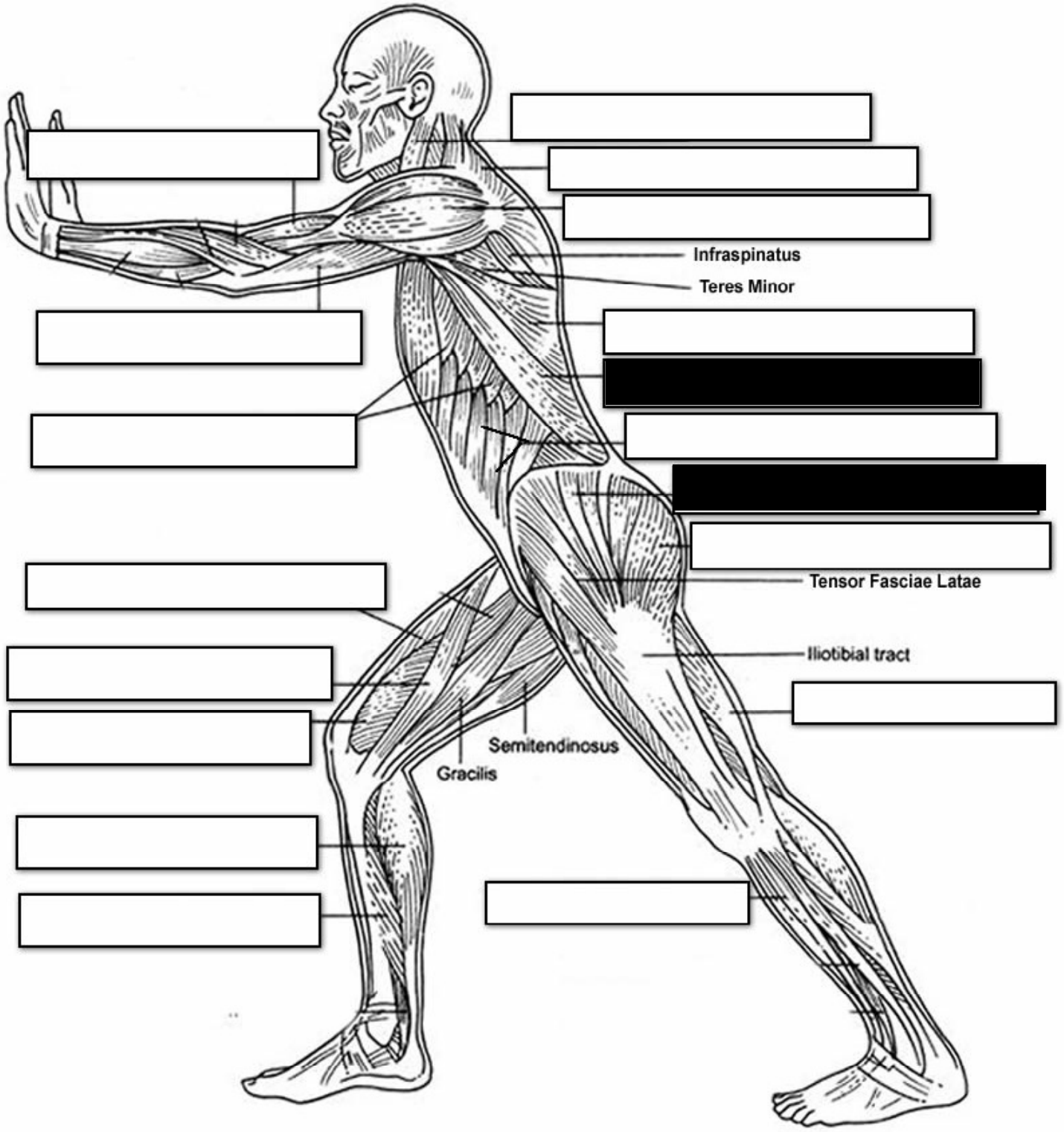
Infraspinatus
Teres Minor
Tensor Fasciae Latae
Iliotibial tract
Semitendinosus
Gracilis

Muscle Identification Activity

Name: _____ Period:_____ Date: _____

Directions: Identify and label the following muscles

A. _____

C. _____

D. _____

G. _____

H. _____

I. _____

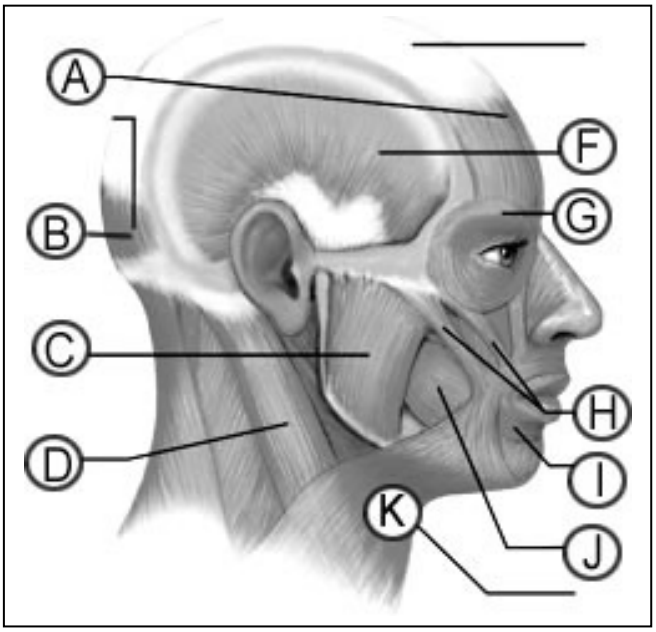

On the picture, circle where the *orbicularis oris* is located.

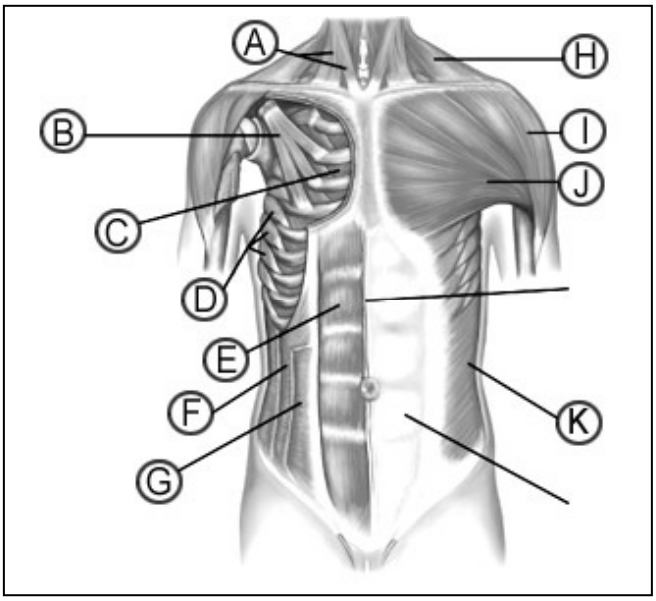

A. _____

C. _____

D. _____

E. _____

F. _____

G. _____

H. _____

I. _____

J. _____

K. _____

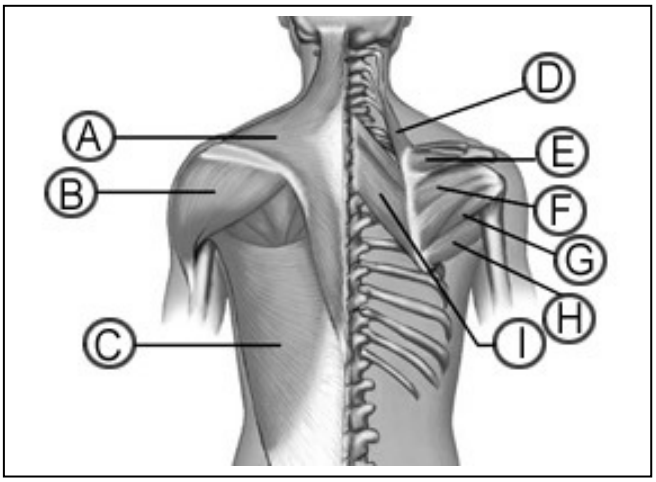

A. _____

B. _____

C. _____

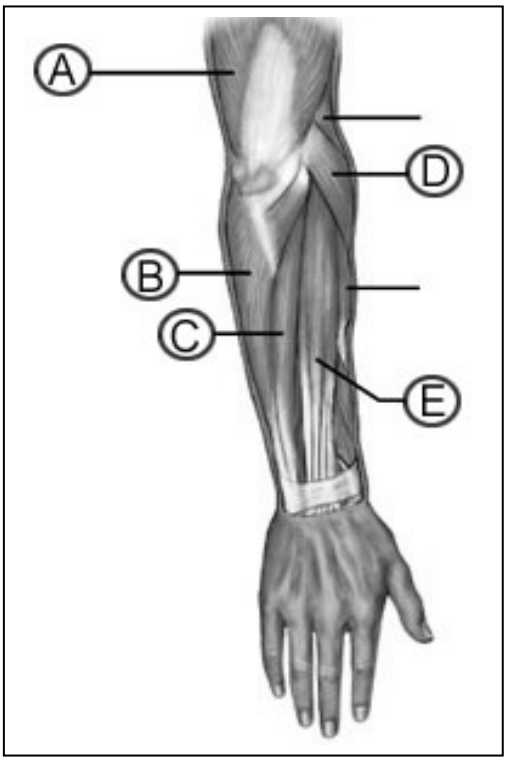

A. _____

C. _____

D. _____

B. _____

C. _____

D. _____

G. _____

Describe where the vastus intermedius is located.

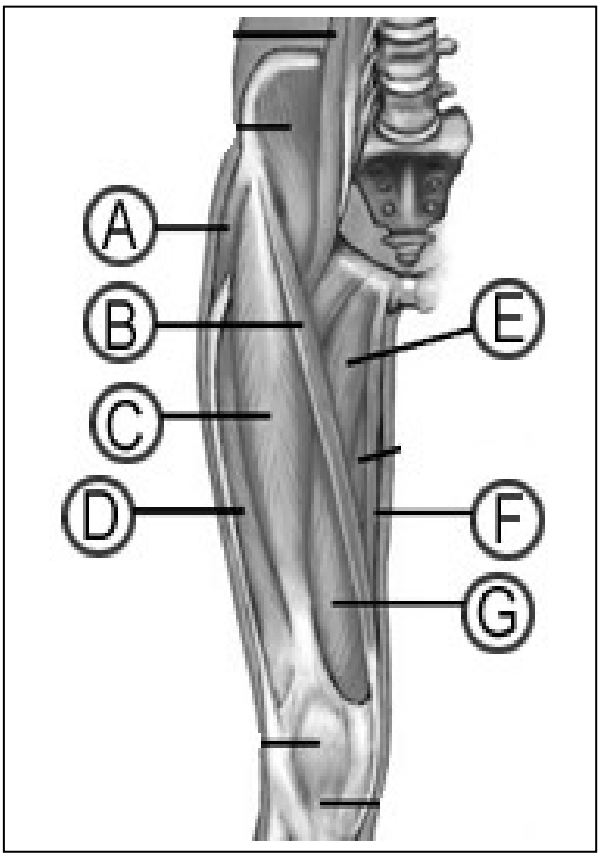

A. _____

E. _____

F. _____

G. _____

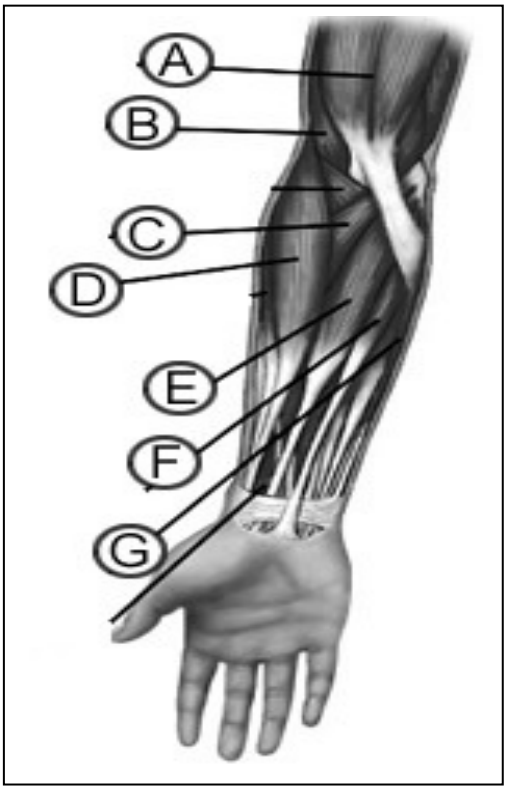

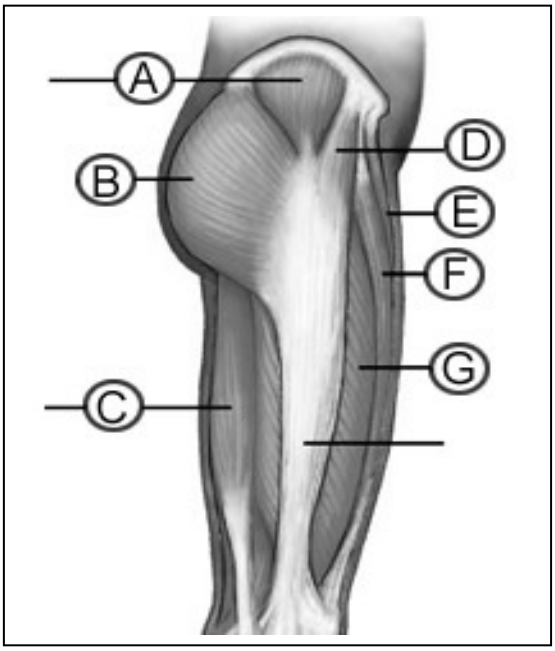

B. _____

C. _____

F. _____

G. _____

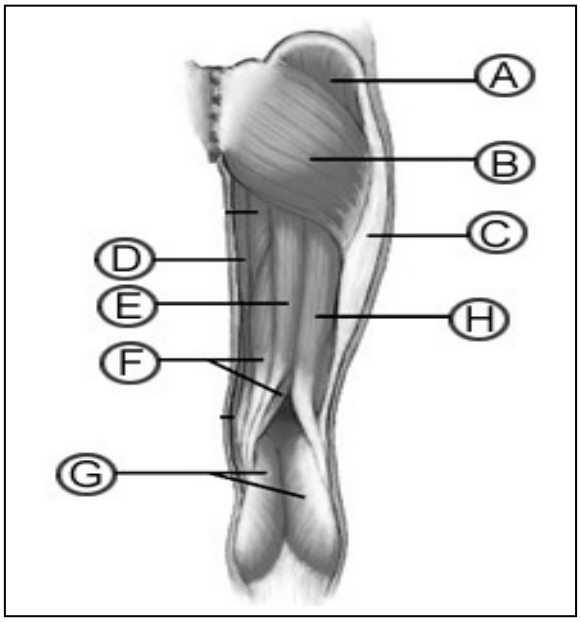

B. _____

E. _____

F. _____

G. _____

H. _____

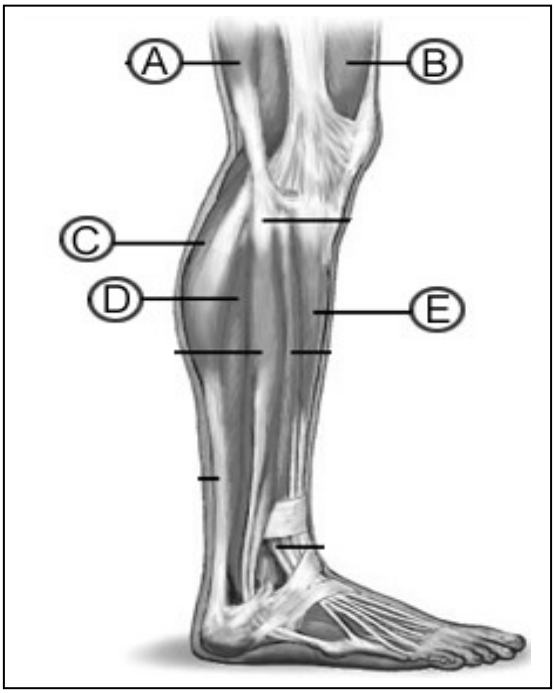

A. _____

B. _____

C. _____

D. _____

E. _____

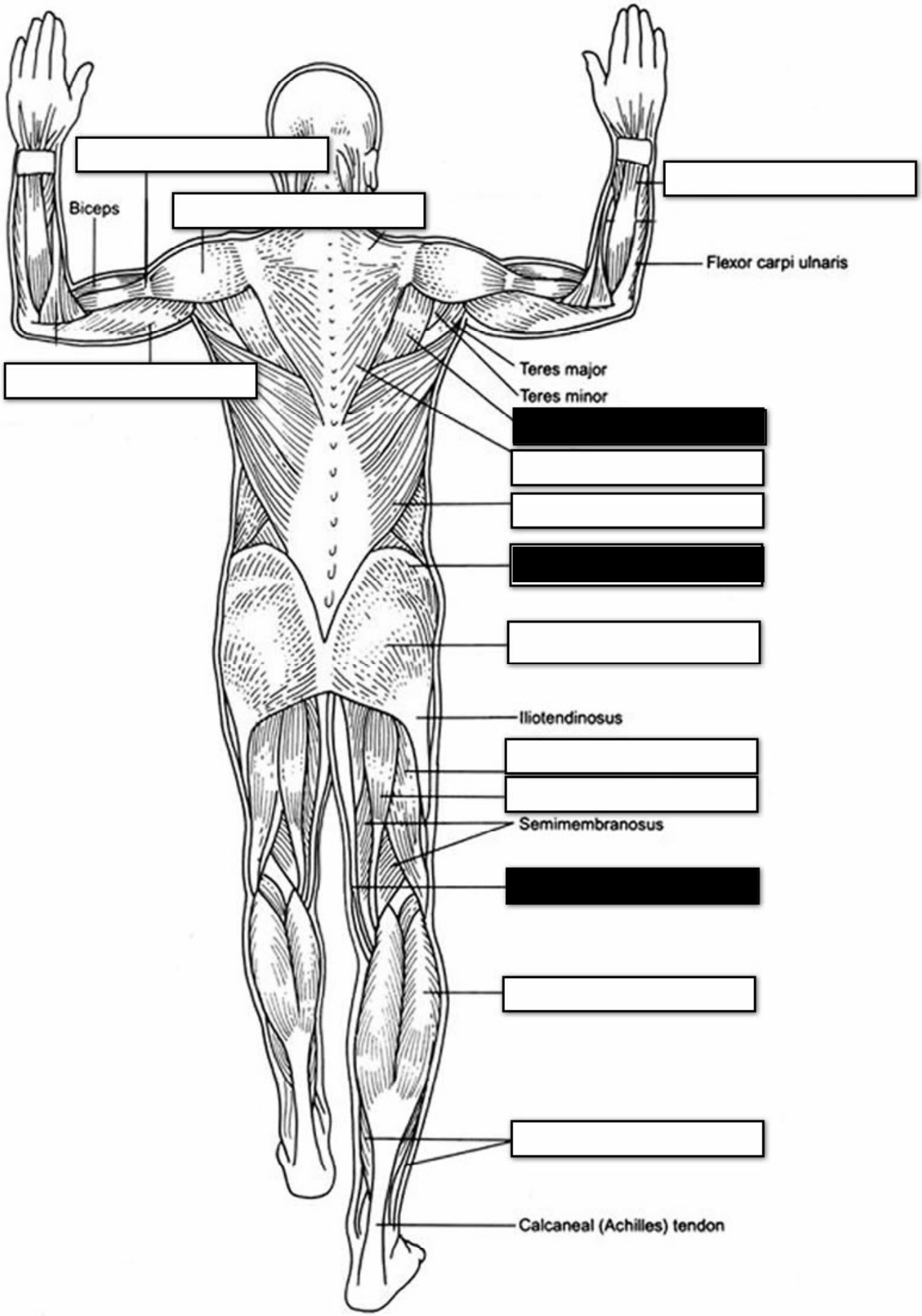
Biceps
Flexor carpi ulnaris
Teres major
Teres minor
Iliotendinosus
Semimembranosus
Calcaneal (Achilles) tendon

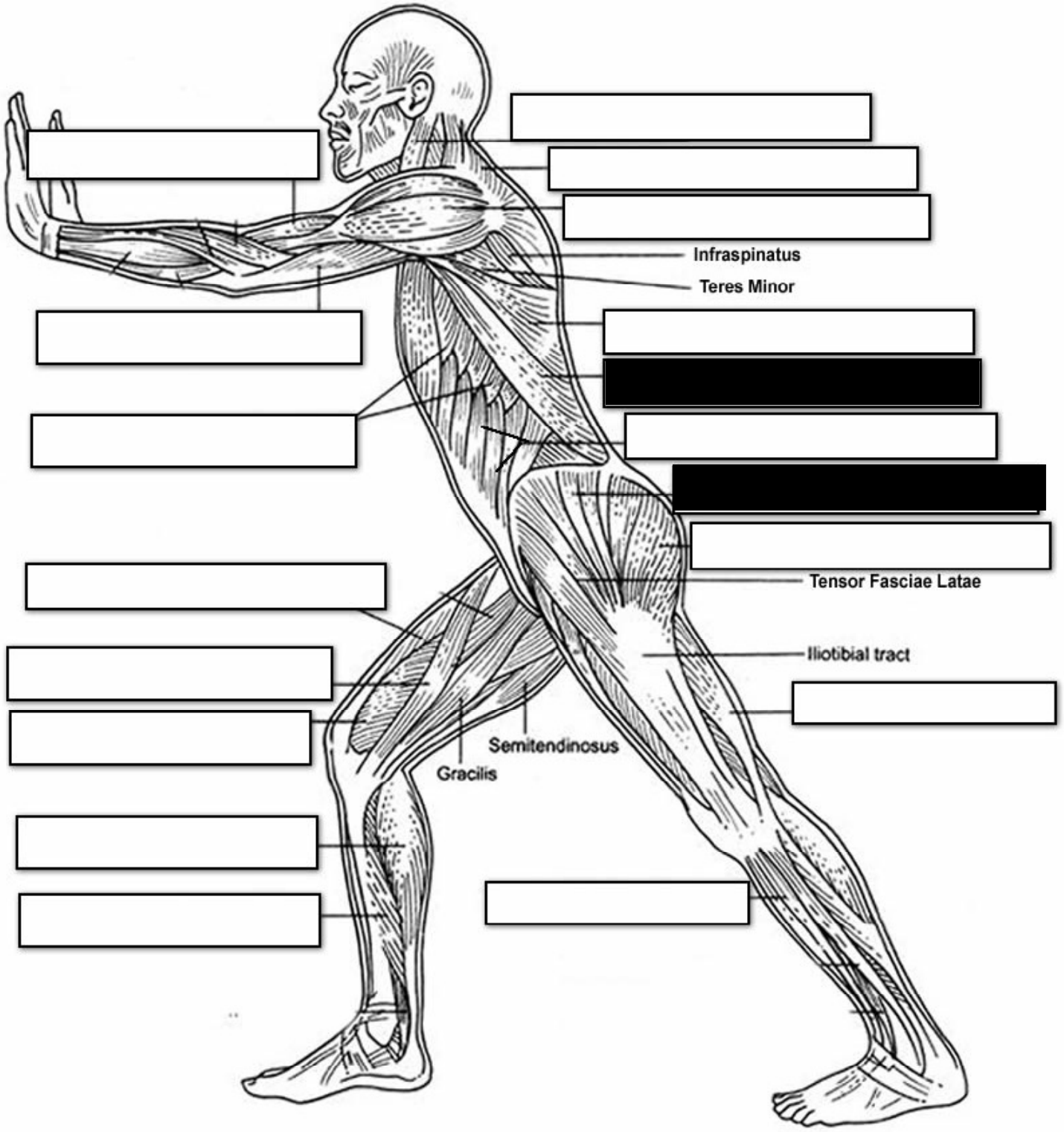
Infraspinatus
Teres Minor
Tensor Fasciae Latae
Iliotibial tract
Semitendinosus
Gracilis

Muscle Identification Activity

Name: _____ Period:_____ Date: _____

Directions: Identify and label the following muscles

A. _____

C. _____

D. _____

G. _____

H. _____

I. _____

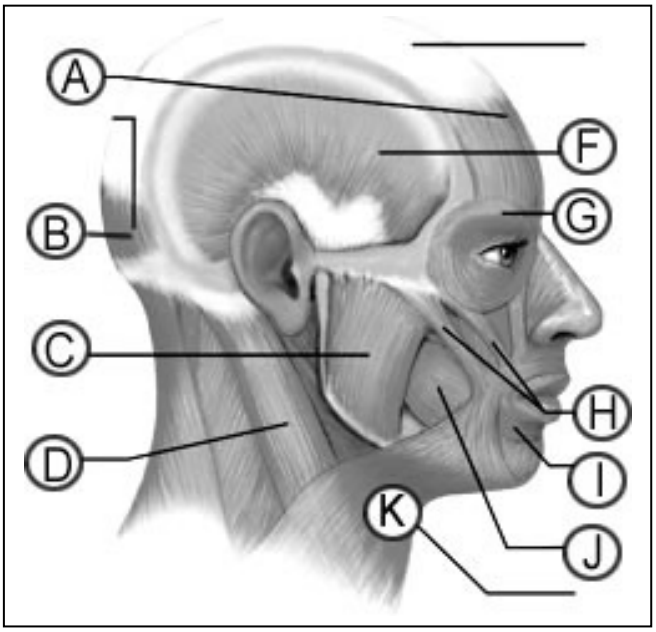

On the picture, circle where the *orbicularis oris* is located.

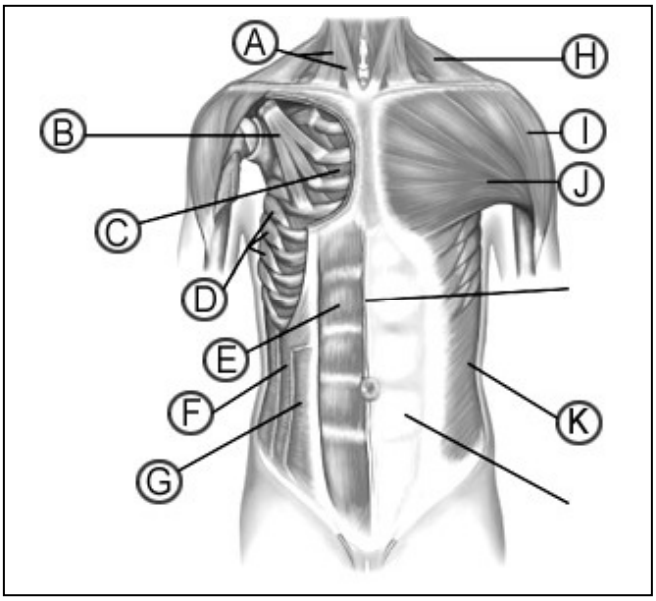

A. _____

C. _____

D. _____

E. _____

F. _____

G. _____

H. _____

I. _____

J. _____

K. _____

A. _____

B. _____

C. _____

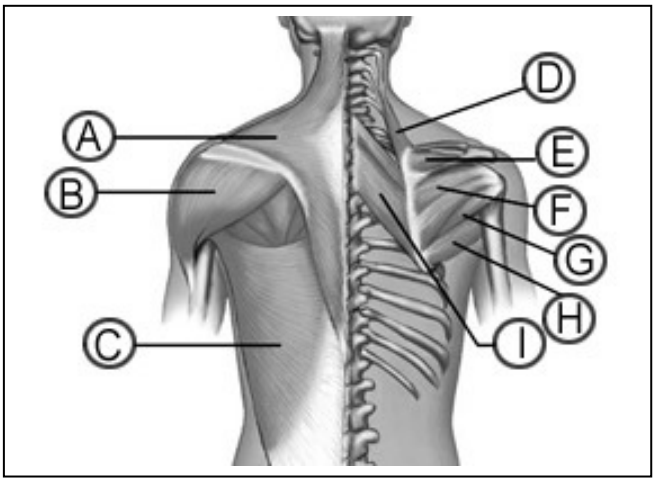

A. _____

C. _____

D. _____

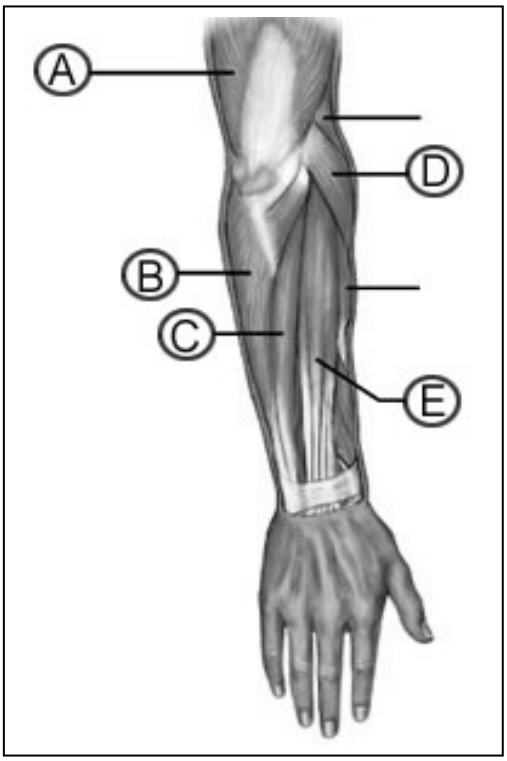

B. _____

C. _____

D. _____

G. _____

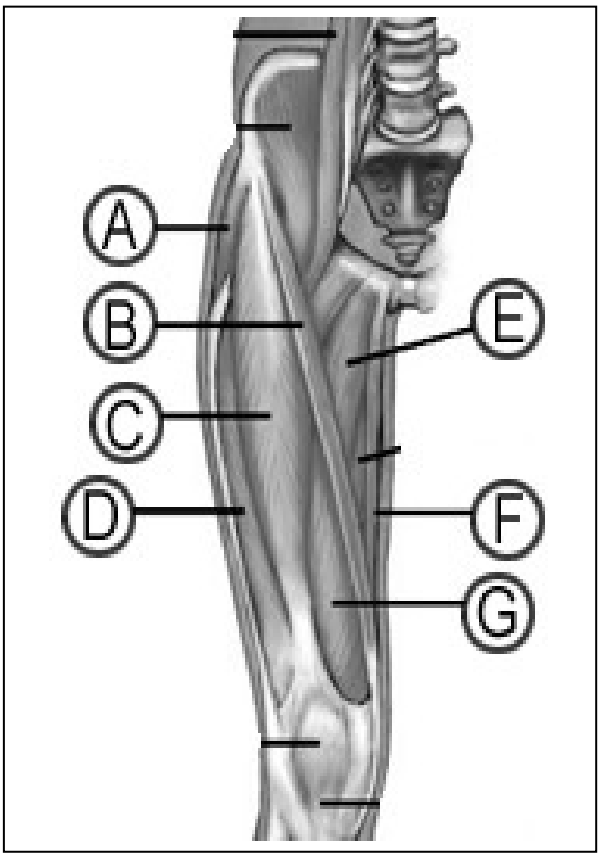

Describe where the vastus intermedius is located.

A. _____

E. _____

F. _____

G. _____

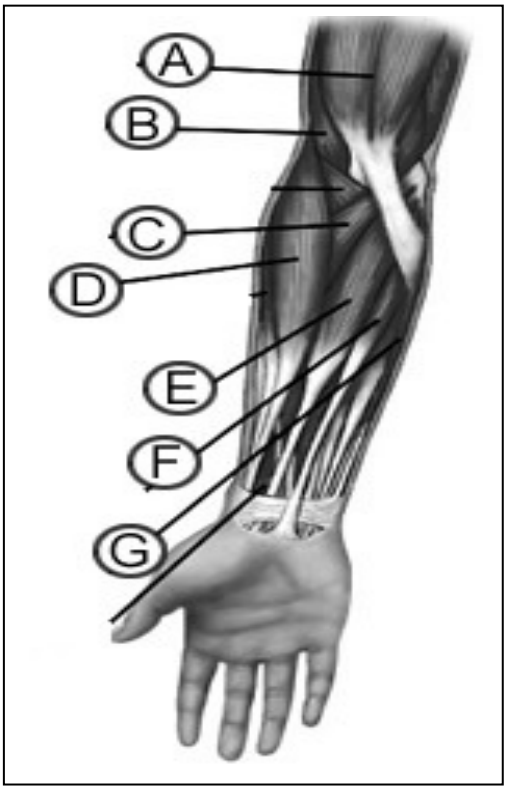

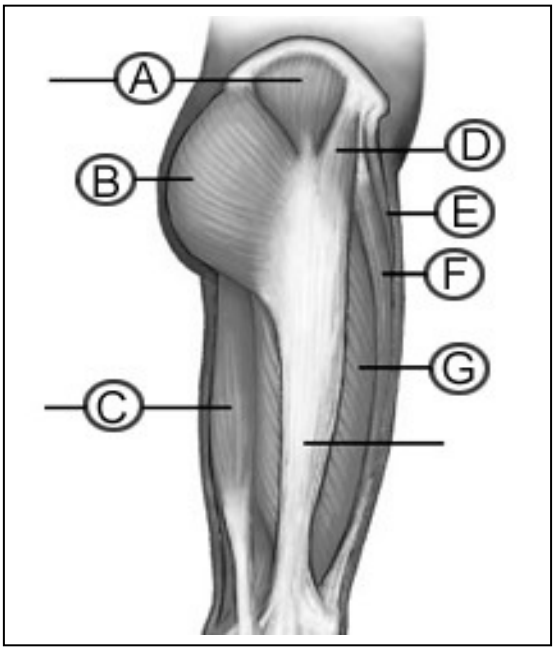

B. _____

C. _____

F. _____

G. _____

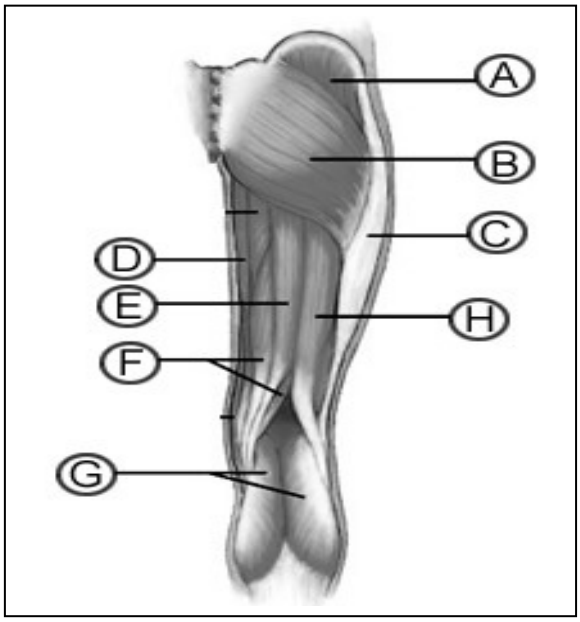

B. _____

E. _____

F. _____

G. _____

H. _____

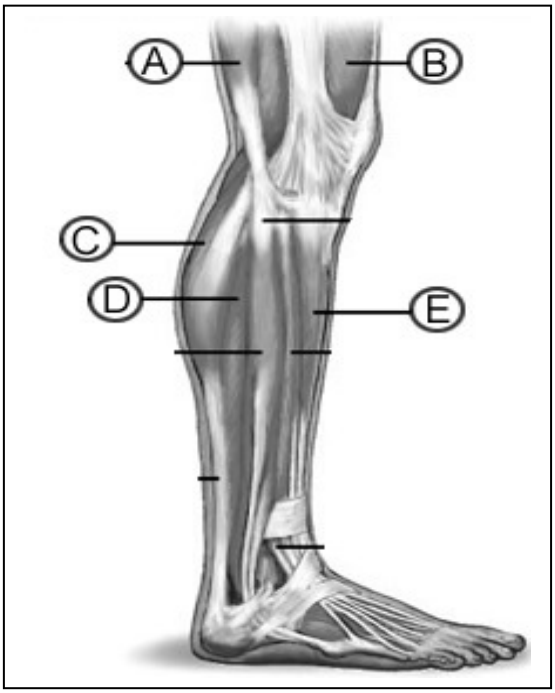

A. _____

B. _____

C. _____

D. _____

E. _____

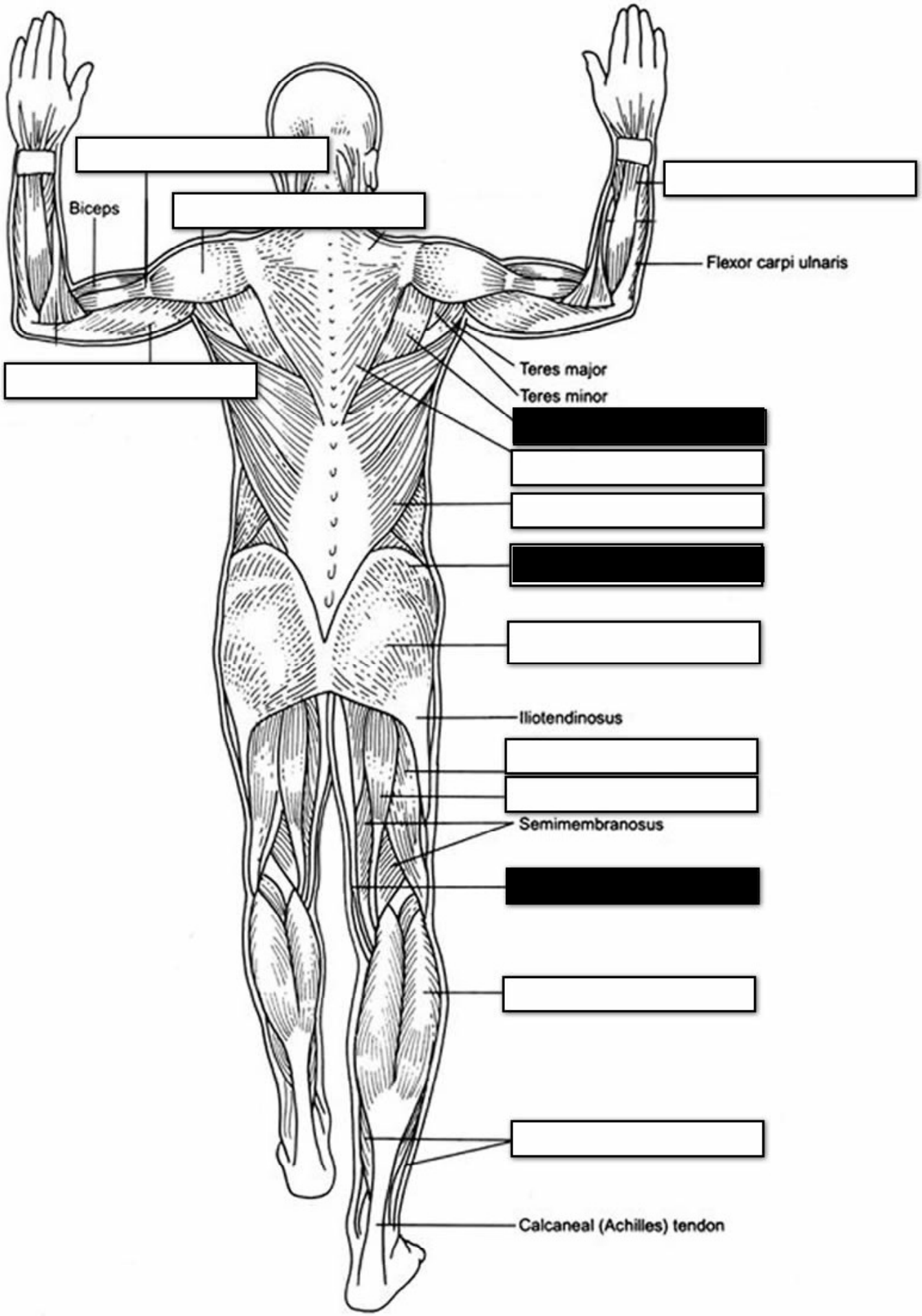
Biceps
Flexor carpi ulnaris
Teres major
Teres minor
Iliotendinosus
Semimembranosus
Calcaneal (Achilles) tendon

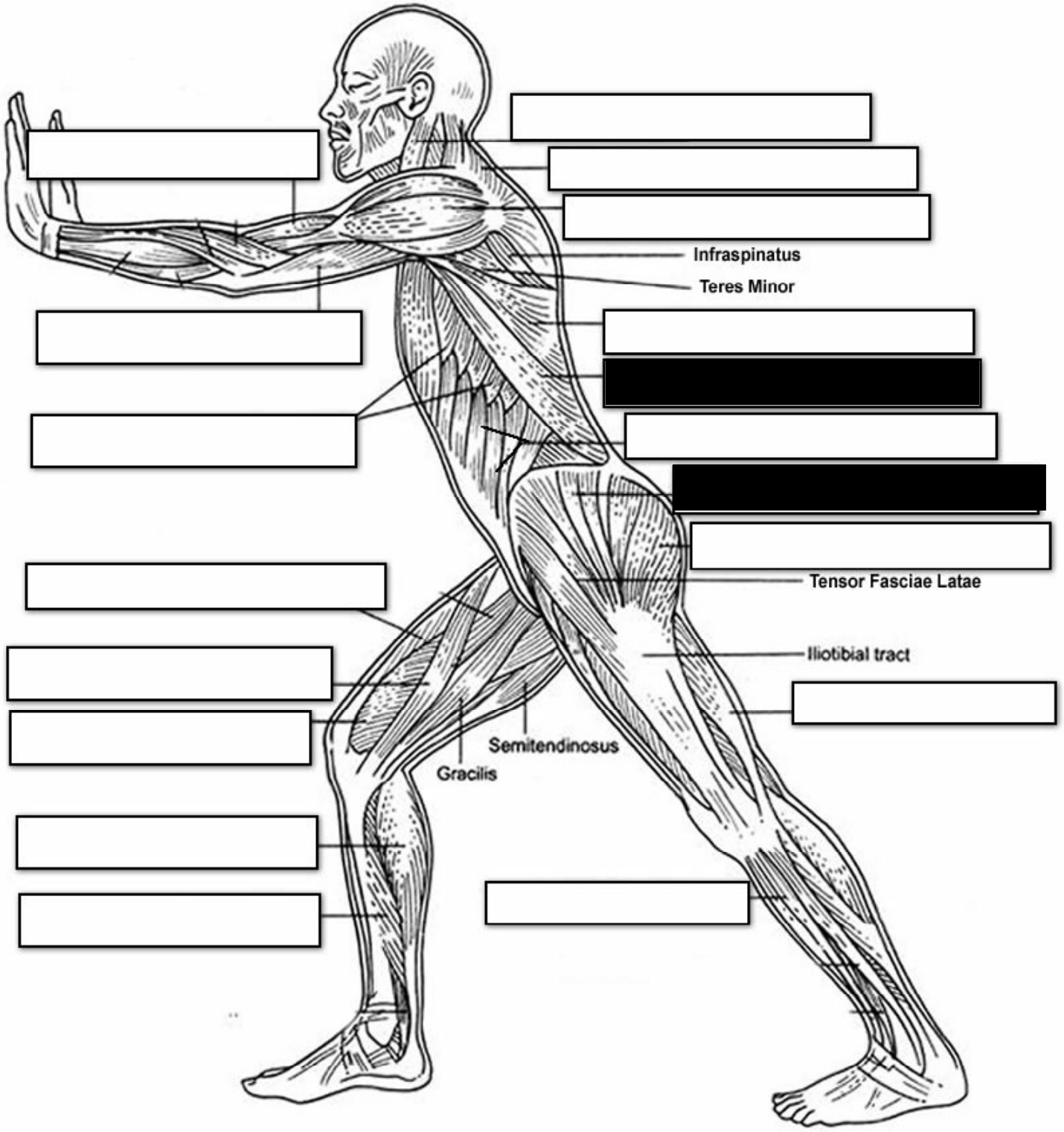
Infraspinatus
Teres Minor
Tensor Fasciae Latae
Iliotibial tract
Semitendinosus
Gracilis

Muscle Identification Activity

Name: _____ Period:_____ Date: _____

Directions: Identify and label the following muscles

A. _____

C. _____

D. _____

G. _____

H. _____

I. _____

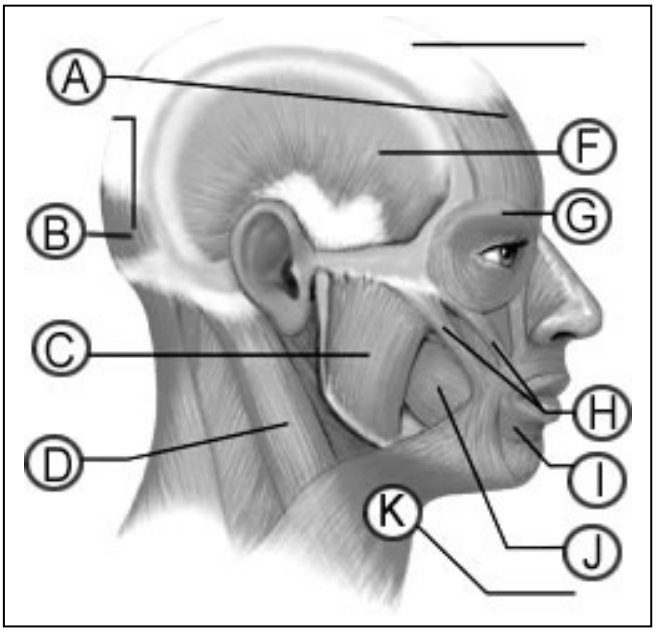

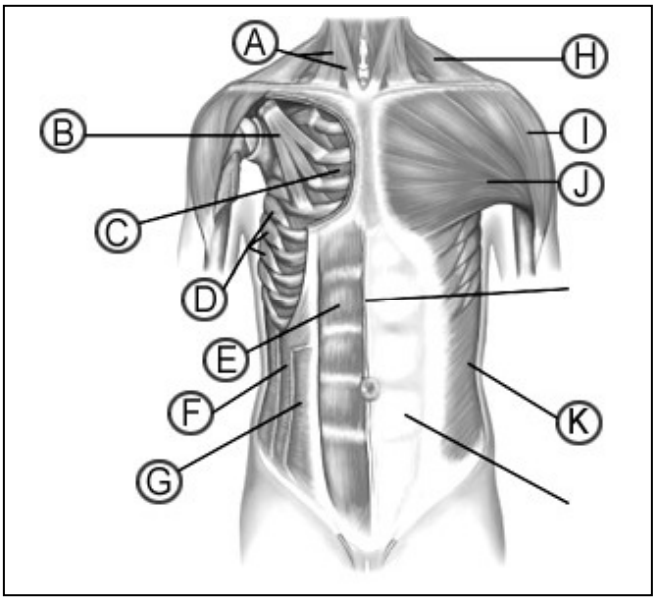

On the picture, circle where the *orbicularis oris* is located.

A. _____

C. _____

D. _____

E. _____

F. _____

G. _____

H. _____

I. _____

J. _____

K. _____

A. _____

B. _____

C. _____

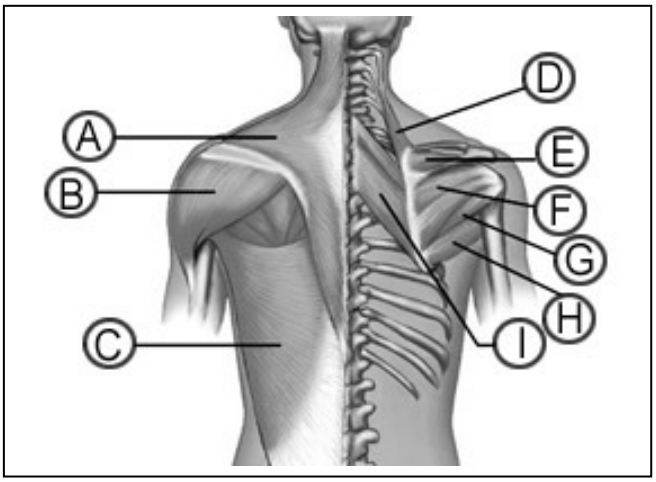

A. _____

C. _____

D. _____

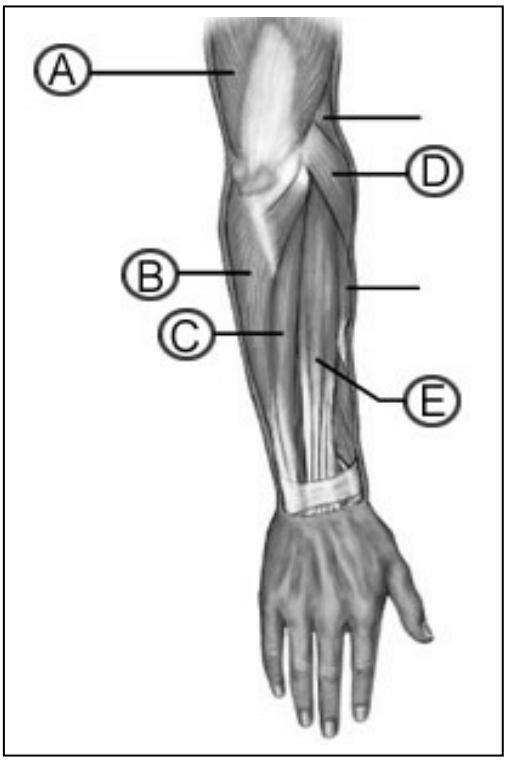

B. _____

C. _____

D. _____

G. _____

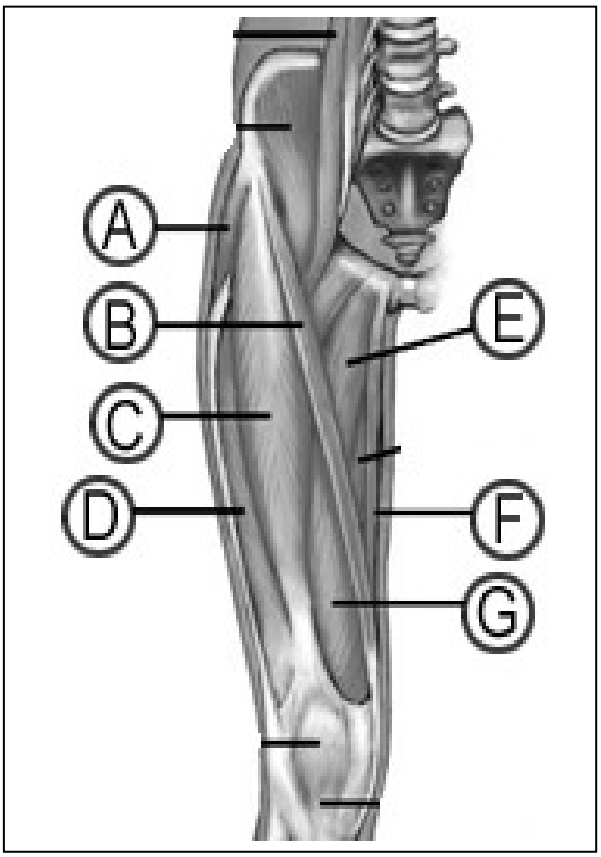

Describe where the vastus intermedius is located.

A. _____

E. _____

F. _____

G. _____

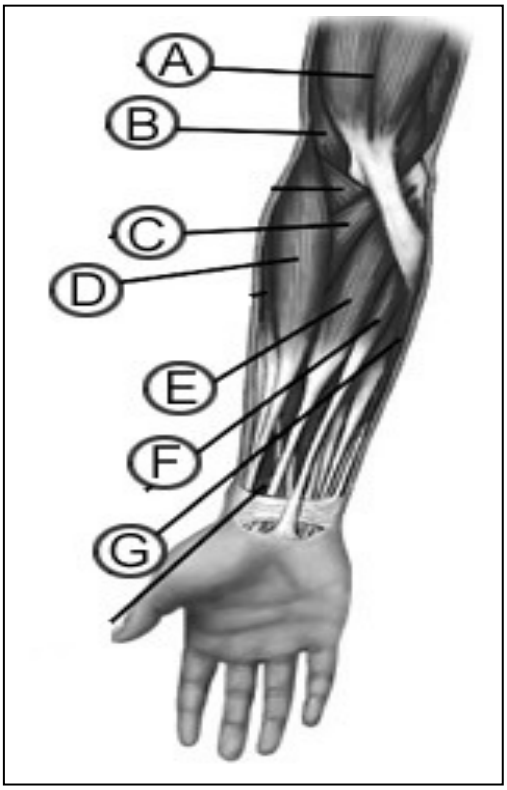

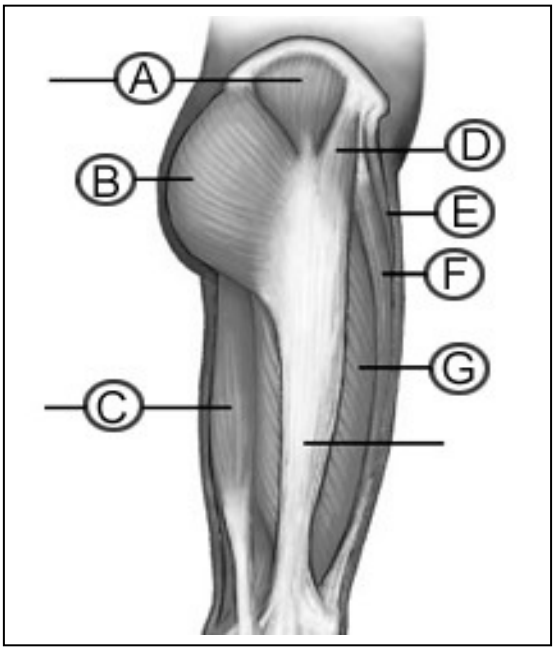

B. _____

C. _____

F. _____

G. _____

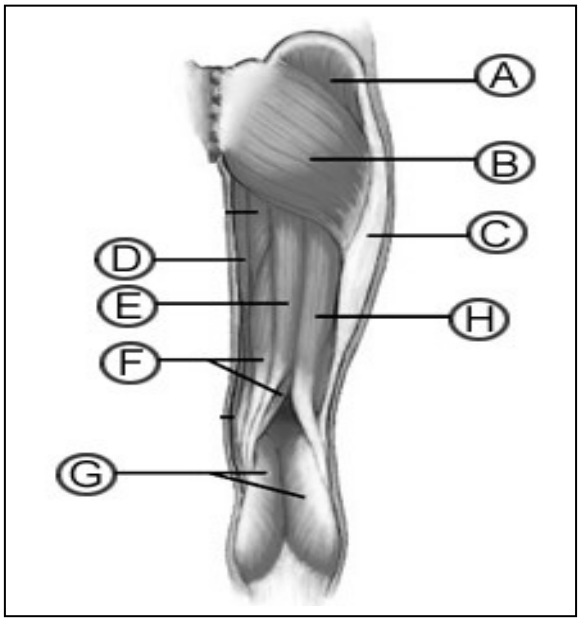

B. _____

E. _____

F. _____

G. _____

H. _____

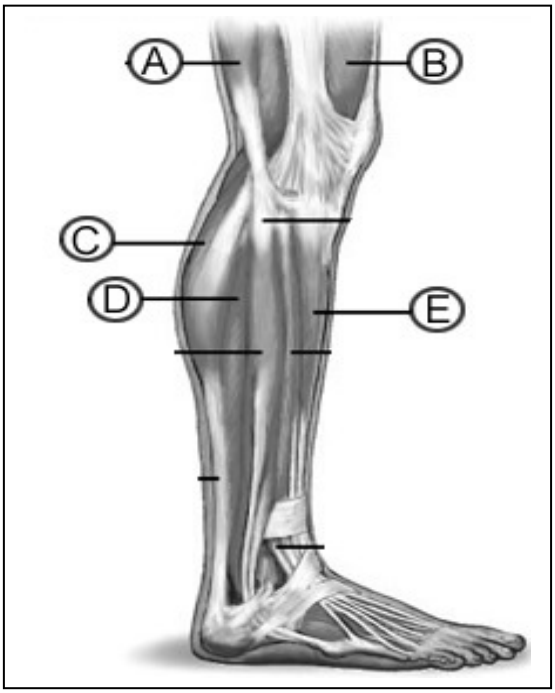

A. _____

B. _____

C. _____

D. _____

E. _____

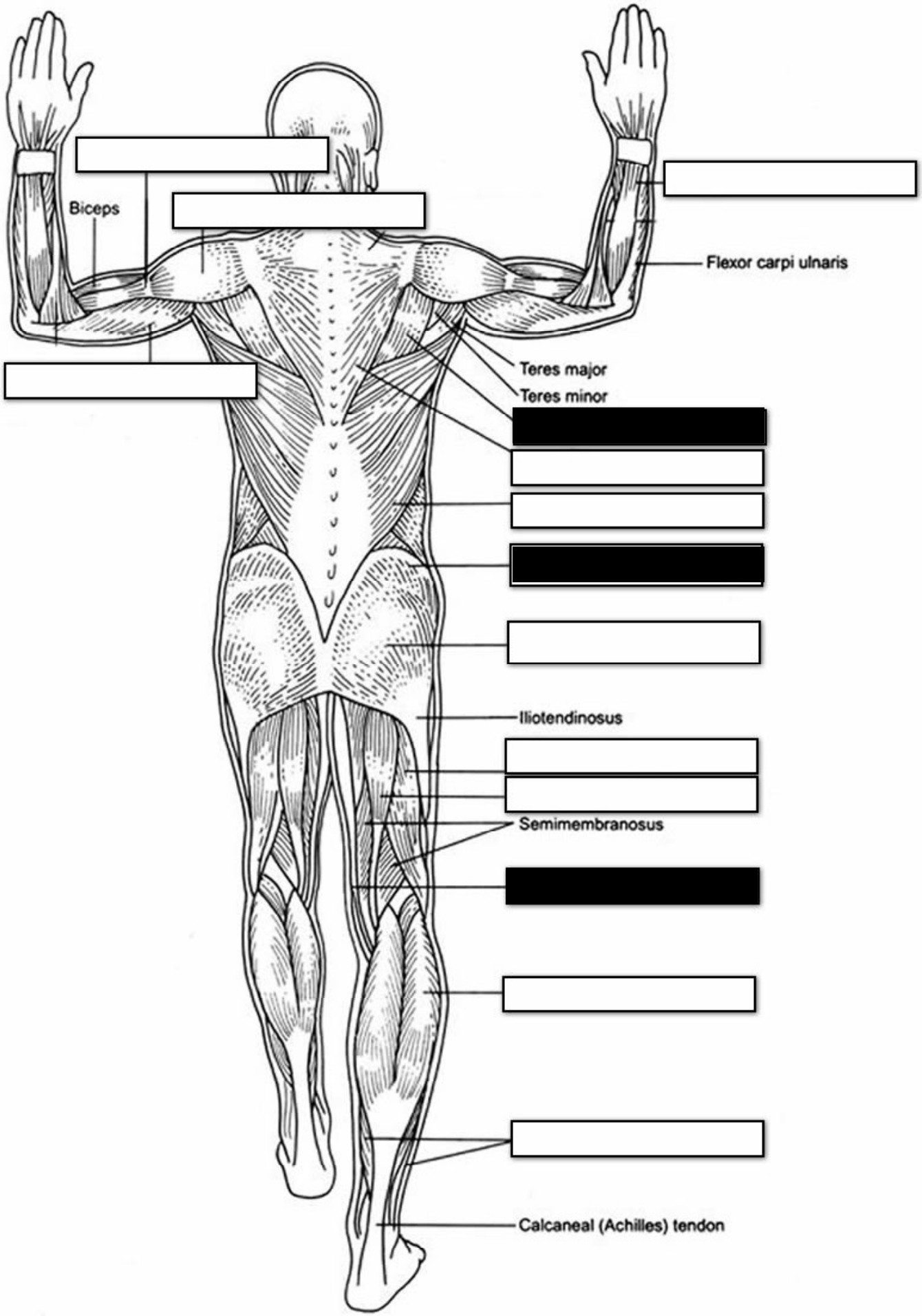
Biceps
Flexor carpi ulnaris
Teres major
Teres minor
Iliotendinosus
Semimembranosus
Calcaneal (Achilles) tendon

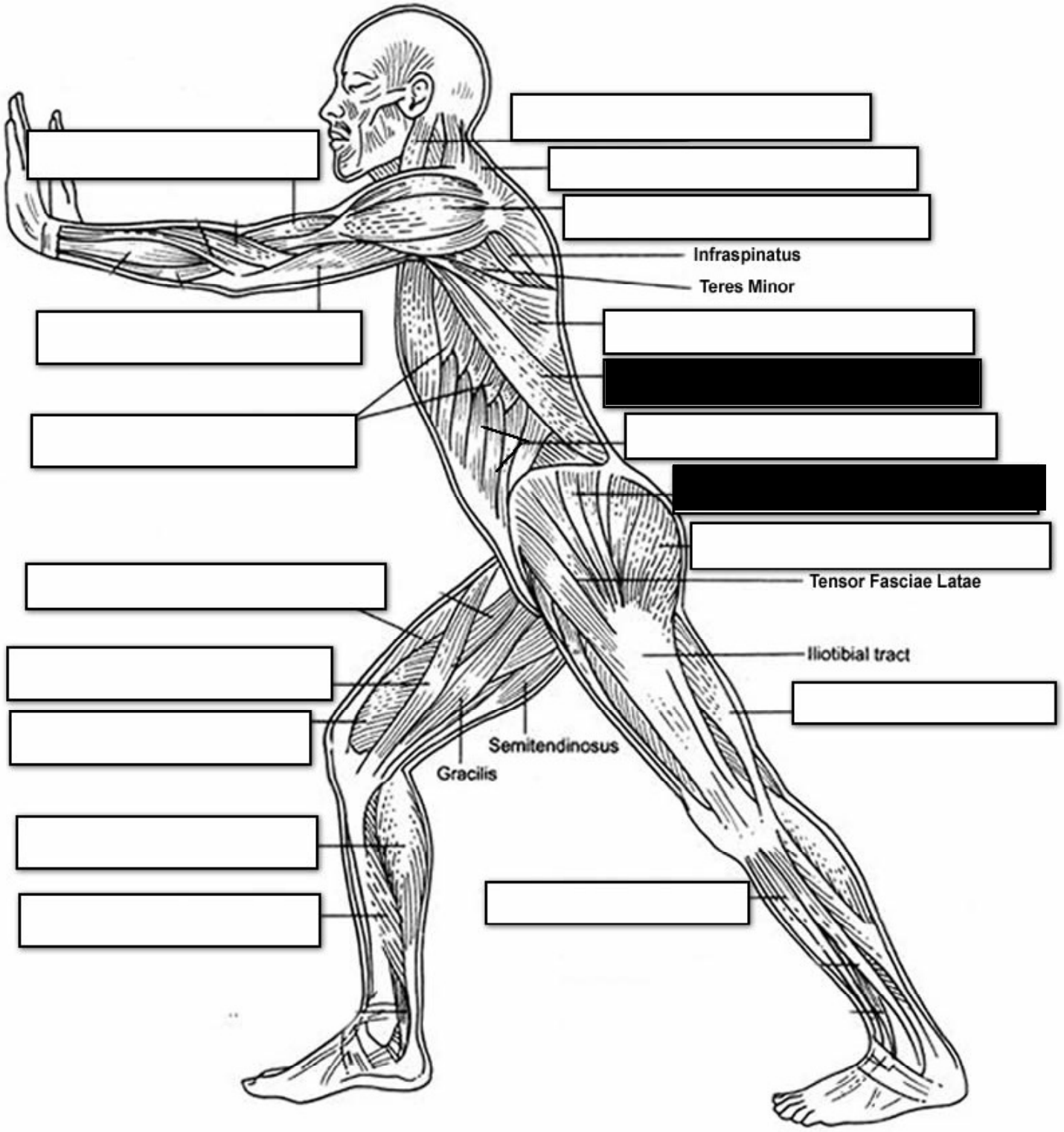
Infraspinatus
Teres Minor
Tensor Fasciae Latae
Iliotibial tract
Semitendinosus
Gracilis

Muscle Identification Activity

Name: _____ Period:_____ Date: _____

Directions: Identify and label the following muscles

A. _____

C. _____

D. _____

G. _____

H. _____

I. _____

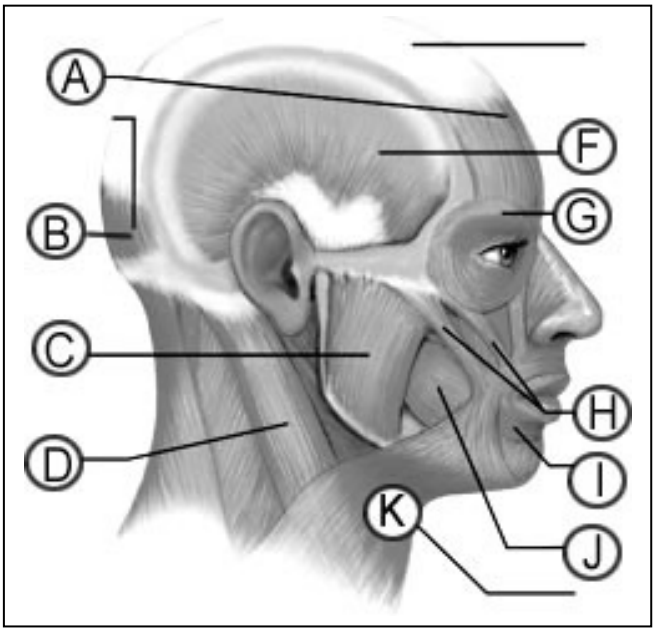

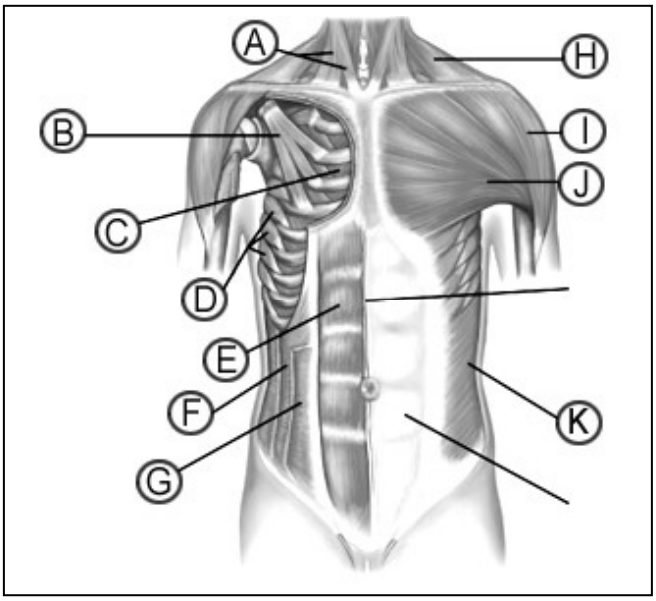

On the picture, circle where the *orbicularis oris* is located.

A. _____

C. _____

D. _____

E. _____

F. _____

G. _____

H. _____

I. _____

J. _____

K. _____

A. _____

B. _____

C. _____

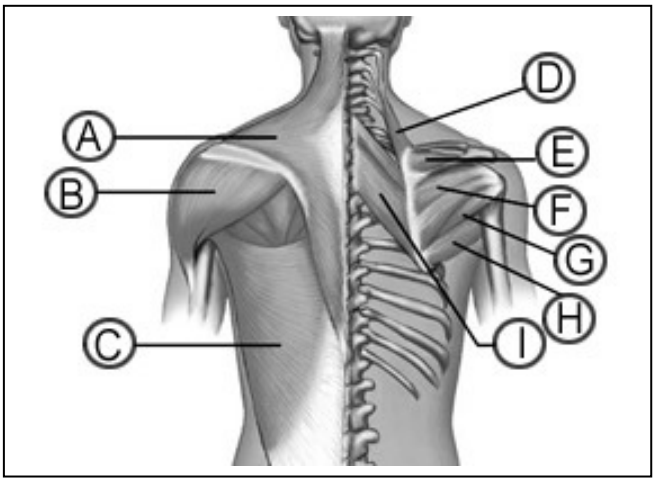

A. _____

C. _____

D. _____

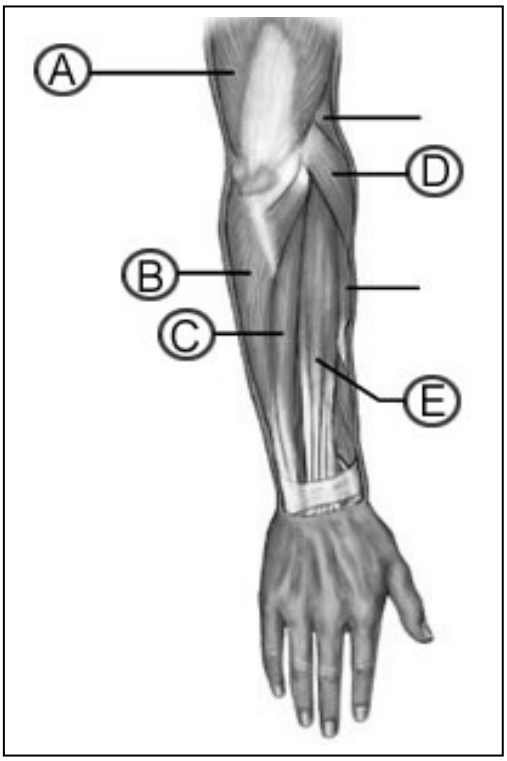

B. _____

C. _____

D. _____

G. _____

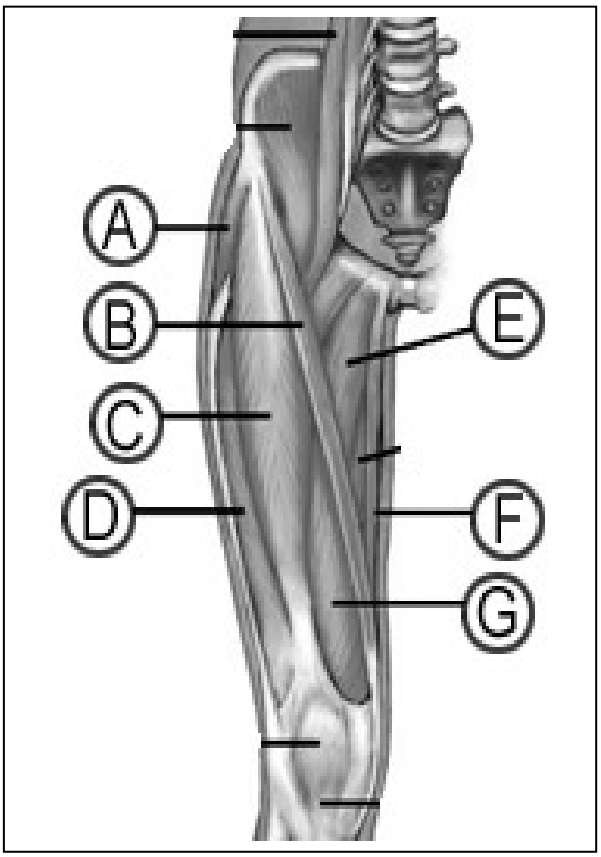

Describe where the vastus intermedius is located.

A. _____

E. _____

F. _____

G. _____

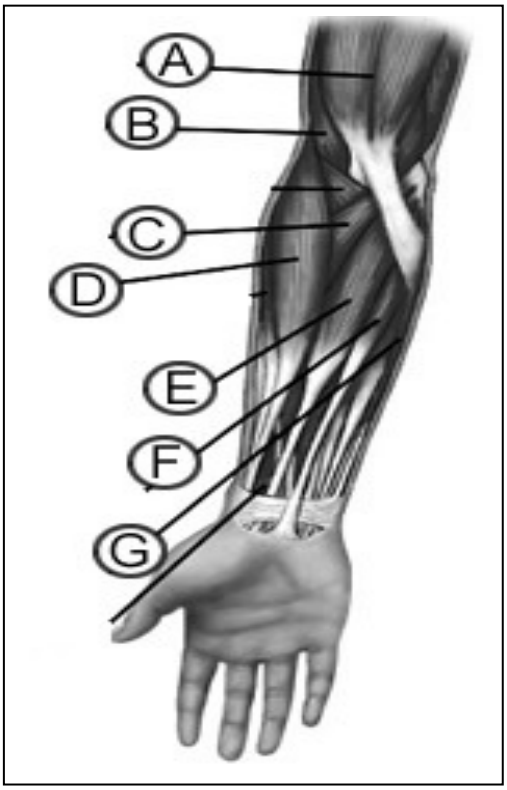

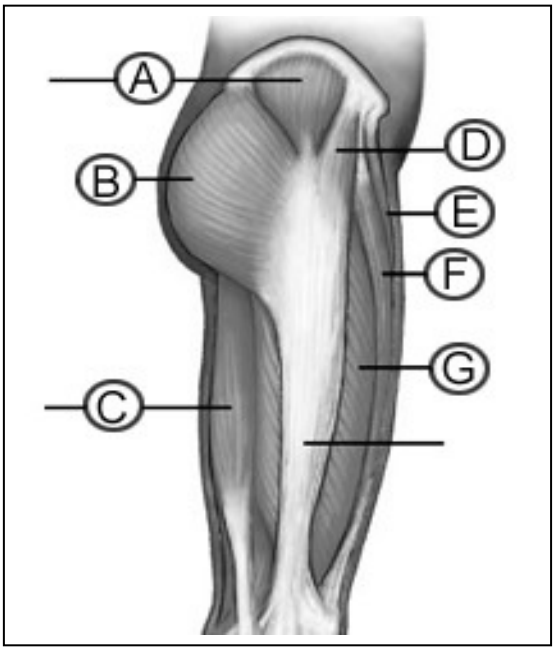

B. _____

C. _____

F. _____

G. _____

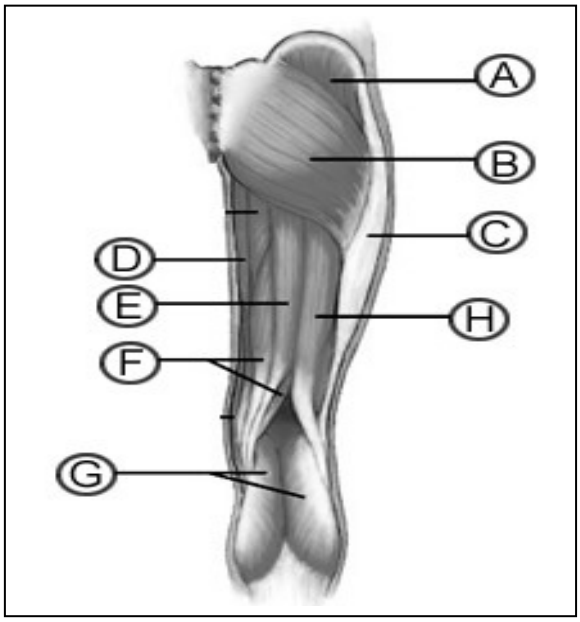

B. _____

E. _____

F. _____

G. _____

H. _____

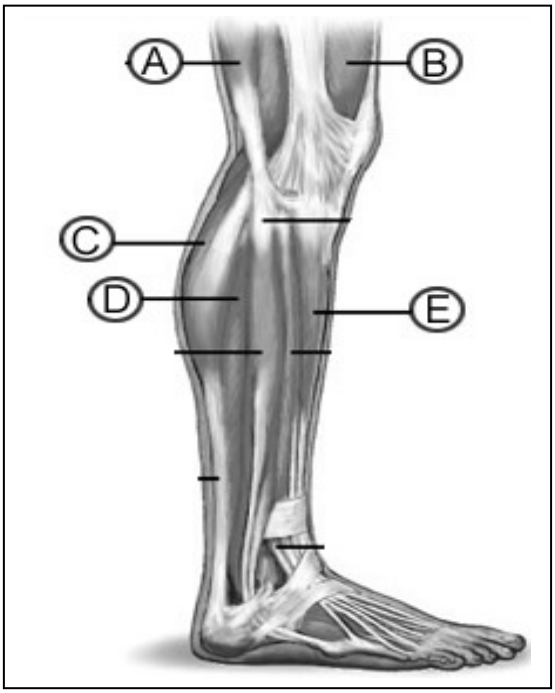

A. _____

B. _____

C. _____

D. _____

E. _____

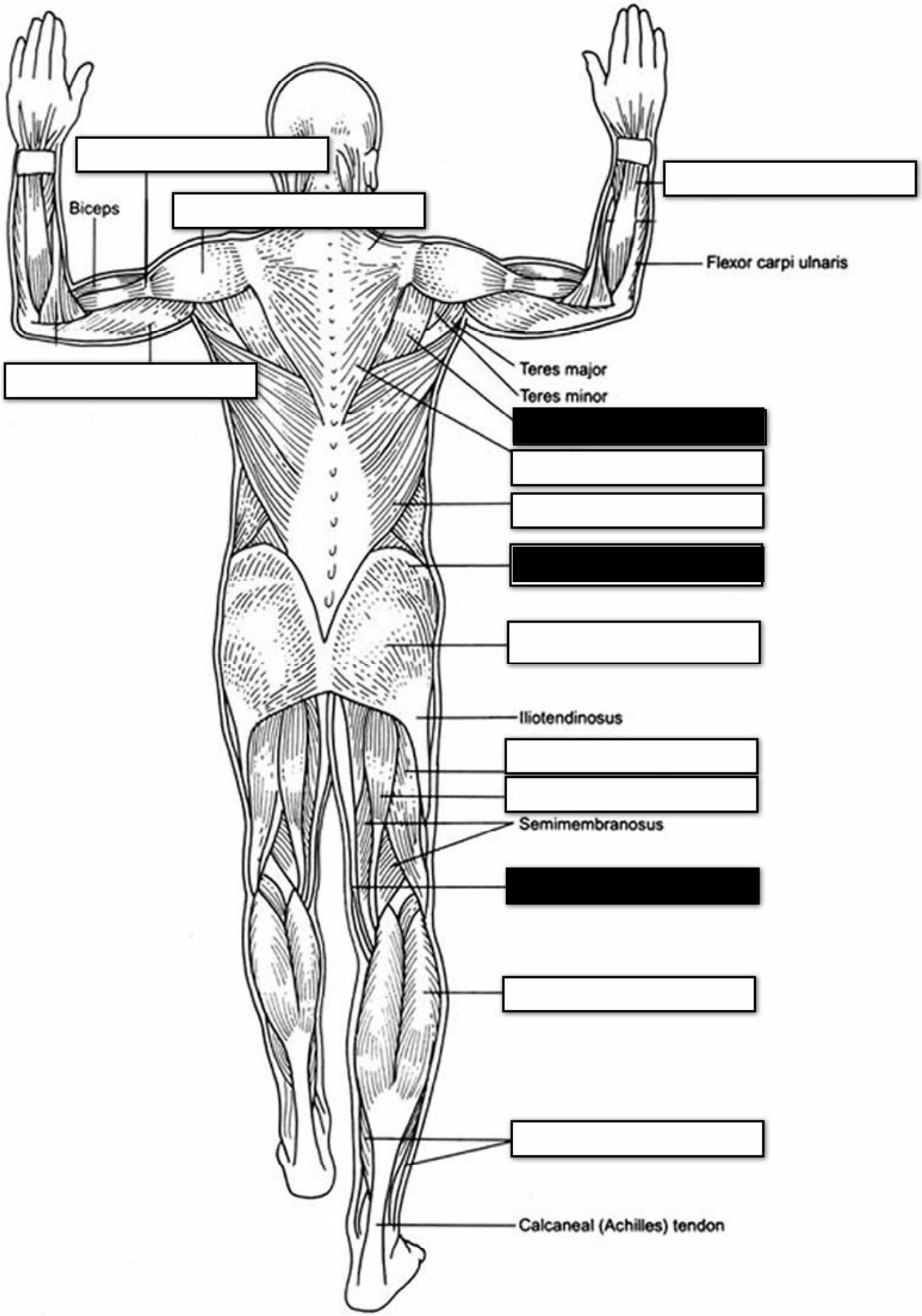
Biceps
Flexor carpi ulnaris
Teres major
Teres minor
Iliotendinosus
Semimembranosus
Calcaneal (Achilles) tendon

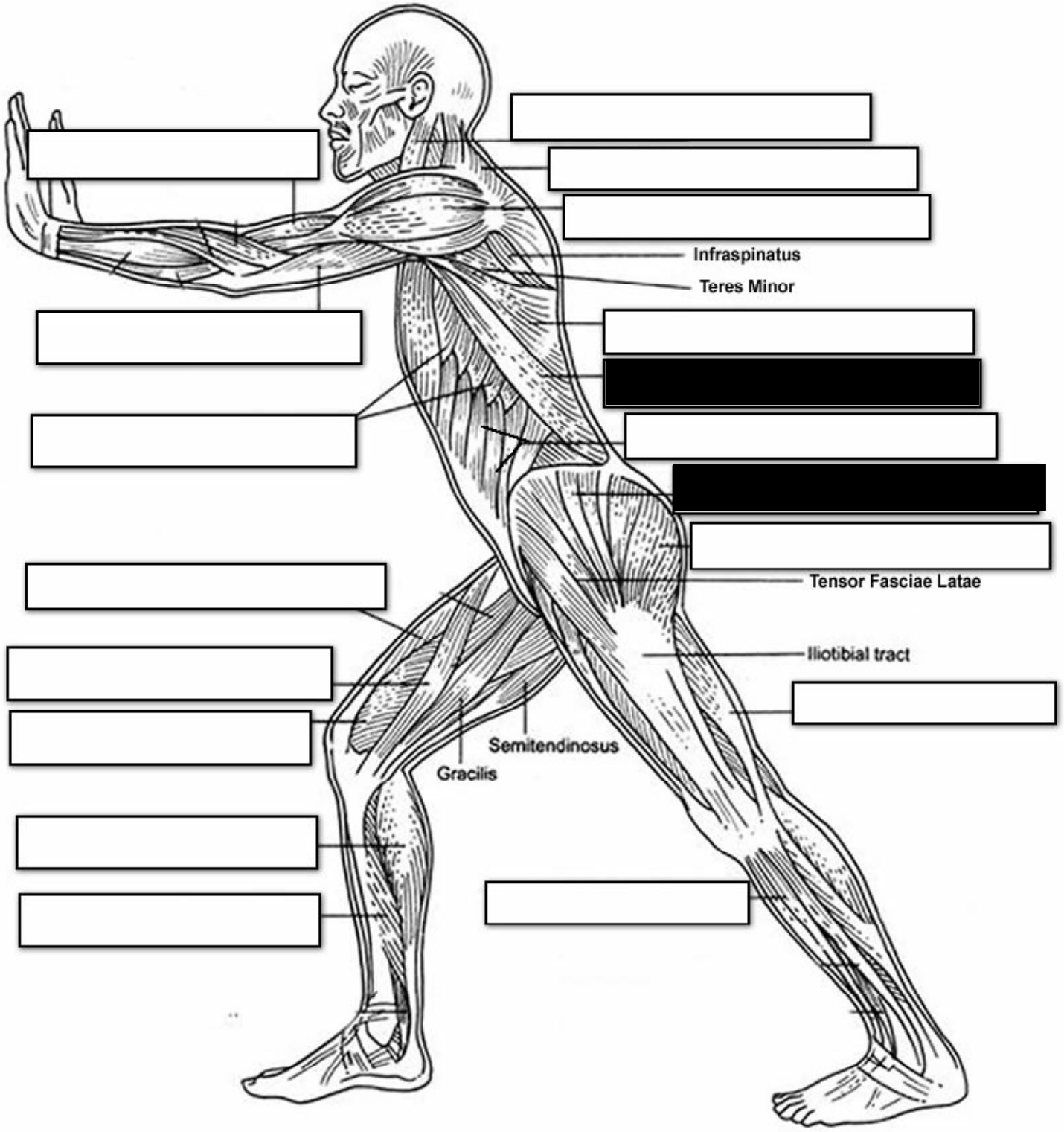
Infraspinatus
Teres Minor
Tensor Fasciae Latae
Iliotibial tract
Semitendinosus
Gracilis

Muscle Identification Activity

Name: _____ Period:_____ Date: _____

Directions: Identify and label the following muscles

A. _____

C. _____

D. _____

G. _____

H. _____

I. _____

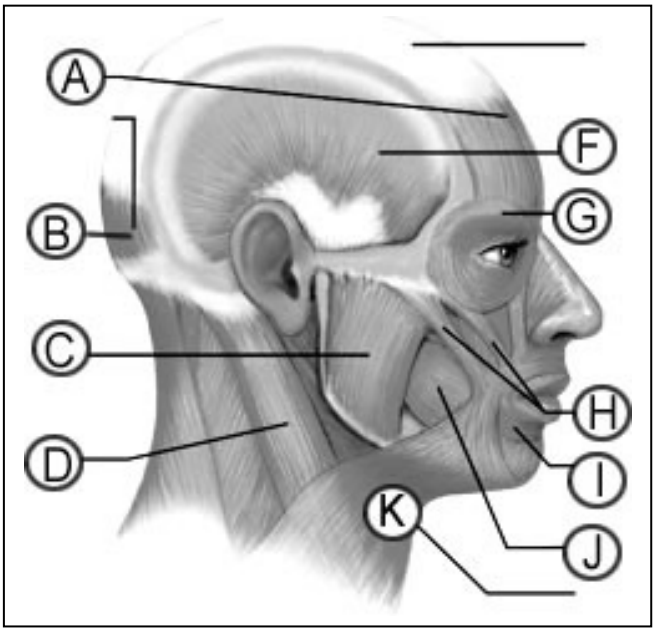

On the picture, circle where the *orbicularis oris* is located.

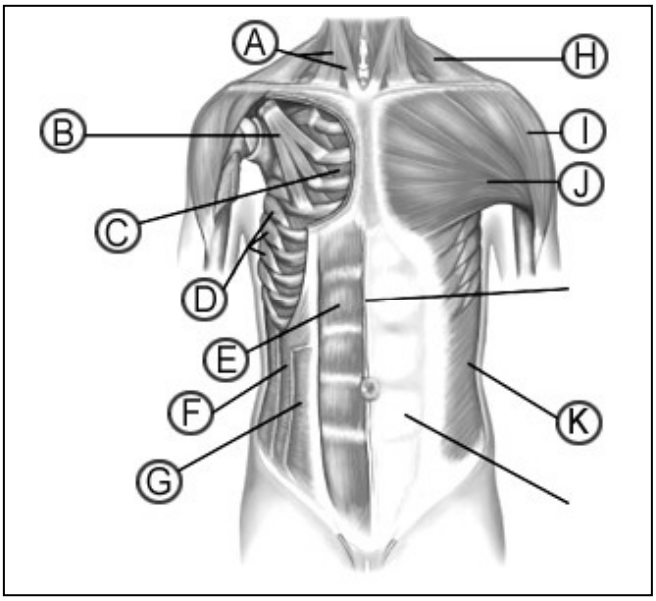

A. _____

C. _____

D. _____

E. _____

F. _____

G. _____

H. _____

I. _____

J. _____

K. _____

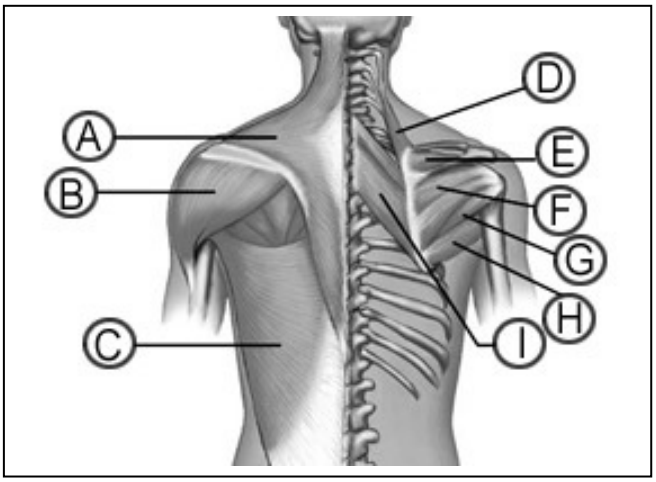

A. _____

B. _____

C. _____

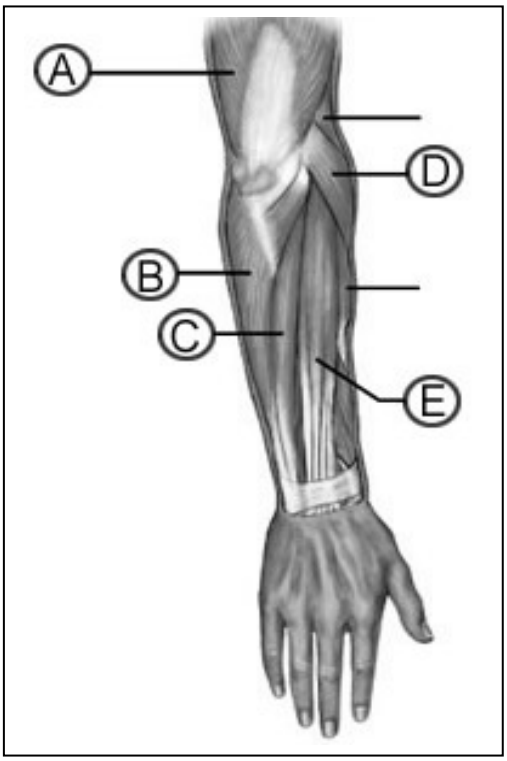

A. _____

C. _____

D. _____

B. _____

C. _____

D. _____

G. _____

Describe where the vastus intermedius is located.

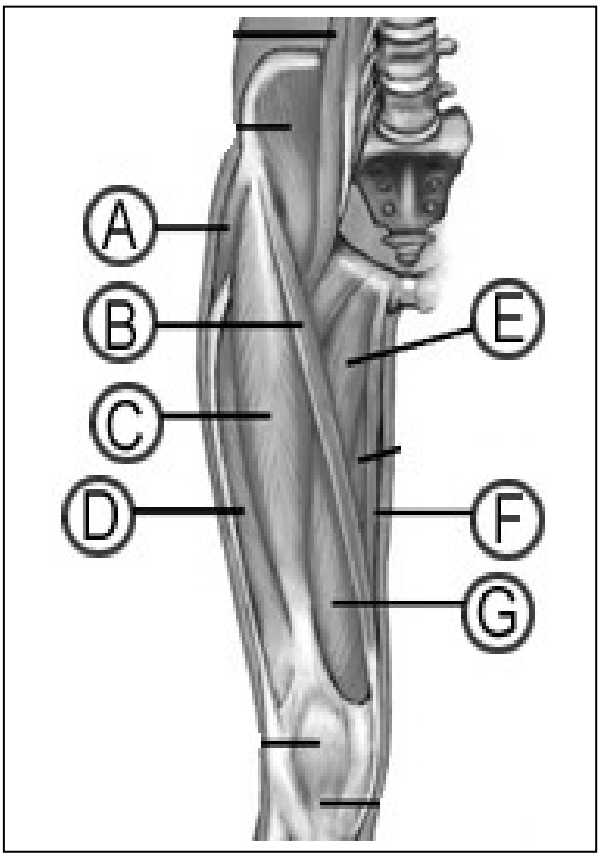

A. _____

E. _____

F. _____

G. _____

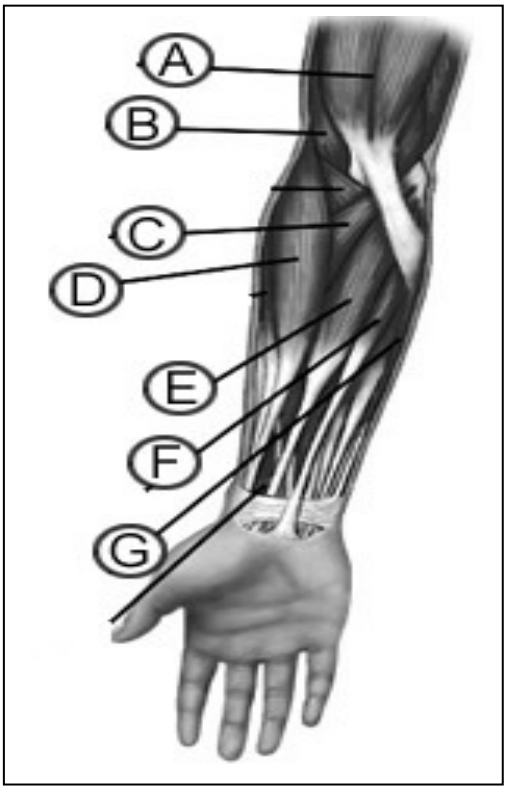

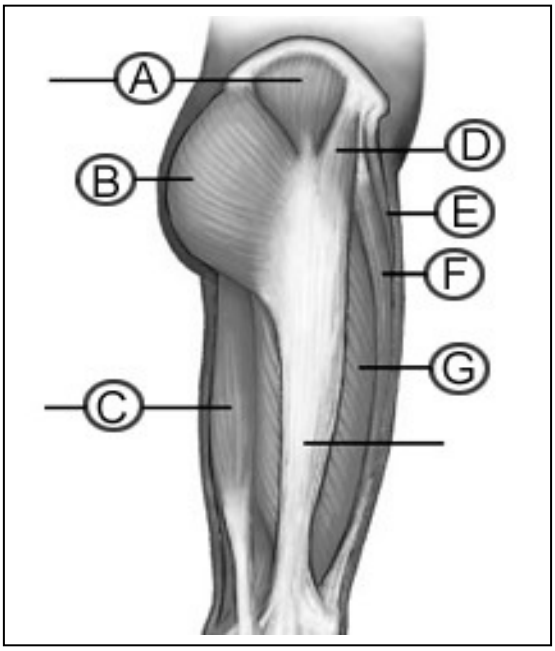

B. _____

C. _____

F. _____

G. _____

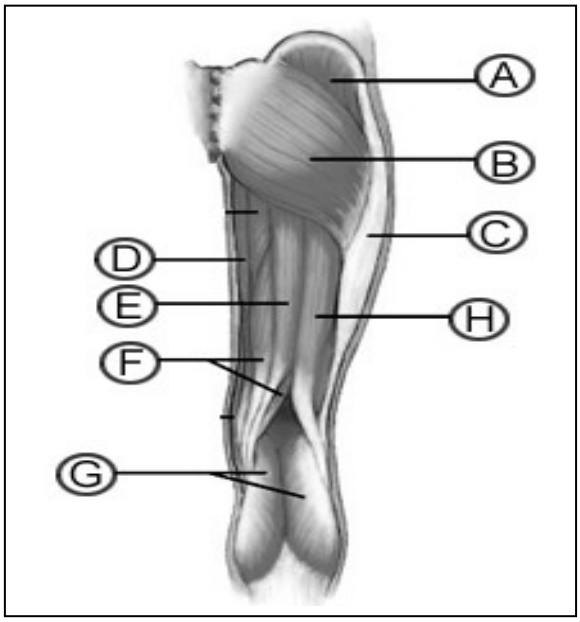

B. _____

E. _____

F. _____

G. _____

H. _____

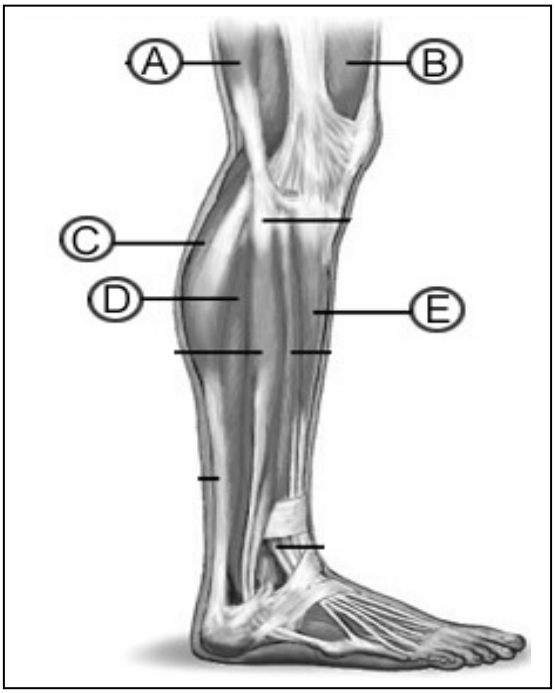

A. _____

B. _____

C. _____

D. _____

E. _____

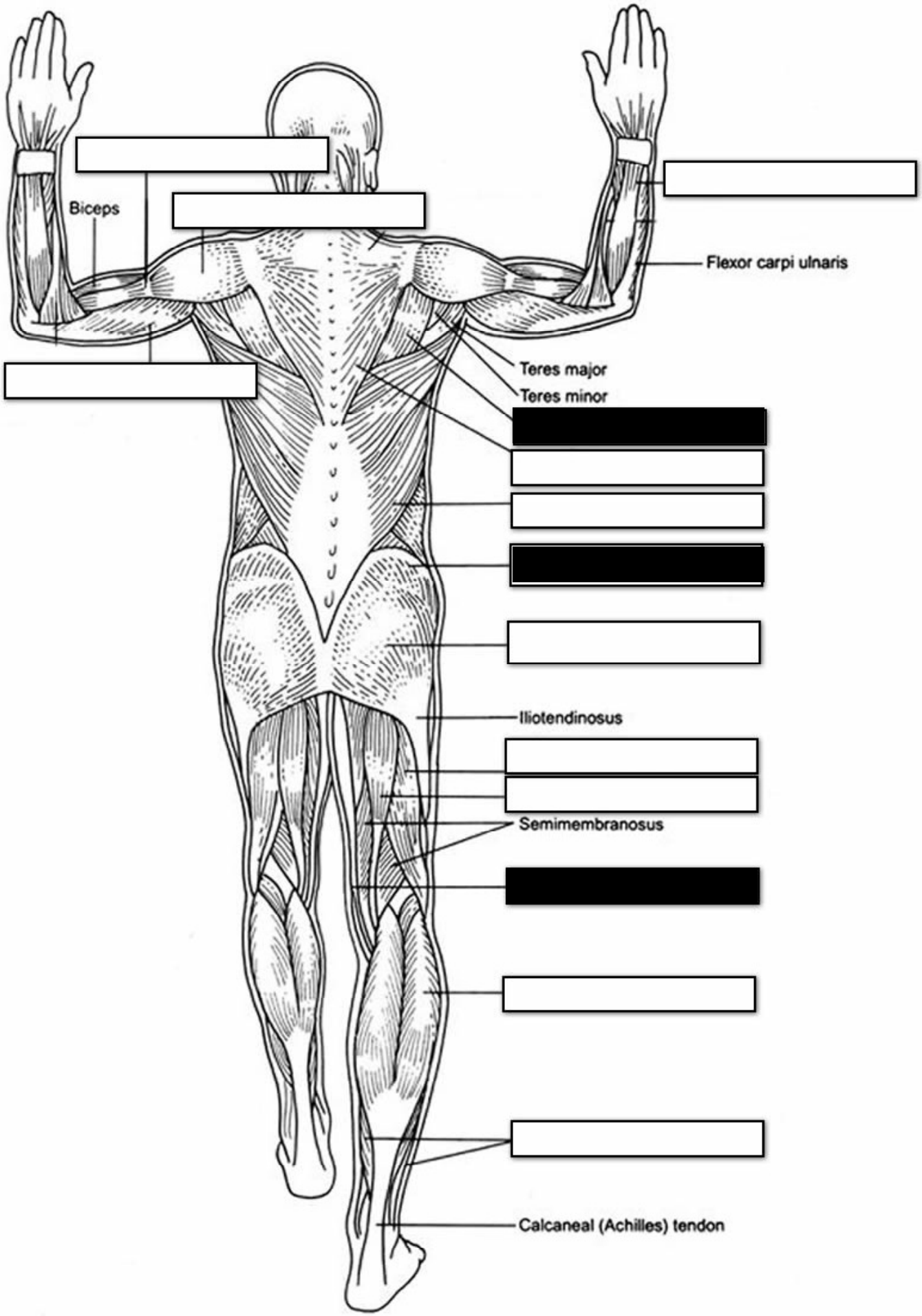
Biceps
Flexor carpi ulnaris
Teres major
Teres minor
Iliotendinosus
Semimembranosus
Calcaneal (Achilles) tendon

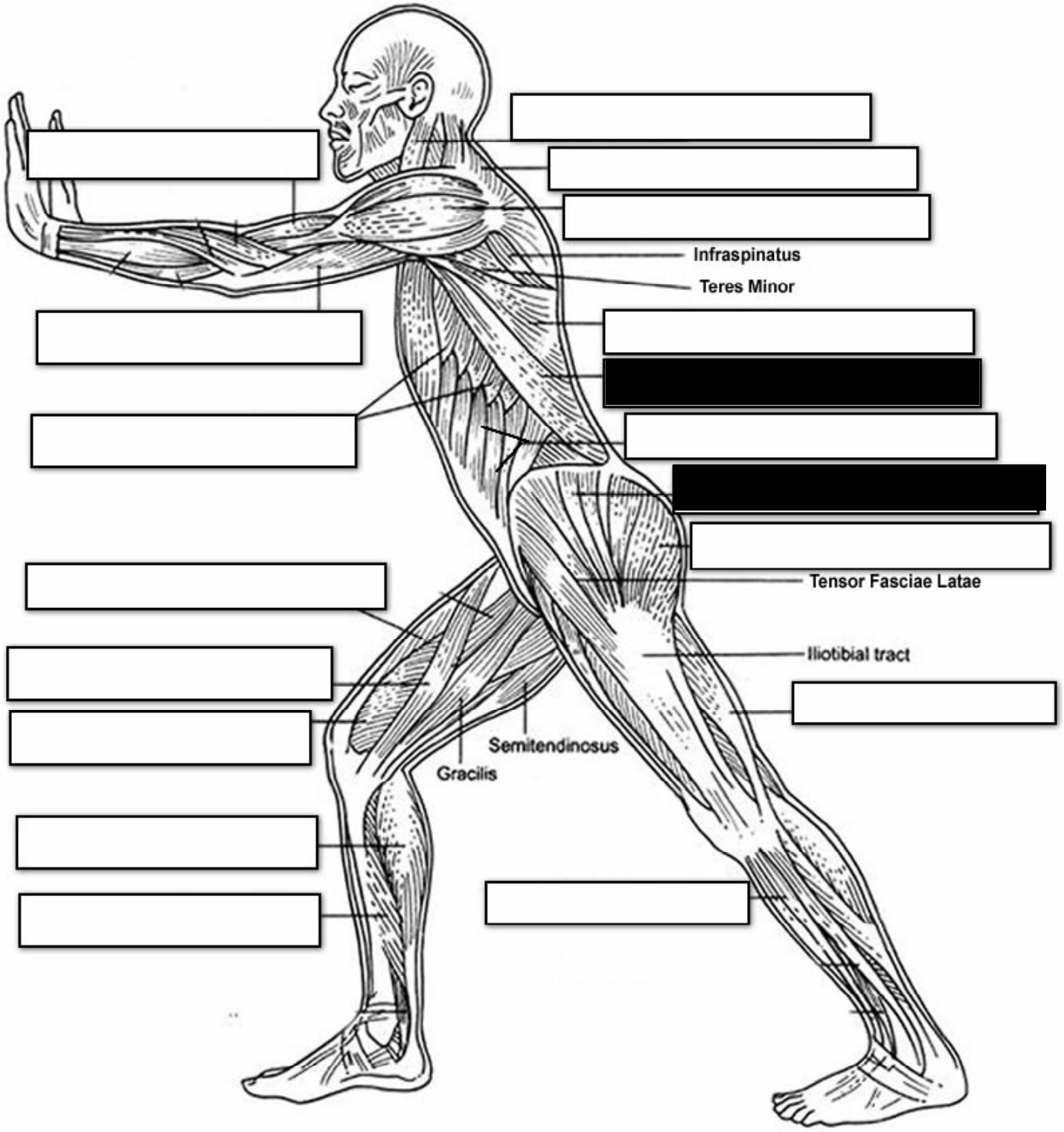
Infraspinatus
Teres Minor
Tensor Fasciae Latae
Iliotibial tract
Semitendinosus
Gracilis

Muscle Identification Activity

Name: _____ Period:_____ Date: _____

Directions: Identify and label the following muscles

A. _____

C. _____

D. _____

G. _____

H. _____

I. _____

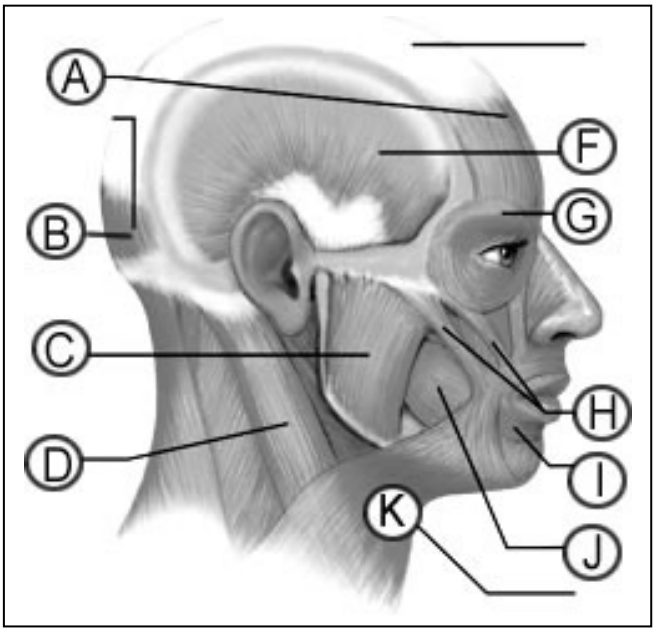

On the picture, circle where the *orbicularis oris* is located.

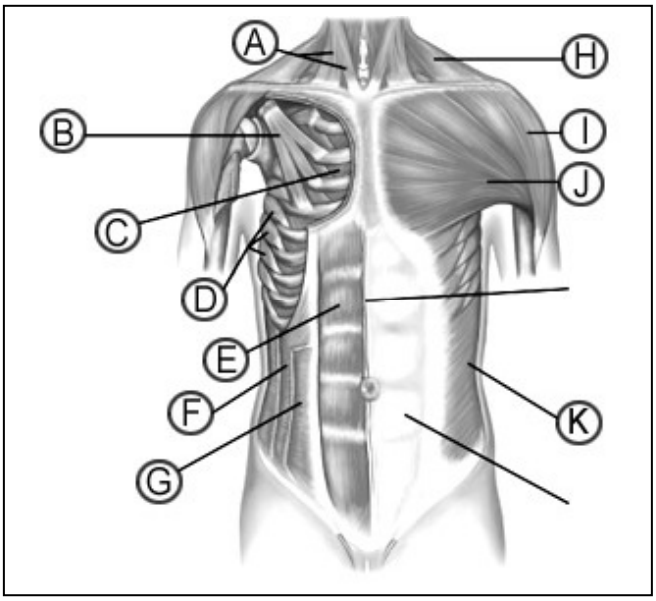

A. _____

C. _____

D. _____

E. _____

F. _____

G. _____

H. _____

I. _____

J. _____

K. _____

A. _____

B. _____

C. _____

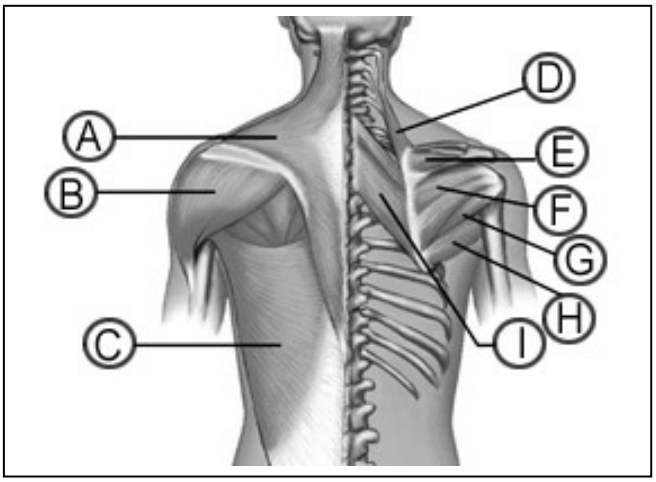

A. _____

C. _____

D. _____

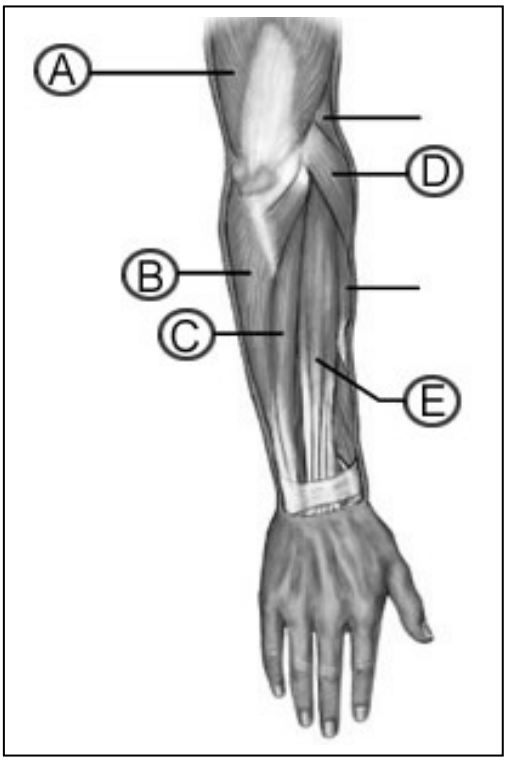

B. _____

C. _____

D. _____

G. _____

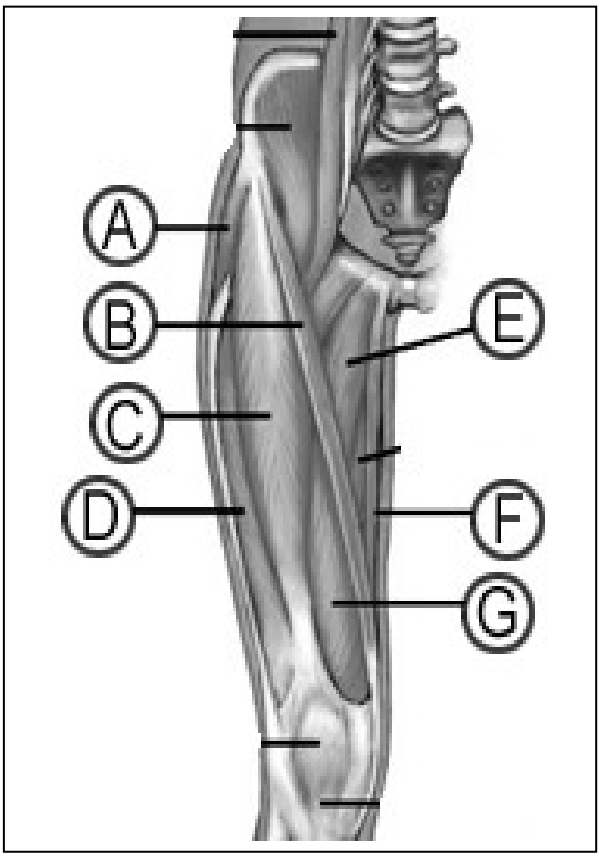

Describe where the vastus intermedius is located.

A. _____

E. _____

F. _____

G. _____

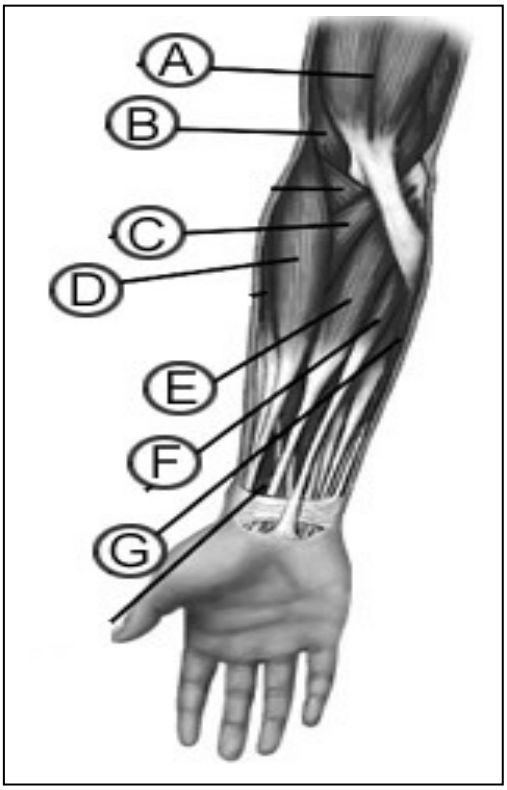

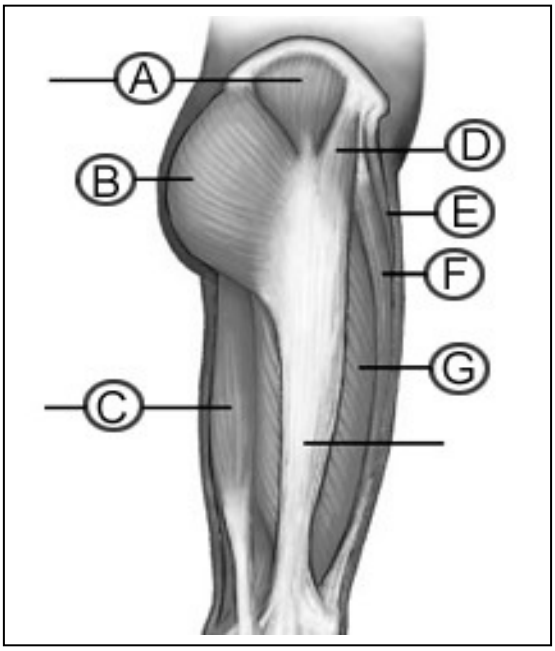

B. _____

C. _____

F. _____

G. _____

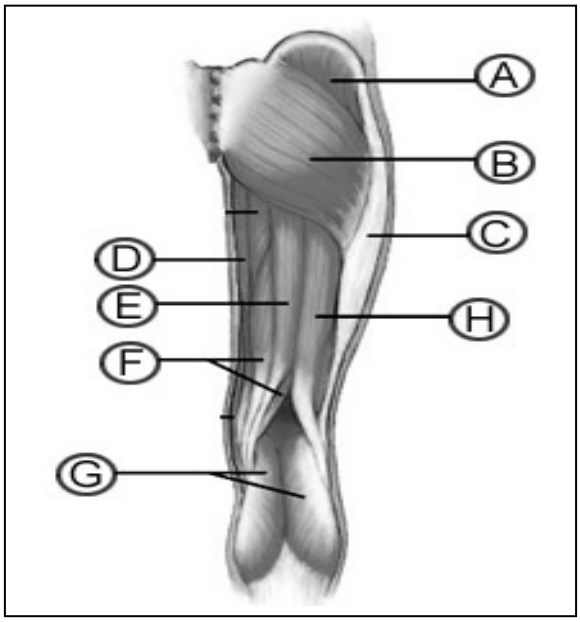

B. _____

E. _____

F. _____

G. _____

H. _____

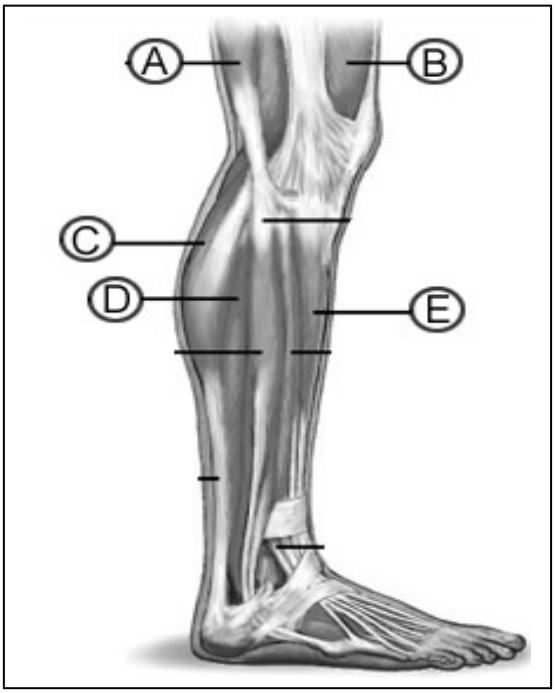

A. _____

B. _____

C. _____

D. _____

E. _____

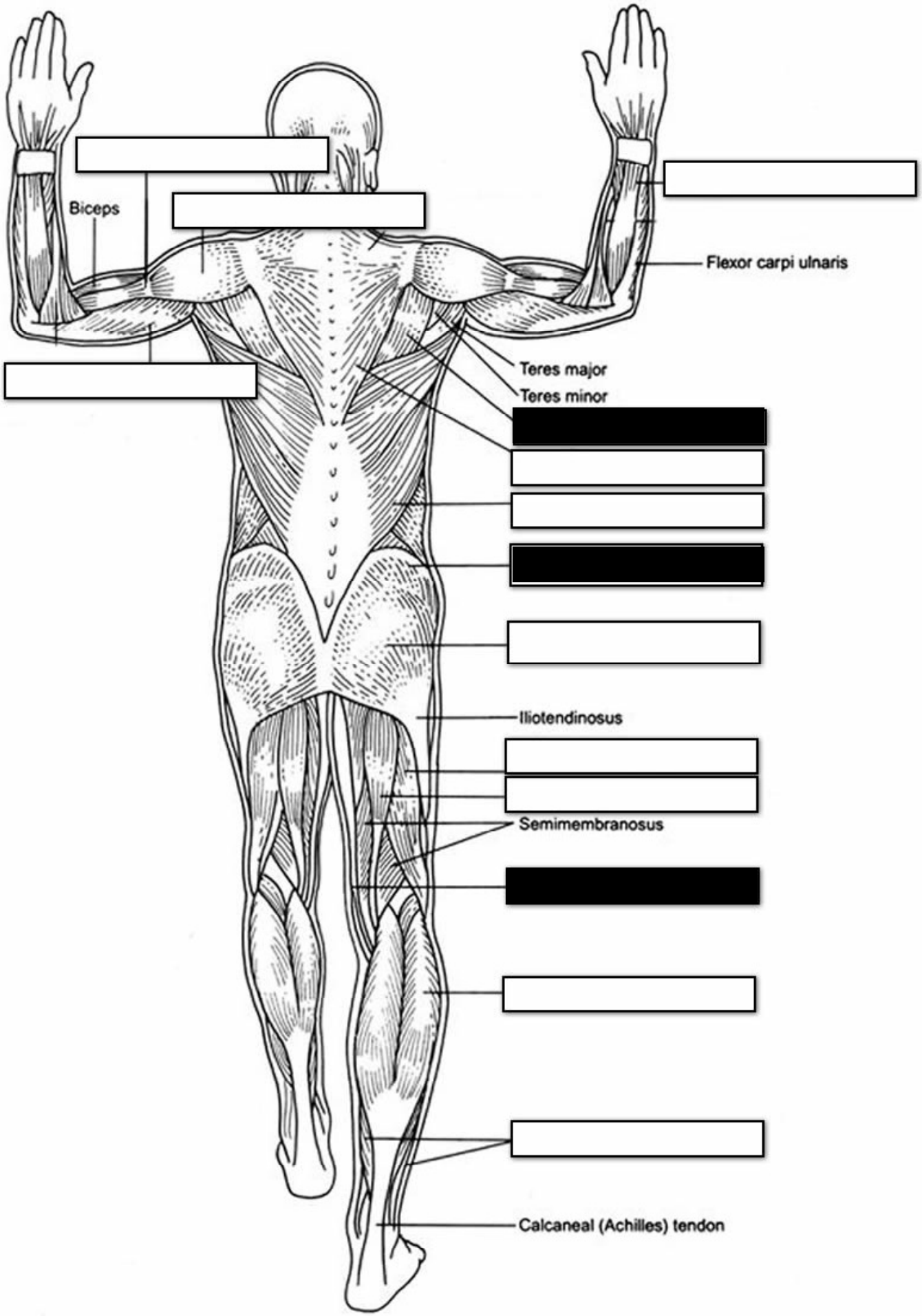
Biceps
Flexor carpi ulnaris
Teres major
Teres minor
Iliotendinosus
Semimembranosus
Calcaneal (Achilles) tendon

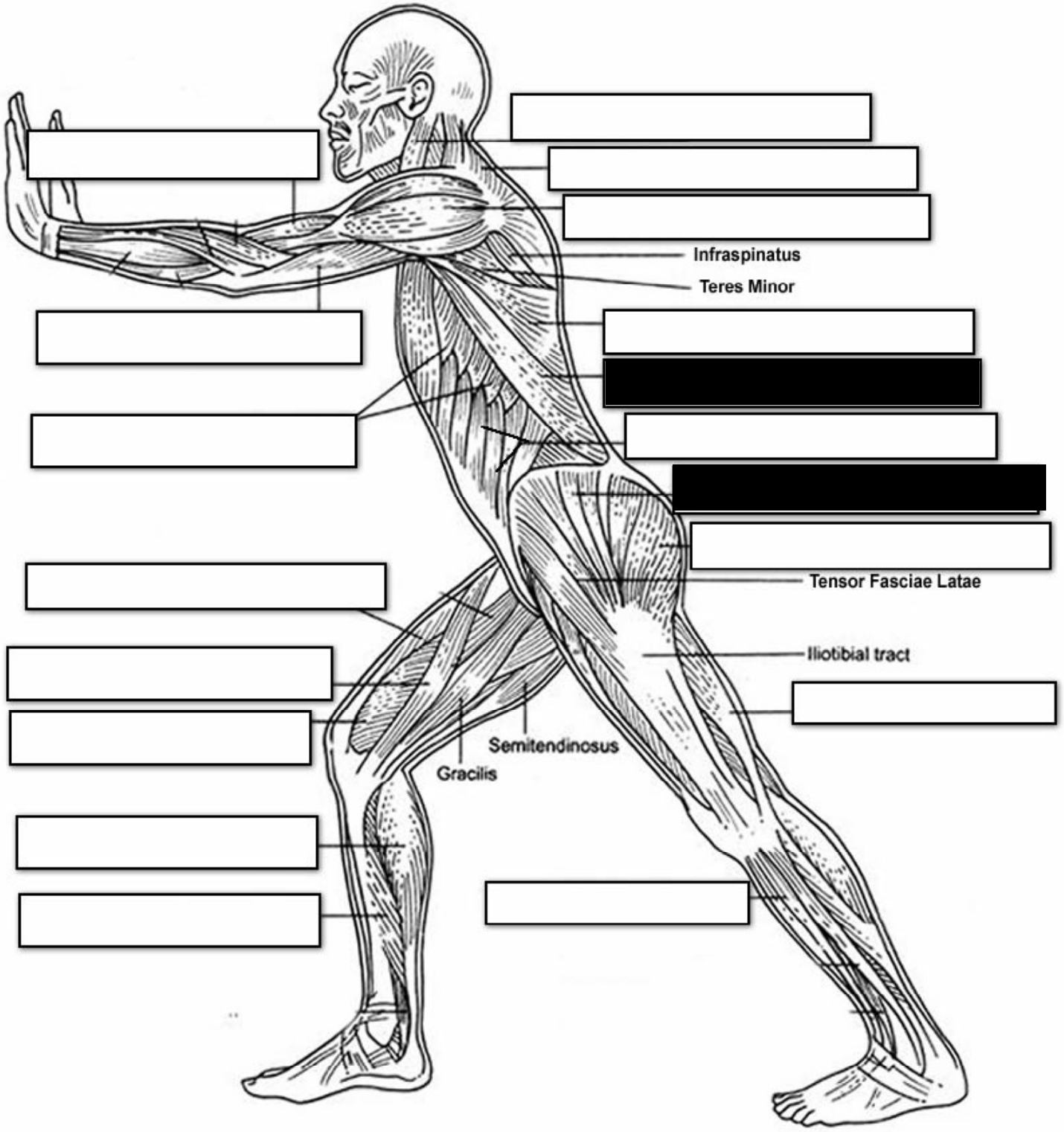
Infraspinatus
Teres Minor
Tensor Fasciae Latae
Iliotibial tract
Semitendinosus
Gracilis

Muscle Identification Activity

Name: _____ Period:_____ Date: _____

Directions: Identify and label the following muscles

A. _____

C. _____

D. _____

G. _____

H. _____

I. _____

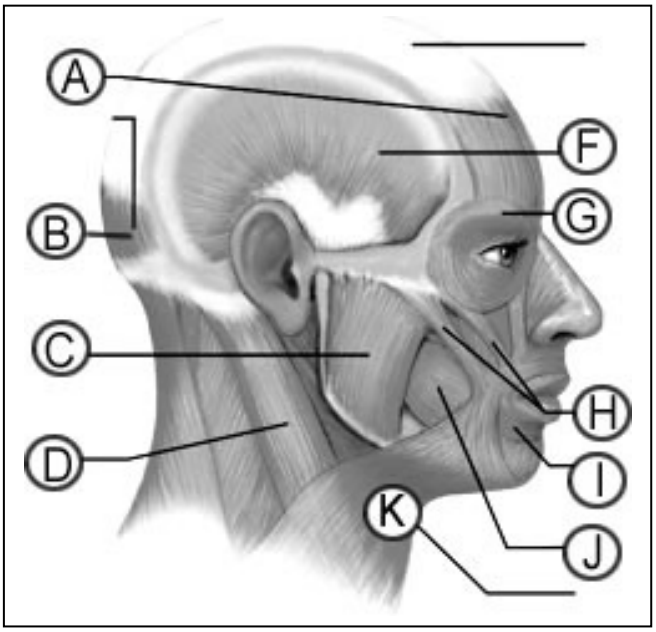

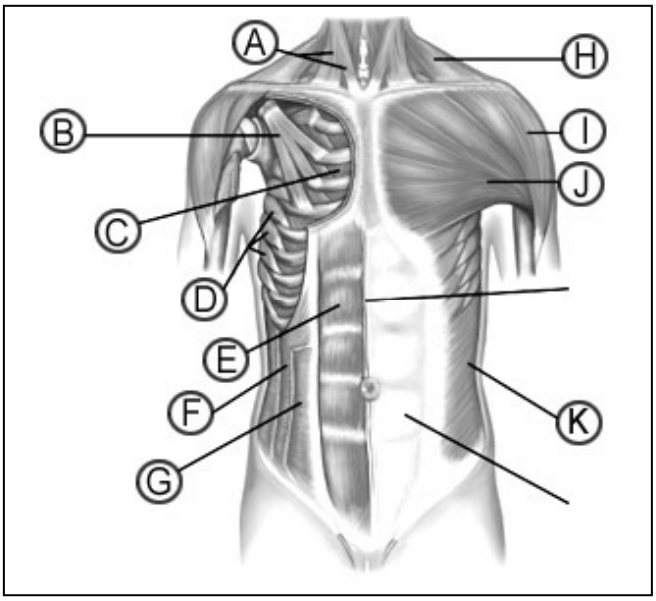

On the picture, circle where the *orbicularis oris* is located.

A. _____

C. _____

D. _____

E. _____

F. _____

G. _____

H. _____

I. _____

J. _____

K. _____

A. _____

B. _____

C. _____

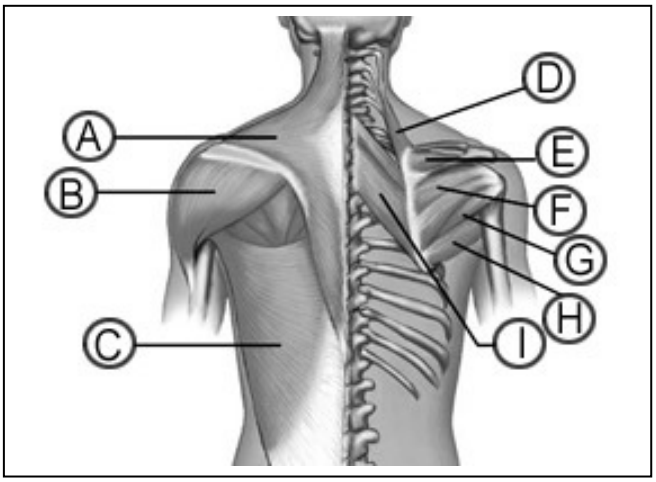

A. _____

C. _____

D. _____

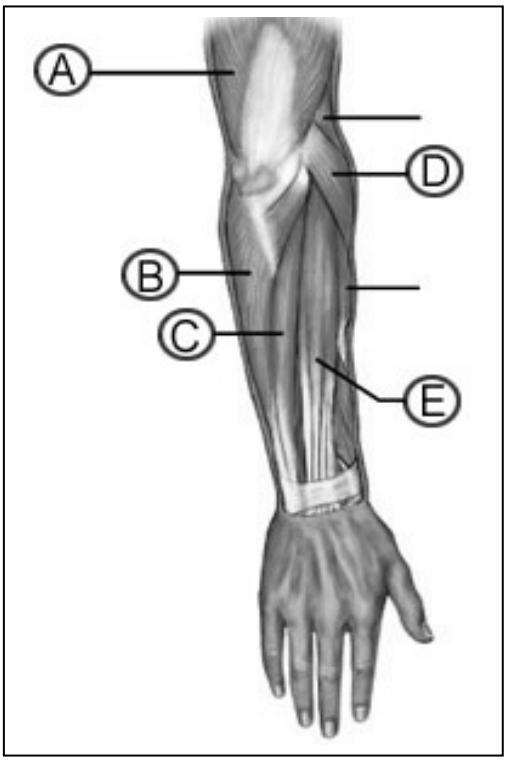

B. _____

C. _____

D. _____

G. _____

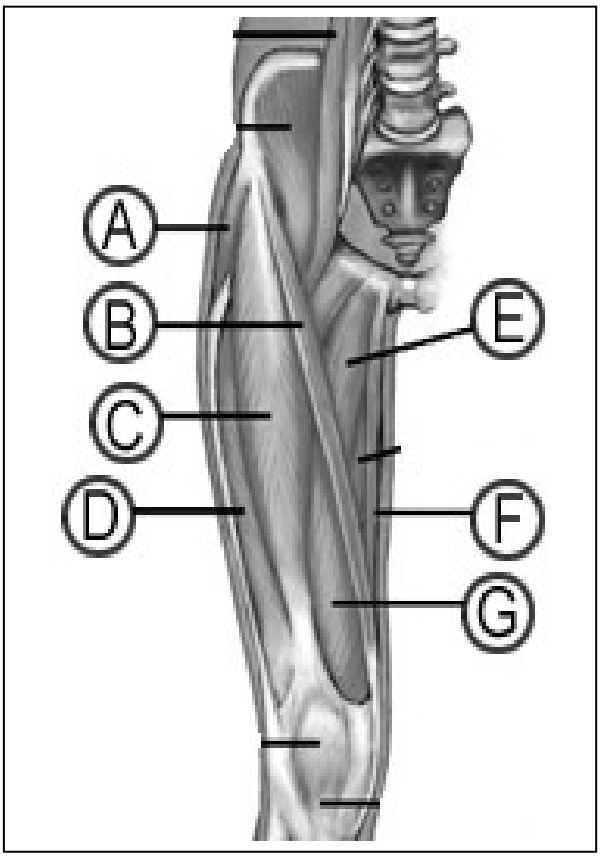

Describe where the vastus intermedius is located.

A. _____

E. _____

F. _____

G. _____

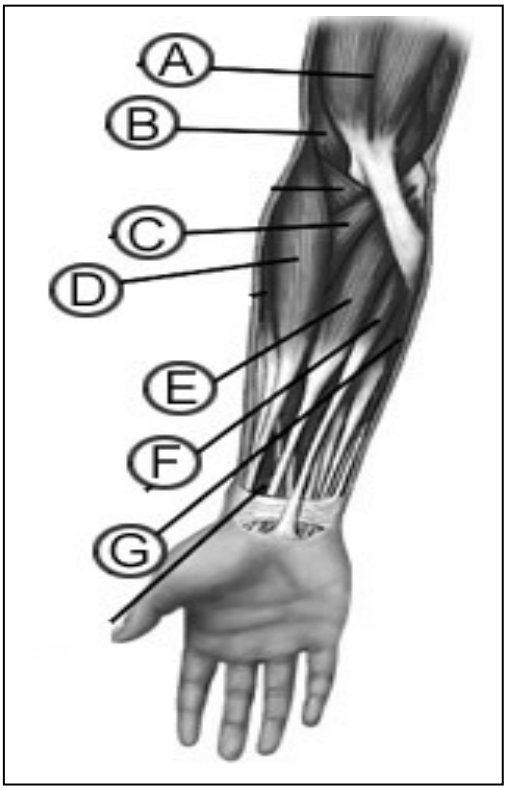

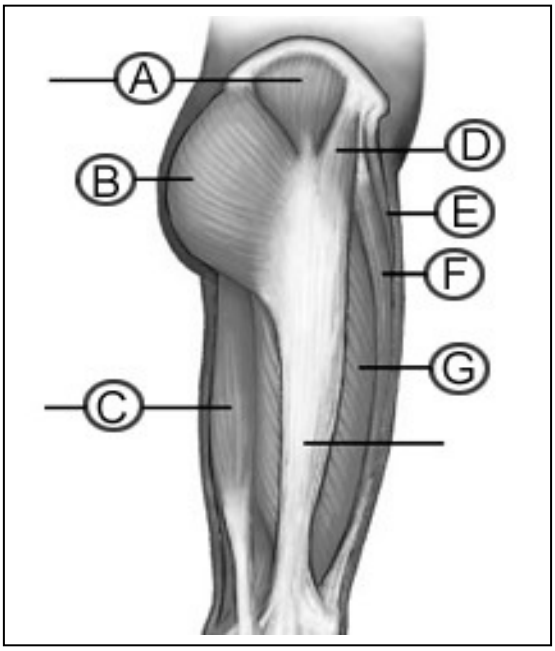

B. _____

C. _____

F. _____

G. _____

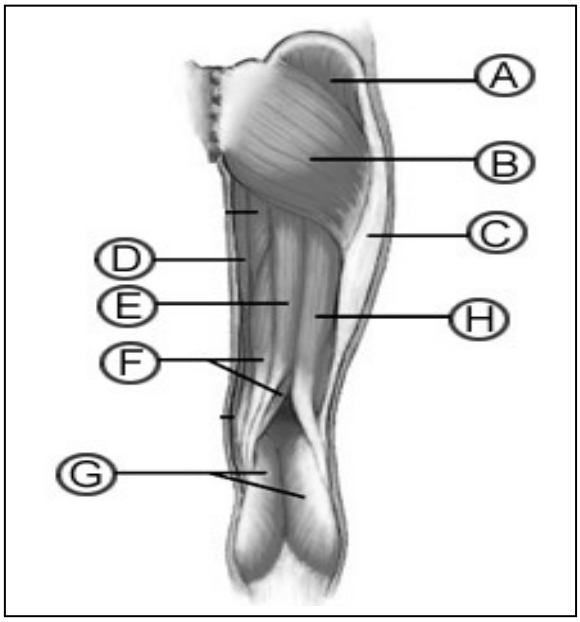

B. _____

E. _____

F. _____

G. _____

H. _____

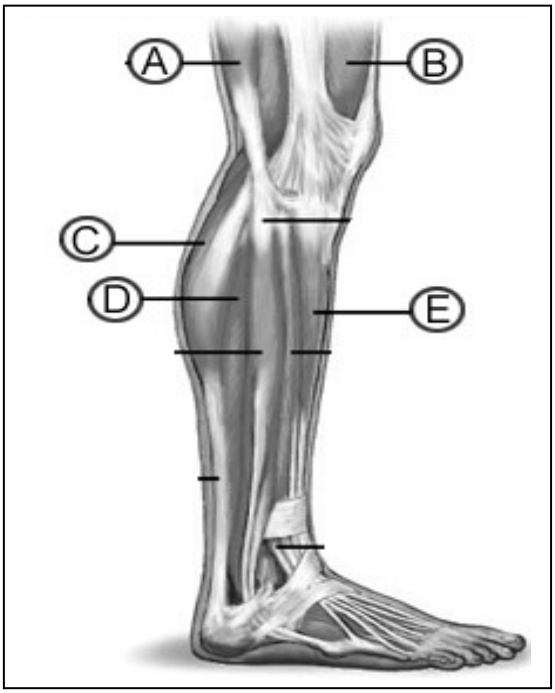

A. _____

B. _____

C. _____

D. _____

E. _____

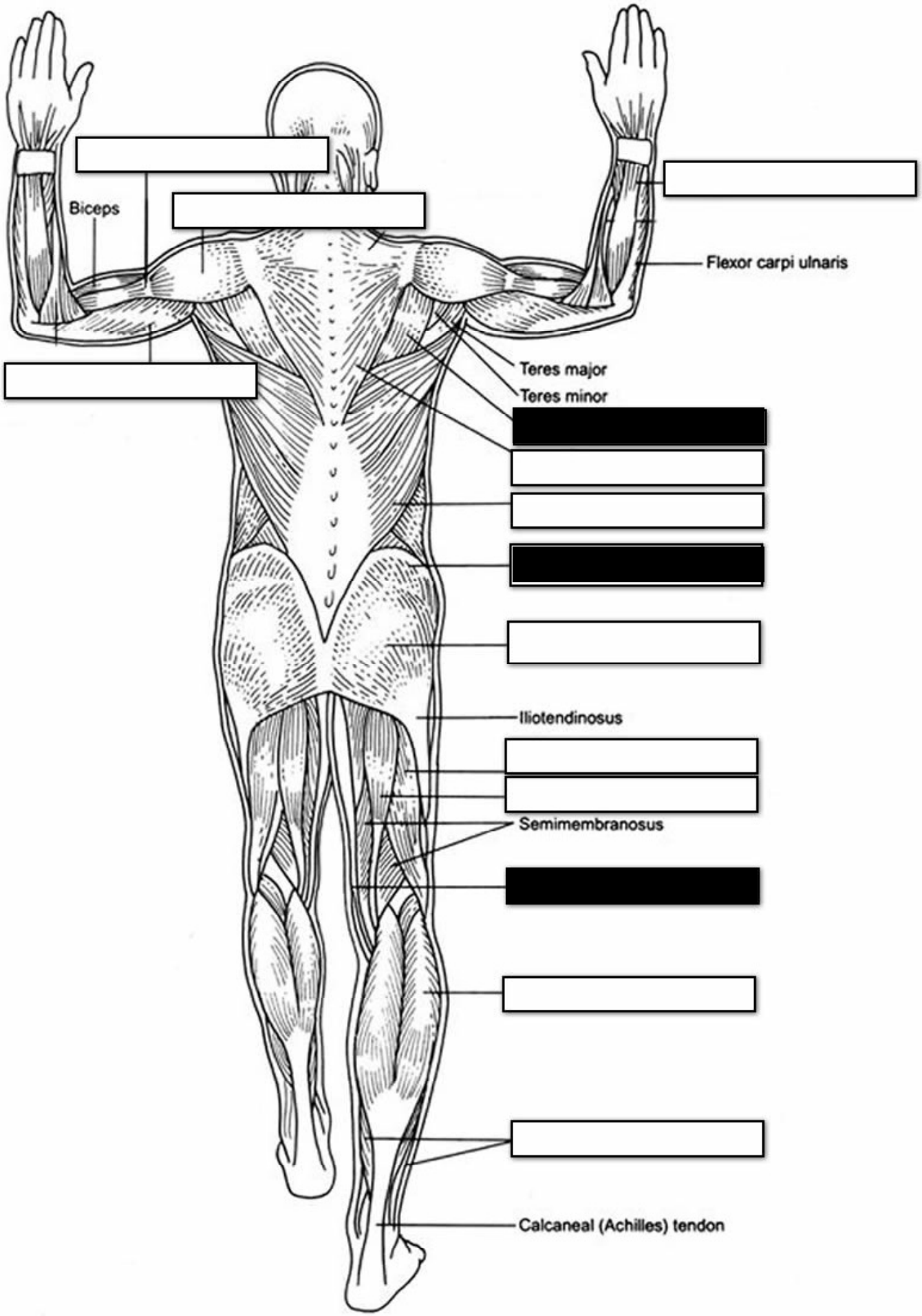
Biceps
Flexor carpi ulnaris
Teres major
Teres minor
Iliotendinosus
Semimembranosus
Calcaneal (Achilles) tendon

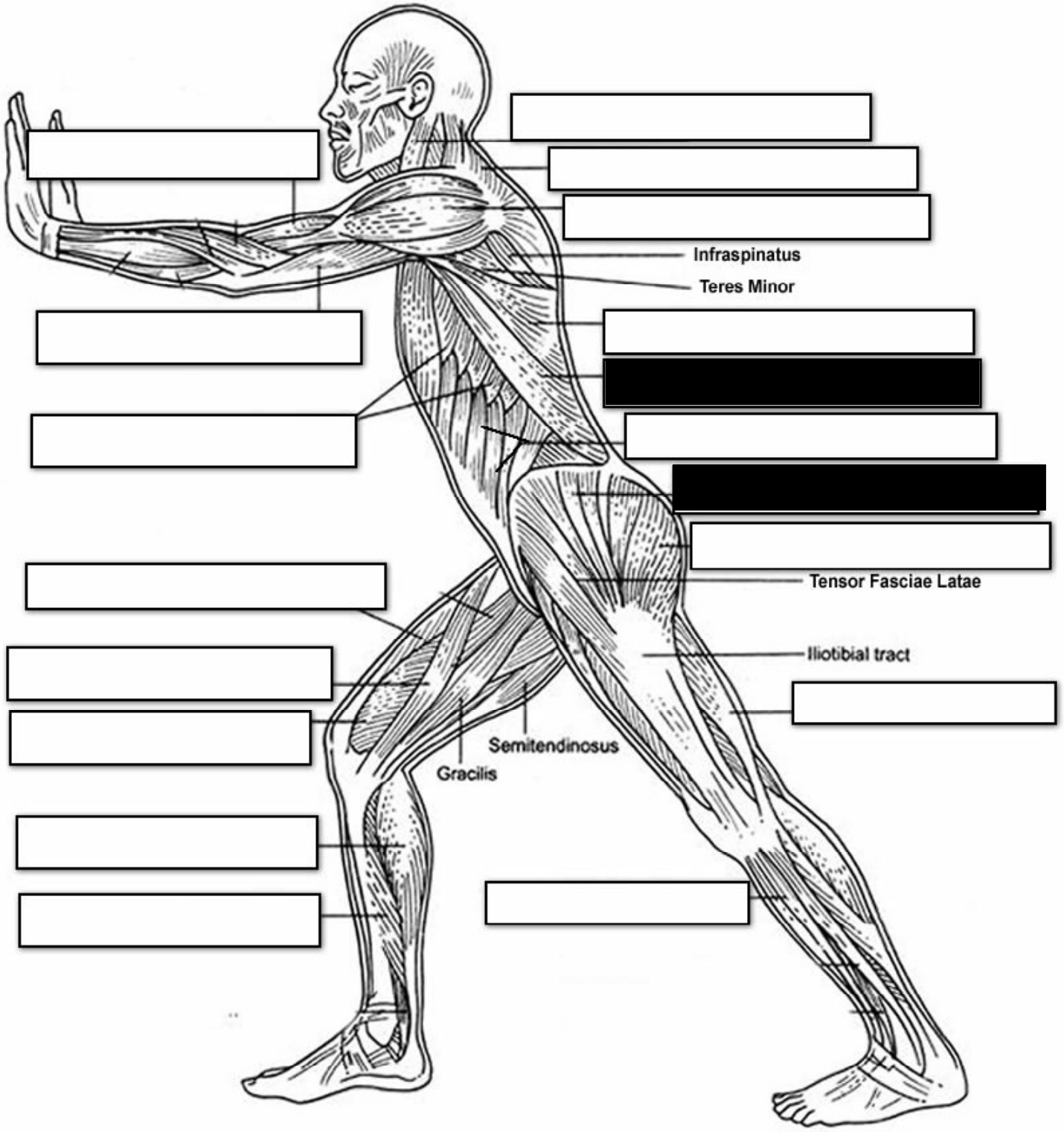
Infraspinatus
Teres Minor
Tensor Fasciae Latae
Iliotibial tract
Semitendinosus
Gracilis

Muscle Identification Activity

Name: _____ Period:_____ Date: _____

Directions: Identify and label the following muscles

A. _____

C. _____

D. _____

G. _____

H. _____

I. _____

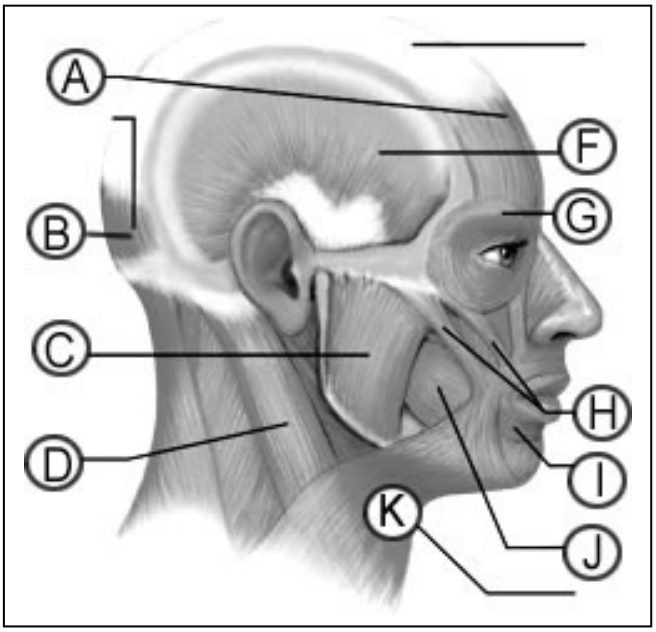

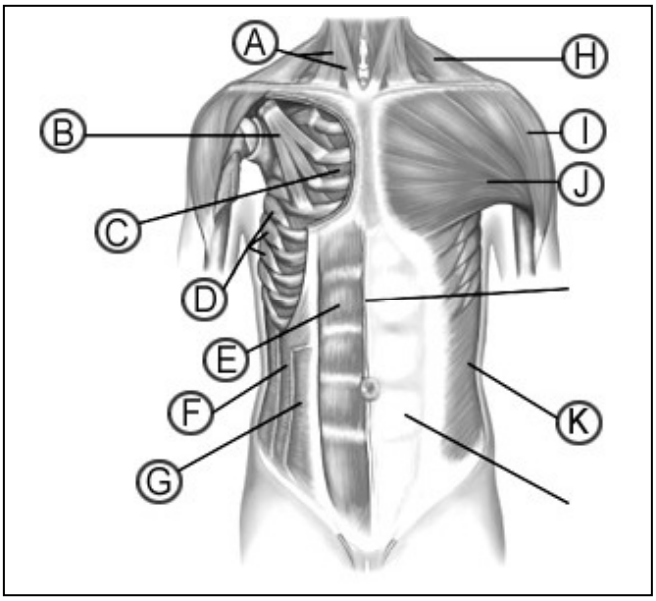

On the picture, circle where the *orbicularis oris* is located.

A. _____

C. _____

D. _____

E. _____

F. _____

G. _____

H. _____

I. _____

J. _____

K. _____

A. _____

B. _____

C. _____

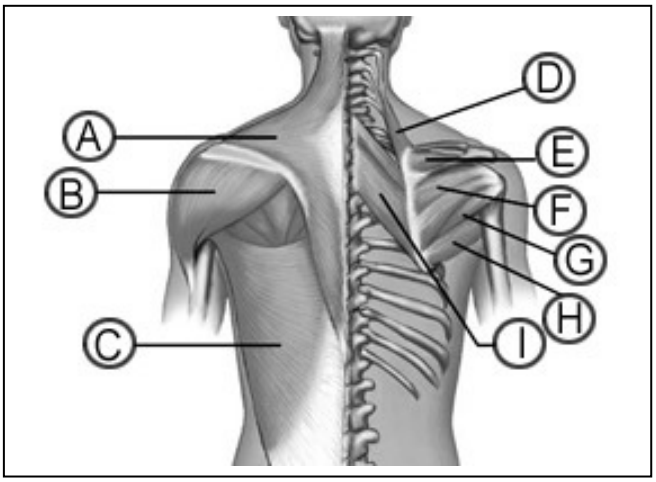

A. _____

C. _____

D. _____

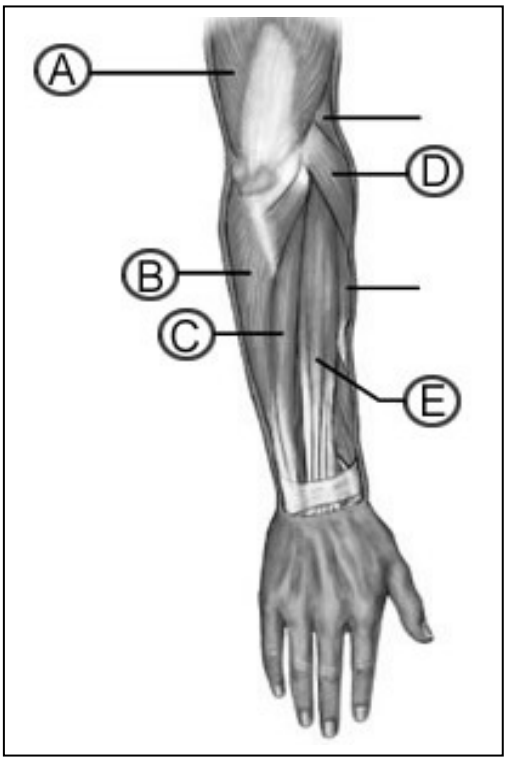

B. _____

C. _____

D. _____

G. _____

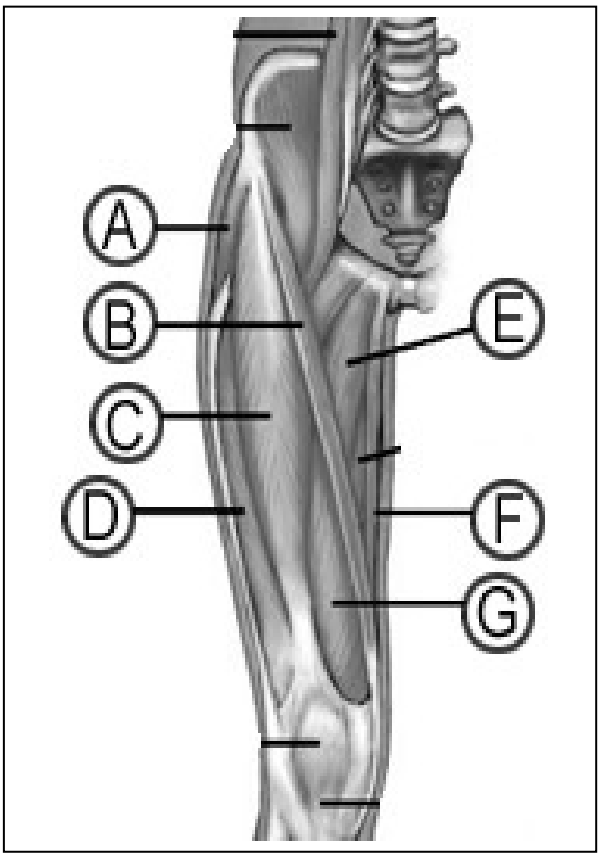

Describe where the vastus intermedius is located.

A. _____

E. _____

F. _____

G. _____

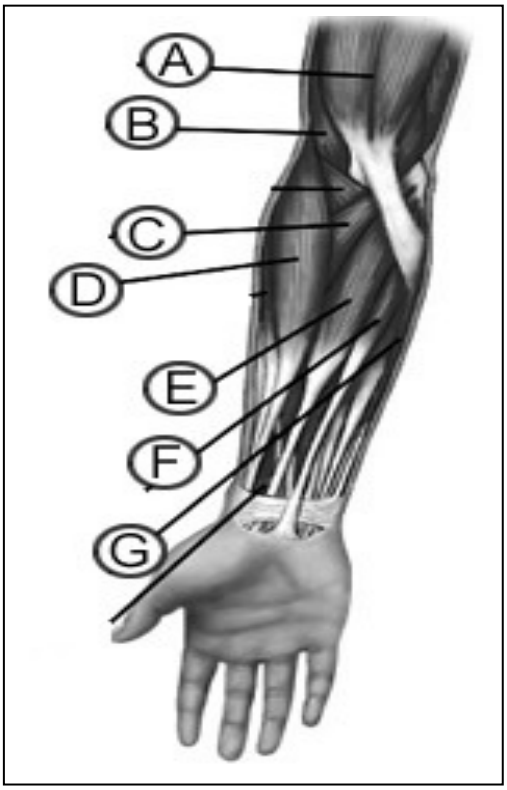

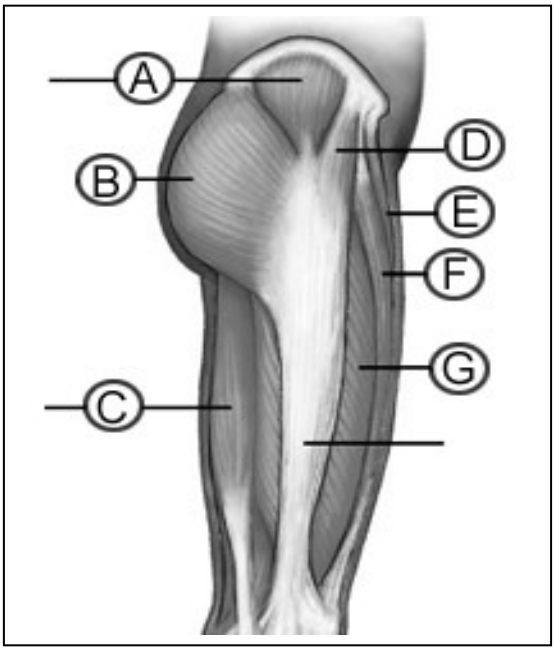

B. _____

C. _____

F. _____

G. _____

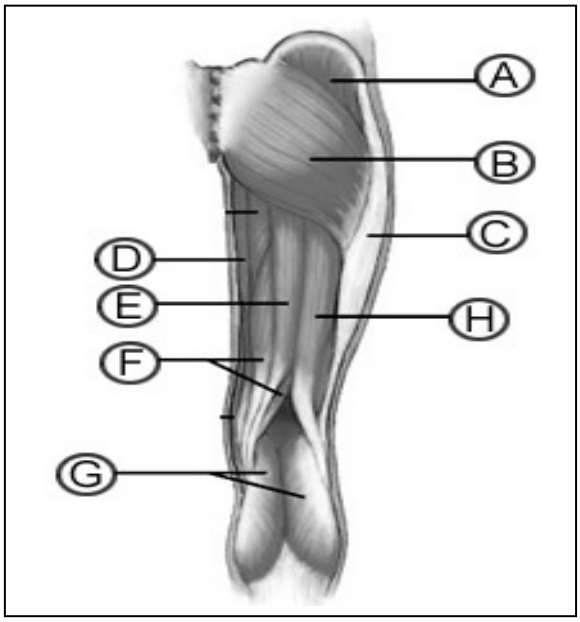

B. _____

E. _____

F. _____

G. _____

H. _____

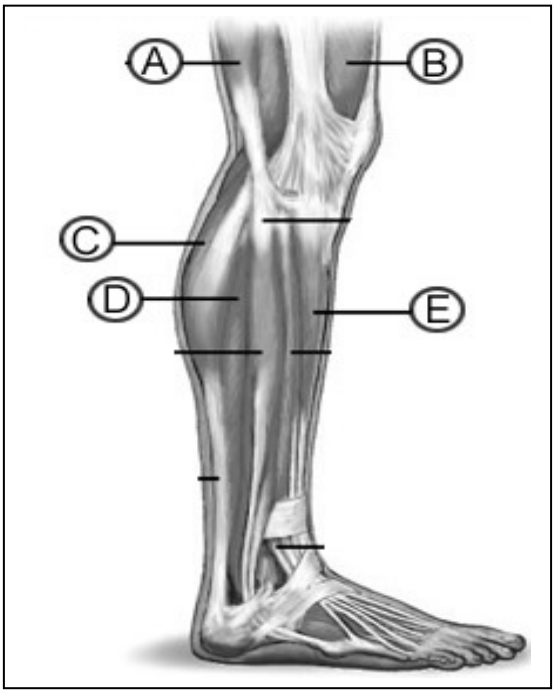

A. _____

B. _____

C. _____

D. _____

E. _____

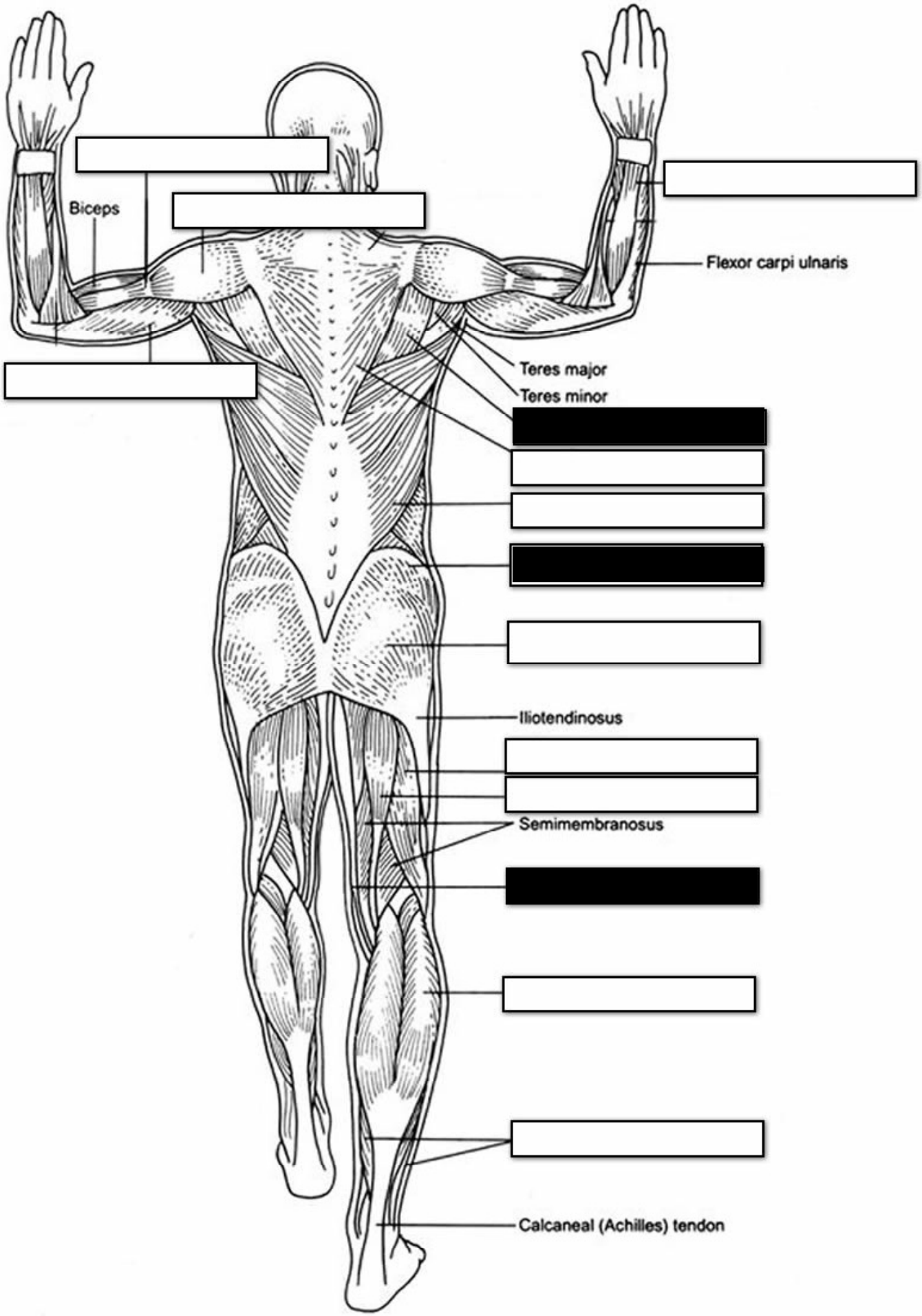
Biceps
Flexor carpi ulnaris
Teres major
Teres minor
Iliotendinosus
Semimembranosus
Calcaneal (Achilles) tendon

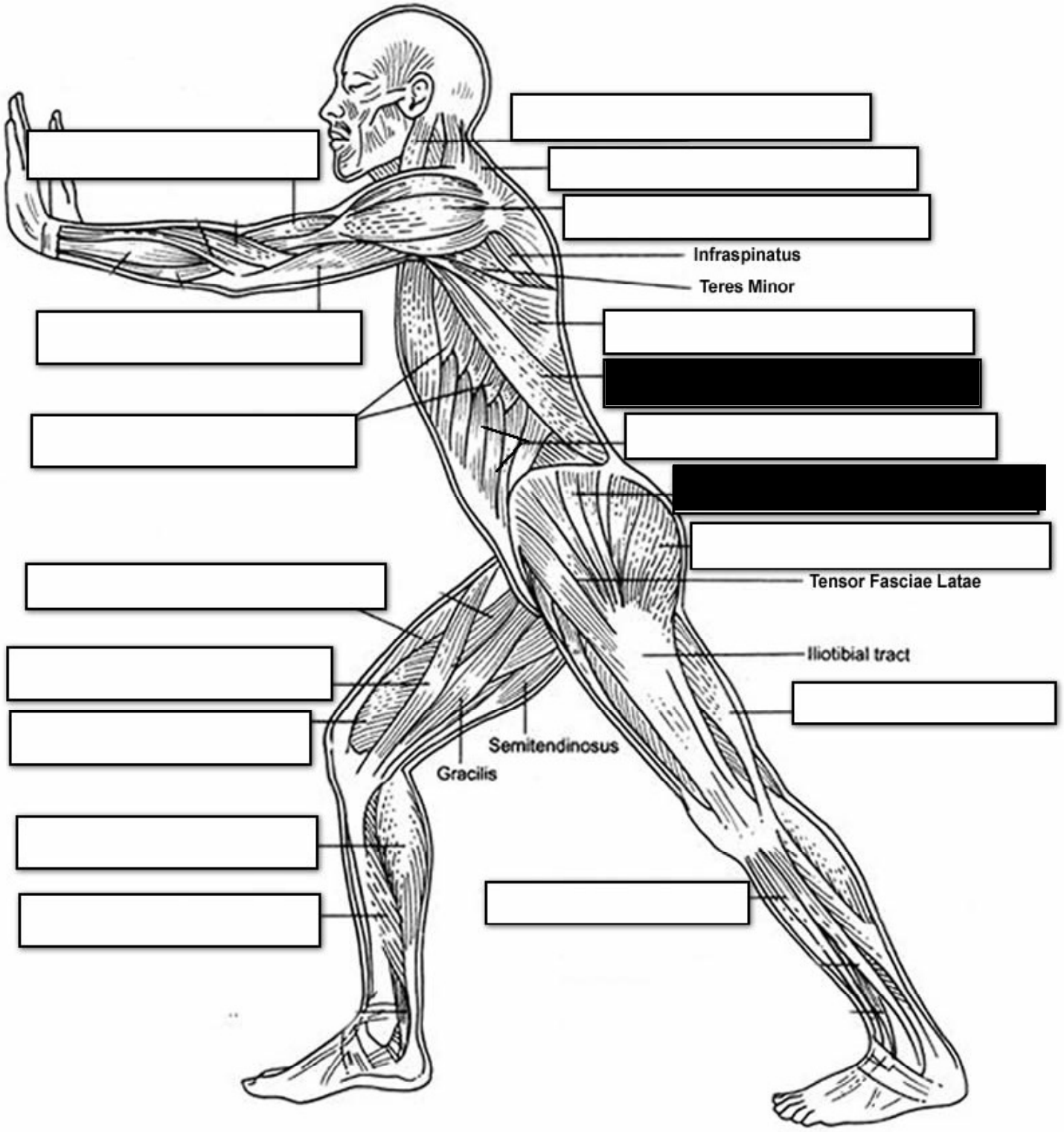
Infraspinatus
Teres Minor
Tensor Fasciae Latae
Iliotibial tract
Semitendinosus
Gracilis

Muscle Identification Activity

Name: _____ Period:_____ Date: _____

Directions: Identify and label the following muscles

A. _____

C. _____

D. _____

G. _____

H. _____

I. _____

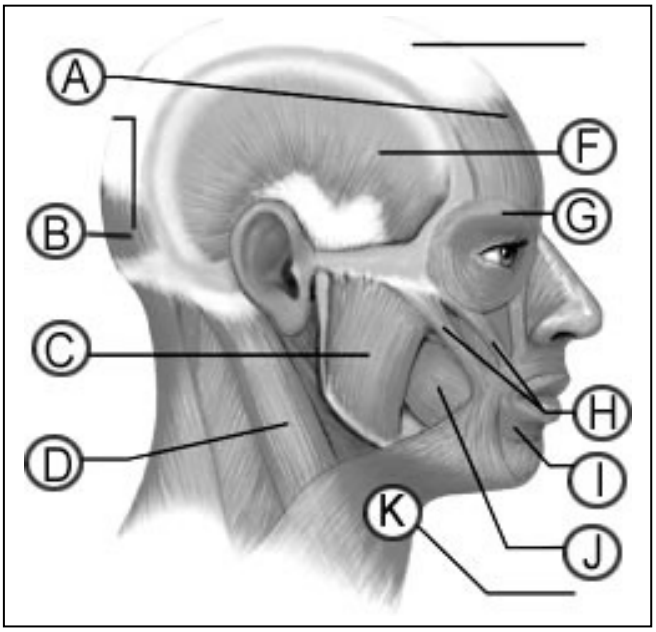

On the picture, circle where the *orbicularis oris* is located.

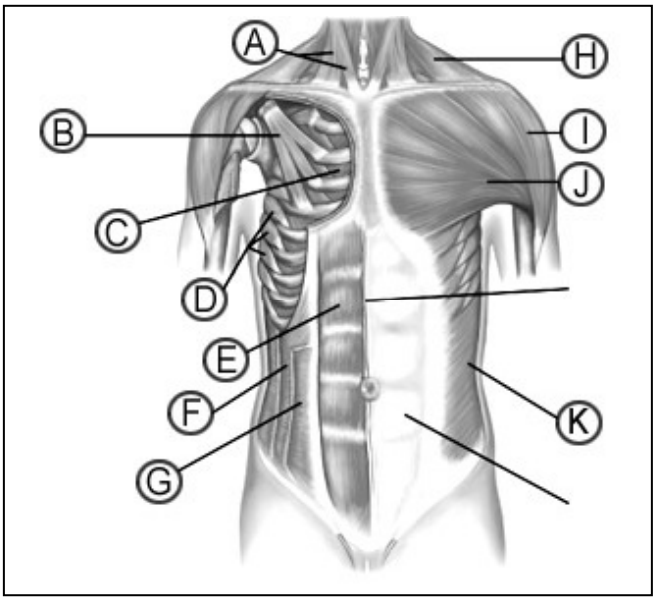

A. _____

C. _____

D. _____

E. _____

F. _____

G. _____

H. _____

I. _____

J. _____

K. _____

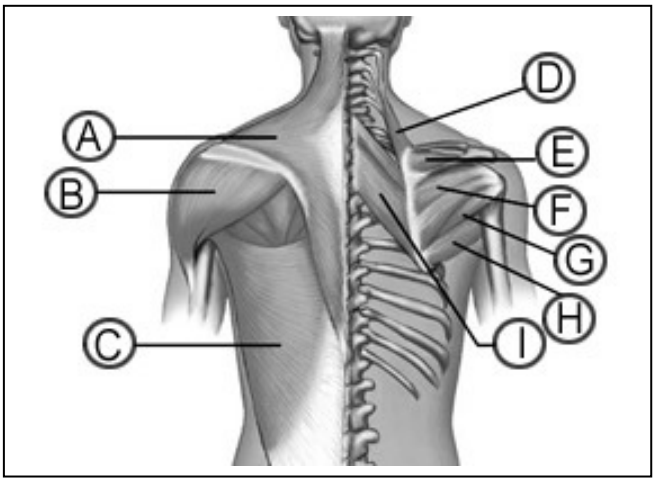

A. _____

B. _____

C. _____

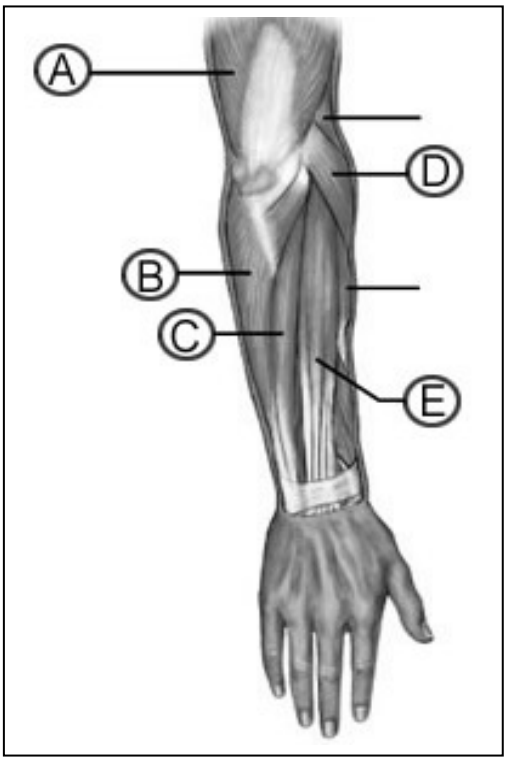

A. _____

C. _____

D. _____

B. _____

C. _____

D. _____

G. _____

Describe where the vastus intermedius is located.

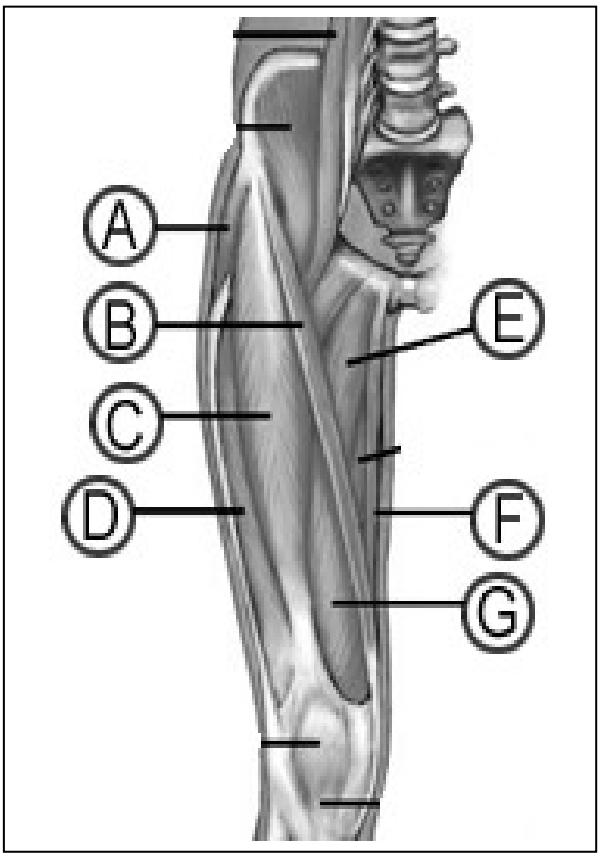

A. _____

E. _____

F. _____

G. _____

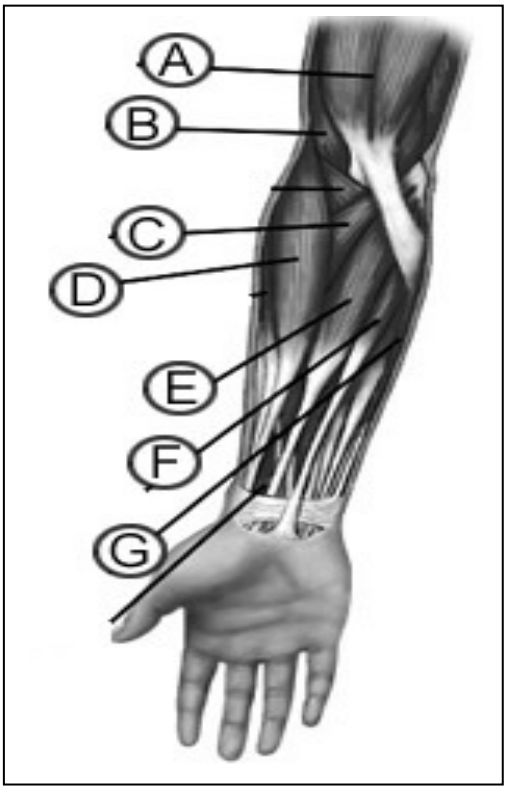

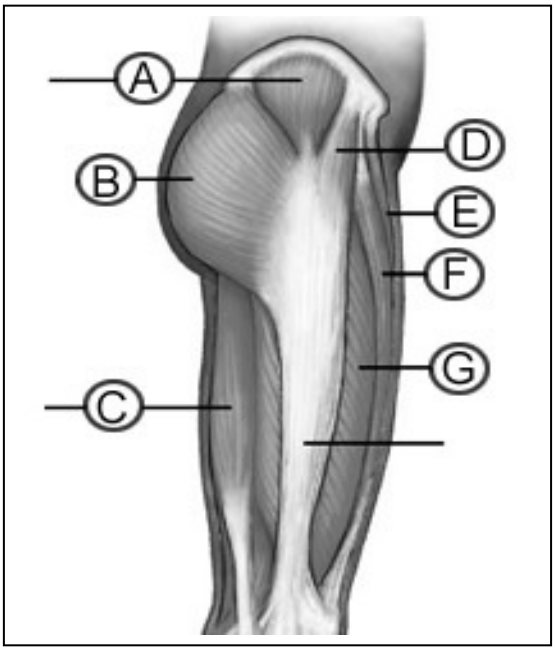

B. _____

C. _____

F. _____

G. _____

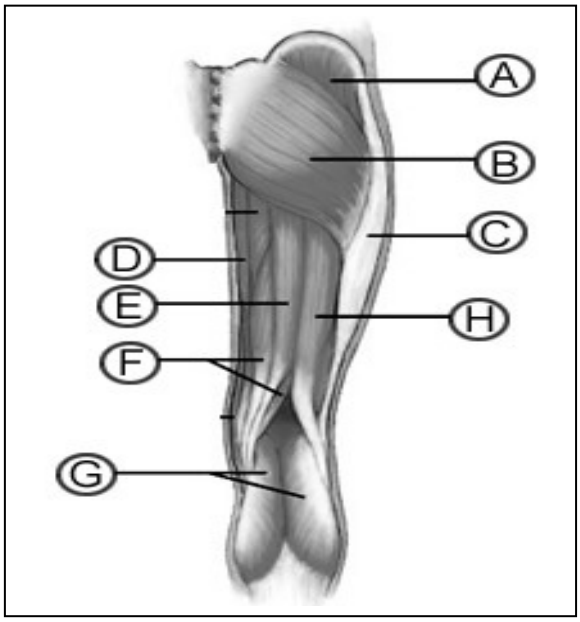

B. _____

E. _____

F. _____

G. _____

H. _____

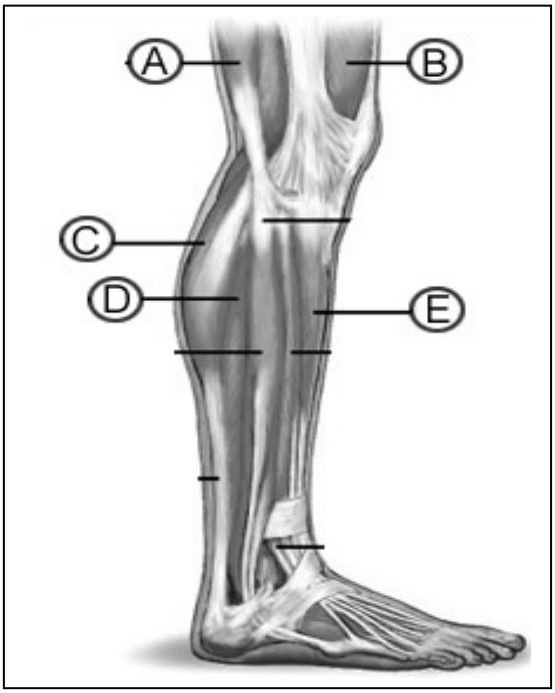

A. _____

B. _____

C. _____

D. _____

E. _____

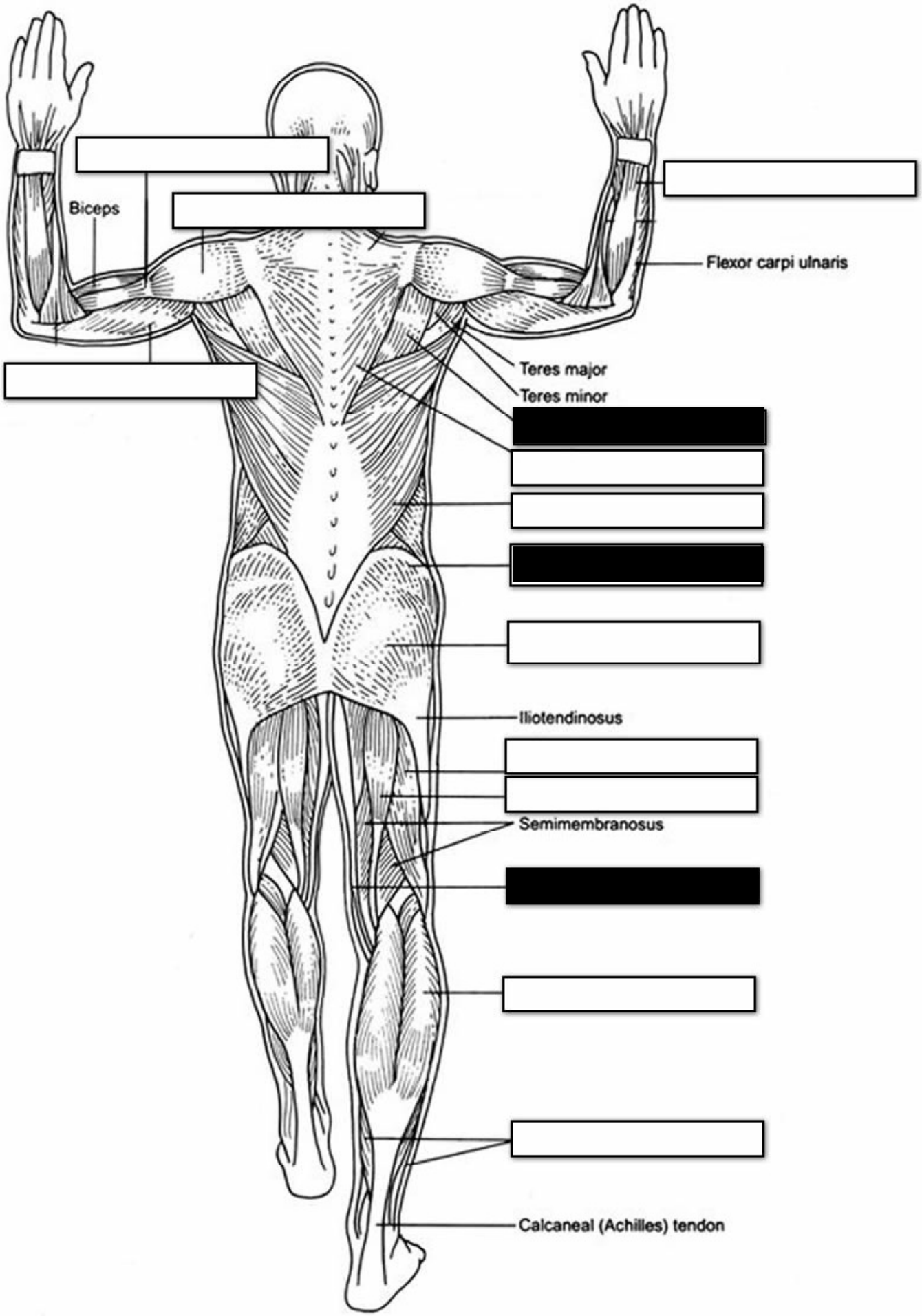
Biceps
Flexor carpi ulnaris
Teres major
Teres minor
Iliotendinosus
Semimembranosus
Calcaneal (Achilles) tendon

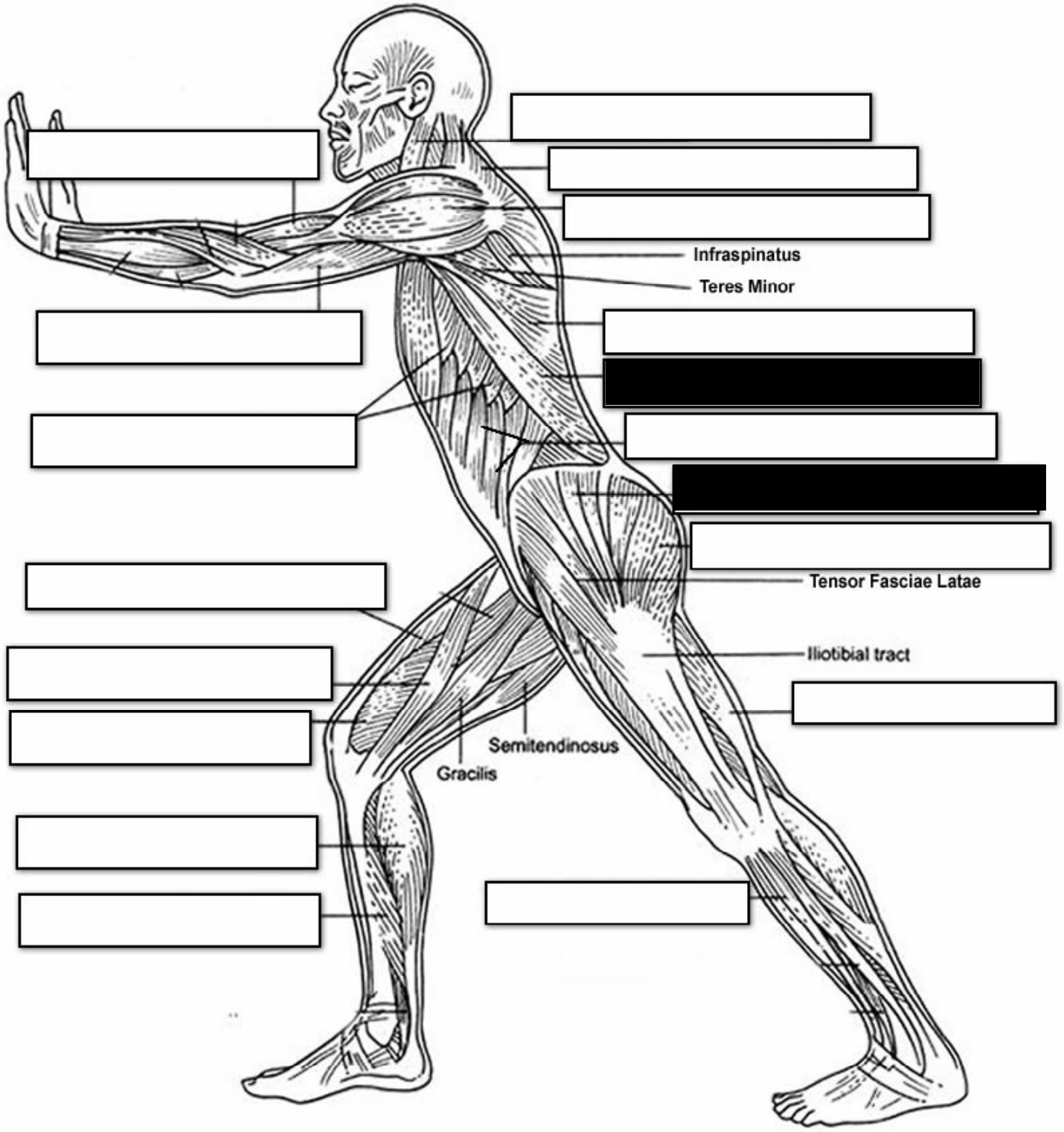
Infraspinatus
Teres Minor
Tensor Fasciae Latae
Iliotibial tract
Semitendinosus
Gracilis

Muscle Identification Activity

Name: _____ Period:_____ Date: _____

Directions: Identify and label the following muscles

A. _____

C. _____

D. _____

G. _____

H. _____

I. _____

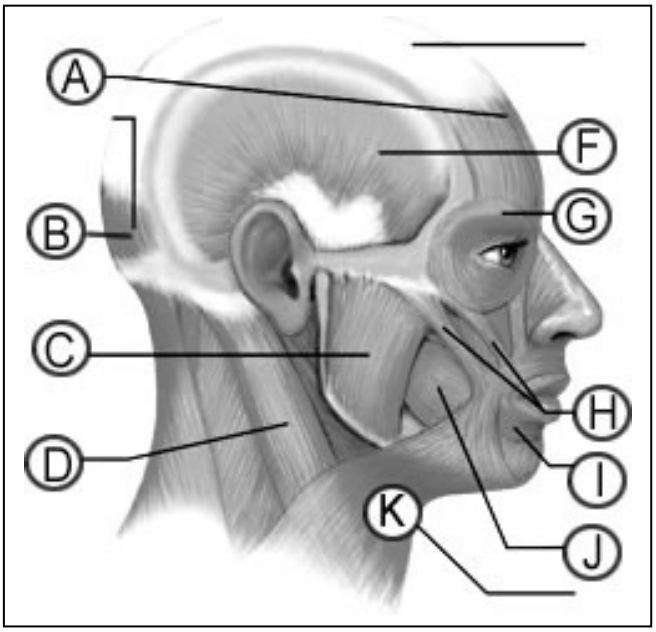

On the picture, circle where the *orbicularis oris* is located.

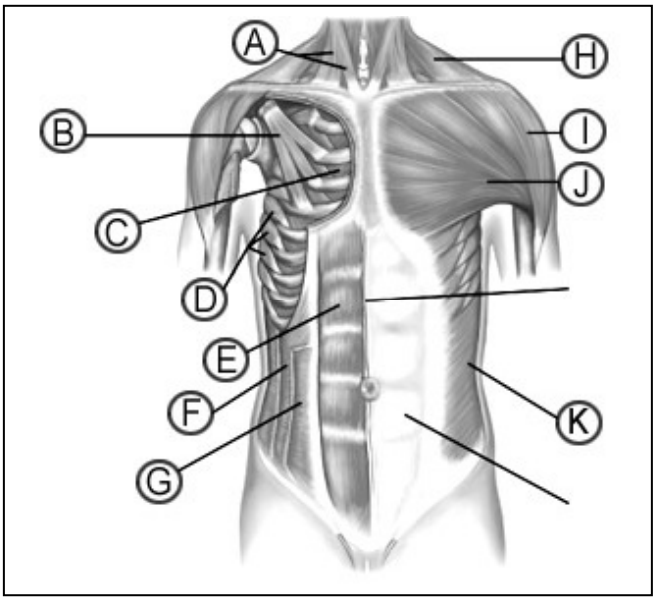

A. _____

C. _____

D. _____

E. _____

F. _____

G. _____

H. _____

I. _____

J. _____

K. _____

A. _____

B. _____

C. _____

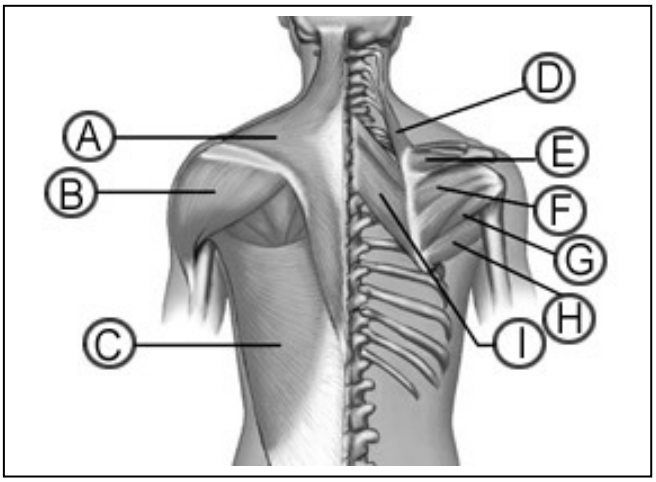

A. _____

C. _____

D. _____

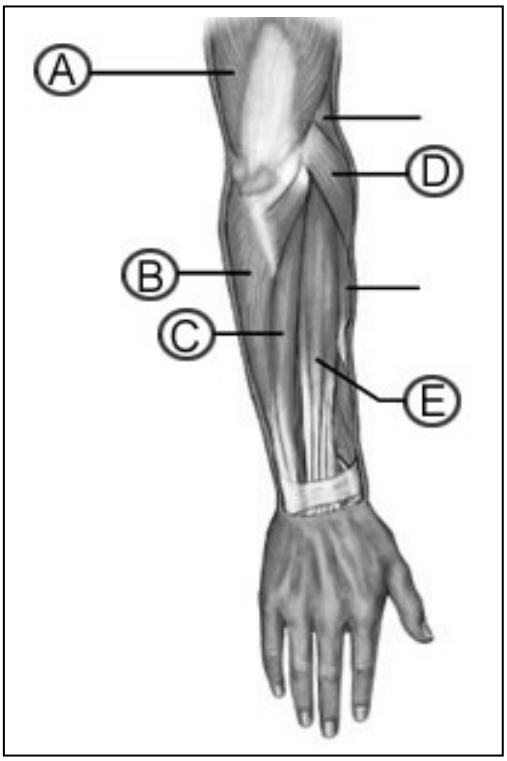

B. _____

C. _____

D. _____

G. _____

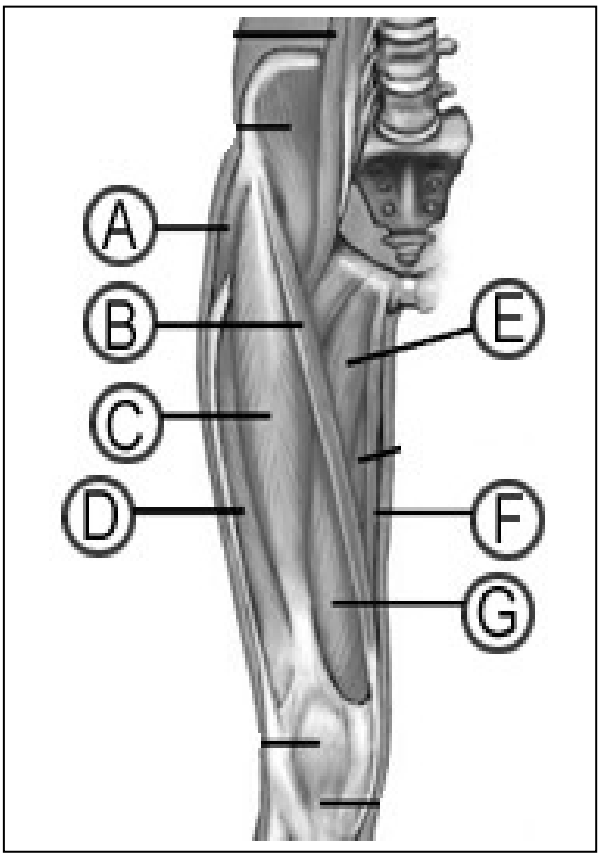

Describe where the vastus intermedius is located.

A. _____

E. _____

F. _____

G. _____

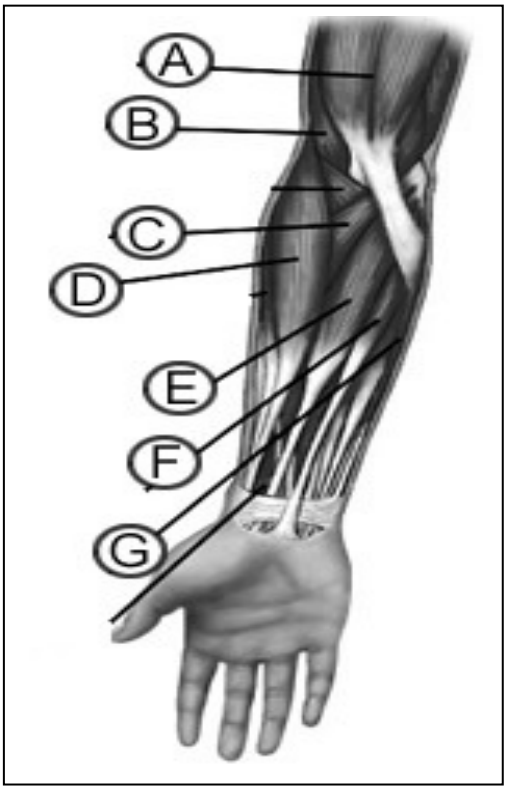

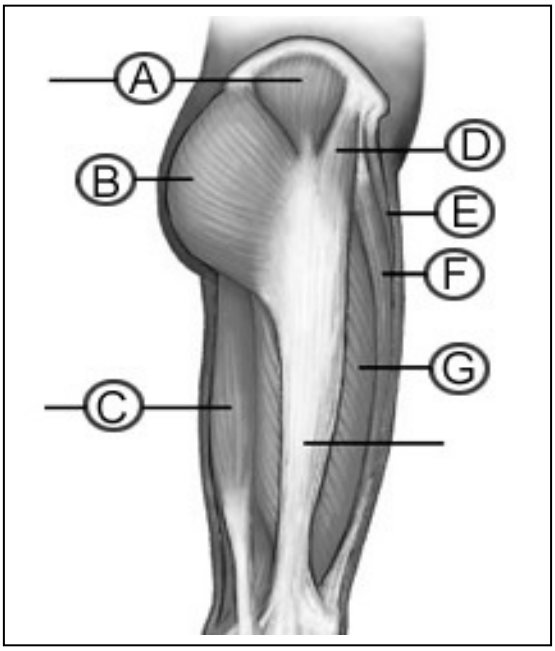

B. _____

C. _____

F. _____

G. _____

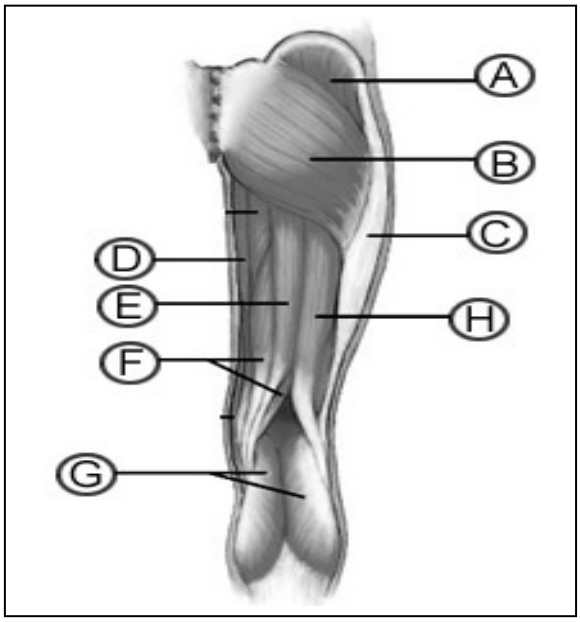

B. _____

E. _____

F. _____

G. _____

H. _____

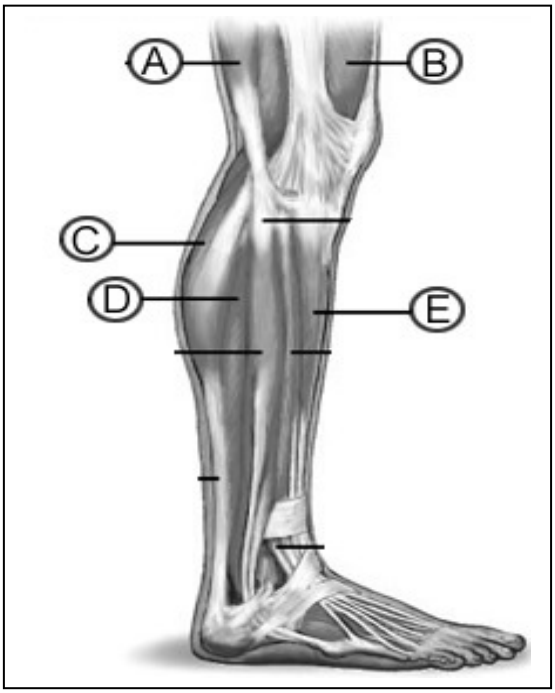

A. _____

B. _____

C. _____

D. _____

E. _____

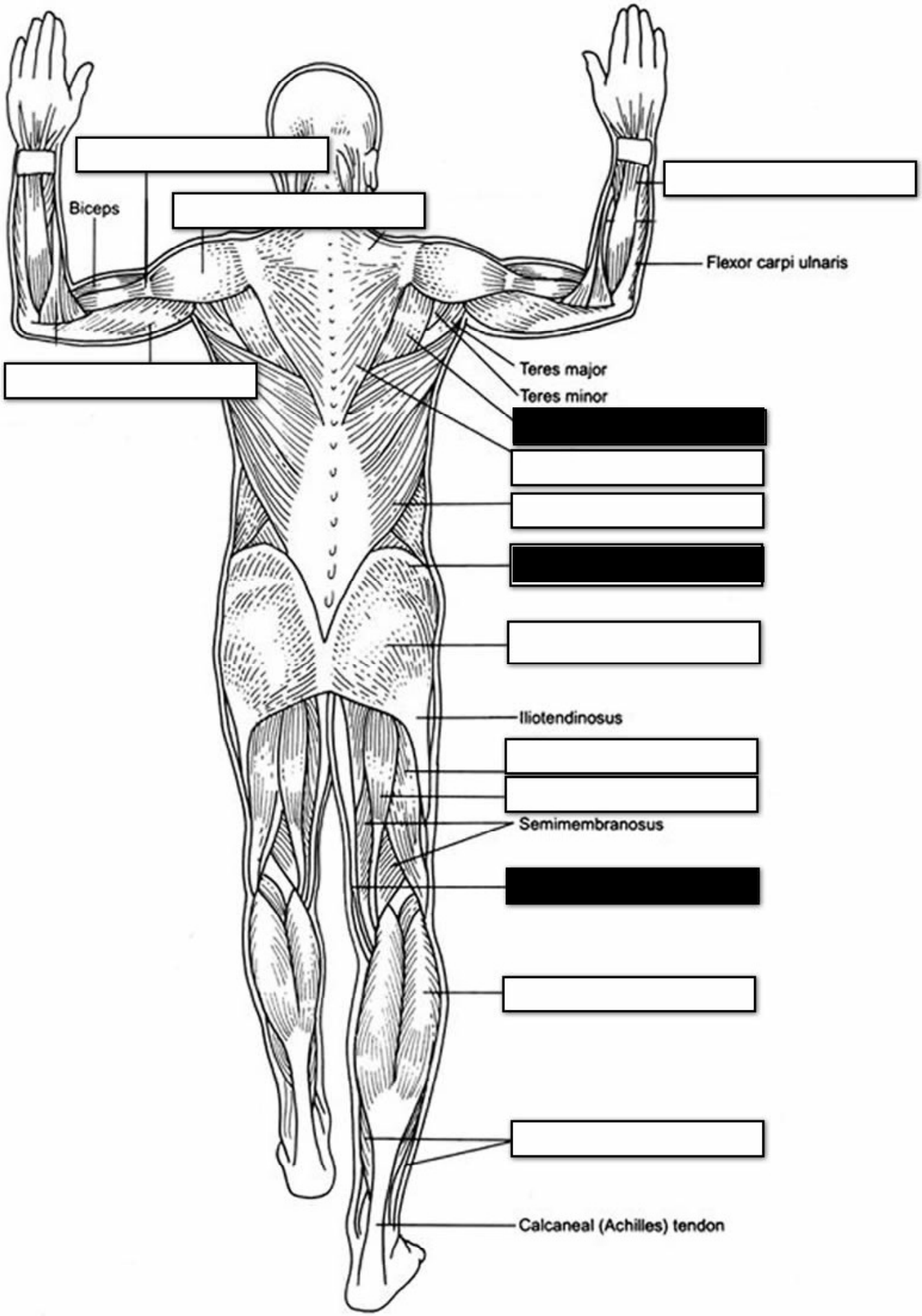
Biceps
Flexor carpi ulnaris
Teres major
Teres minor
Iliotendinosus
Semimembranosus
Calcaneal (Achilles) tendon

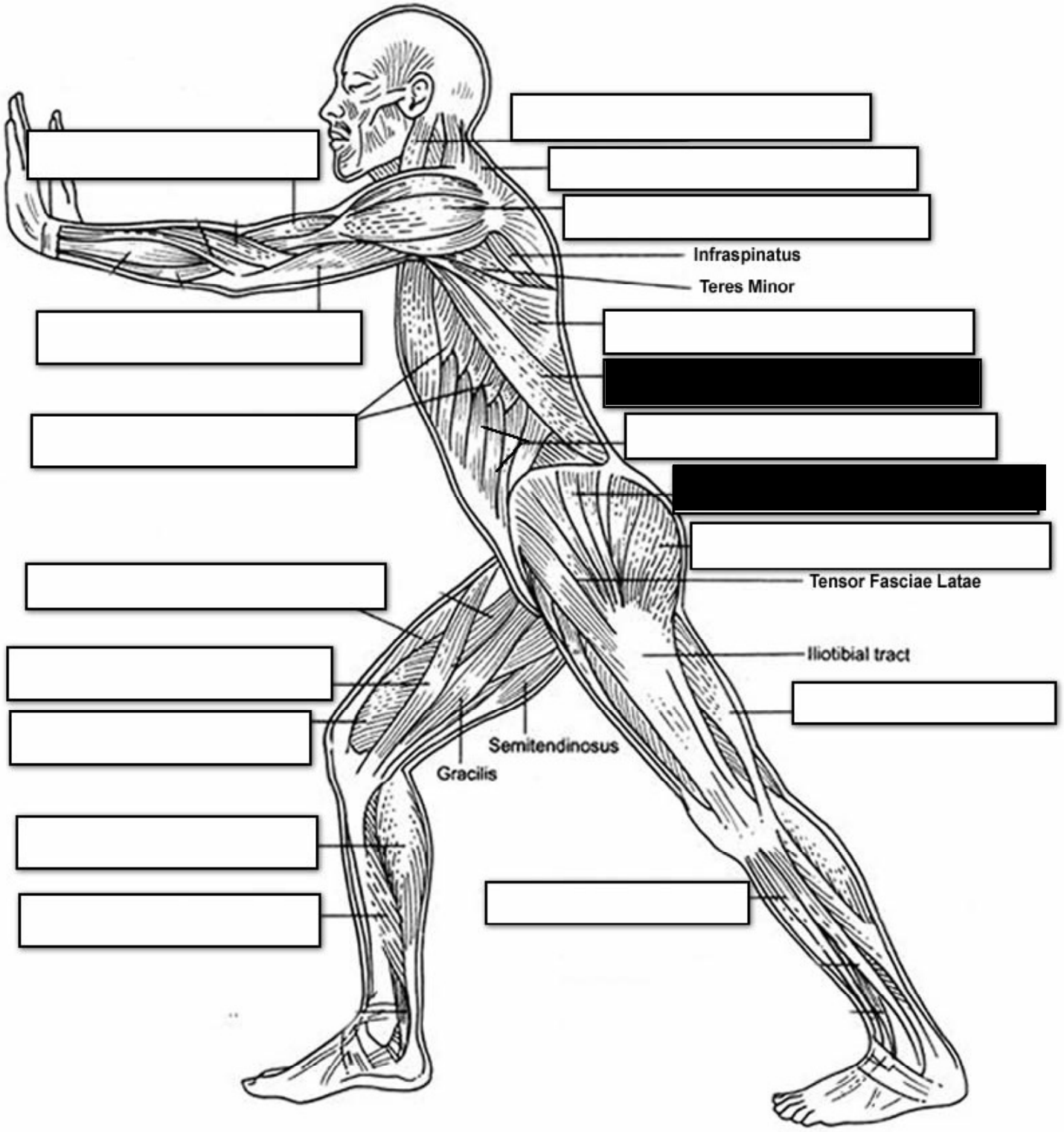
Infraspinatus
Teres Minor
Tensor Fasciae Latae
Iliotibial tract
Semitendinosus
Gracilis

Muscle Identification Activity

Name: _____ Period:_____ Date: _____

Directions: Identify and label the following muscles

A. _____

C. _____

D. _____

G. _____

H. _____

I. _____

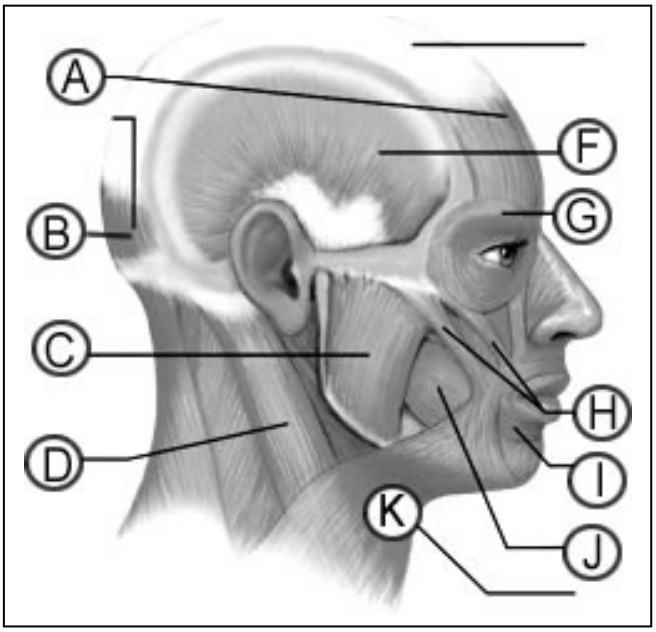

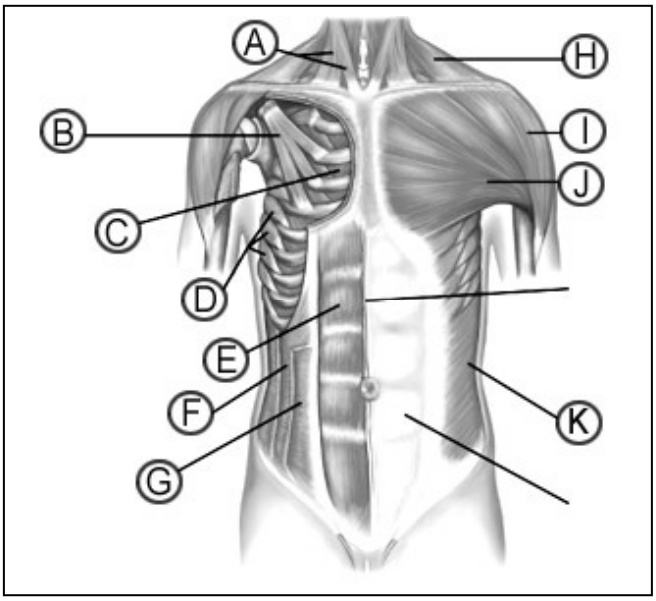

On the picture, circle where the *orbicularis oris* is located.

A. _____

C. _____

D. _____

E. _____

F. _____

G. _____

H. _____

I. _____

J. _____

K. _____

A. _____

B. _____

C. _____

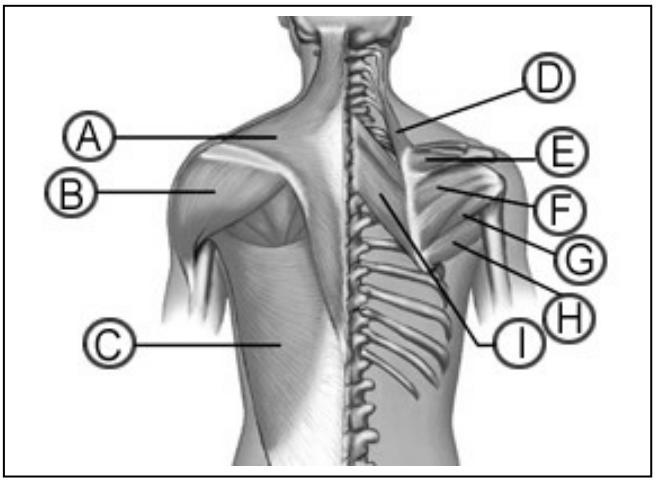

A. _____

C. _____

D. _____

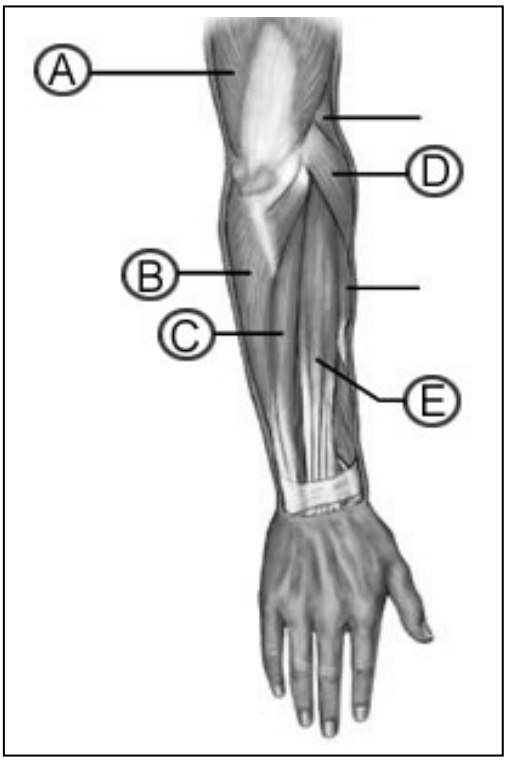

B. _____

C. _____

D. _____

G. _____

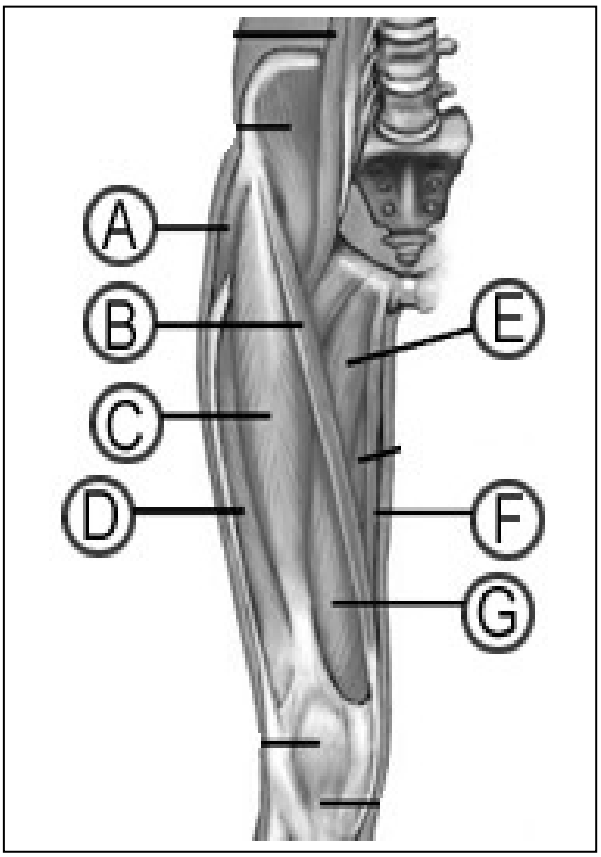

Describe where the vastus intermedius is located.

A. _____

E. _____

F. _____

G. _____

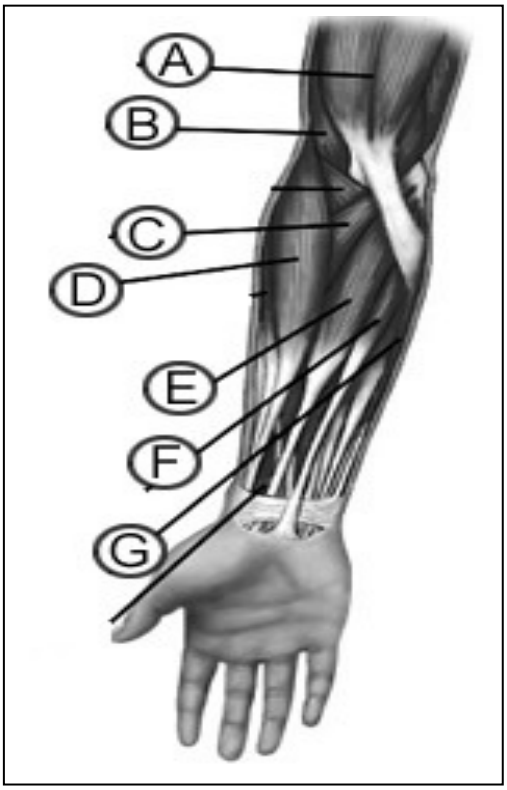

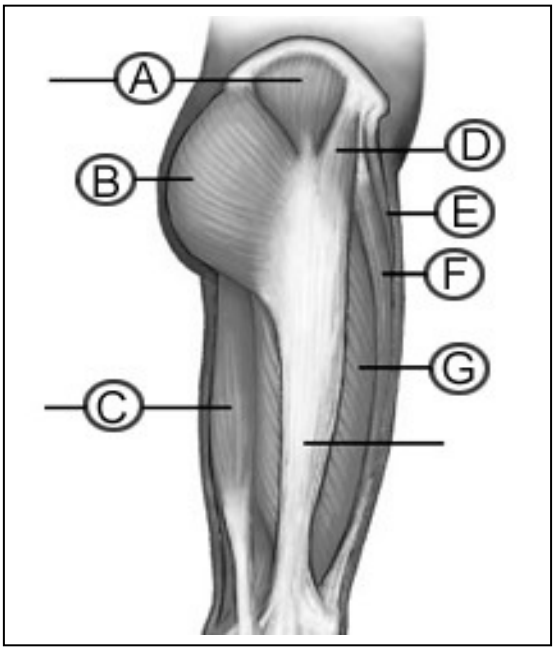

B. _____

C. _____

F. _____

G. _____

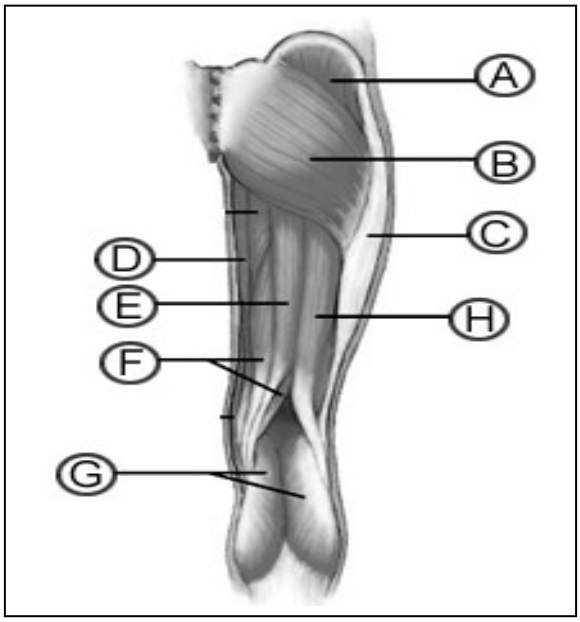

B. _____

E. _____

F. _____

G. _____

H. _____

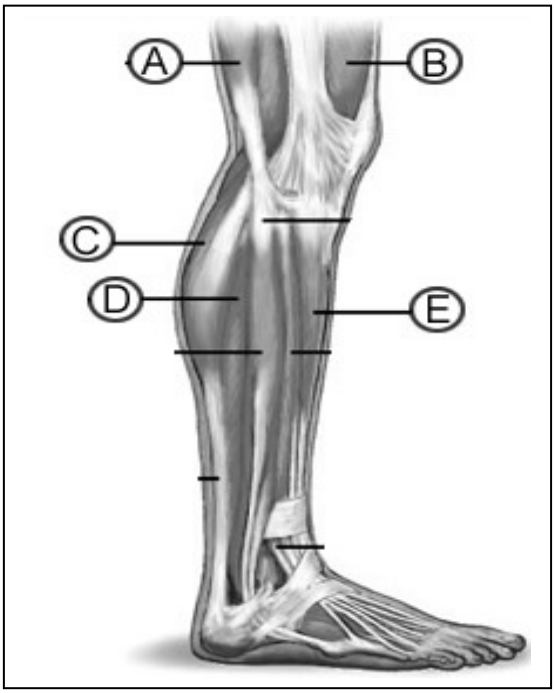

A. _____

B. _____

C. _____

D. _____

E. _____

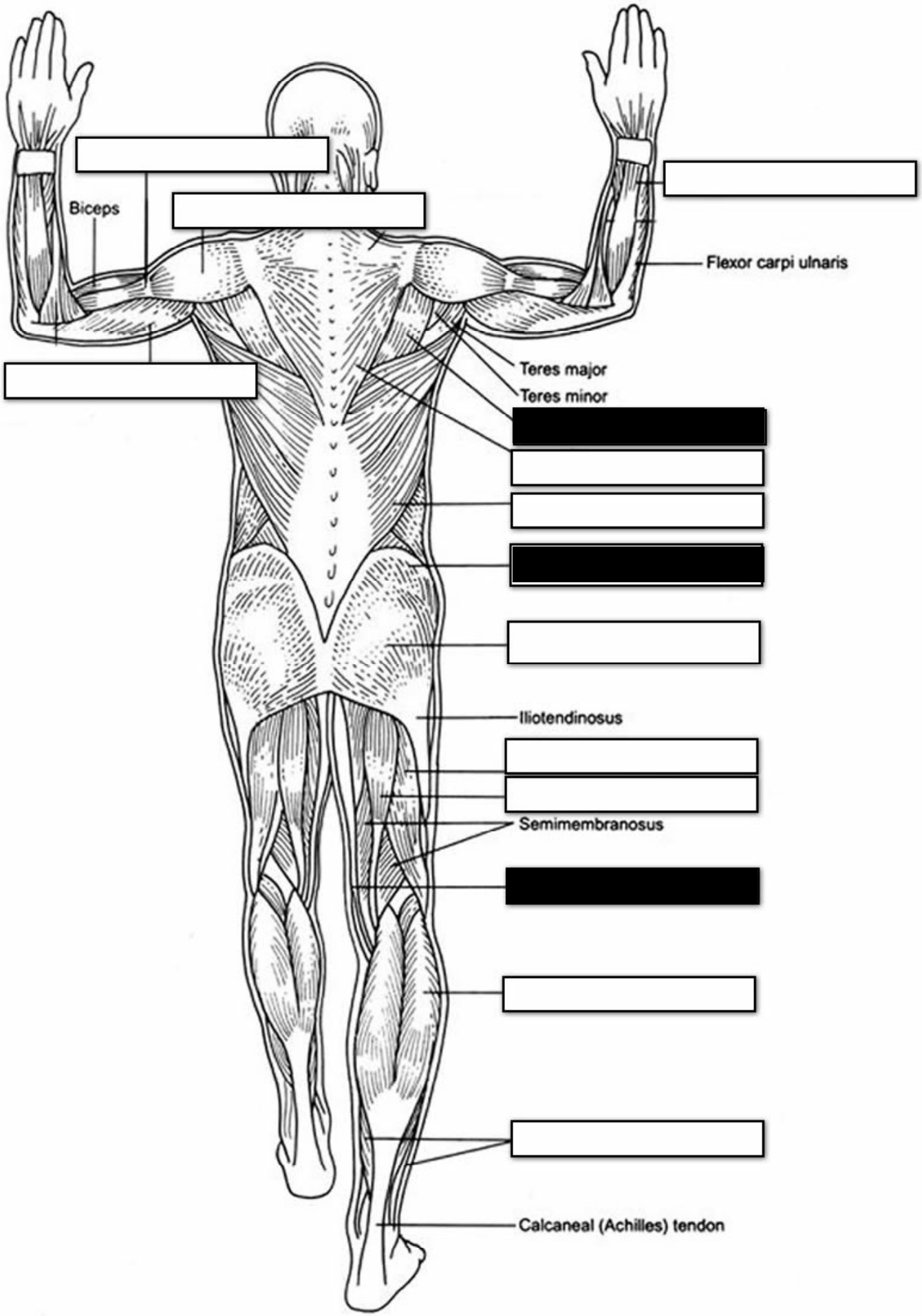
Biceps
Flexor carpi ulnaris
Teres major
Teres minor
Iliotendinosus
Semimembranosus
Calcaneal (Achilles) tendon

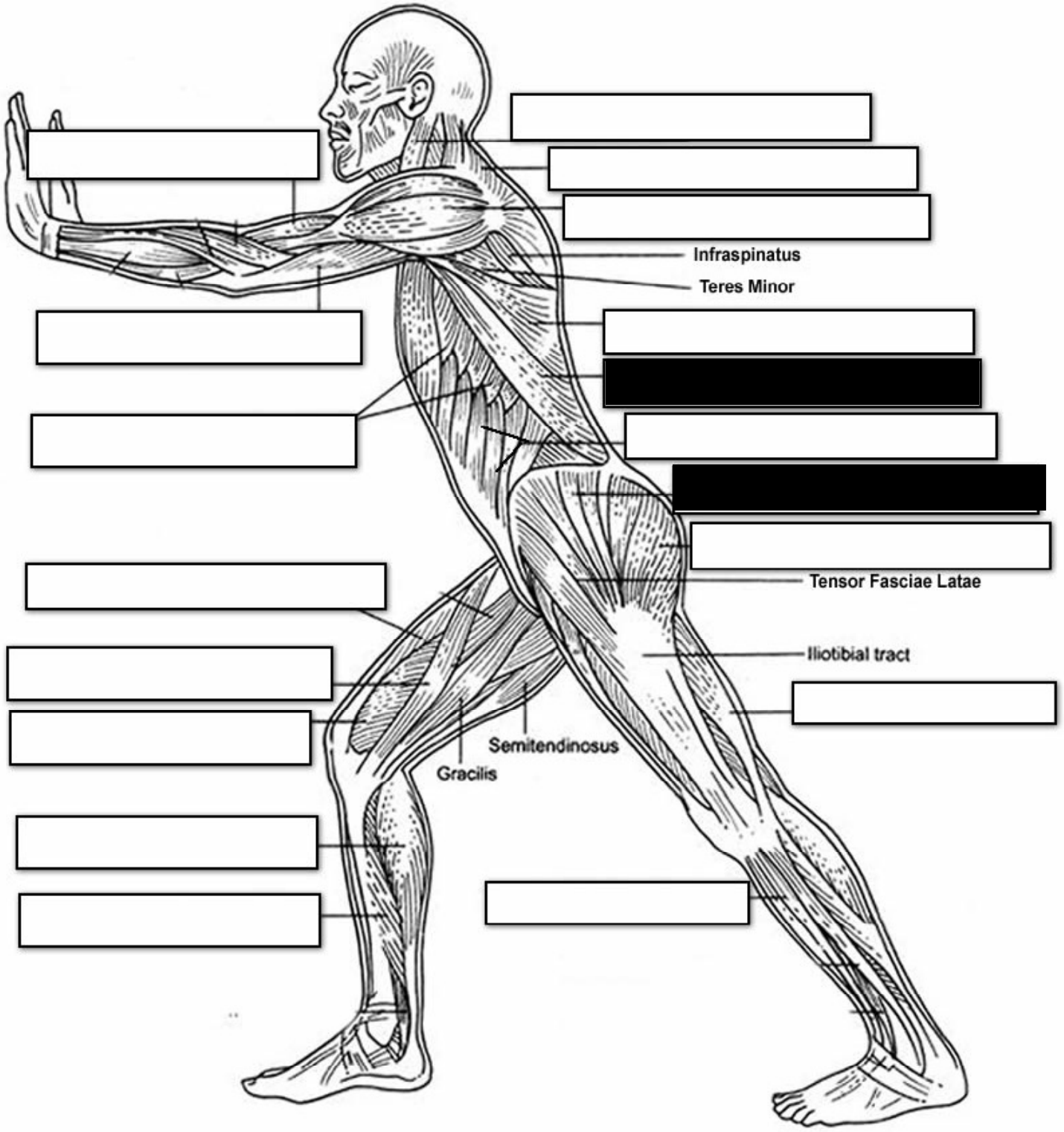
Infraspinatus
Teres Minor
Tensor Fasciae Latae
Iliotibial tract
Semitendinosus
Gracilis

Muscle Identification Activity

Name: _____ Period:_____ Date: _____

Directions: Identify and label the following muscles

A. _____

C. _____

D. _____

G. _____

H. _____

I. _____

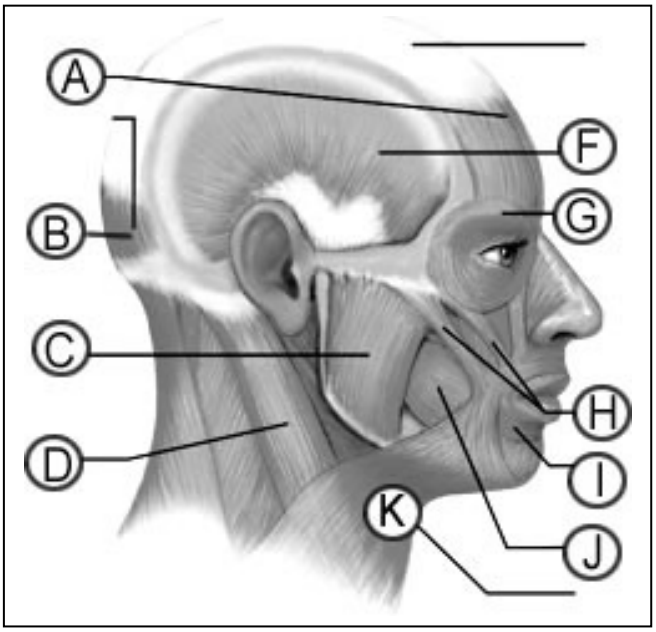

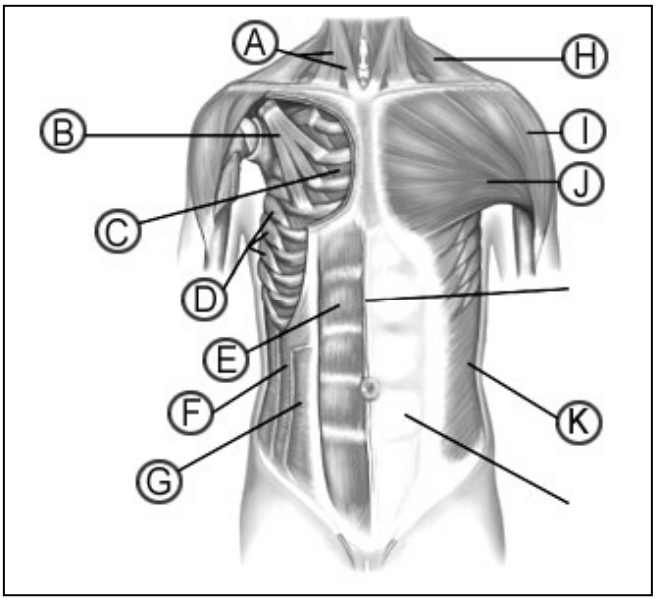

On the picture, circle where the *orbicularis oris* is located.

A. _____

C. _____

D. _____

E. _____

F. _____

G. _____

H. _____

I. _____

J. _____

K. _____

A. _____

B. _____

C. _____

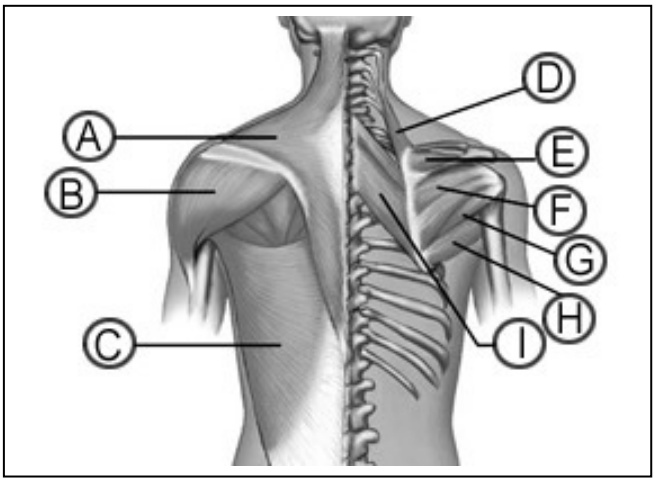

A. _____

C. _____

D. _____

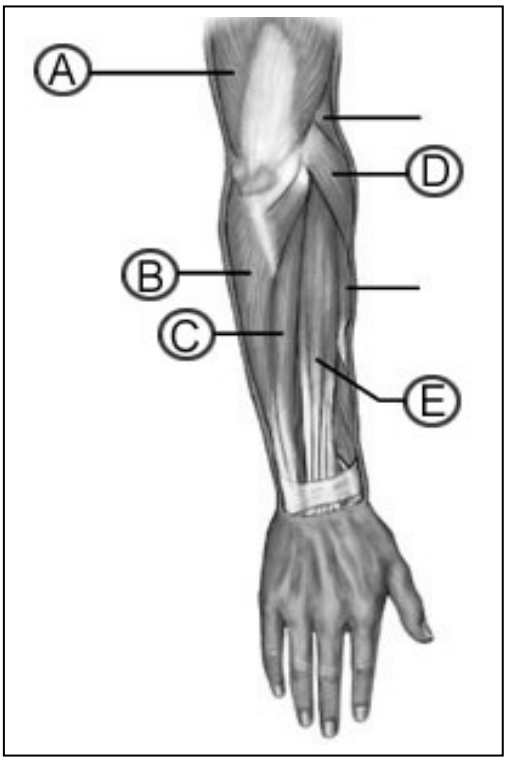

B. _____

C. _____

D. _____

G. _____

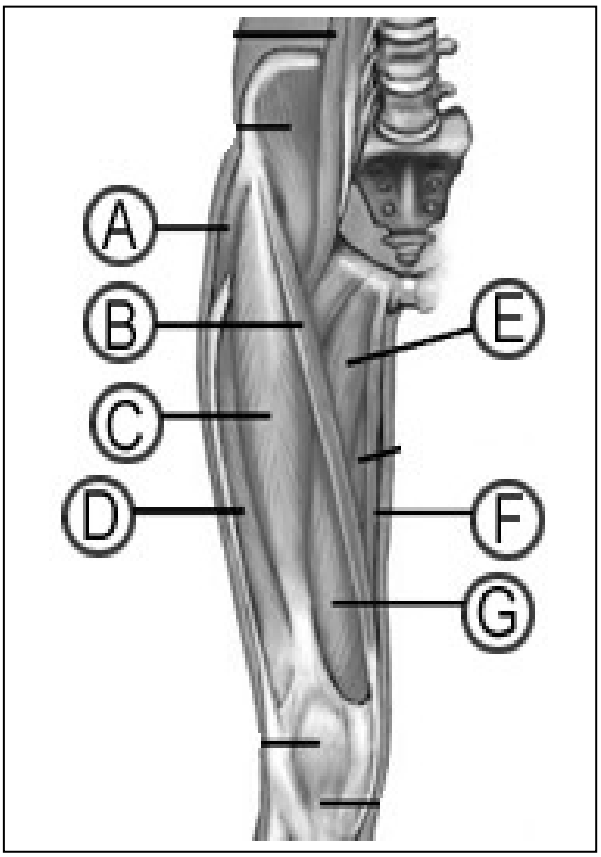

Describe where the vastus intermedius is located.

A. _____

E. _____

F. _____

G. _____

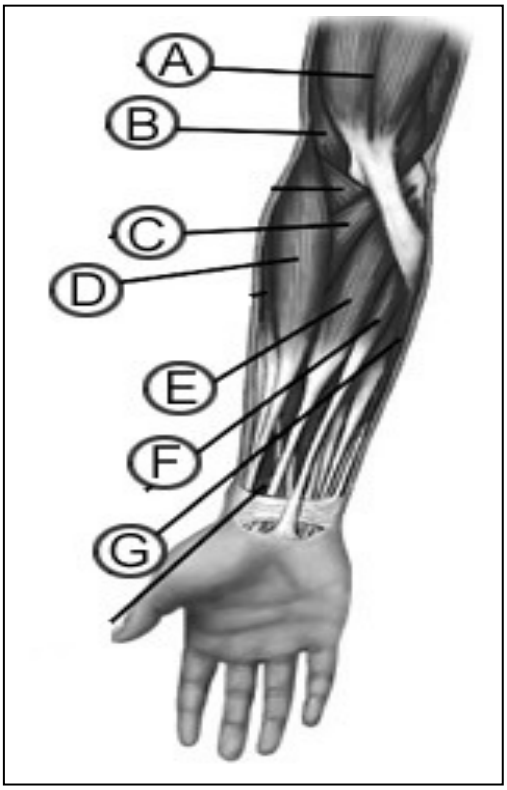

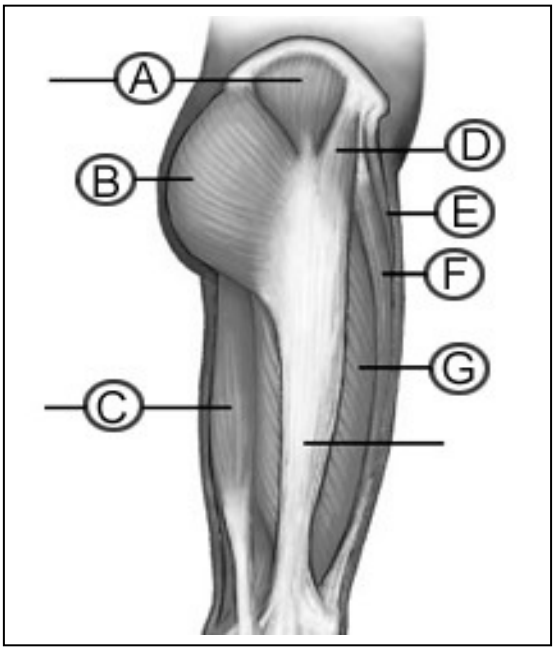

B. _____

C. _____

F. _____

G. _____

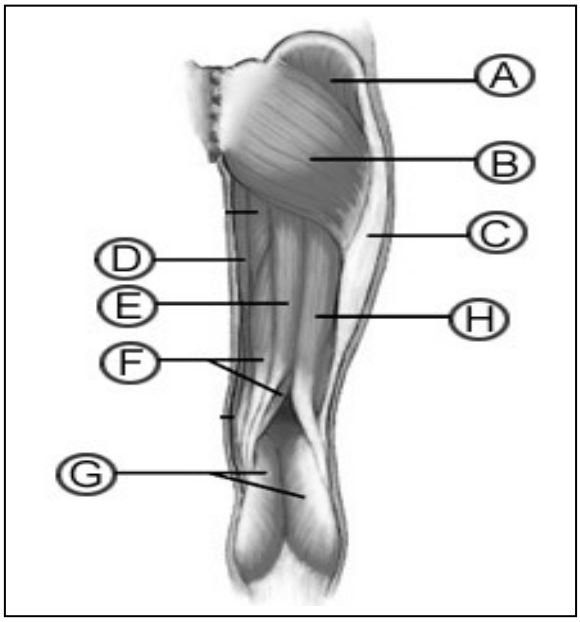

B. _____

E. _____

F. _____

G. _____

H. _____

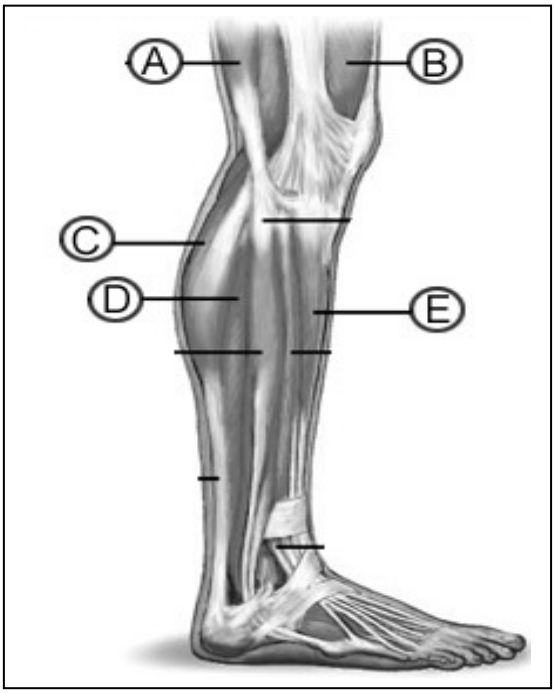

A. _____

B. _____

C. _____

D. _____

E. _____

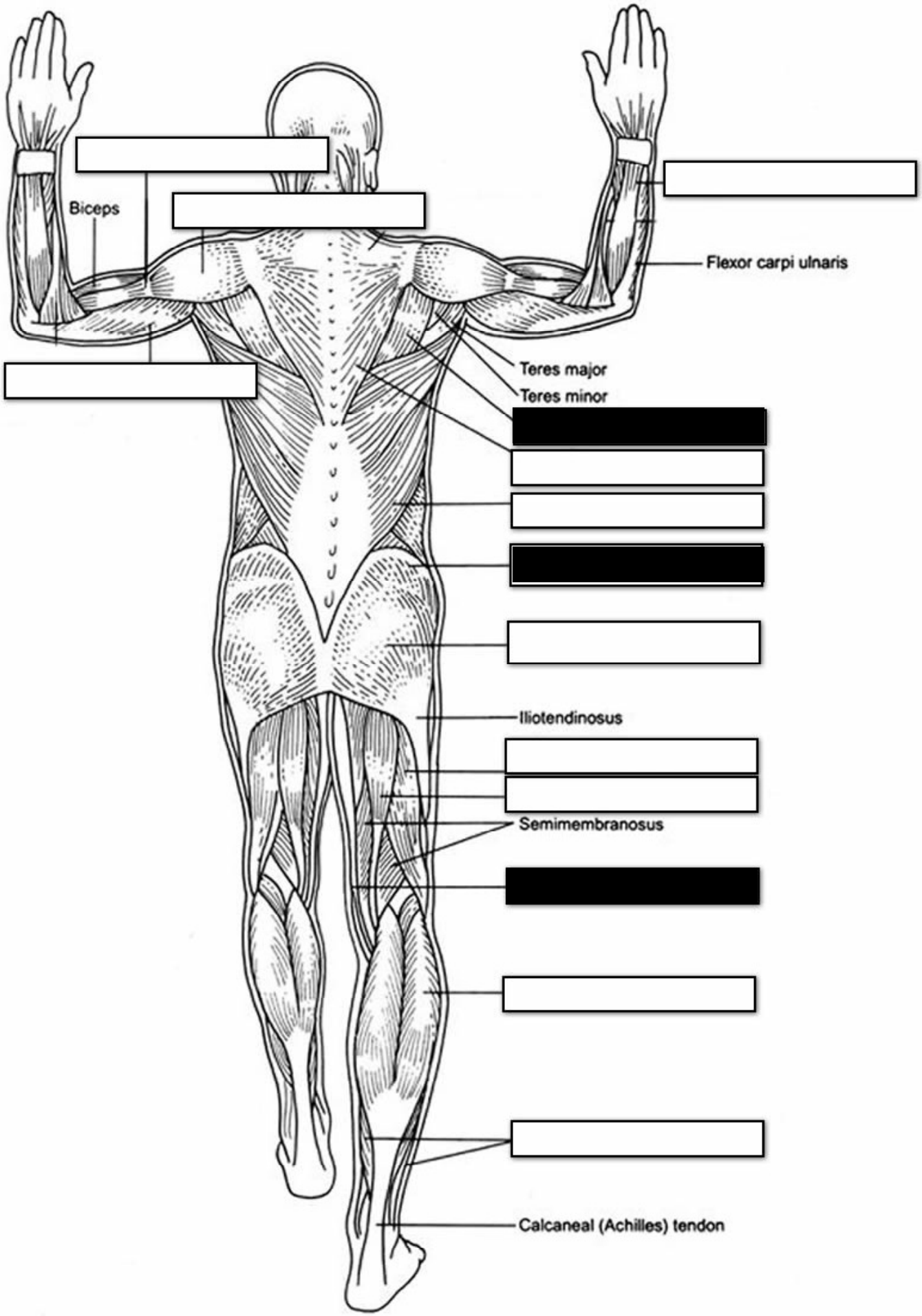
Biceps
Flexor carpi ulnaris
Teres major
Teres minor
Iliotendinosus
Semimembranosus
Calcaneal (Achilles) tendon

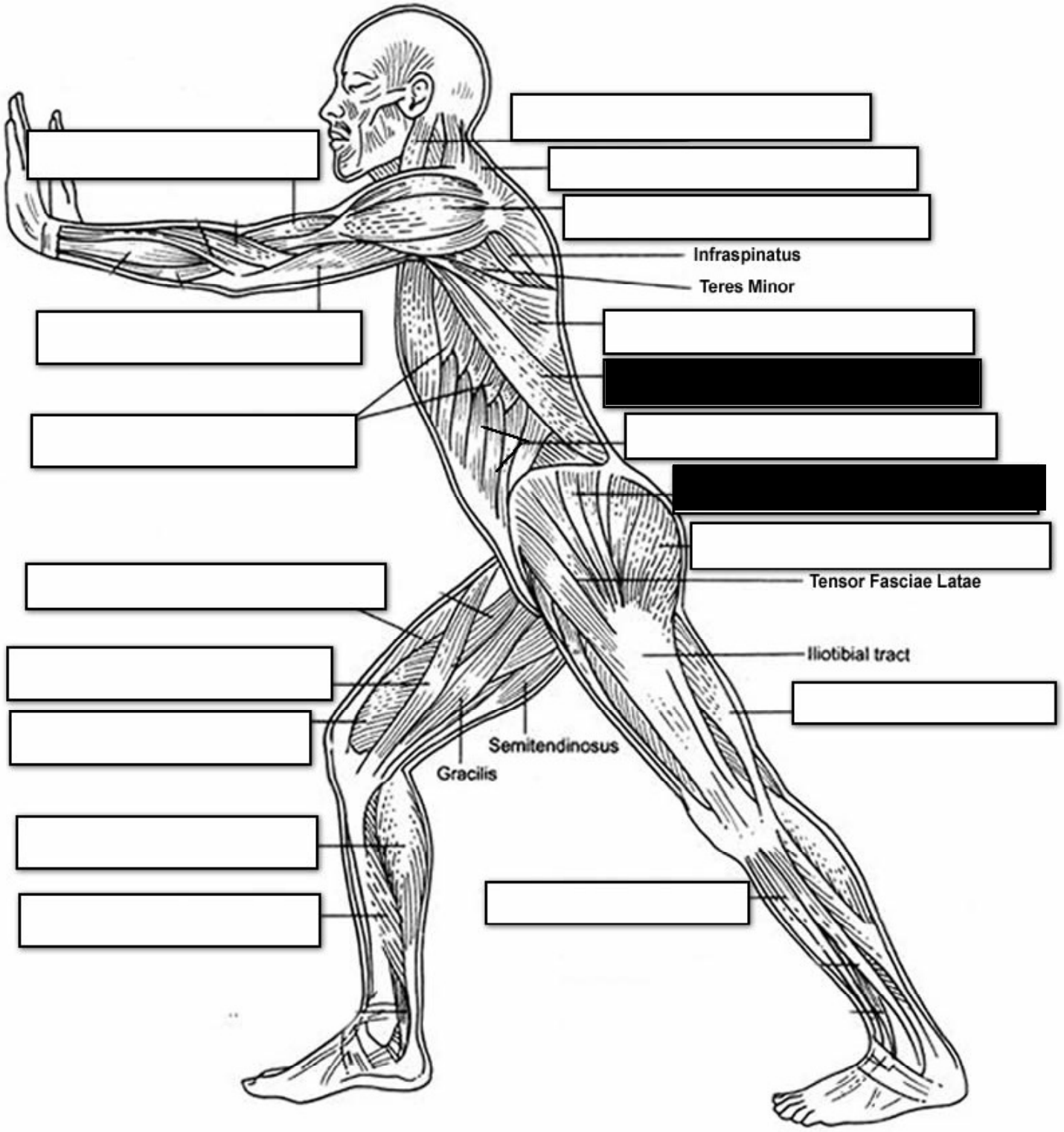
Infraspinatus
Teres Minor
Tensor Fasciae Latae
Iliotibial tract
Semitendinosus
Gracilis

Muscle Identification Activity

Name: _____ Period:_____ Date: _____

Directions: Identify and label the following muscles

A. _____

C. _____

D. _____

G. _____

H. _____

I. _____

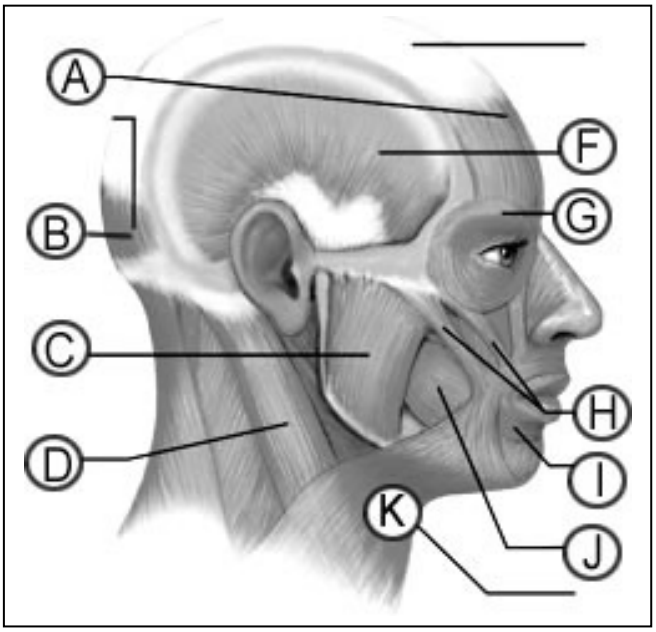

On the picture, circle where the *orbicularis oris* is located.

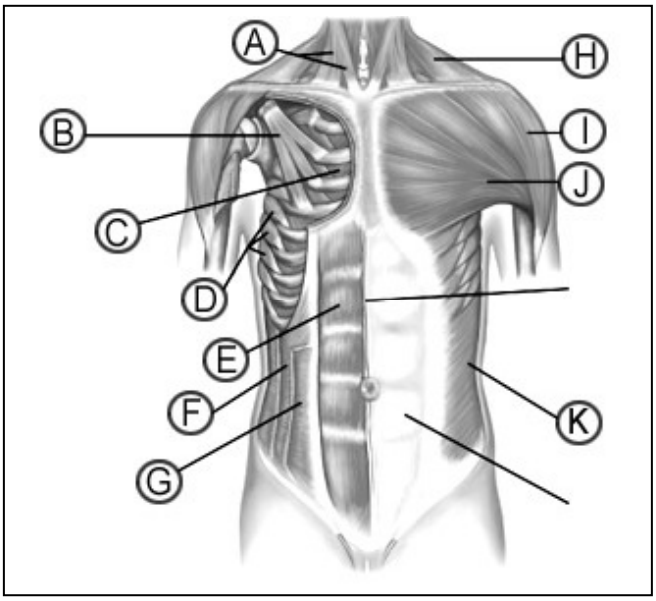

A. _____

C. _____

D. _____

E. _____

F. _____

G. _____

H. _____

I. _____

J. _____

K. _____

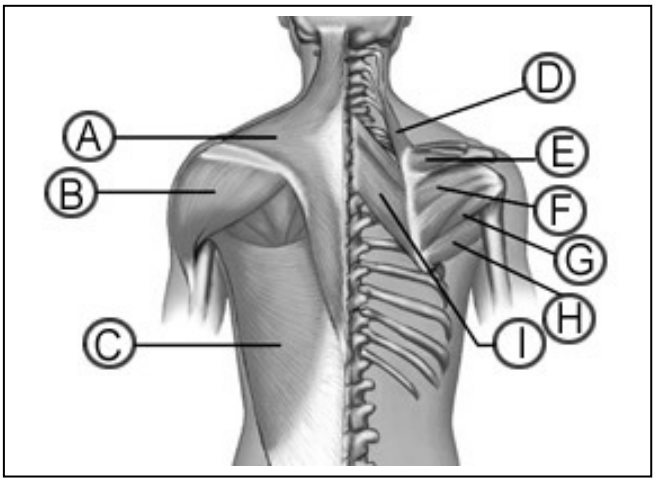

A. _____

B. _____

C. _____

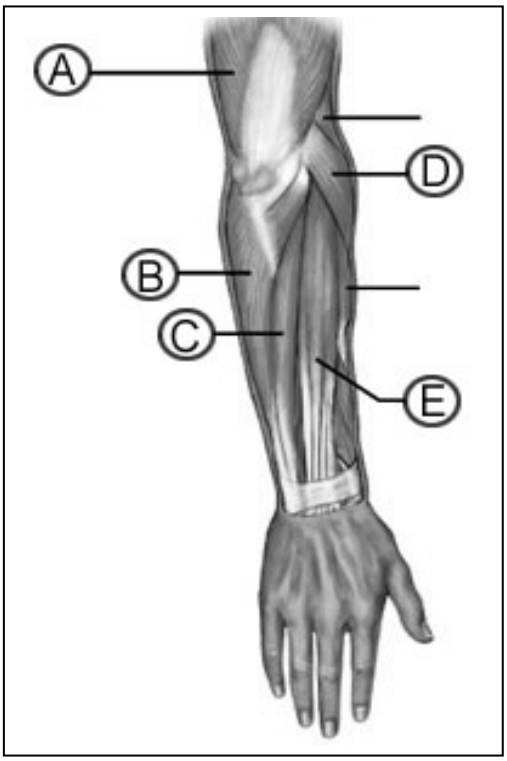

A. _____

C. _____

D. _____

B. _____

C. _____

D. _____

G. _____

Describe where the vastus intermedius is located.

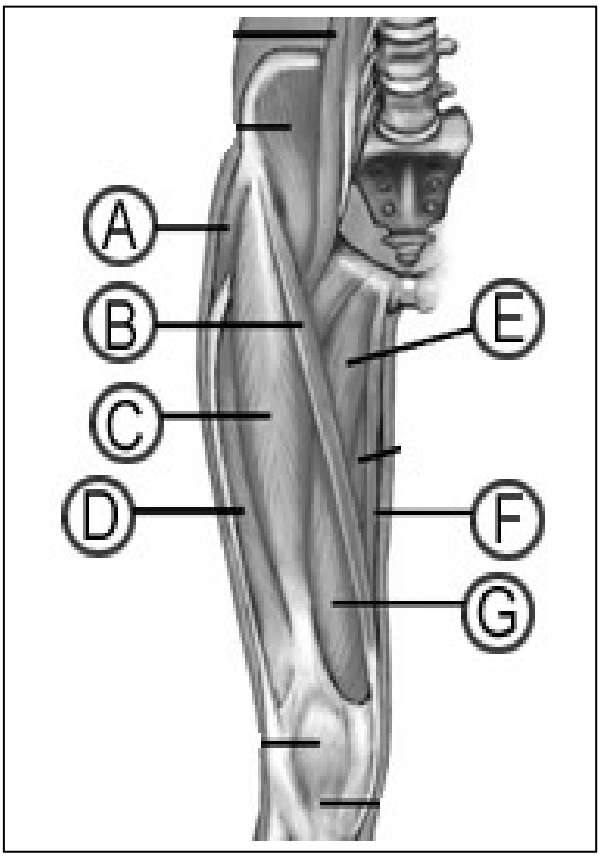

A. _____

E. _____

F. _____

G. _____

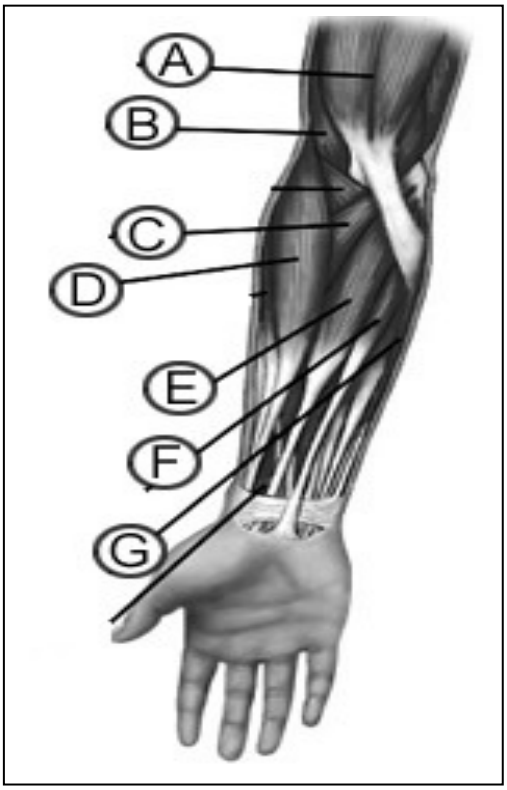

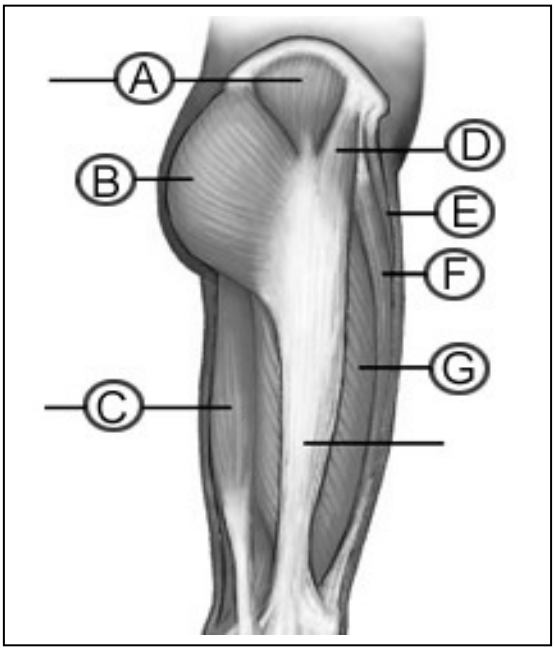

B. _____

C. _____

F. _____

G. _____

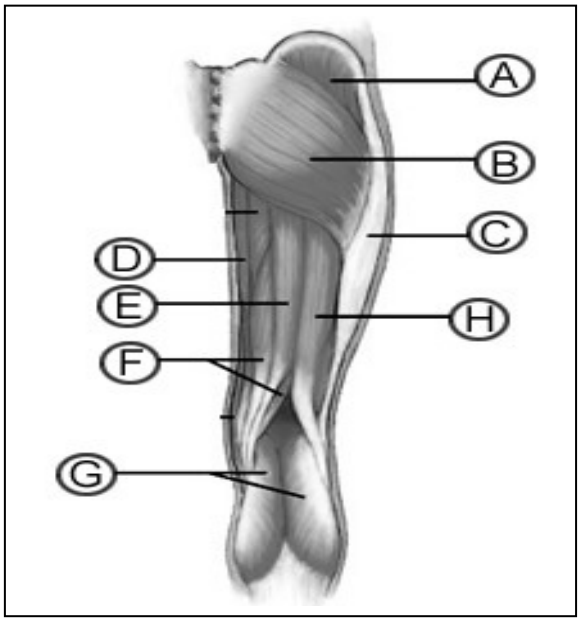

B. _____

E. _____

F. _____

G. _____

H. _____

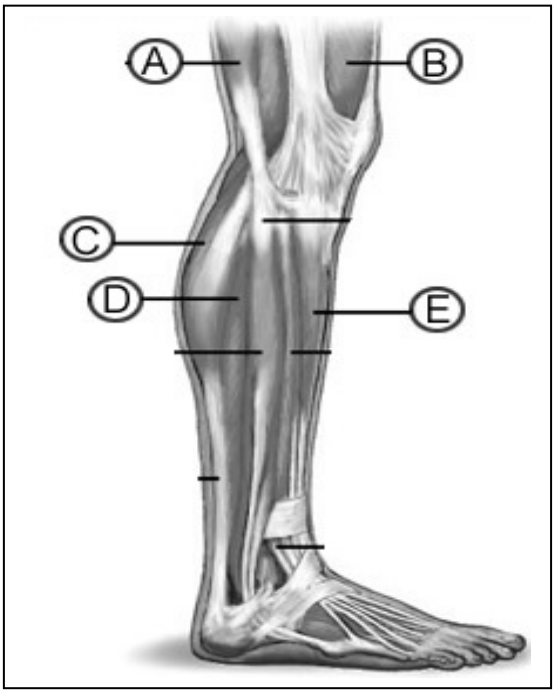

A. _____

B. _____

C. _____

D. _____

E. _____

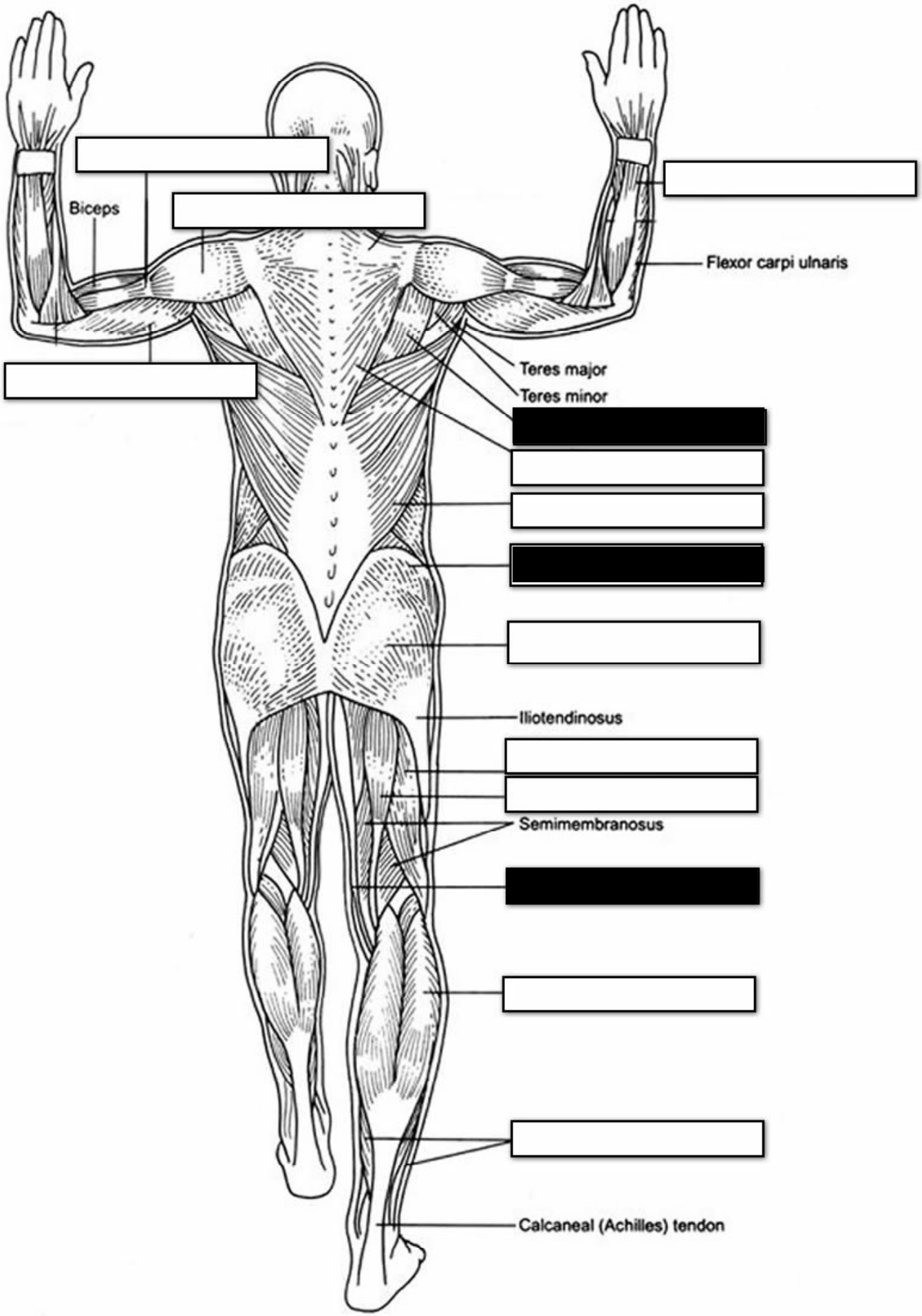
Biceps
Flexor carpi ulnaris
Teres major
Teres minor
Iliotendinosus
Semimembranosus
Calcaneal (Achilles) tendon

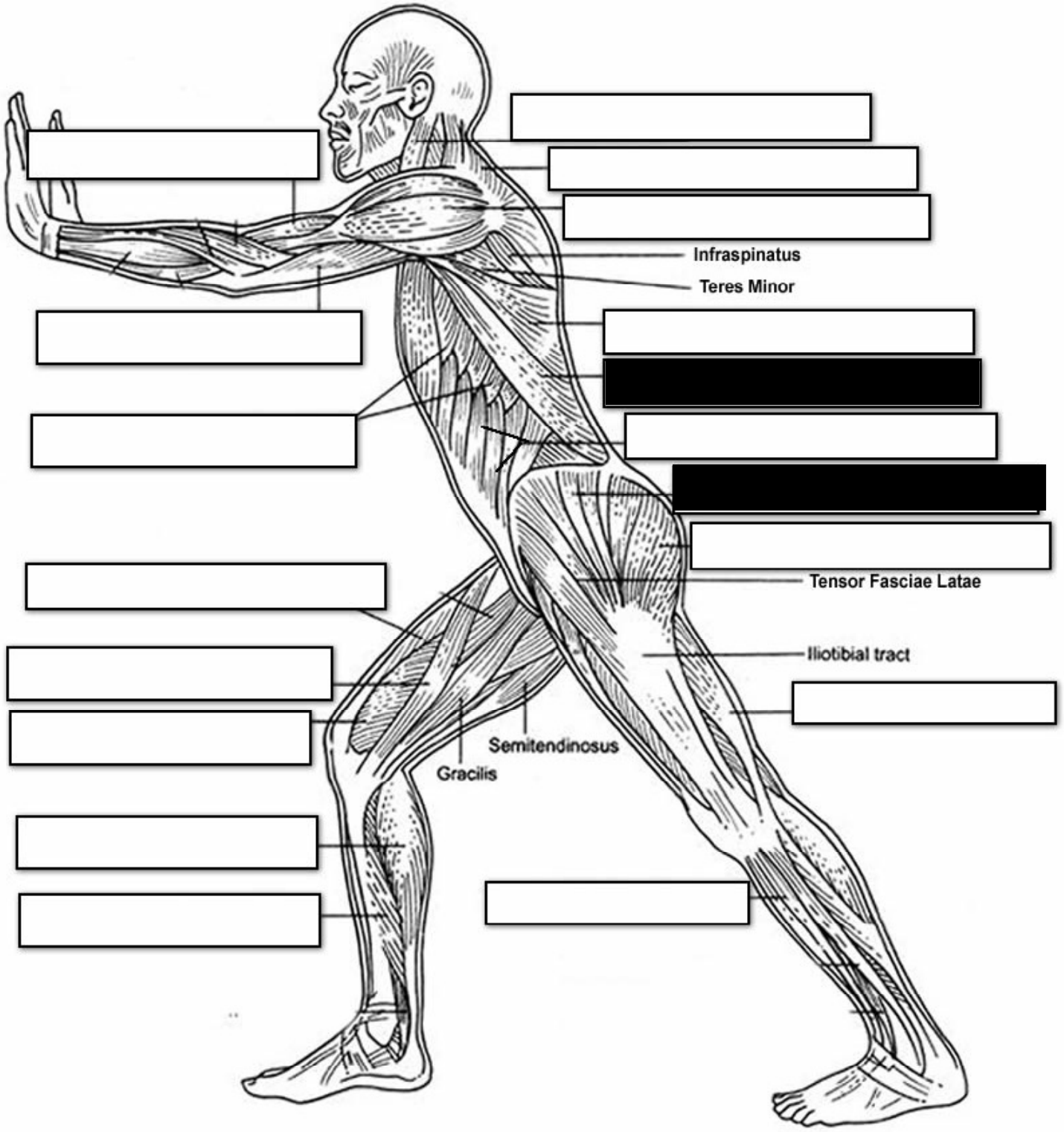
Infraspinatus
Teres Minor
Tensor Fasciae Latae
Iliotibial tract
Semitendinosus
Gracilis

Muscle Identification Activity

Name: _____ Period:_____ Date: _____

Directions: Identify and label the following muscles

A. _____

C. _____

D. _____

G. _____

H. _____

I. _____

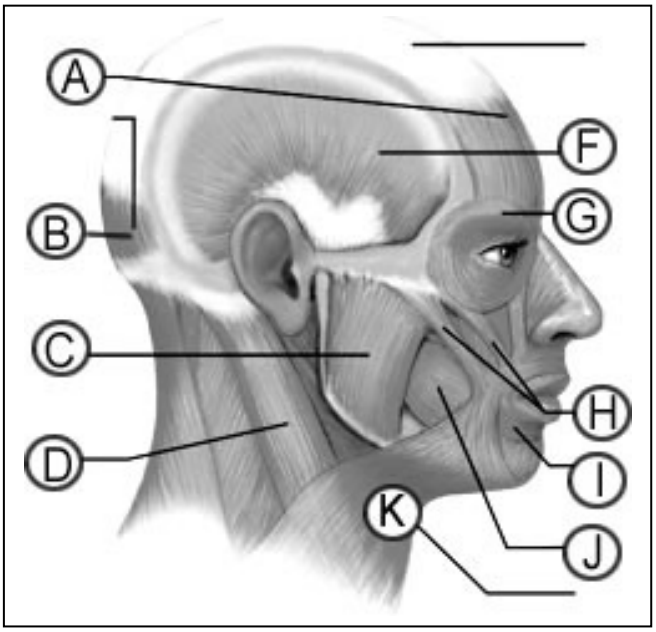

On the picture, circle where the *orbicularis oris* is located.

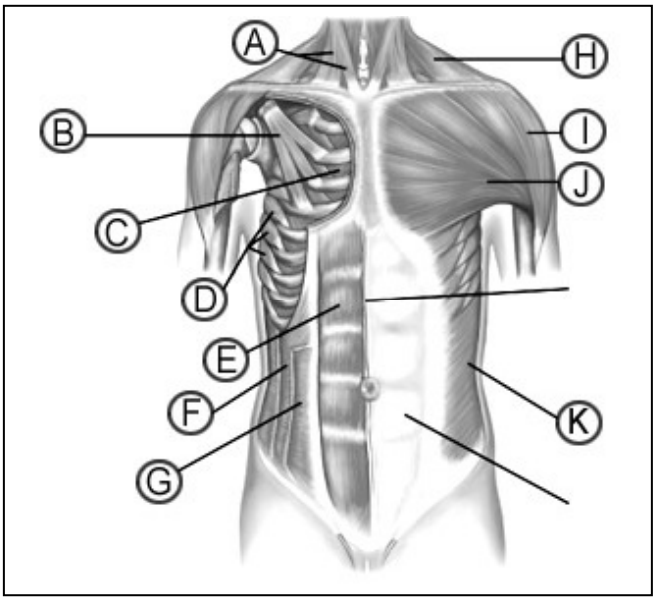

A. _____

C. _____

D. _____

E. _____

F. _____

G. _____

H. _____

I. _____

J. _____

K. _____

A. _____

B. _____

C. _____

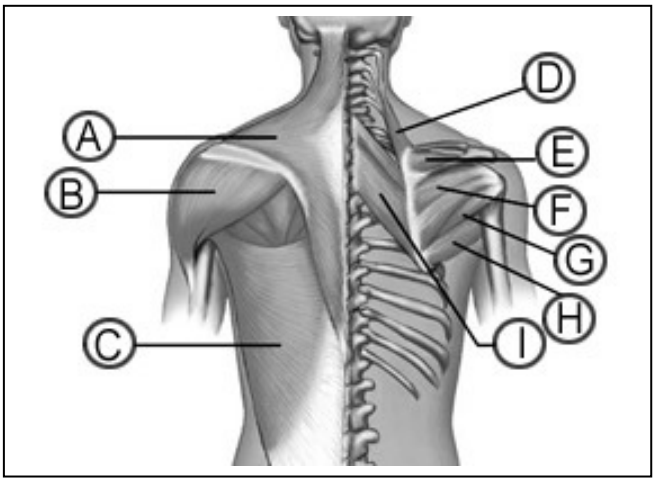

A. _____

C. _____

D. _____

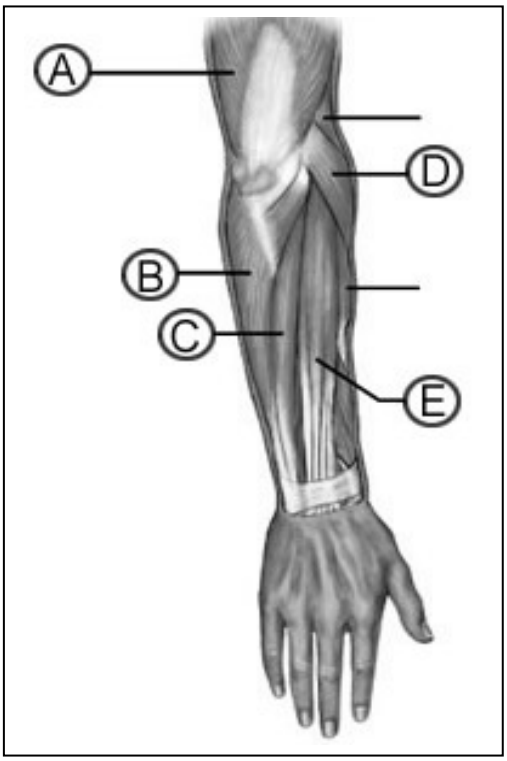

B. _____

C. _____

D. _____

G. _____

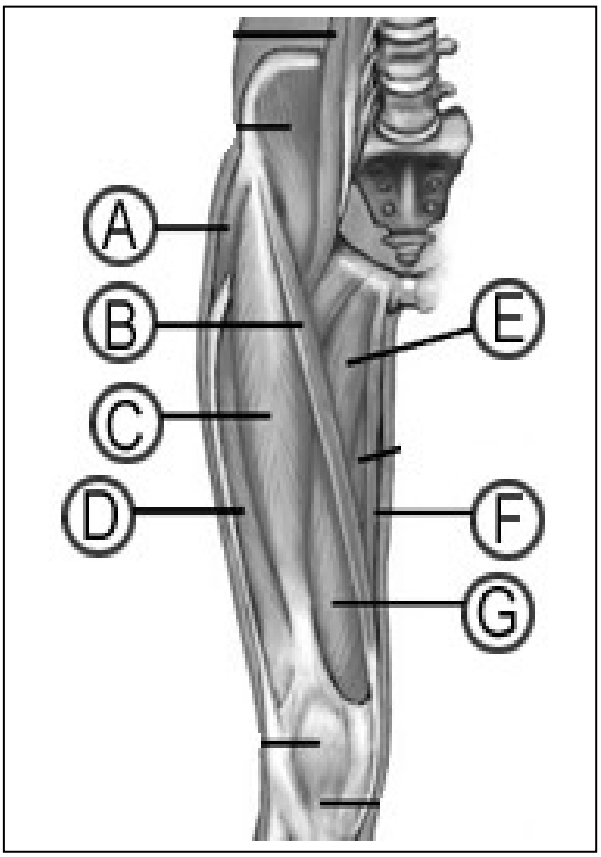

Describe where the vastus intermedius is located.

A. _____

E. _____

F. _____

G. _____

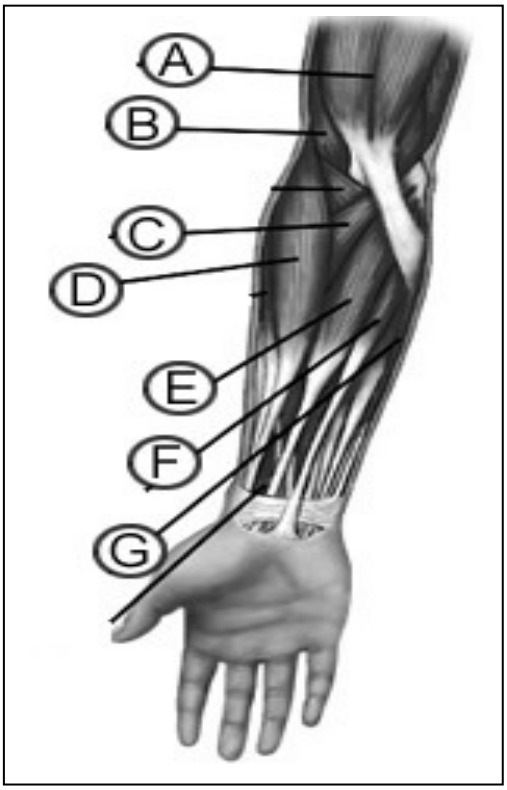

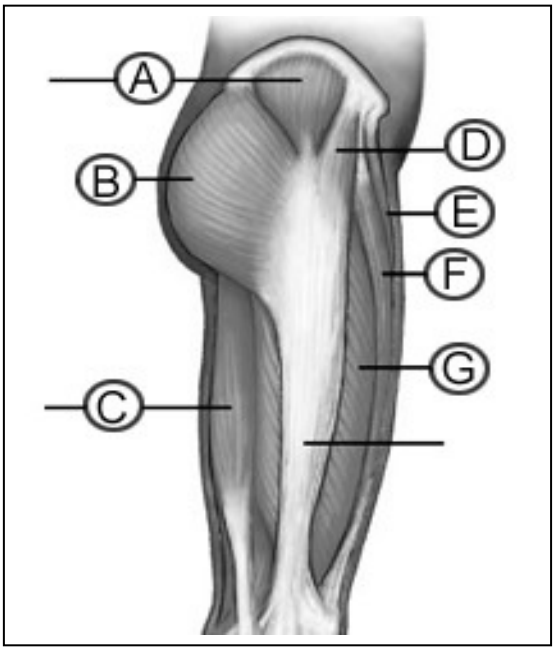

B. _____

C. _____

F. _____

G. _____

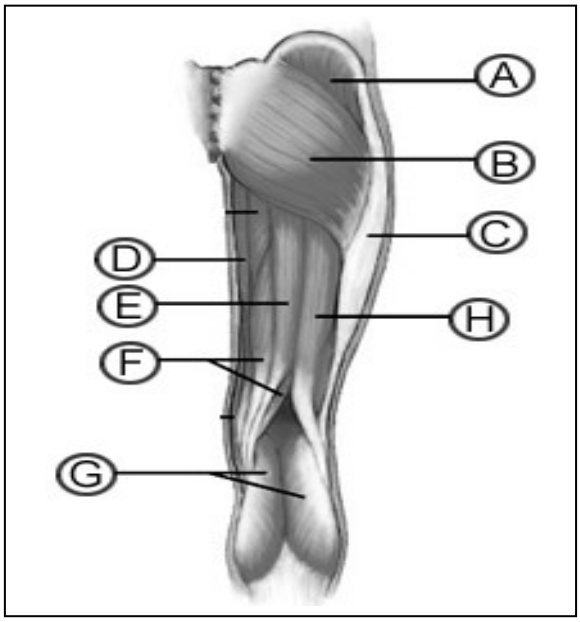

B. _____

E. _____

F. _____

G. _____

H. _____

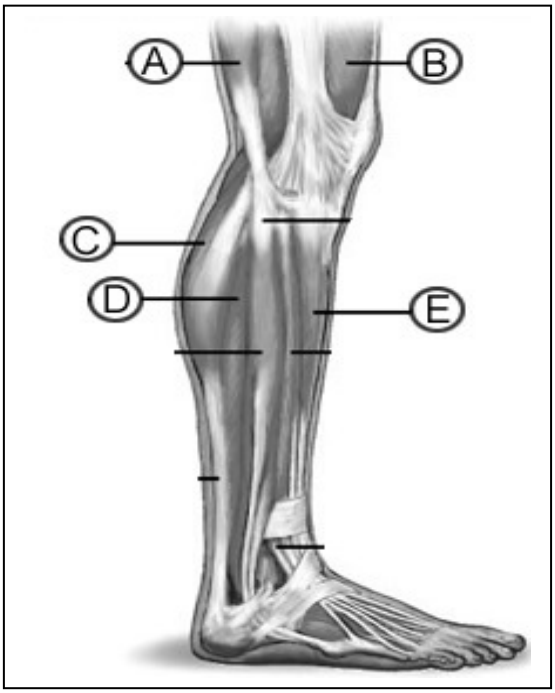

A. _____

B. _____

C. _____

D. _____

E. _____

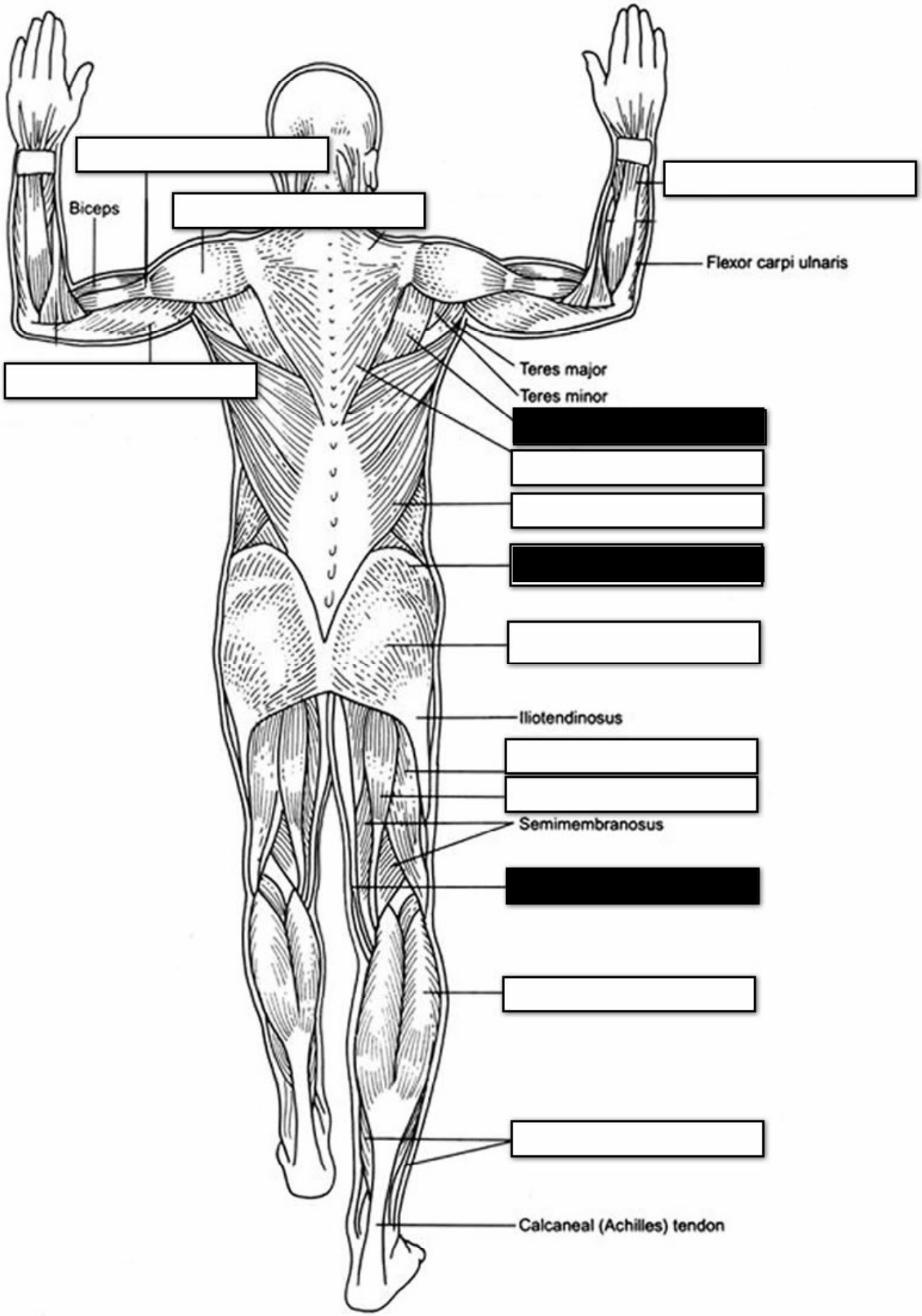
Biceps
Flexor carpi ulnaris
Teres major
Teres minor
Iliotendinosus
Semimembranosus
Calcaneal (Achilles) tendon

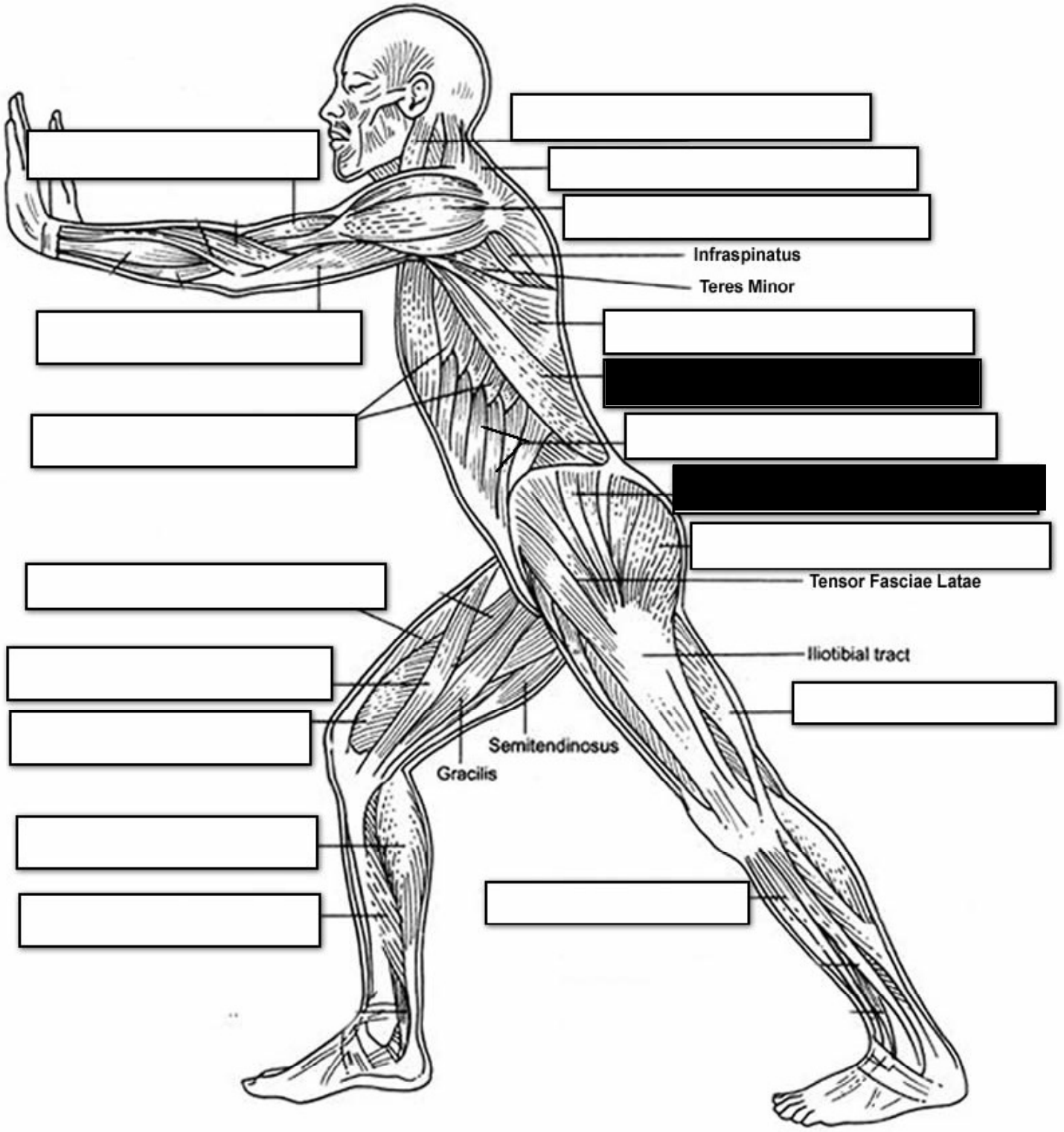
Infraspinatus
Teres Minor
Tensor Fasciae Latae
Iliotibial tract
Semitendinosus
Gracilis

Muscle Identification Activity

Name: _____ Period:_____ Date: _____

Directions: Identify and label the following muscles

A. _____

C. _____

D. _____

G. _____

H. _____

I. _____

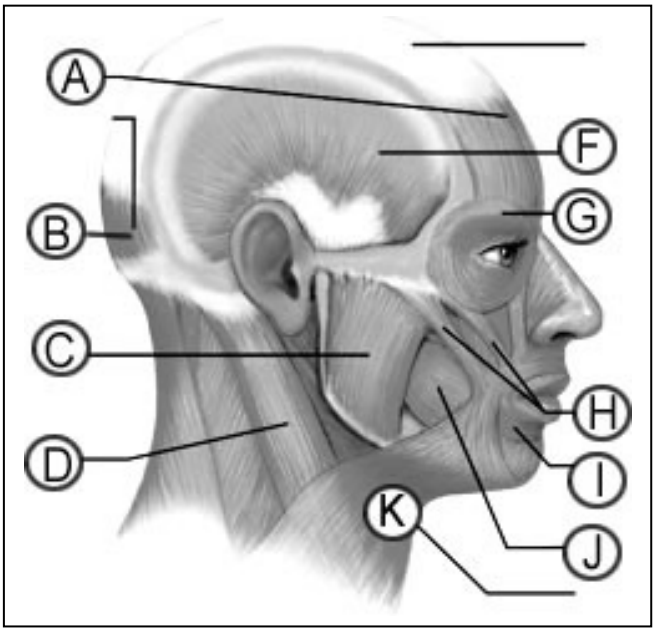

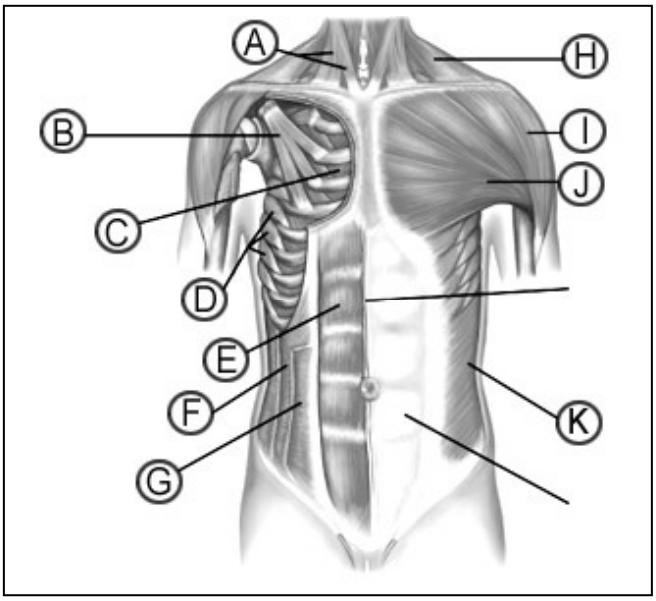

On the picture, circle where the *orbicularis oris* is located.

A. _____

C. _____

D. _____

E. _____

F. _____

G. _____

H. _____

I. _____

J. _____

K. _____

A. _____

B. _____

C. _____

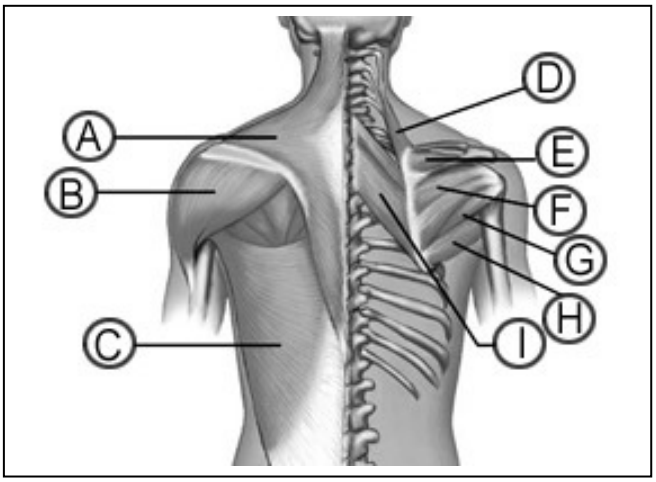

A. _____

C. _____

D. _____

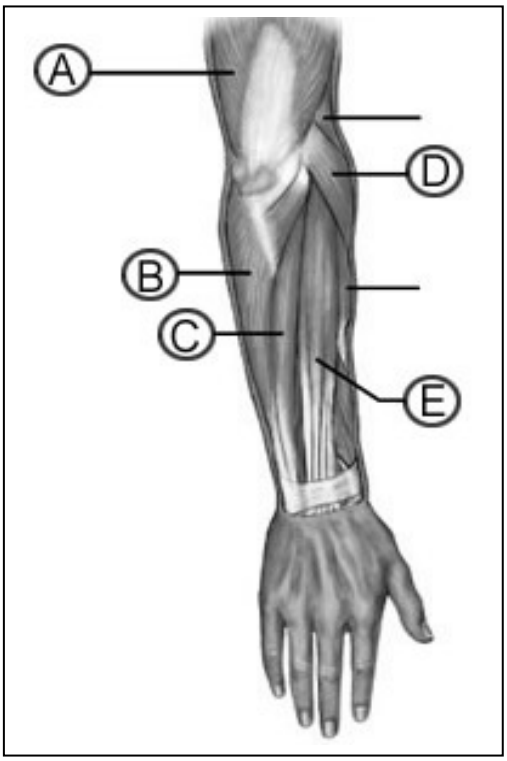

B. _____

C. _____

D. _____

G. _____

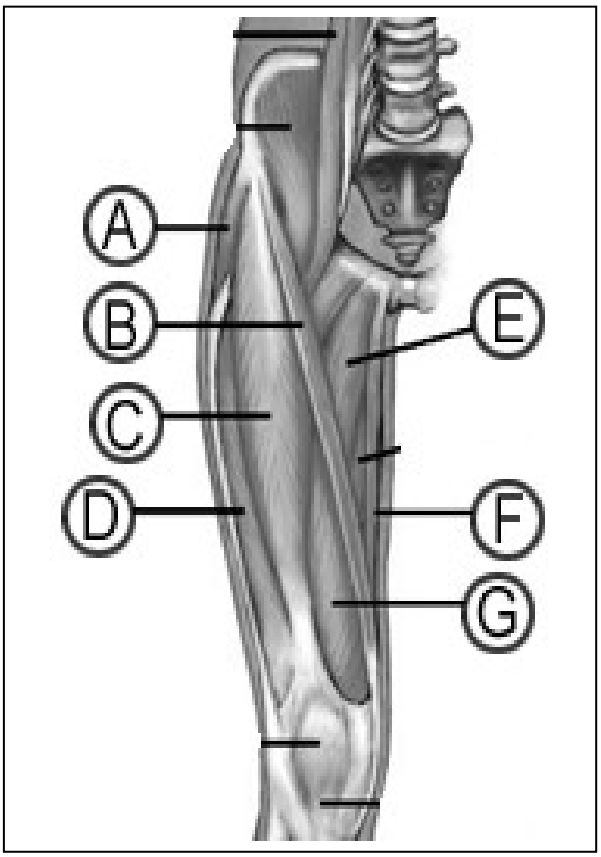

Describe where the vastus intermedius is located.

A. _____

E. _____

F. _____

G. _____

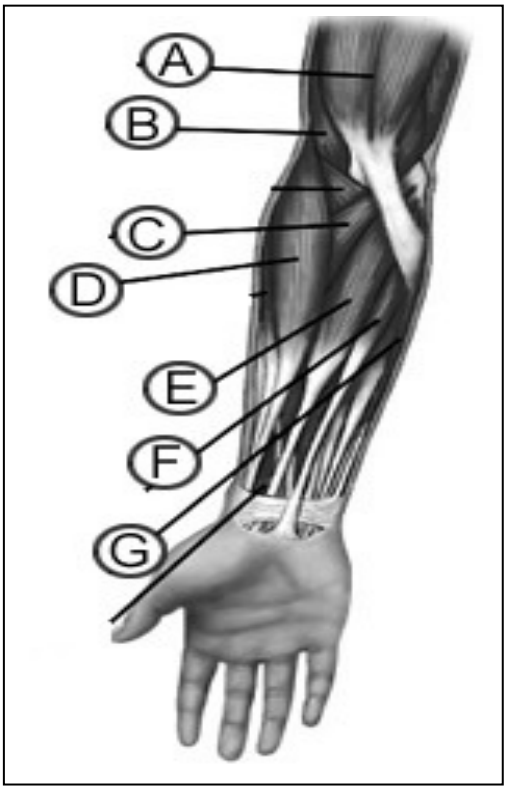

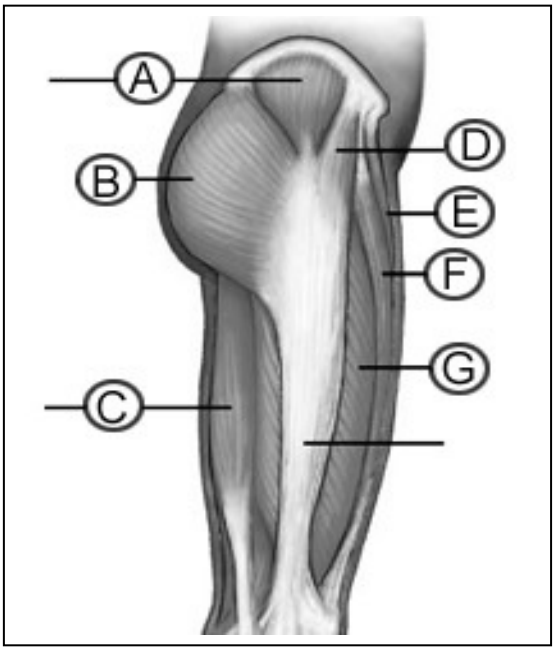

B. _____

C. _____

F. _____

G. _____

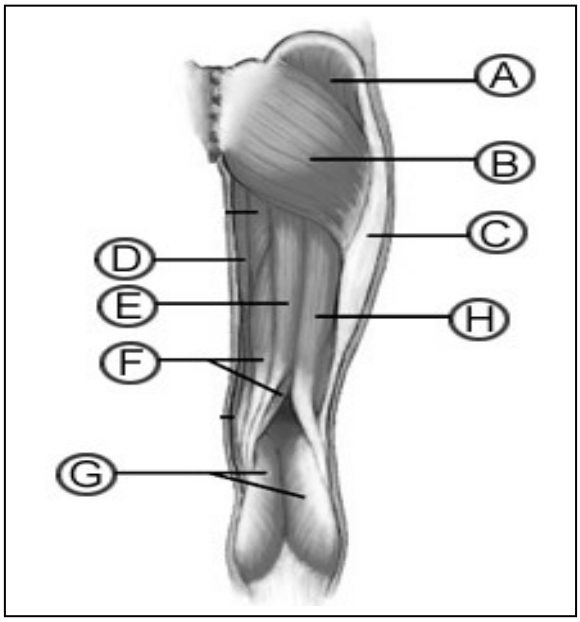

B. _____

E. _____

F. _____

G. _____

H. _____

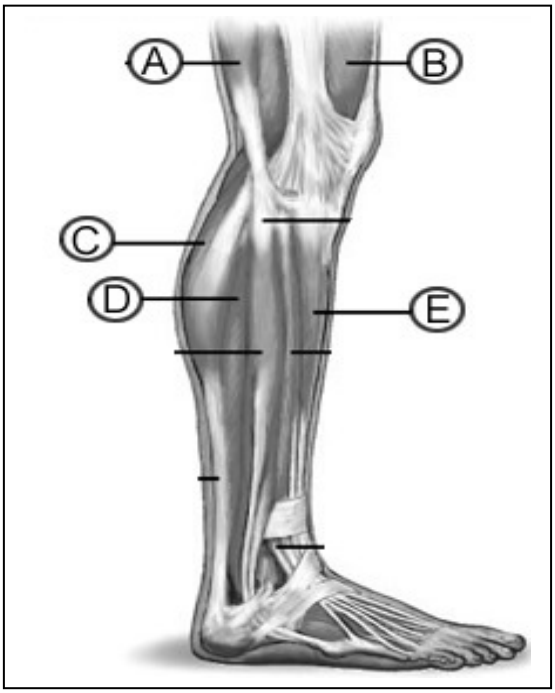

A. _____

B. _____

C. _____

D. _____

E. _____

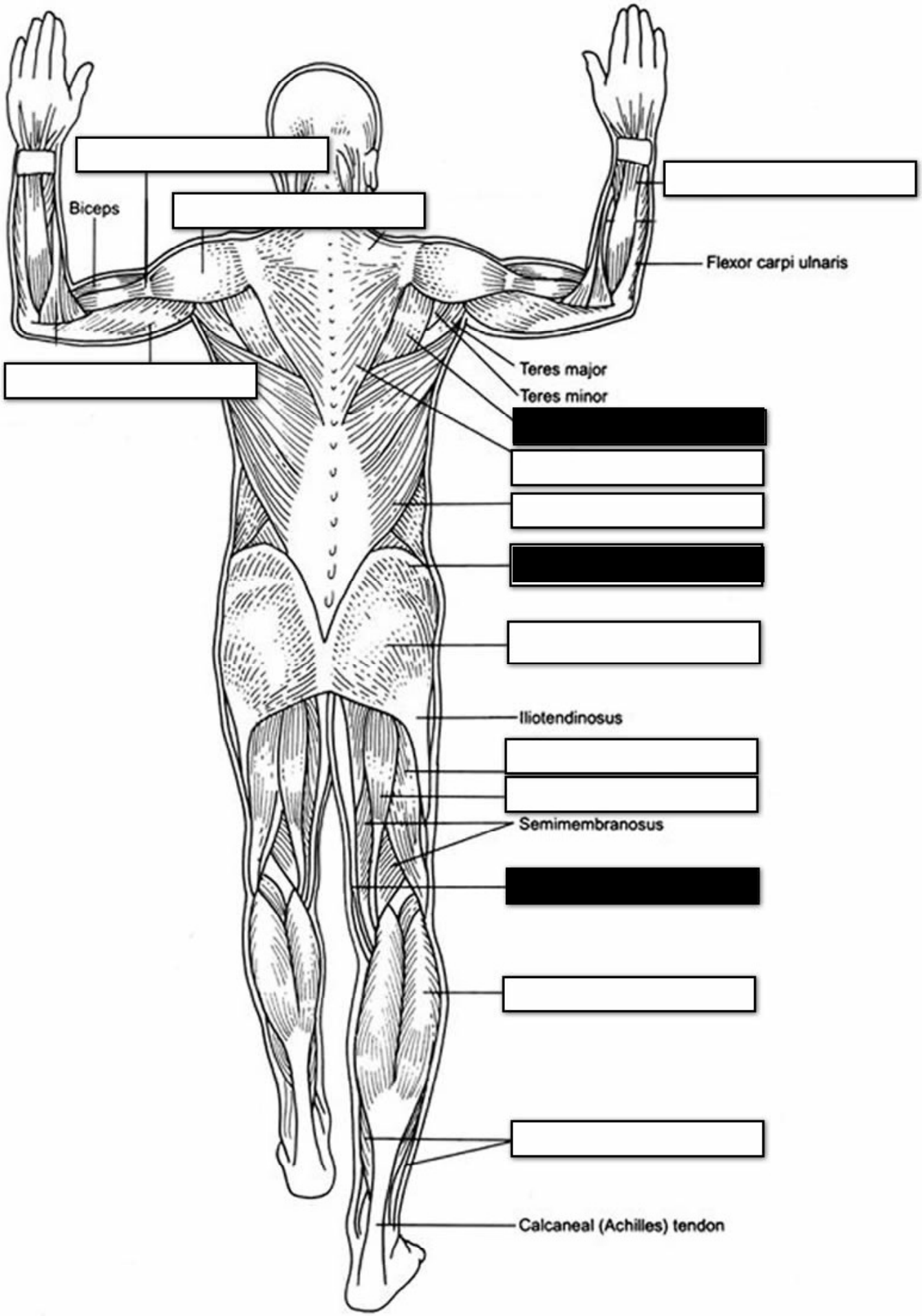
Biceps
Flexor carpi ulnaris
Teres major
Teres minor
Iliotendinosus
Semimembranosus
Calcaneal (Achilles) tendon

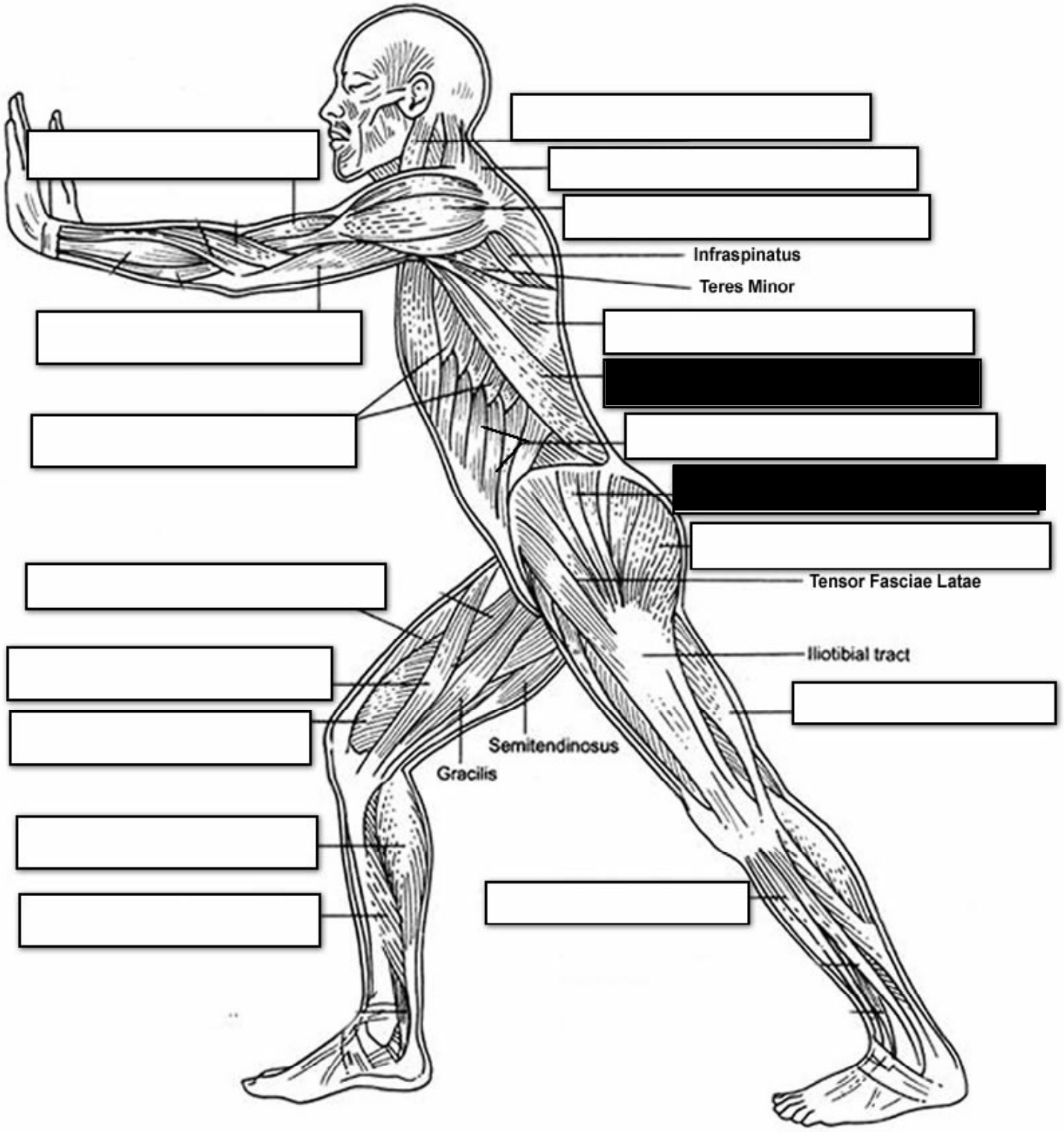
Infraspinatus
Teres Minor
Tensor Fasciae Latae
Iliotibial tract
Semitendinosus
Gracilis

Muscle Identification Activity

Name: _____ Period:_____ Date: _____

Directions: Identify and label the following muscles

A. _____

C. _____

D. _____

G. _____

H. _____

I. _____

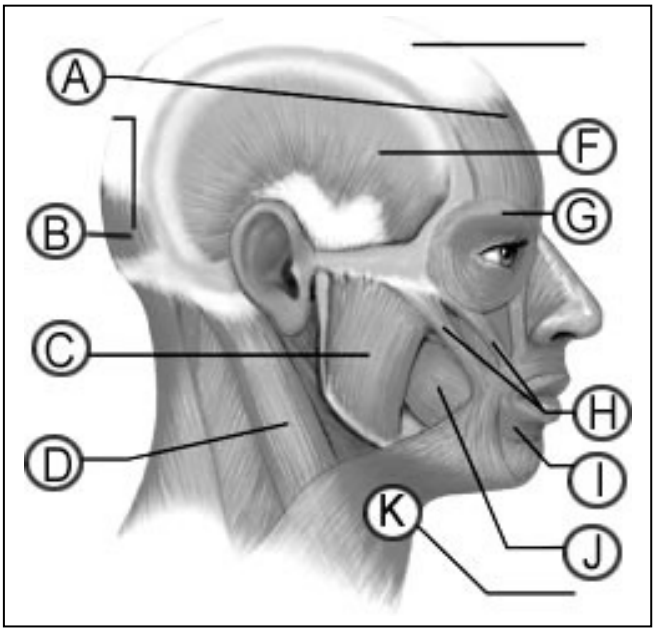

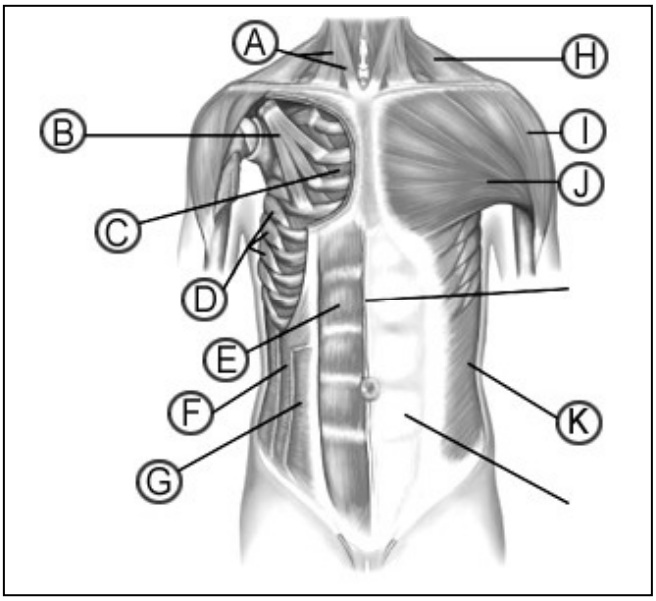

On the picture, circle where the *orbicularis oris* is located.

A. _____

C. _____

D. _____

E. _____

F. _____

G. _____

H. _____

I. _____

J. _____

K. _____

A. _____

B. _____

C. _____

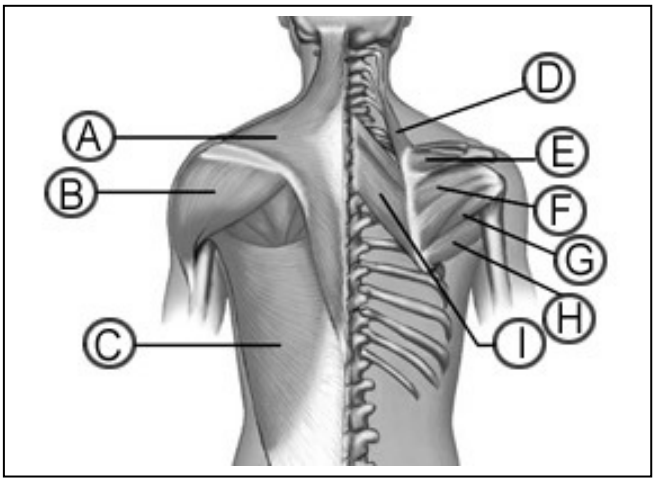

A. _____

C. _____

D. _____

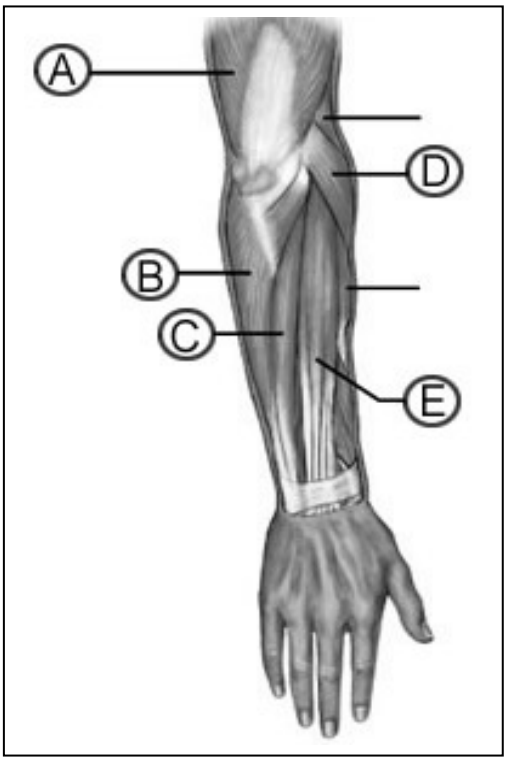

B. _____

C. _____

D. _____

G. _____

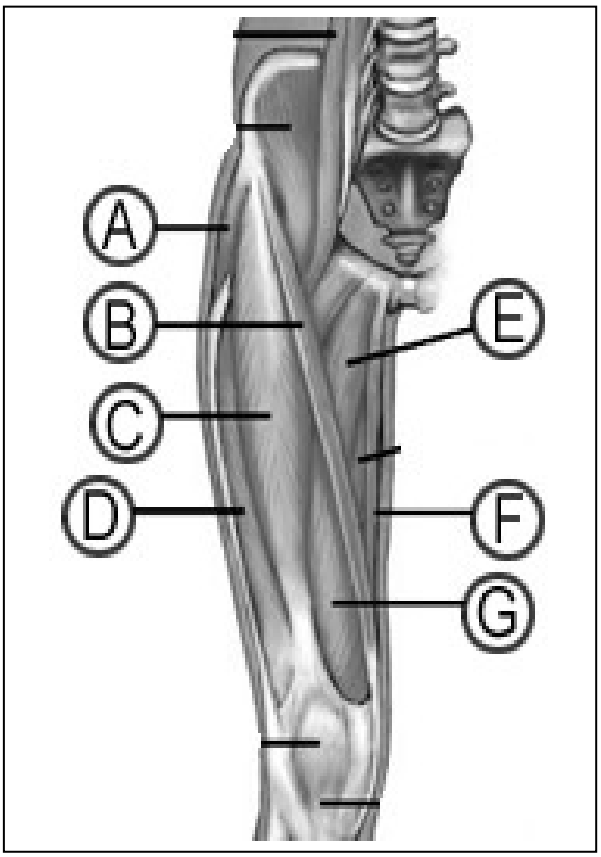

Describe where the vastus intermedius is located.

A. _____

E. _____

F. _____

G. _____

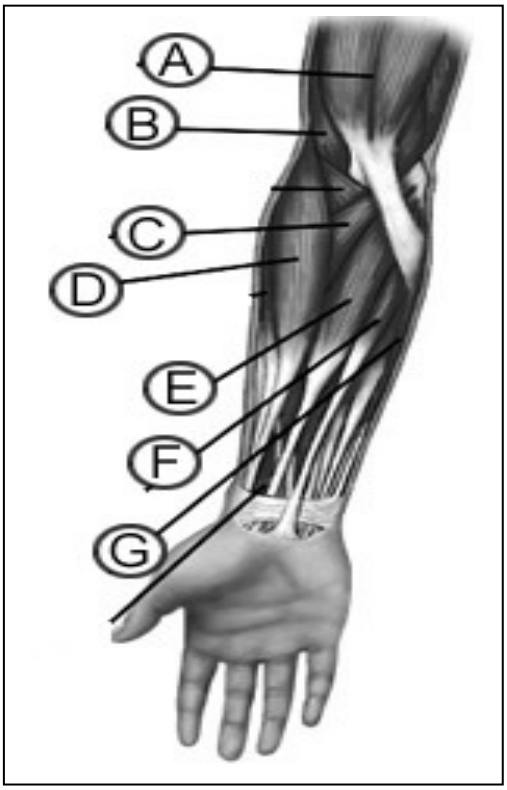

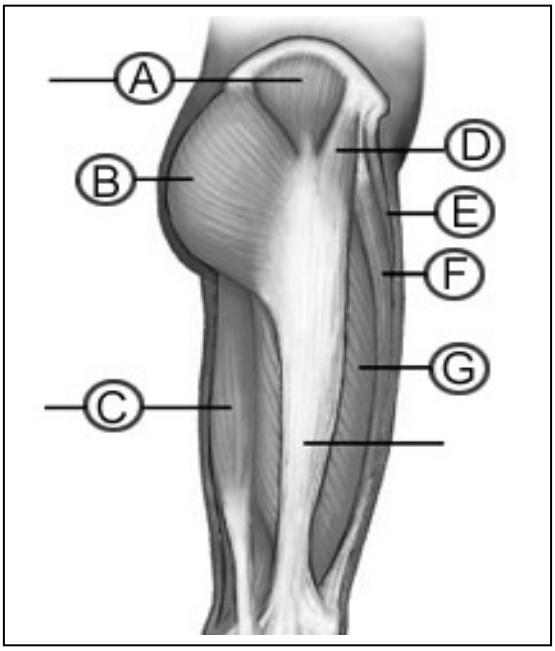

B. _____

C. _____

F. _____

G. _____

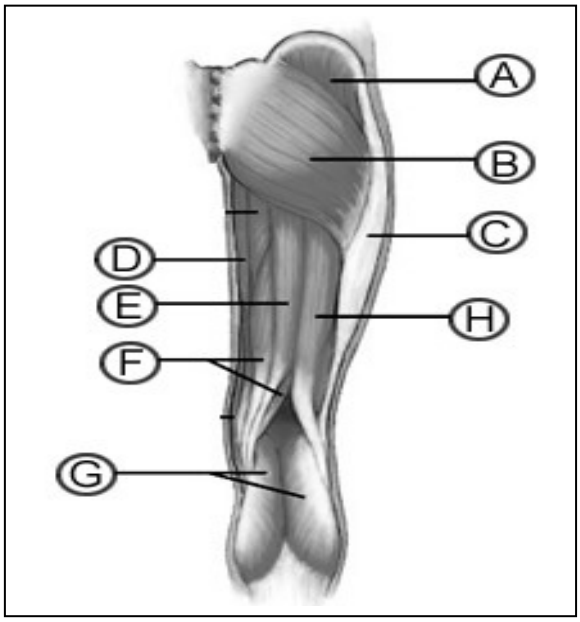

B. _____

E. _____

F. _____

G. _____

H. _____

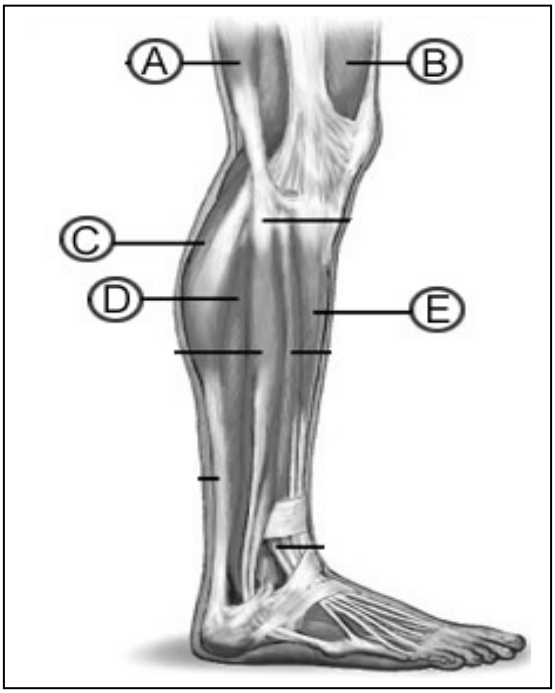

A. _____

B. _____

C. _____

D. _____

E. _____

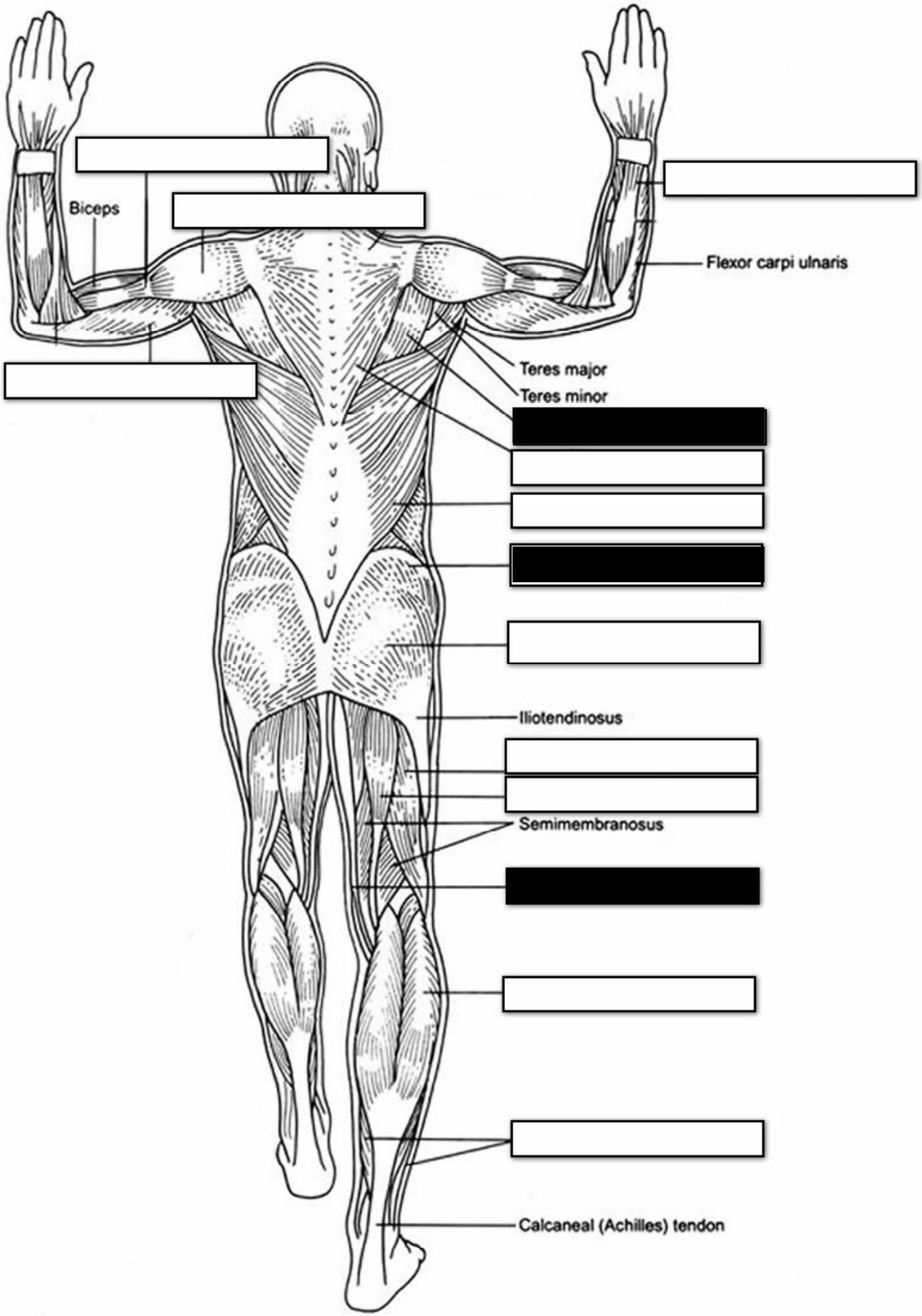
Biceps
Flexor carpi ulnaris
Teres major
Teres minor
Iliotendinosus
Semimembranosus
Calcaneal (Achilles) tendon

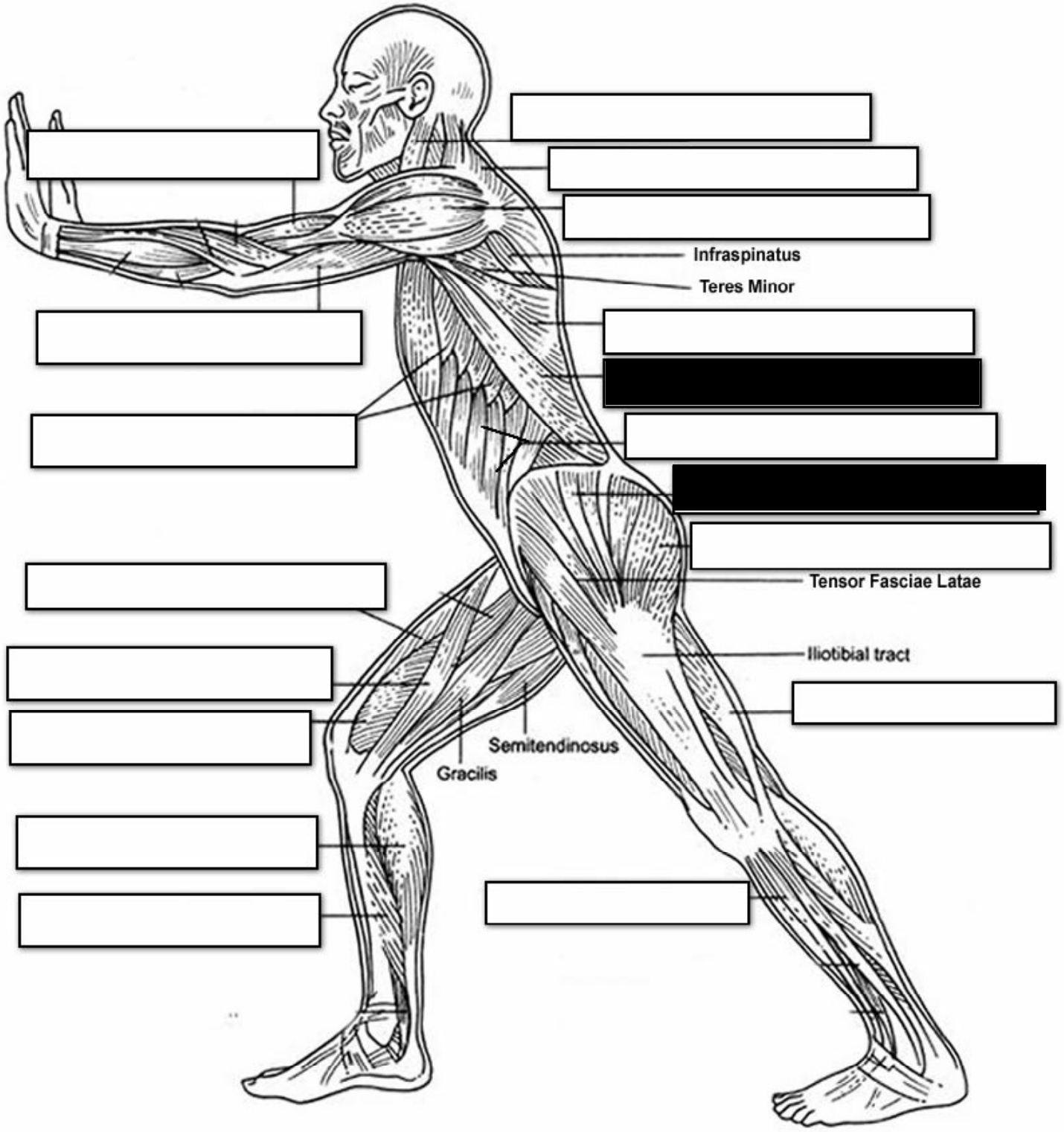
Infraspinatus
Teres Minor
Tensor Fasciae Latae
Iliotibial tract
Semitendinosus
Gracilis

Muscle Identification Activity

Name: _____ Period:_____ Date: _____

Directions: Identify and label the following muscles

A. _____

C. _____

D. _____

G. _____

H. _____

I. _____

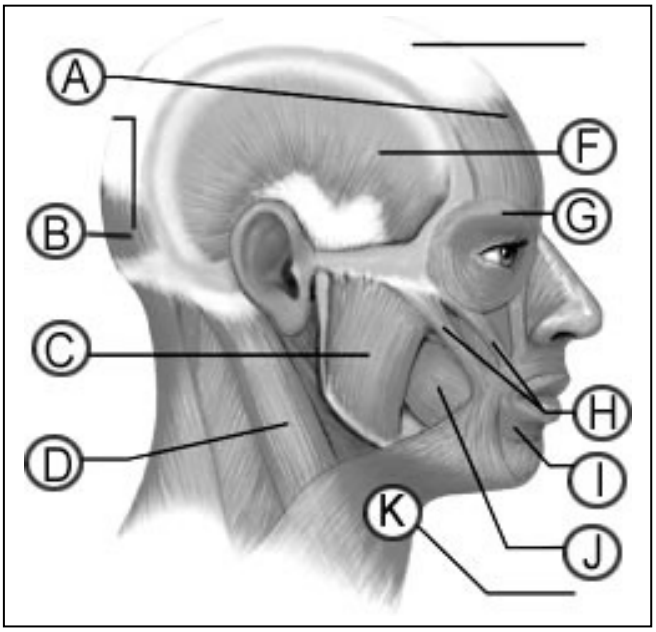

On the picture, circle where the *orbicularis oris* is located.

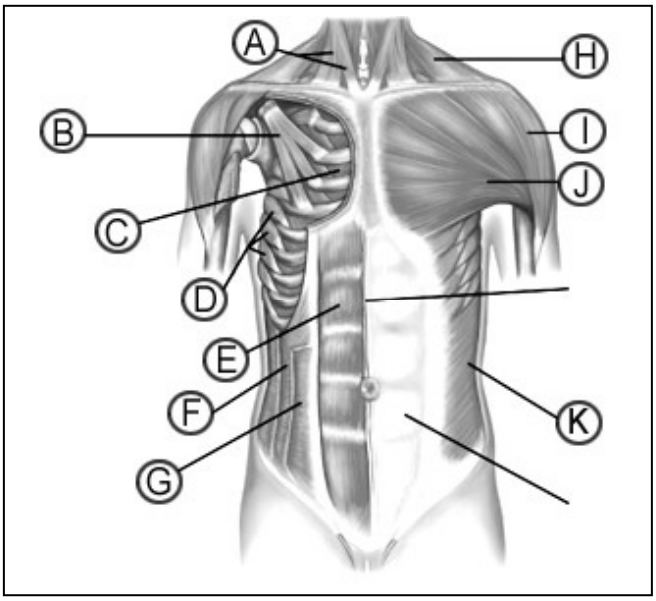

A. _____

C. _____

D. _____

E. _____

F. _____

G. _____

H. _____

I. _____

J. _____

K. _____

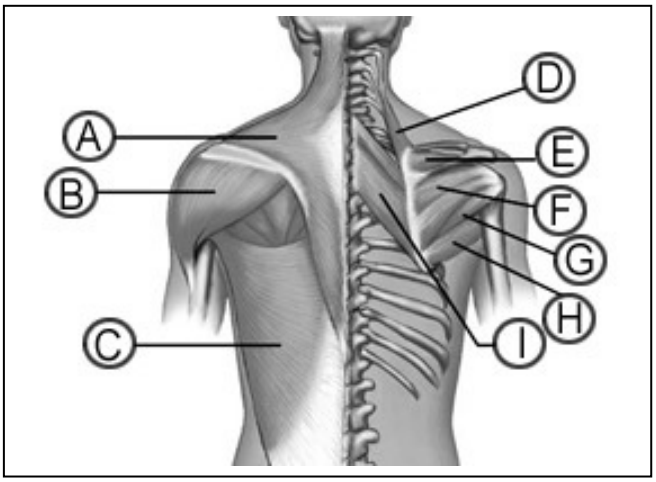

A. _____

B. _____

C. _____

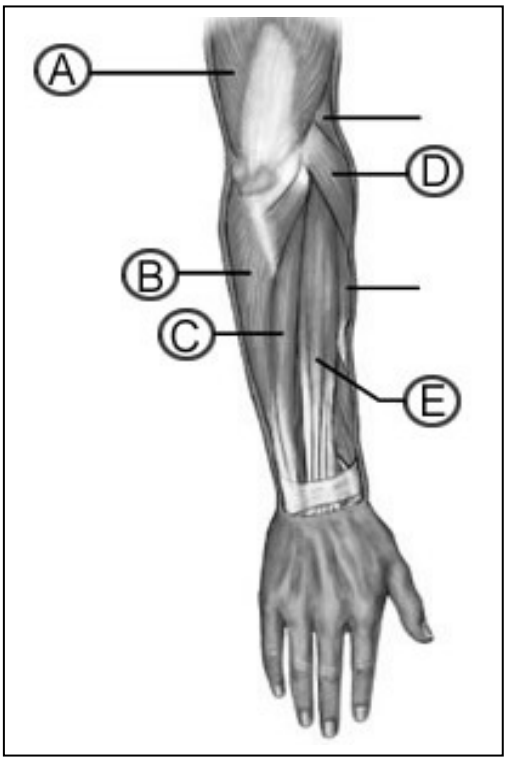

A. _____

C. _____

D. _____

B. _____

C. _____

D. _____

G. _____

Describe where the vastus intermedius is located.

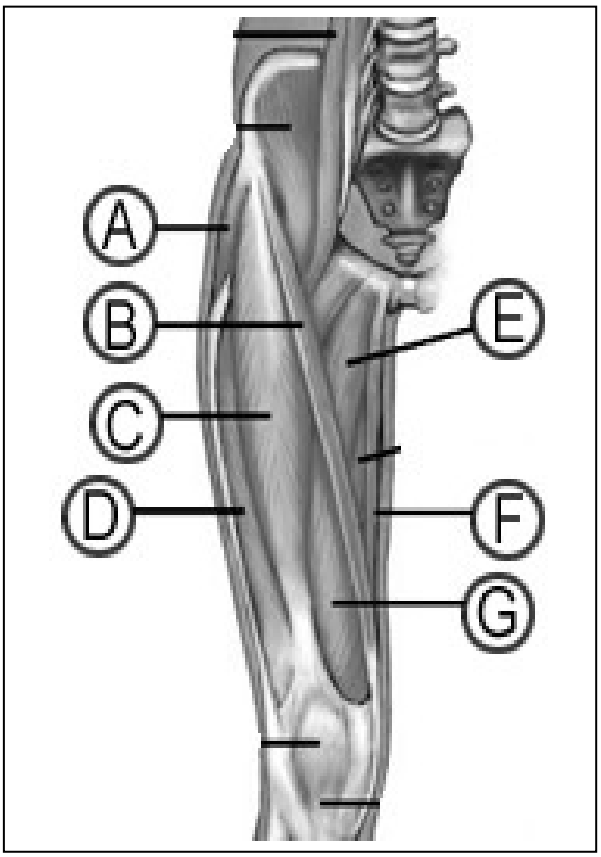

A. _____

E. _____

F. _____

G. _____

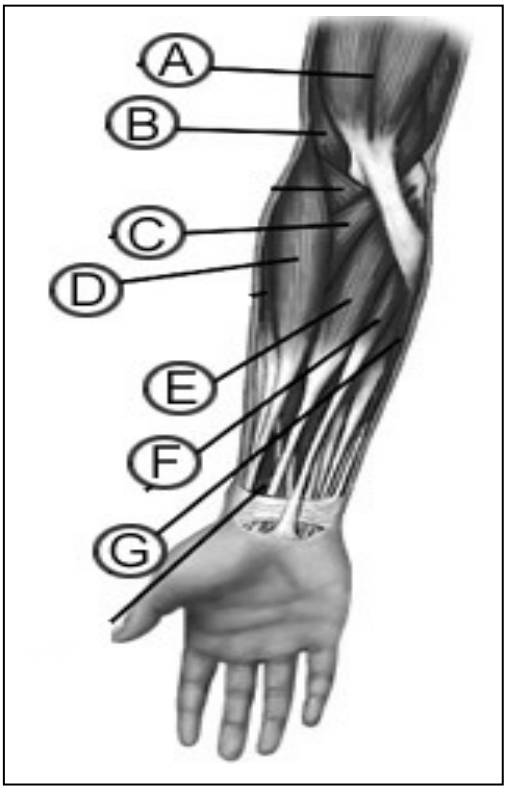

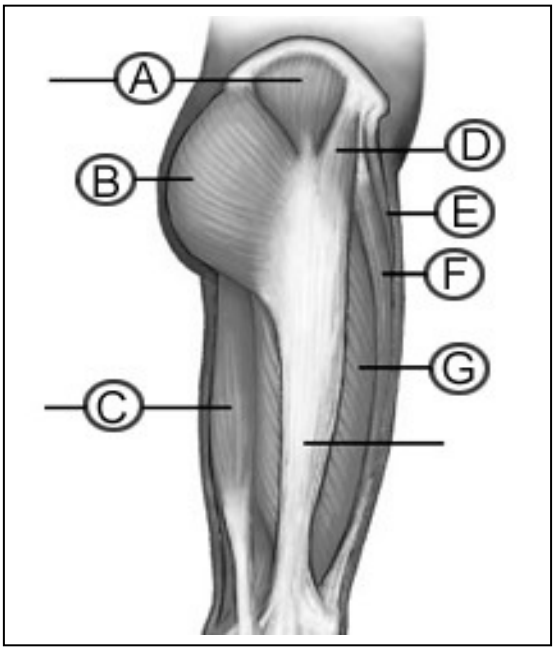

B. _____

C. _____

F. _____

G. _____

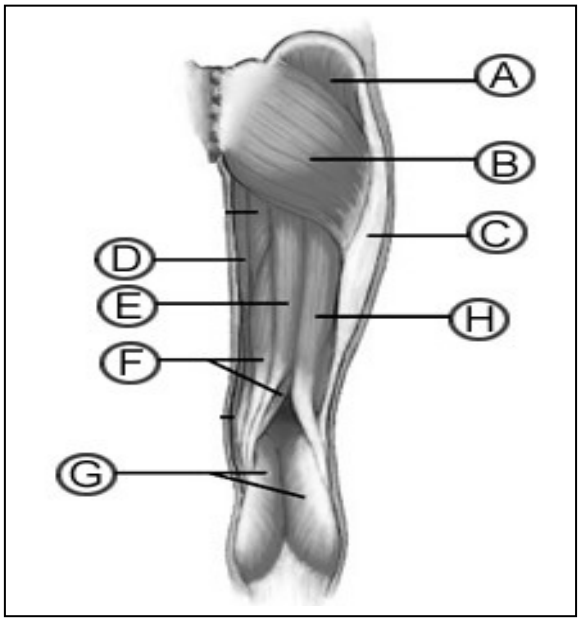

B. _____

E. _____

F. _____

G. _____

H. _____

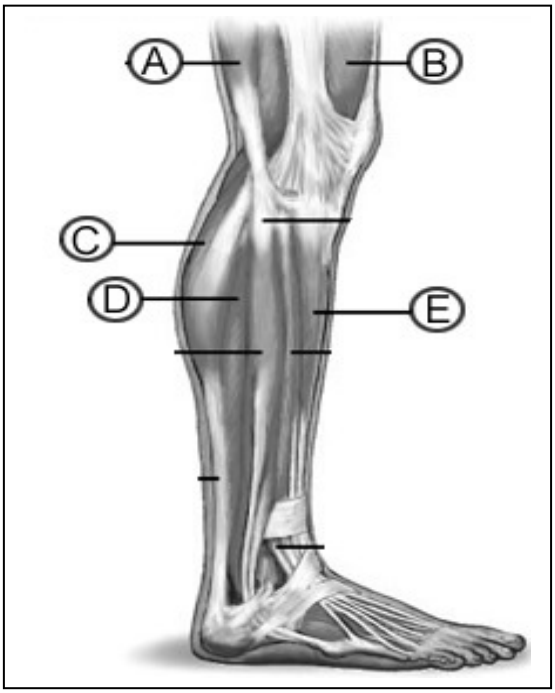

A. _____

B. _____

C. _____

D. _____

E. _____

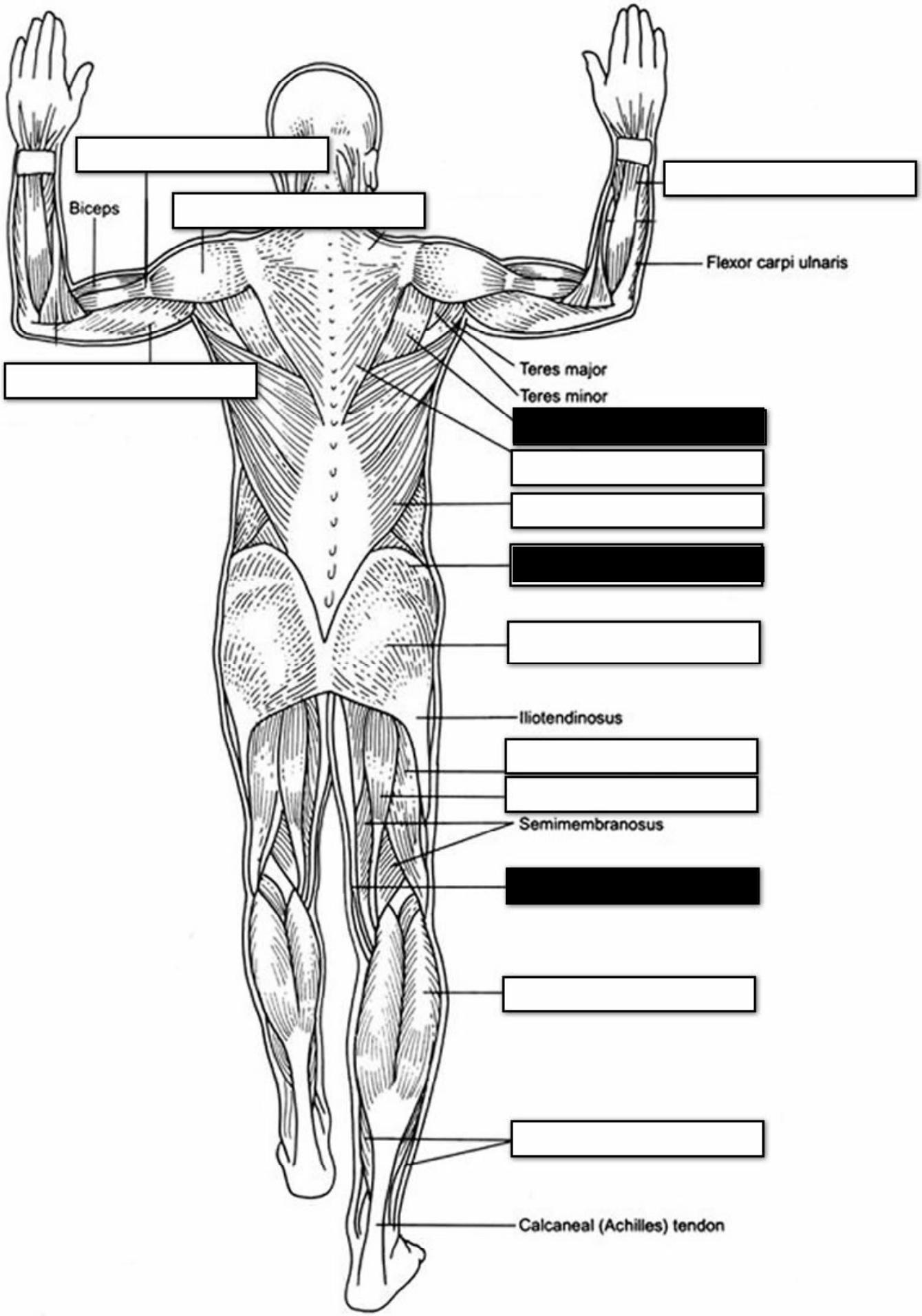
Biceps
Flexor carpi ulnaris
Teres major
Teres minor
Iliotendinosus
Semimembranosus
Calcaneal (Achilles) tendon

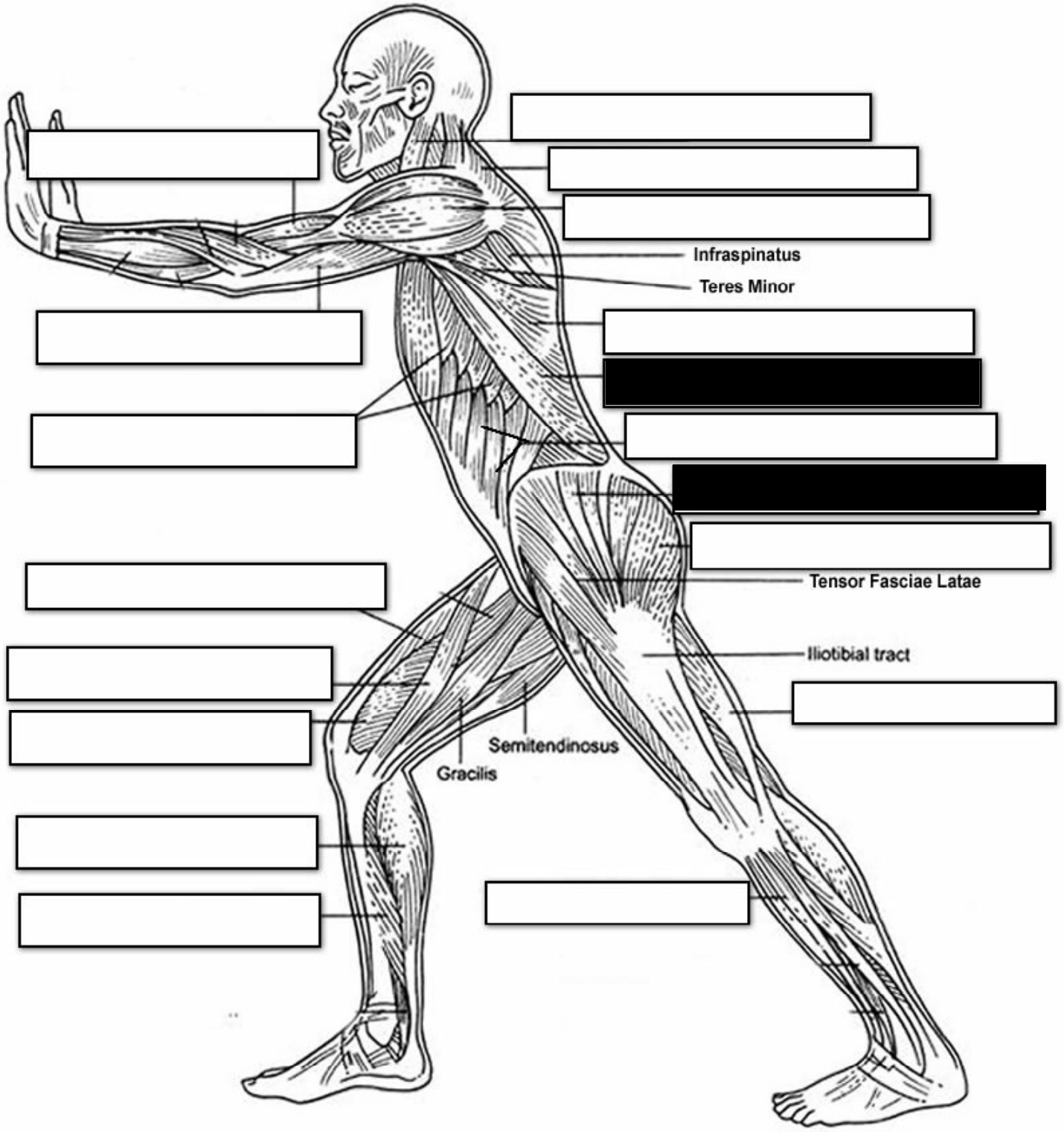
Infraspinatus
Teres Minor
Tensor Fasciae Latae
Iliotibial tract
Semitendinosus
Gracilis

Muscle Identification Activity

Name: _____ Period:_____ Date: _____

Directions: Identify and label the following muscles

A. _____

C. _____

D. _____

G. _____

H. _____

I. _____

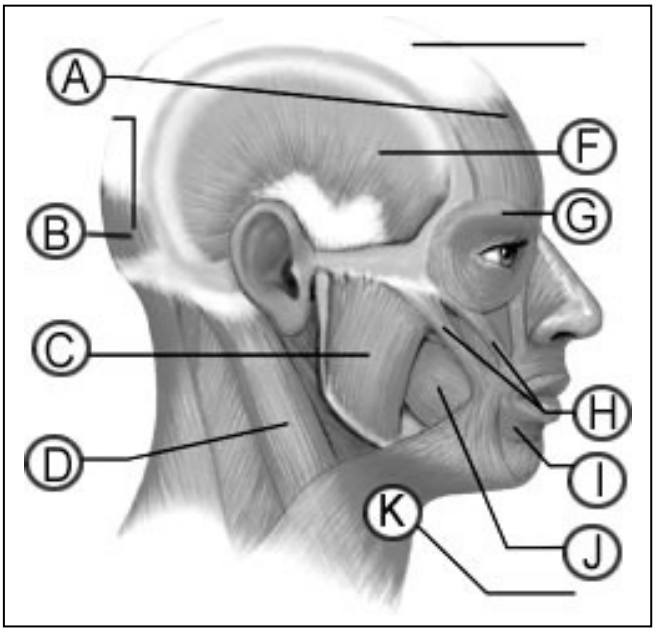

On the picture, circle where the *orbicularis oris* is located.

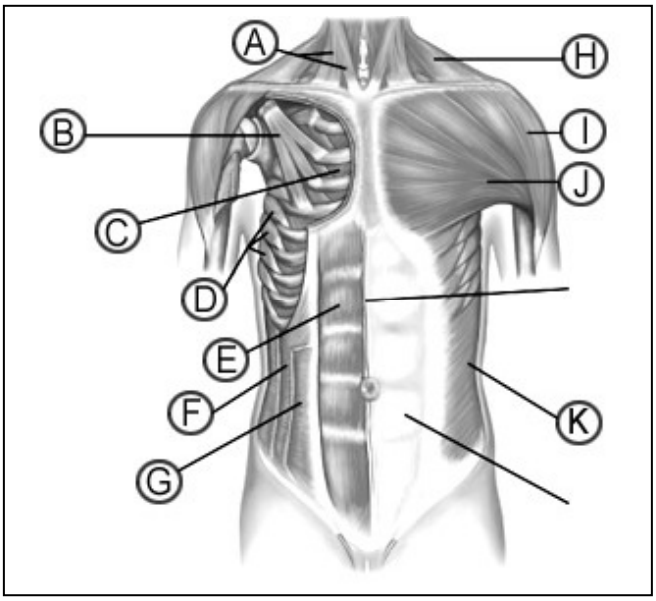

A. _____

C. _____

D. _____

E. _____

F. _____

G. _____

H. _____

I. _____

J. _____

K. _____

A. _____

B. _____

C. _____

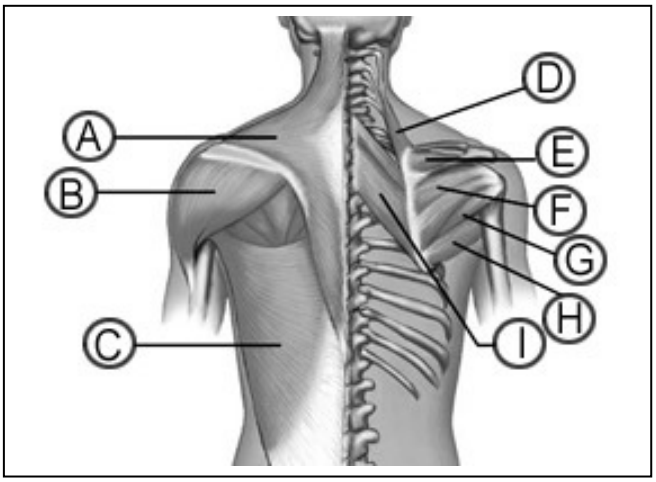

A. _____

C. _____

D. _____

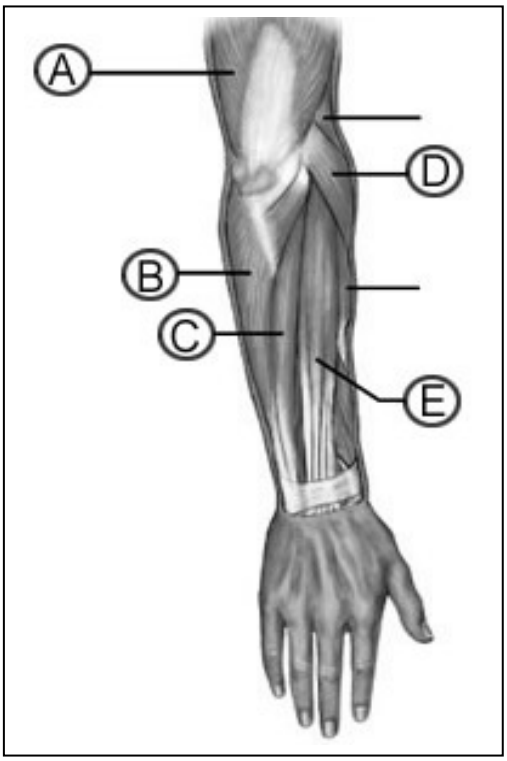

B. _____

C. _____

D. _____

G. _____

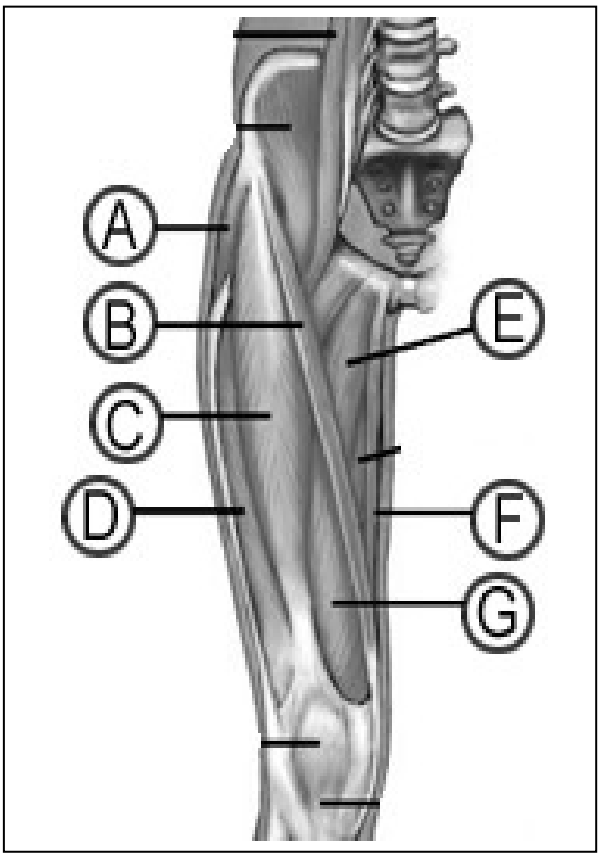

Describe where the vastus intermedius is located.

A. _____

E. _____

F. _____

G. _____

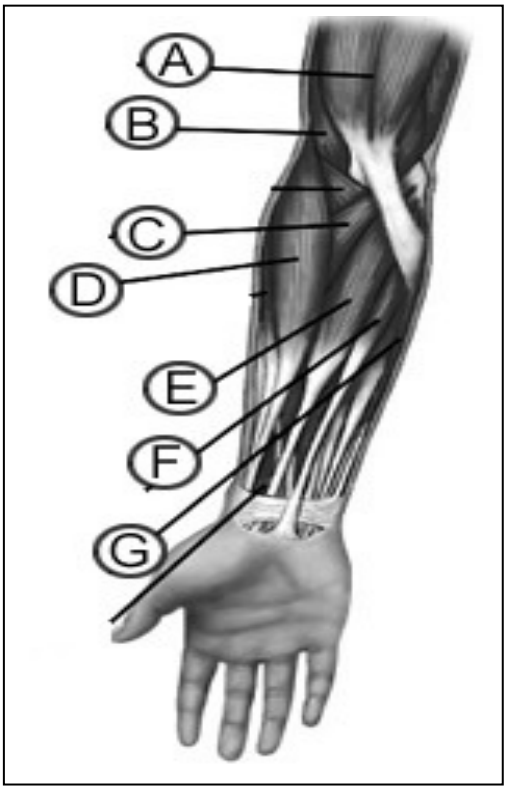

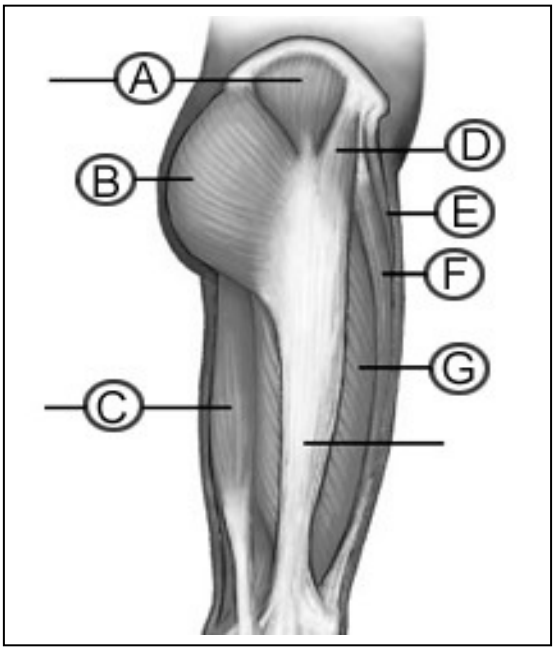

B. _____

C. _____

F. _____

G. _____

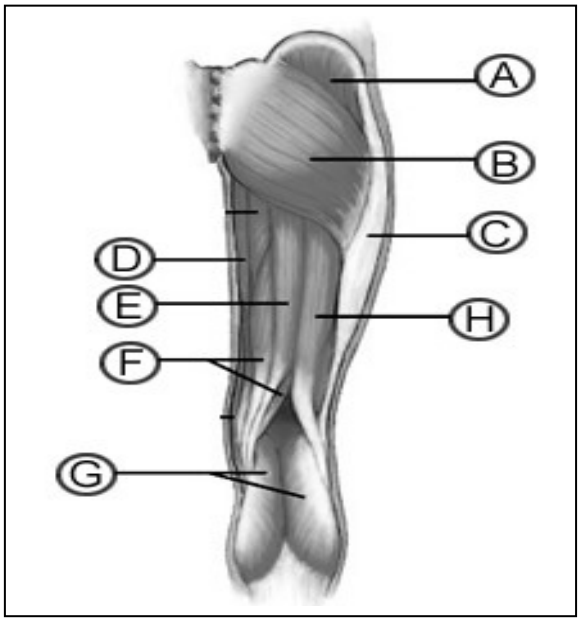

B. _____

E. _____

F. _____

G. _____

H. _____

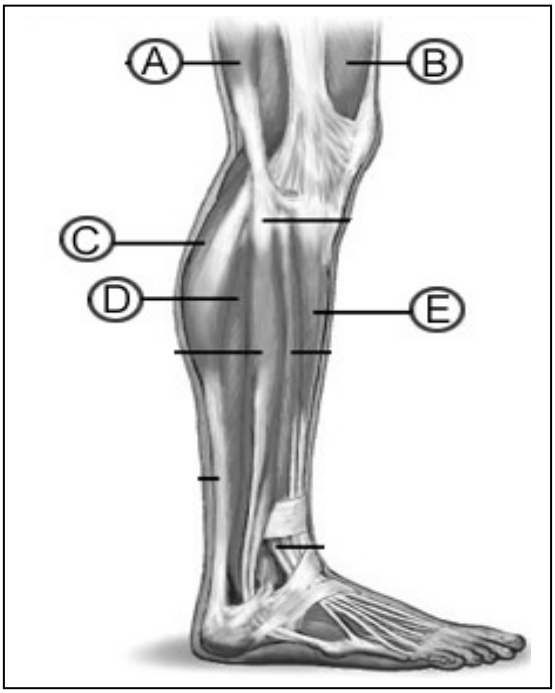

A. _____

B. _____

C. _____

D. _____

E. _____

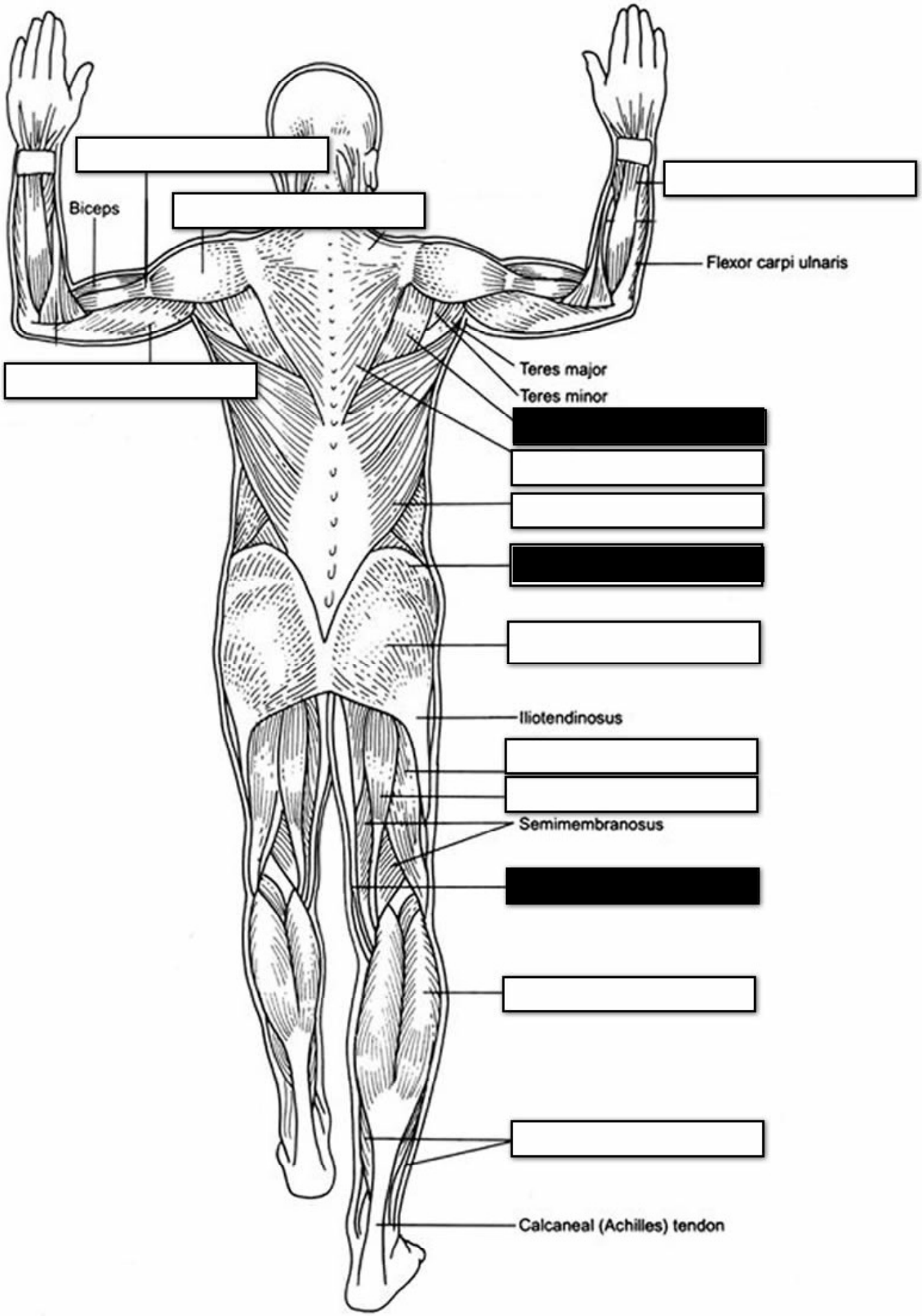
Biceps
Flexor carpi ulnaris
Teres major
Teres minor
Iliotendinosus
Semimembranosus
Calcaneal (Achilles) tendon

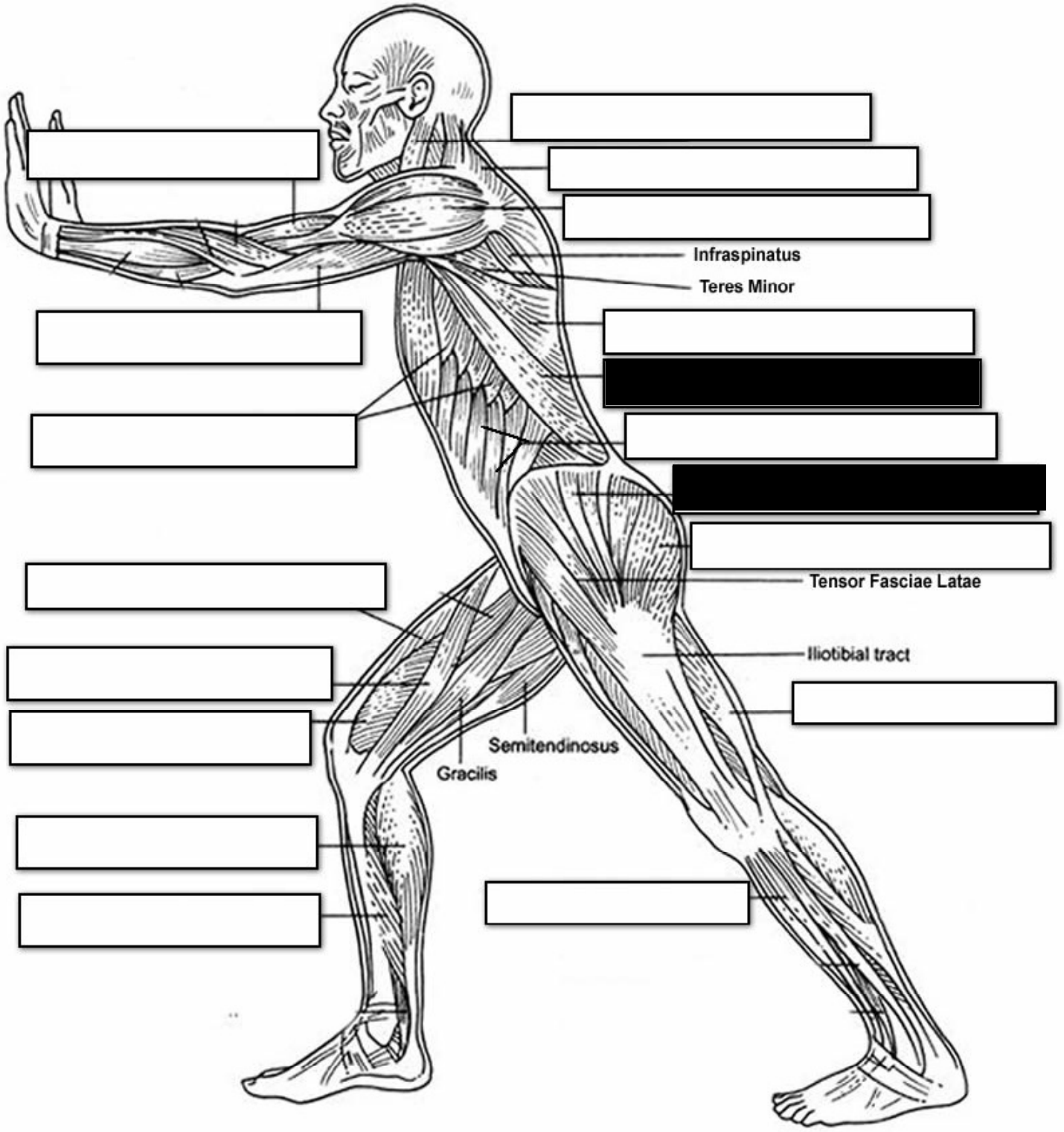
Infraspinatus
Teres Minor
Tensor Fasciae Latae
Iliotibial tract
Semitendinosus
Gracilis

Muscle Identification Activity

Name: _____ Period:_____ Date: _____

Directions: Identify and label the following muscles

A. _____

C. _____

D. _____

G. _____

H. _____

I. _____

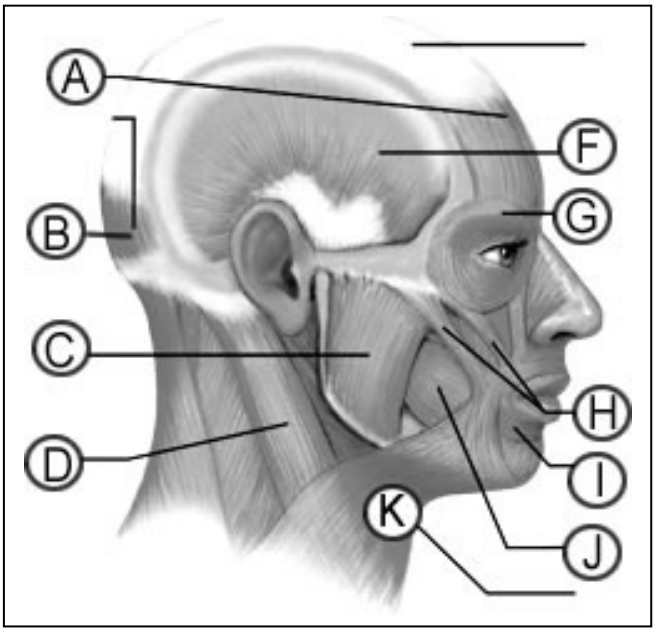

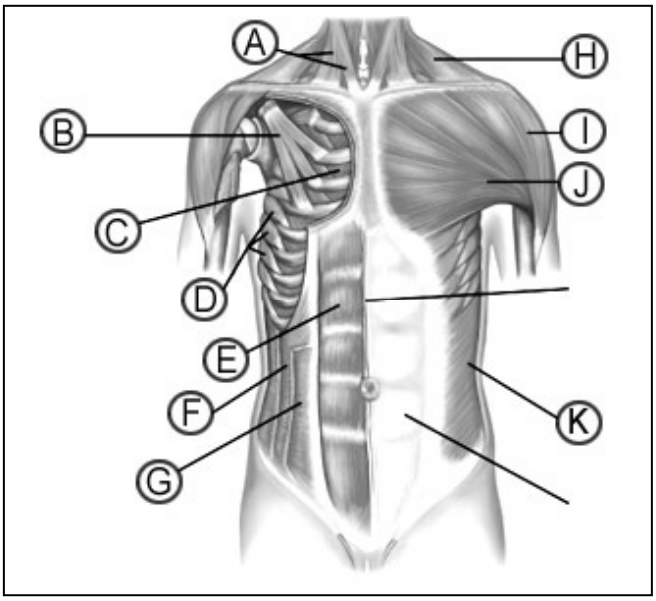

On the picture, circle where the *orbicularis oris* is located.

A. _____

C. _____

D. _____

E. _____

F. _____

G. _____

H. _____

I. _____

J. _____

K. _____

A. _____

B. _____

C. _____

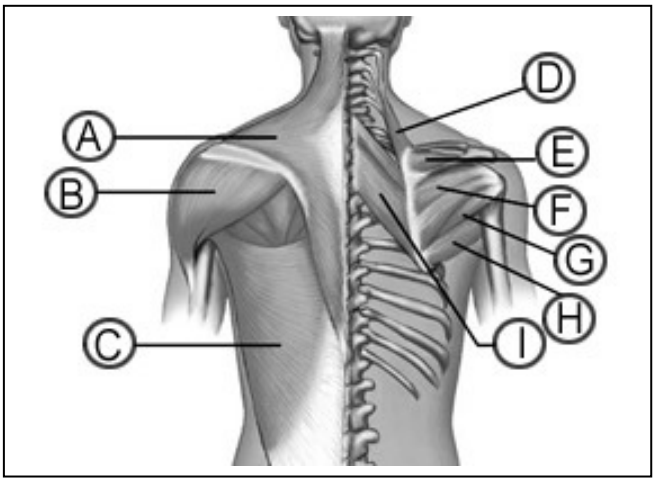

A. _____

C. _____

D. _____

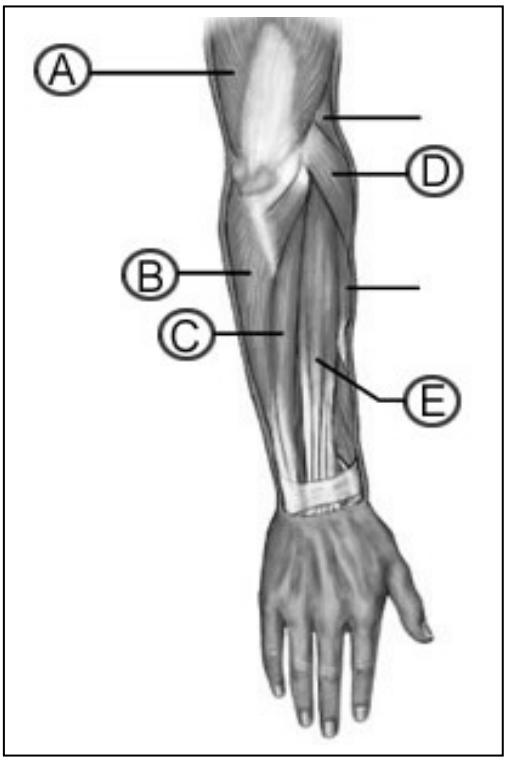

B. _____

C. _____

D. _____

G. _____

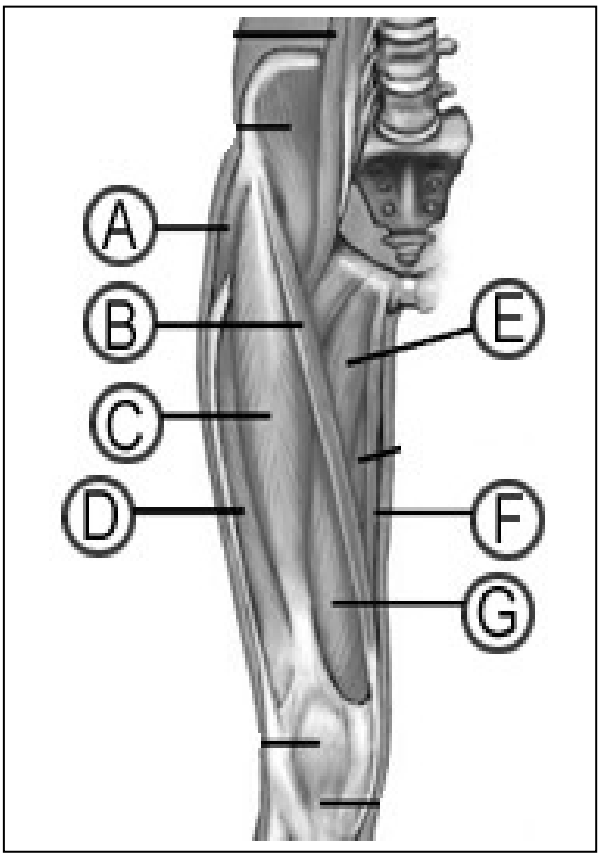

Describe where the vastus intermedius is located.

A. _____

E. _____

F. _____

G. _____

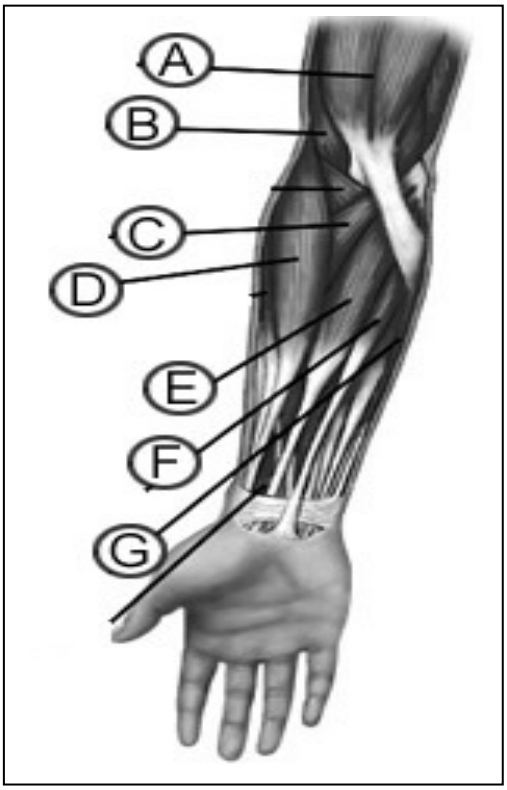

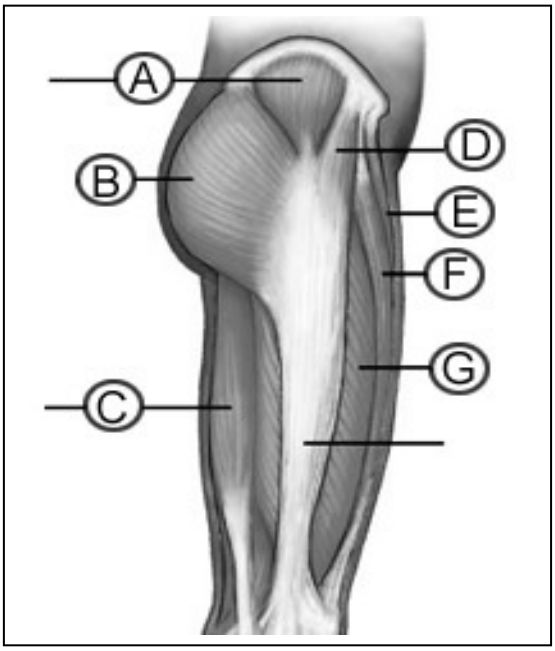

B. _____

C. _____

F. _____

G. _____

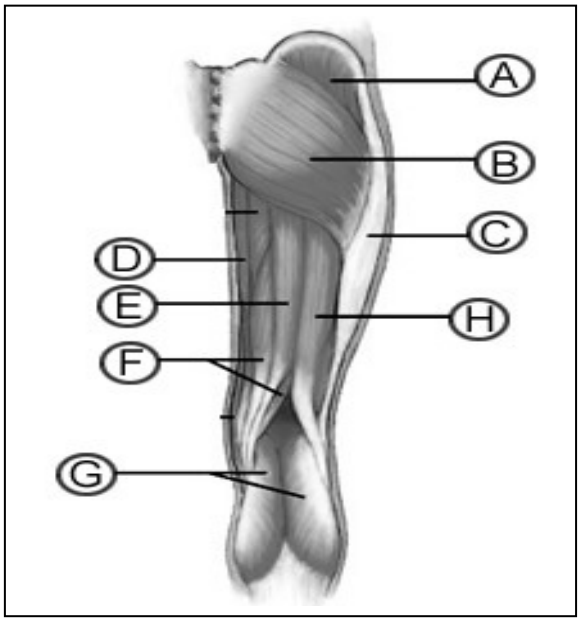

B. _____

E. _____

F. _____

G. _____

H. _____

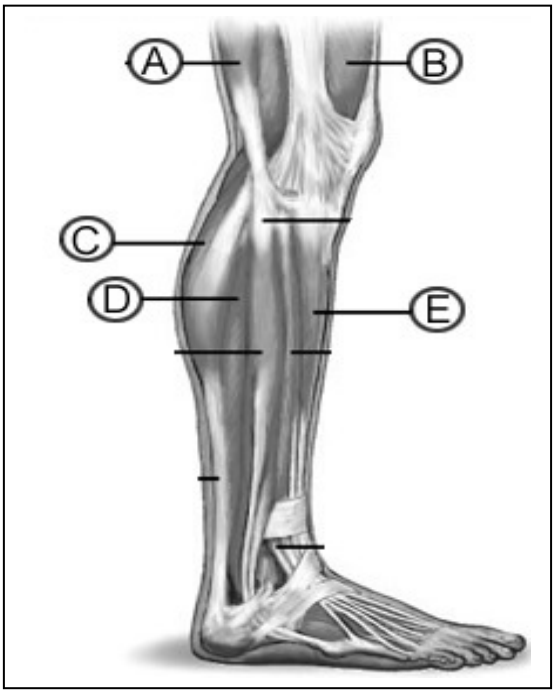

A. _____

B. _____

C. _____

D. _____

E. _____

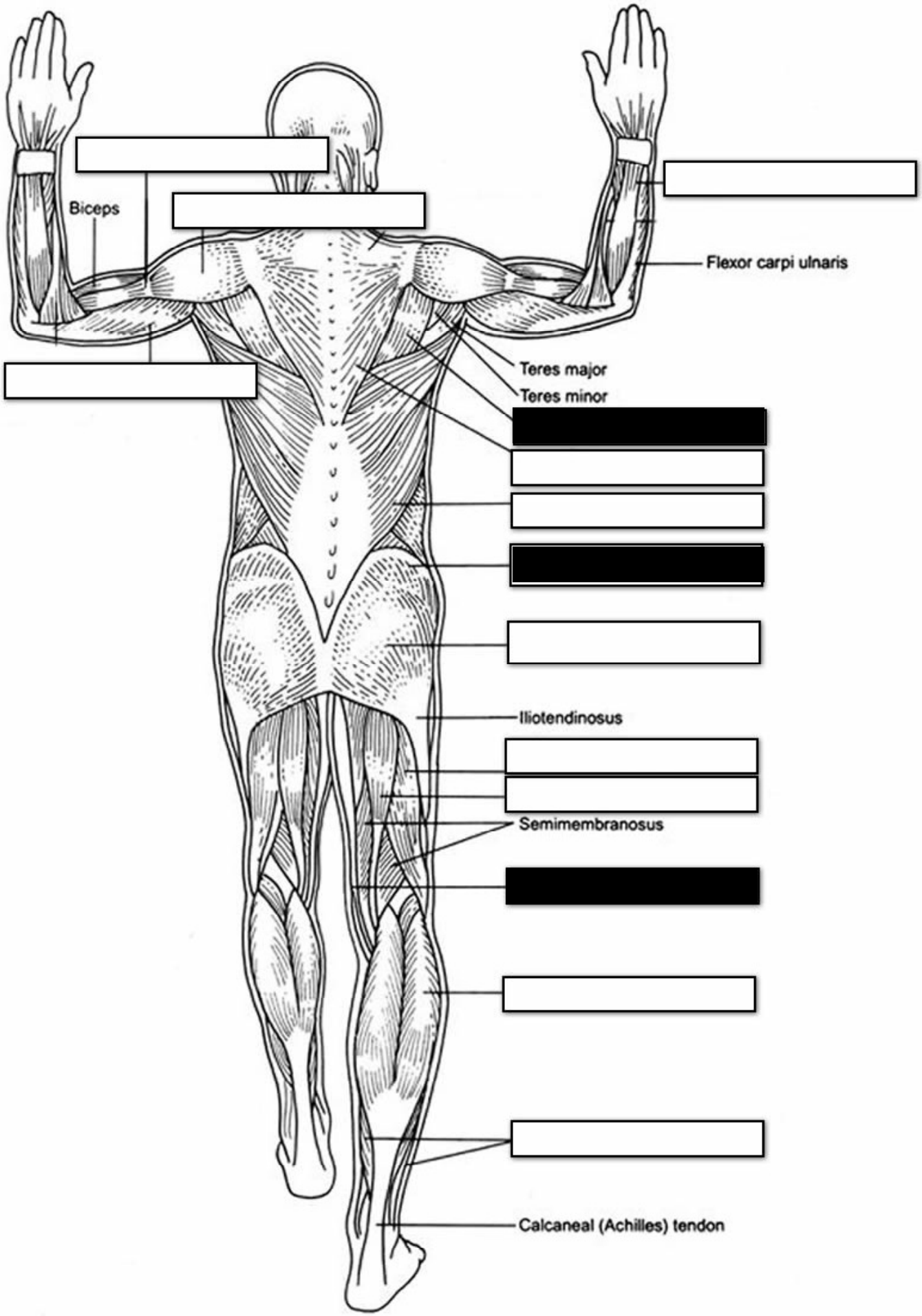
Biceps
Flexor carpi ulnaris
Teres major
Teres minor
Iliotendinosus
Semimembranosus
Calcaneal (Achilles) tendon

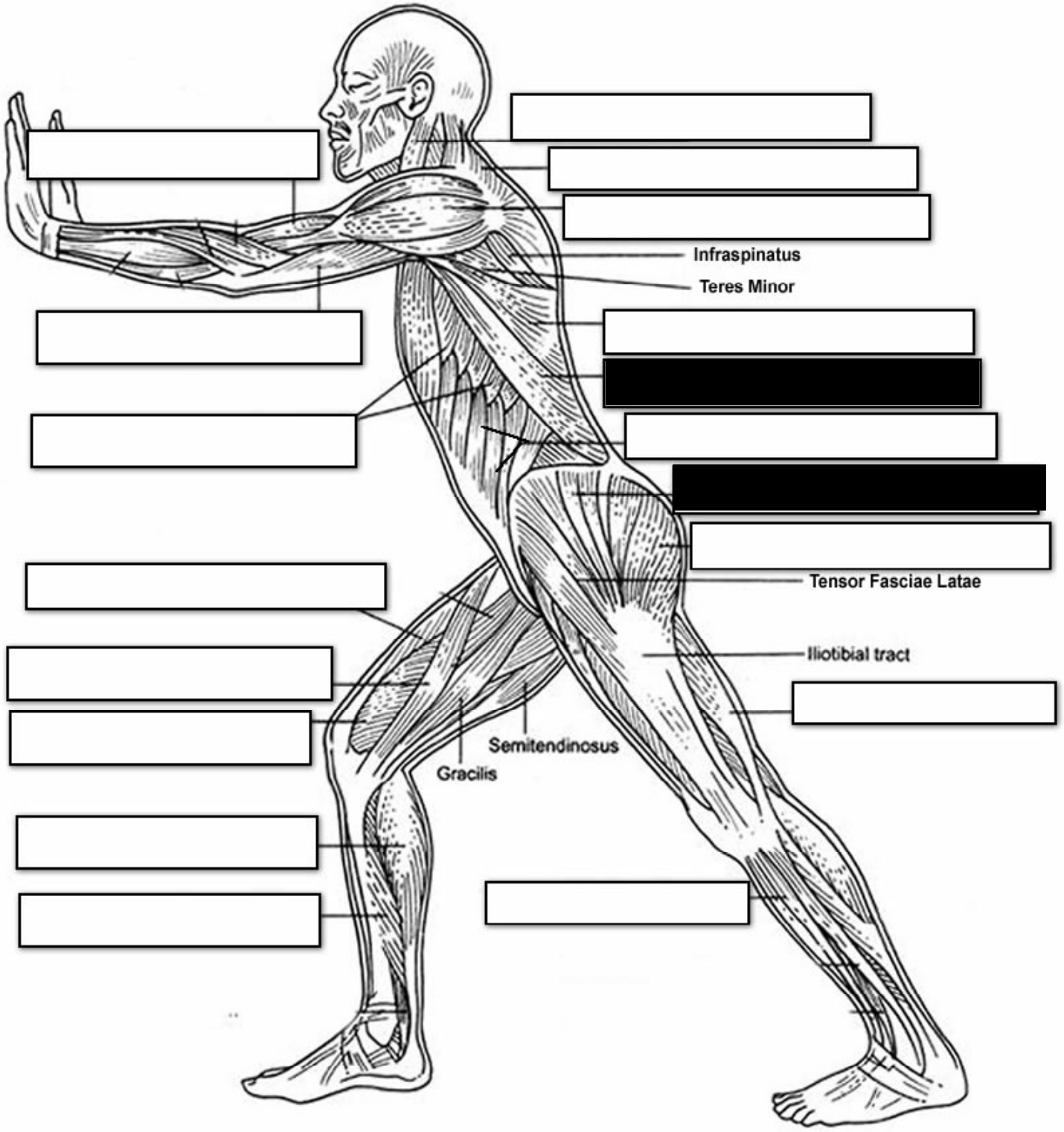
Infraspinatus
Teres Minor
Tensor Fasciae Latae
Iliotibial tract
Semitendinosus
Gracilis

Muscle Identification Activity

Name: _____ Period:_____ Date: _____

Directions: Identify and label the following muscles

A. _____

C. _____

D. _____

G. _____

H. _____

I. _____

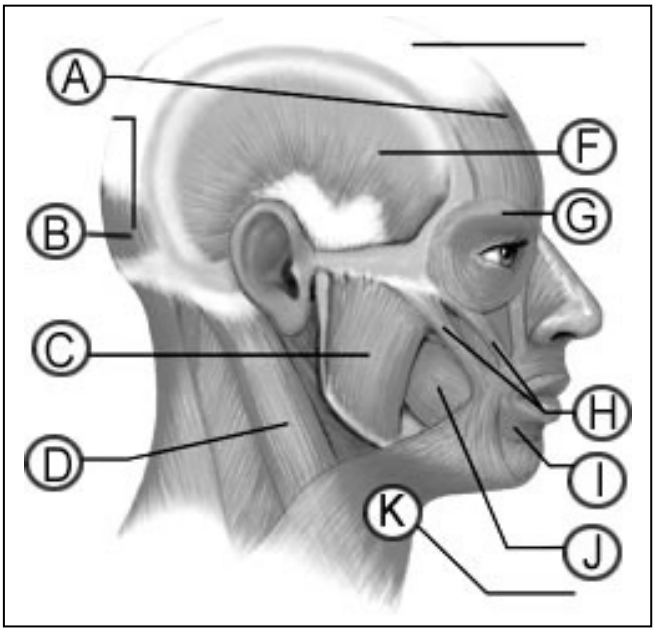

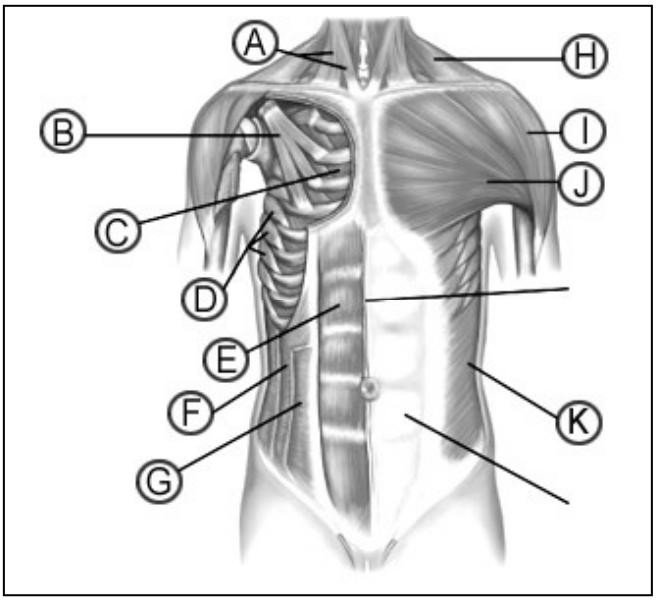

On the picture, circle where the *orbicularis oris* is located.

A. _____

C. _____

D. _____

E. _____

F. _____

G. _____

H. _____

I. _____

J. _____

K. _____

A. _____

B. _____

C. _____

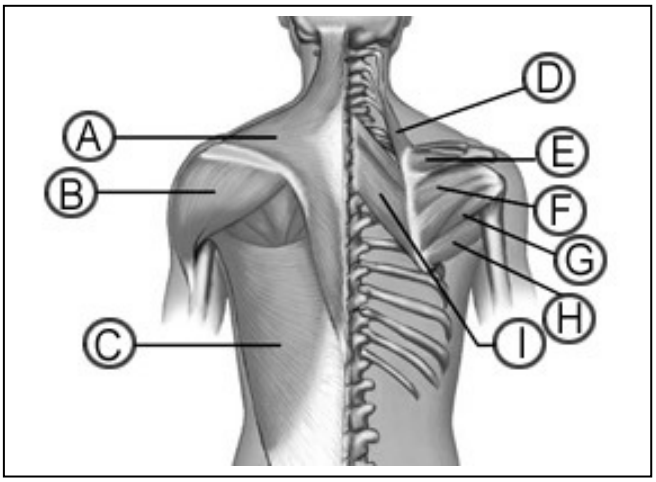

A. _____

C. _____

D. _____

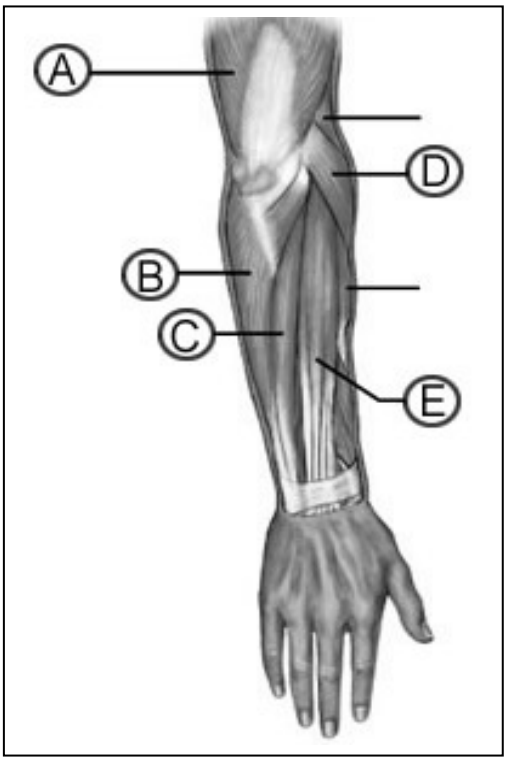

B. _____

C. _____

D. _____

G. _____

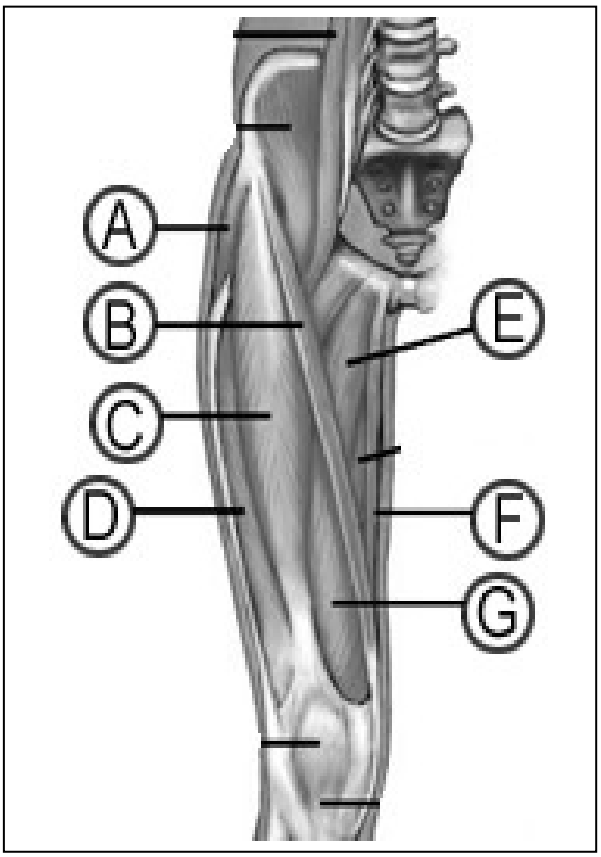

Describe where the vastus intermedius is located.

A. _____

E. _____

F. _____

G. _____

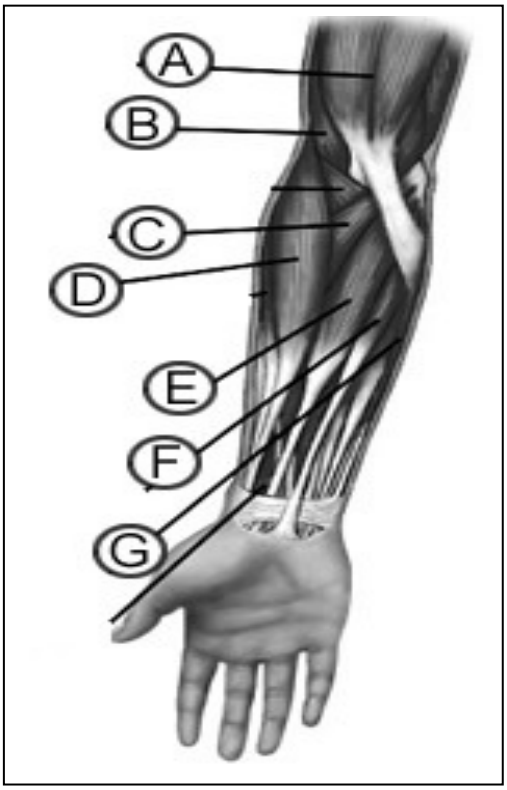

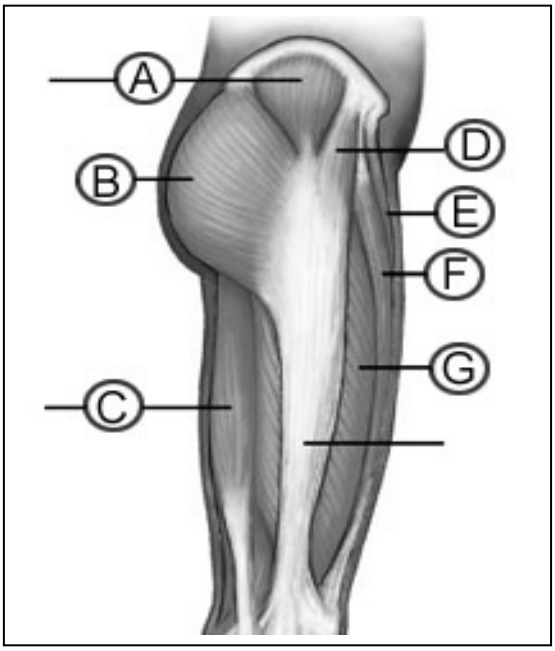

B. _____

C. _____

F. _____

G. _____

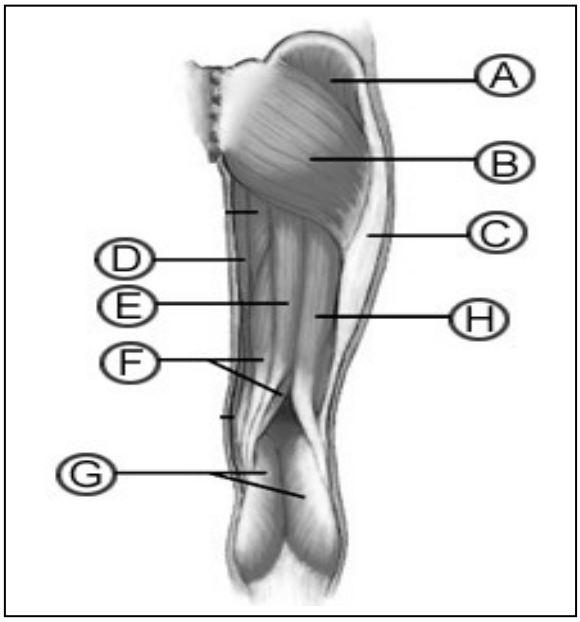

B. _____

E. _____

F. _____

G. _____

H. _____

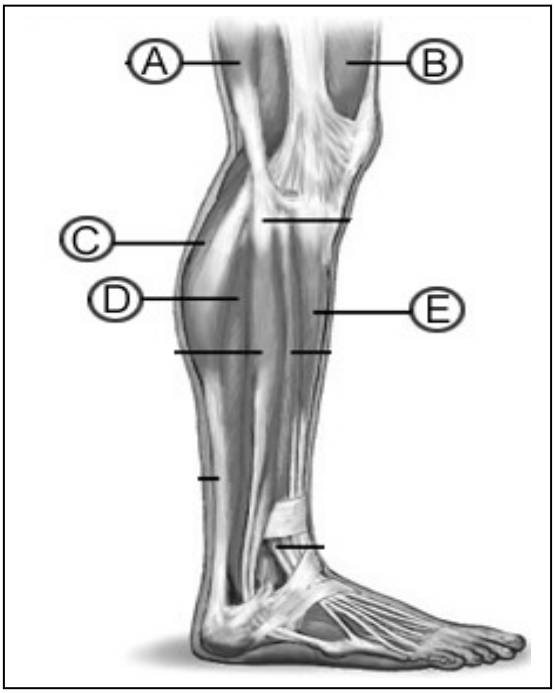

A. _____

B. _____

C. _____

D. _____

E. _____

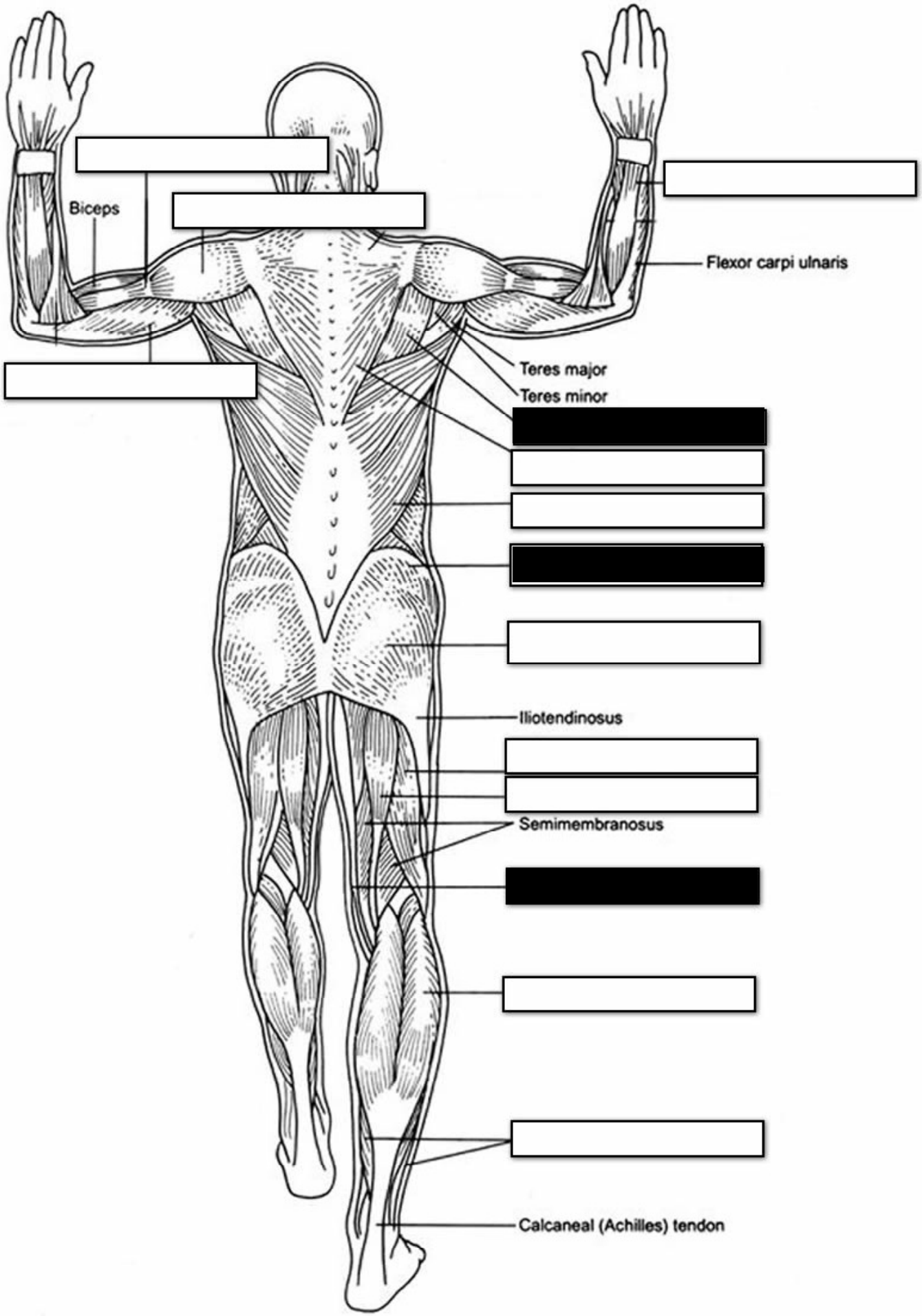
Biceps
Flexor carpi ulnaris
Teres major
Teres minor
Iliotendinosus
Semimembranosus
Calcaneal (Achilles) tendon

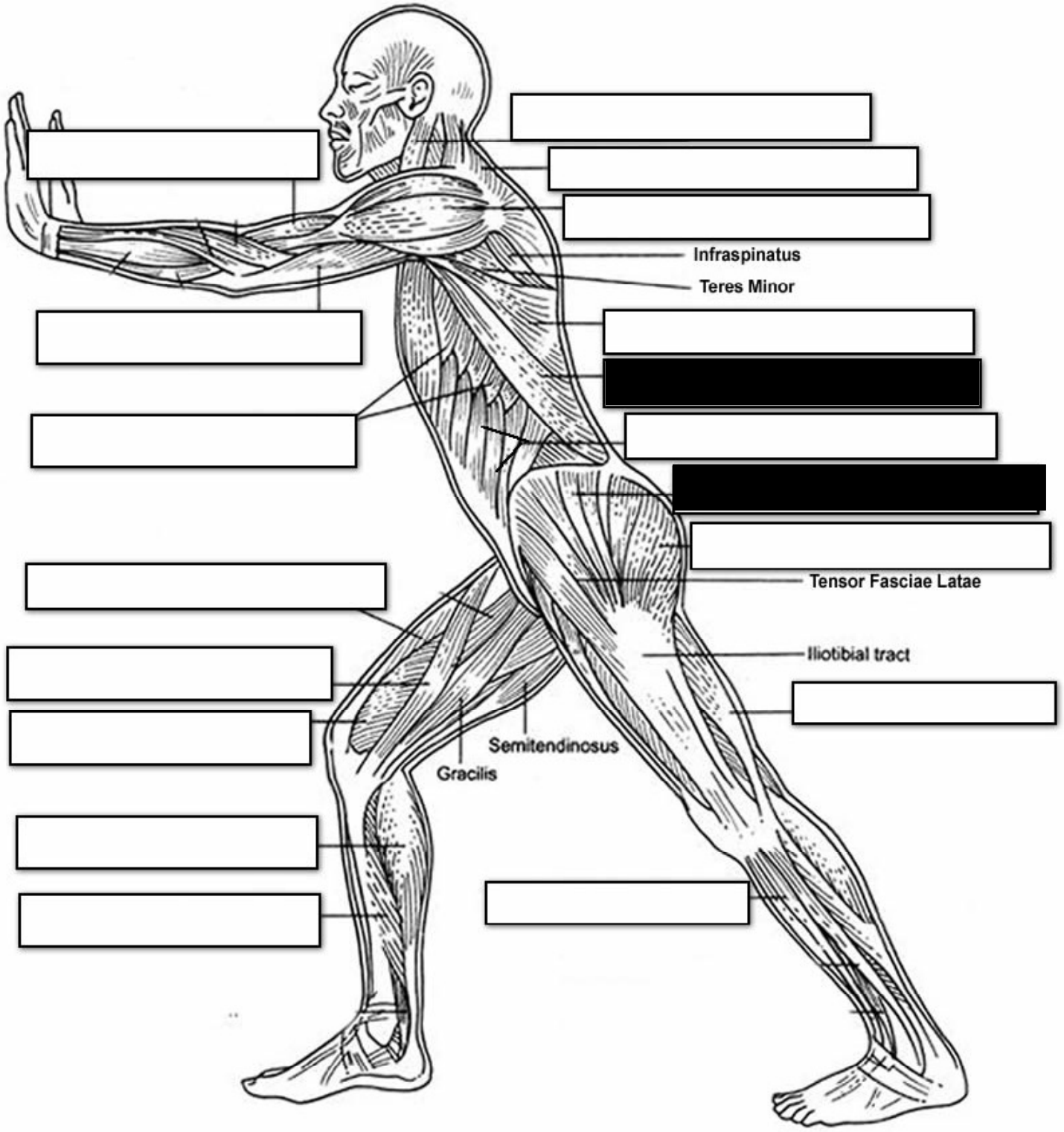
Infraspinatus
Teres Minor
Tensor Fasciae Latae
Iliotibial tract
Semitendinosus
Gracilis

Muscle Identification Activity

Name: _____ Period:_____ Date: _____

Directions: Identify and label the following muscles

A. _____

C. _____

D. _____

G. _____

H. _____

I. _____

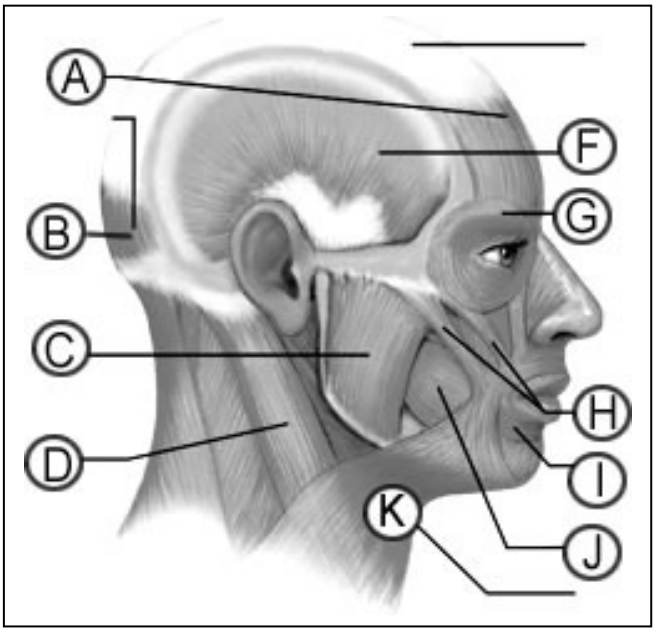

On the picture, circle where the *orbicularis oris* is located.

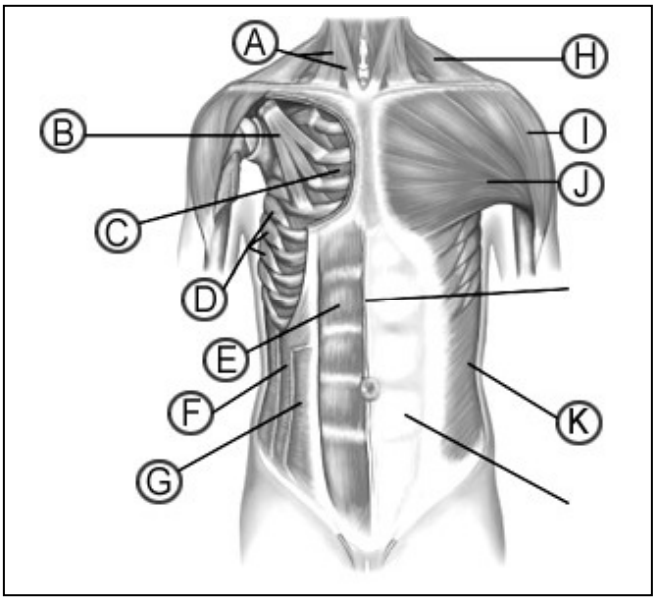

A. _____

C. _____

D. _____

E. _____

F. _____

G. _____

H. _____

I. _____

J. _____

K. _____

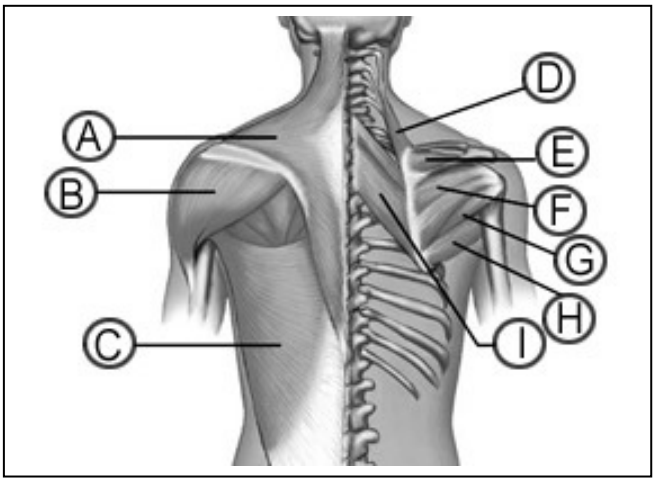

A. _____

B. _____

C. _____

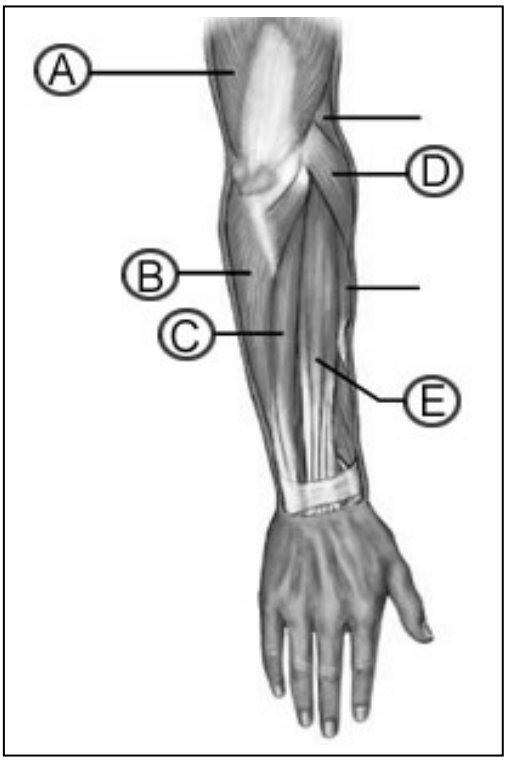

A. _____

C. _____

D. _____

B. _____

C. _____

D. _____

G. _____

Describe where the vastus intermedius is located.

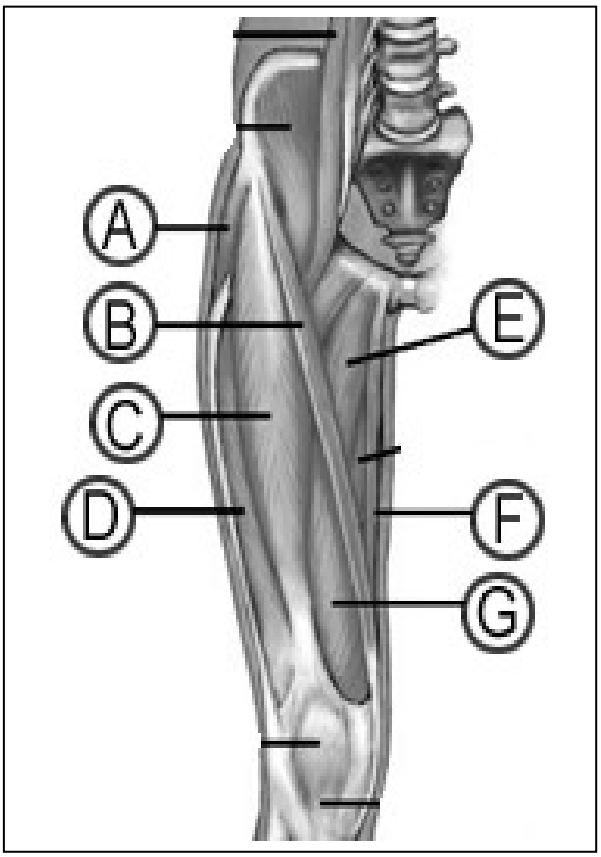

A. _____

E. _____

F. _____

G. _____

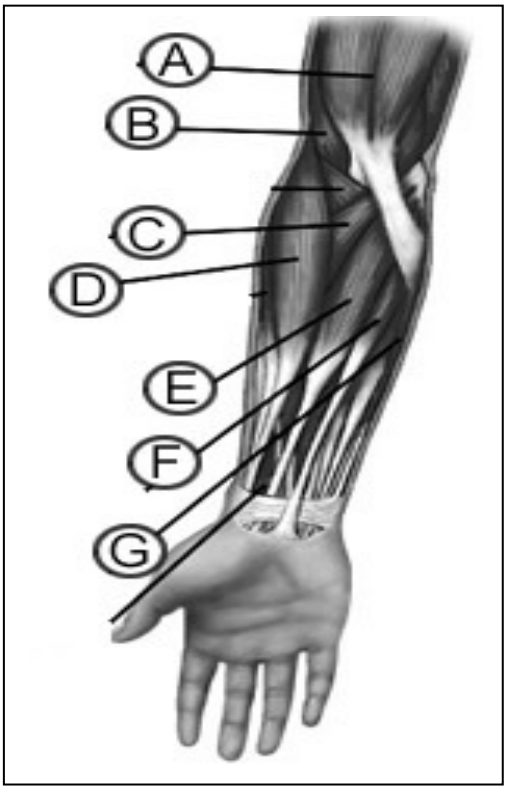

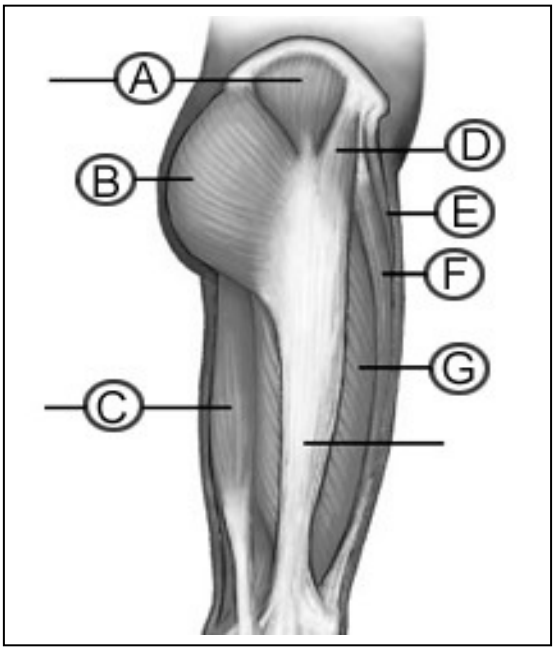

B. _____

C. _____

F. _____

G. _____

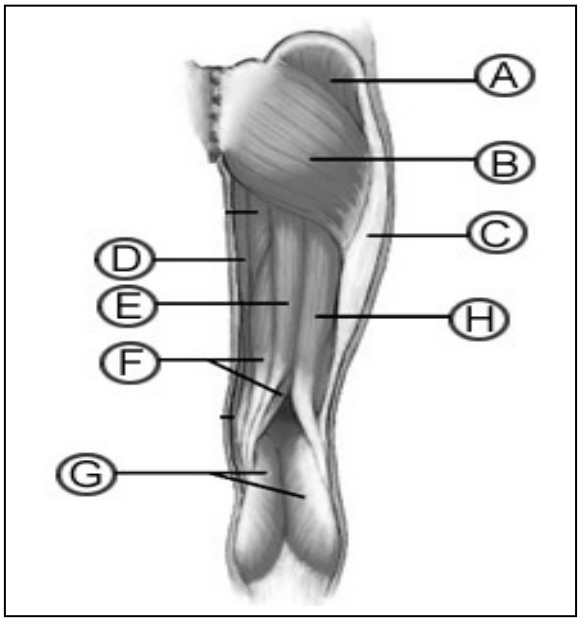

B. _____

E. _____

F. _____

G. _____

H. _____

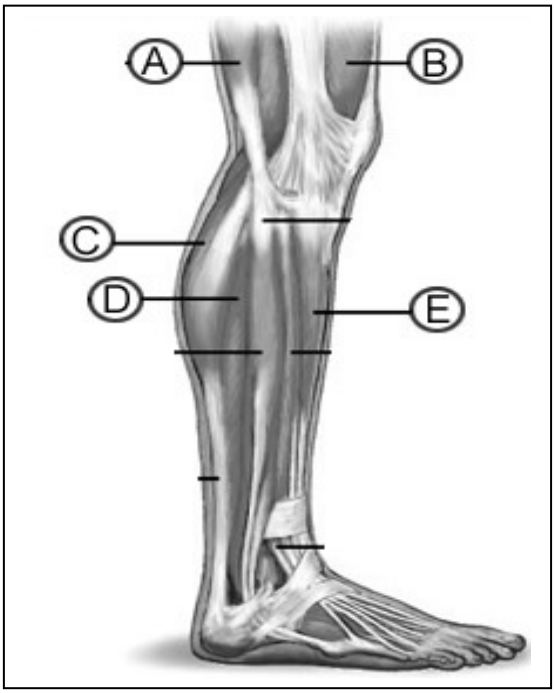

A. _____

B. _____

C. _____

D. _____

E. _____

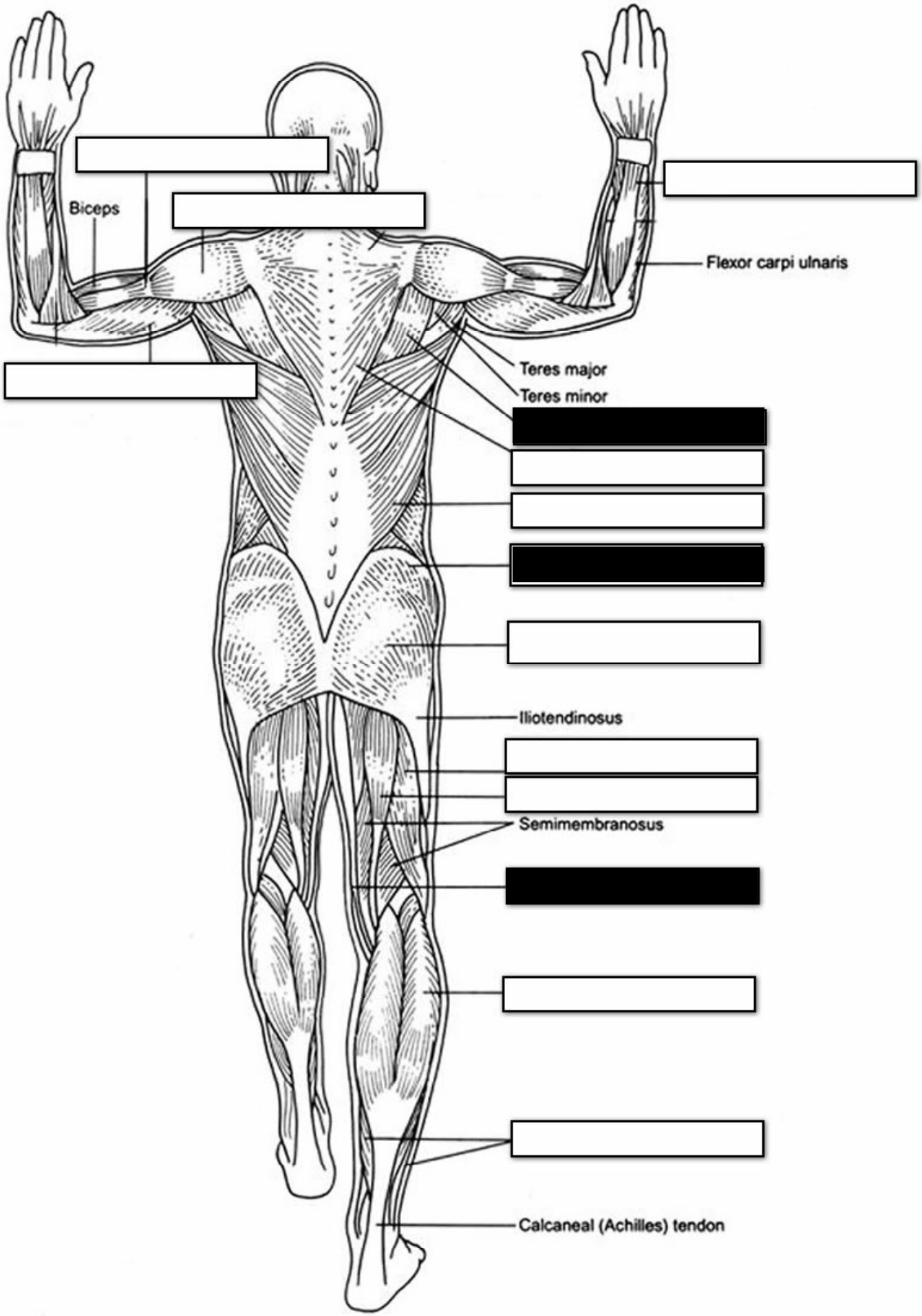
Biceps
Flexor carpi ulnaris
Teres major
Teres minor
Iliotendinosus
Semimembranosus
Calcaneal (Achilles) tendon

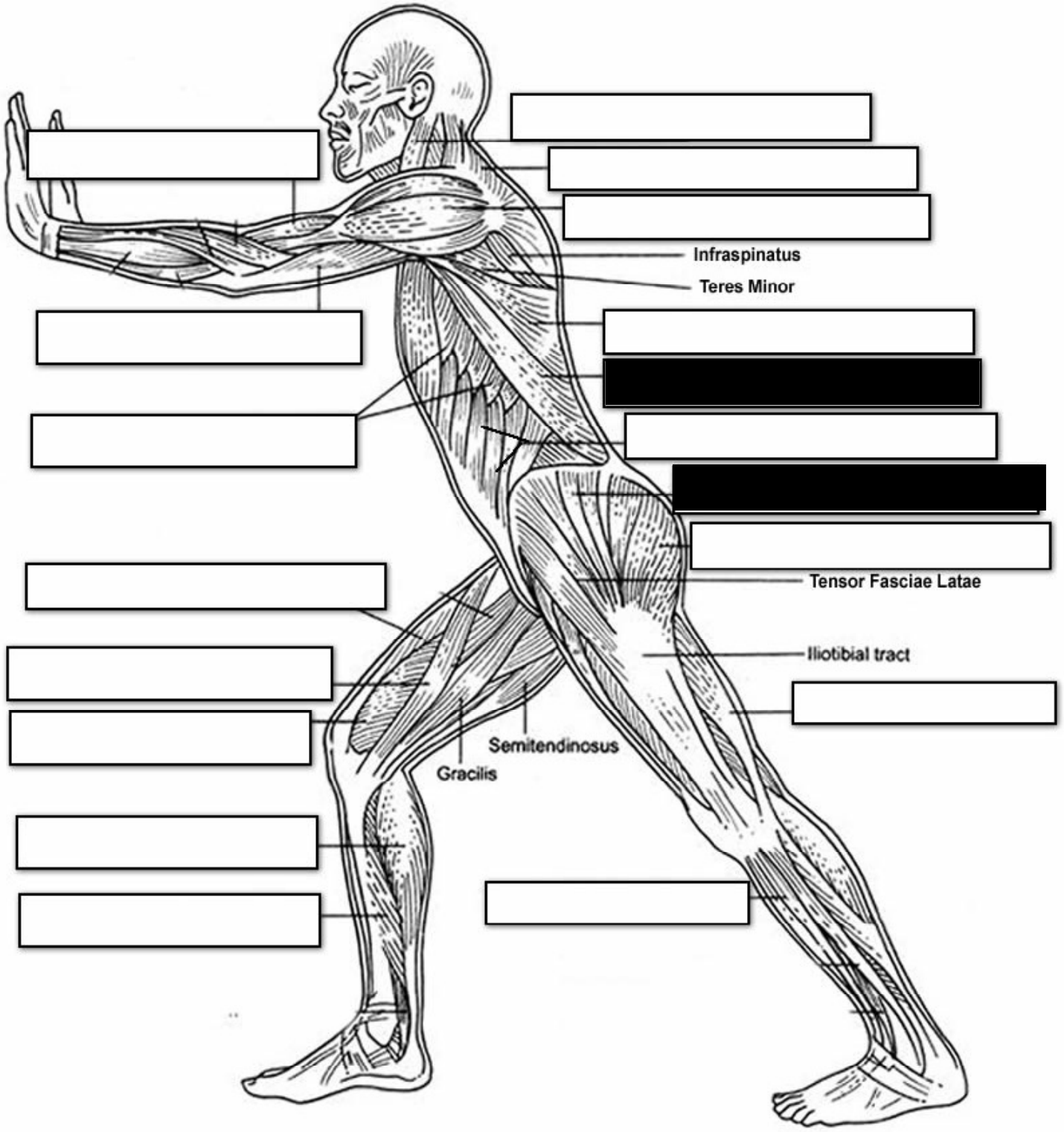
Infraspinatus
Teres Minor
Tensor Fasciae Latae
Iliotibial tract
Semitendinosus
Gracilis

Muscle Identification Activity

Name: _____ Period:_____ Date: _____

Directions: Identify and label the following muscles

A. _____

C. _____

D. _____

G. _____

H. _____

I. _____

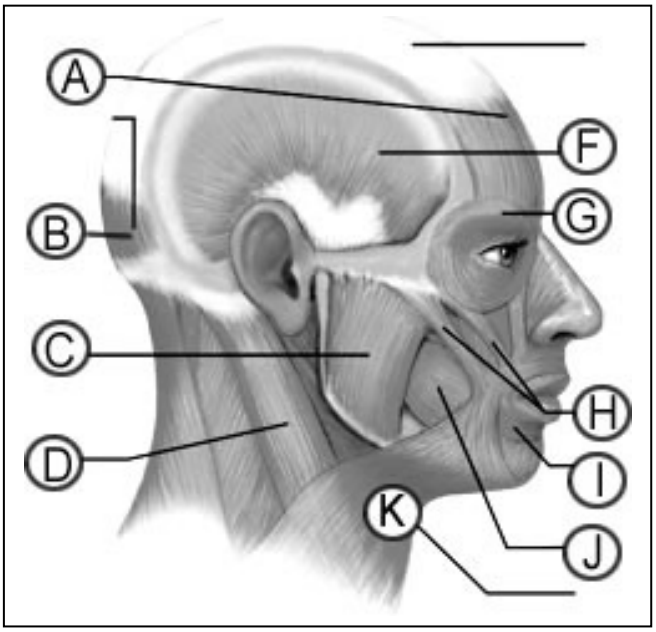

On the picture, circle where the *orbicularis oris* is located.

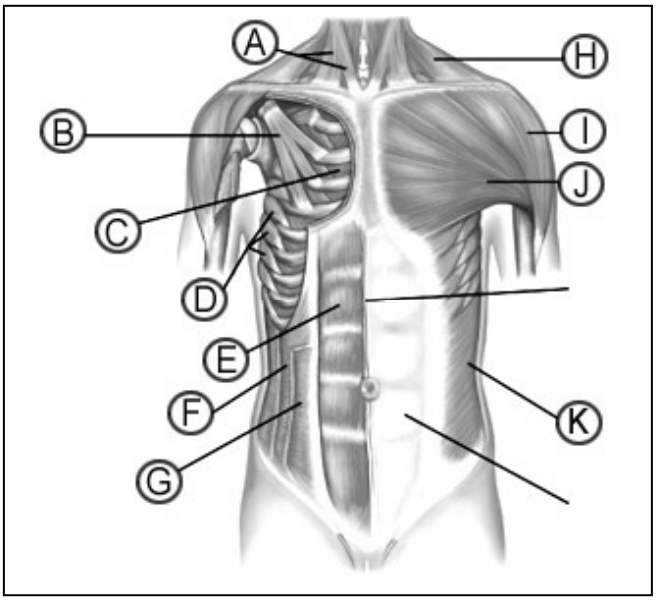

A. _____

C. _____

D. _____

E. _____

F. _____

G. _____

H. _____

I. _____

J. _____

K. _____

A. _____

B. _____

C. _____

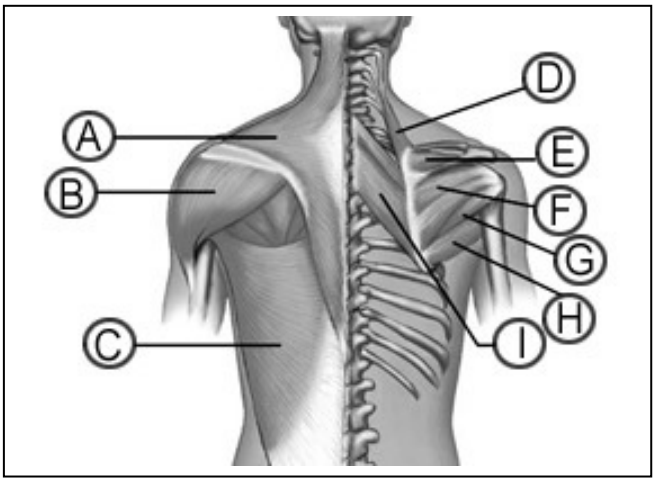

A. _____

C. _____

D. _____

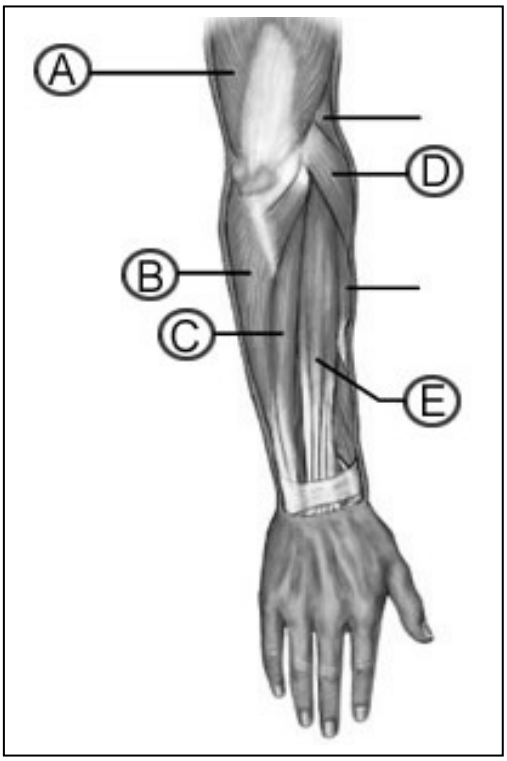

B. _____

C. _____

D. _____

G. _____

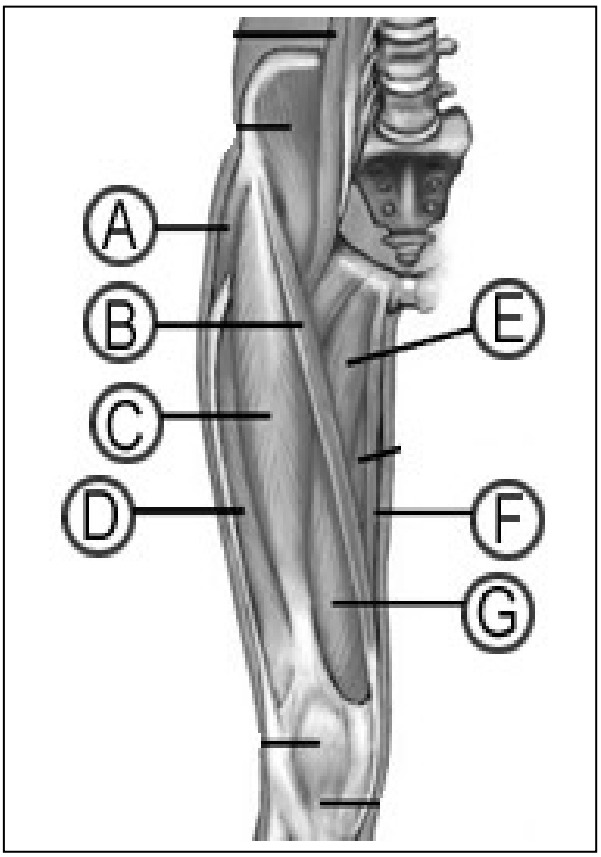

Describe where the vastus intermedius is located.

A. _____

E. _____

F. _____

G. _____

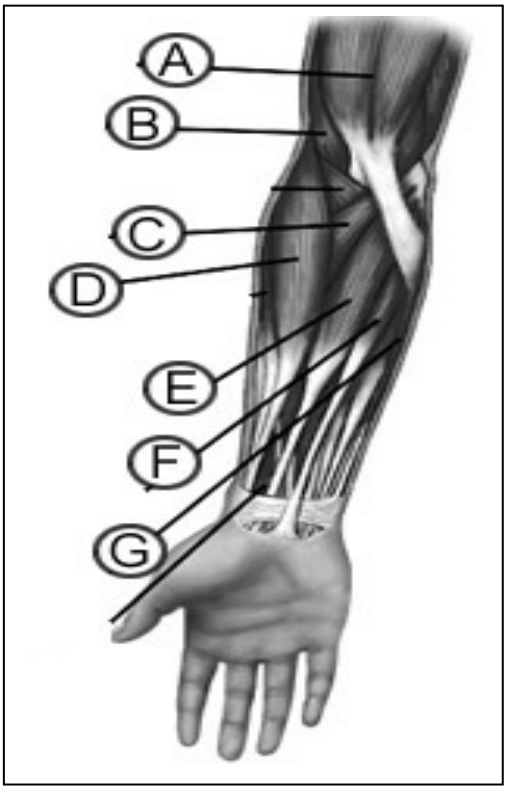

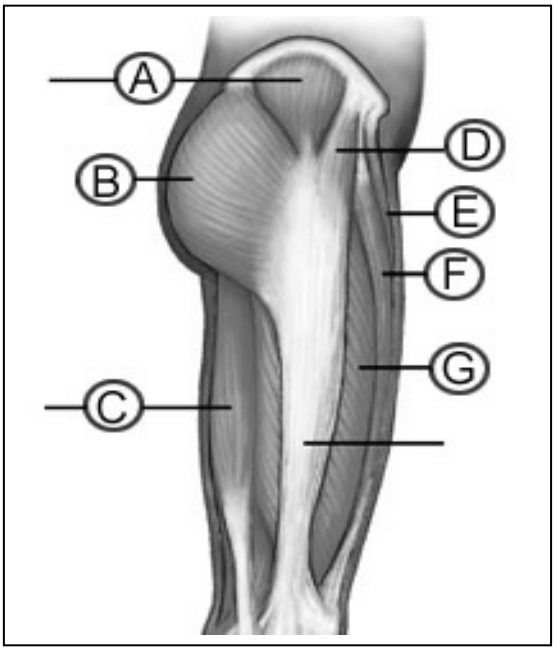

B. _____

C. _____

F. _____

G. _____

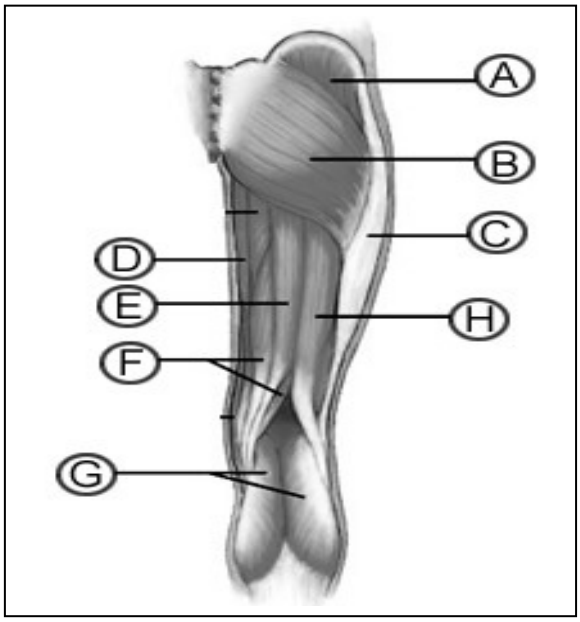

B. _____

E. _____

F. _____

G. _____

H. _____

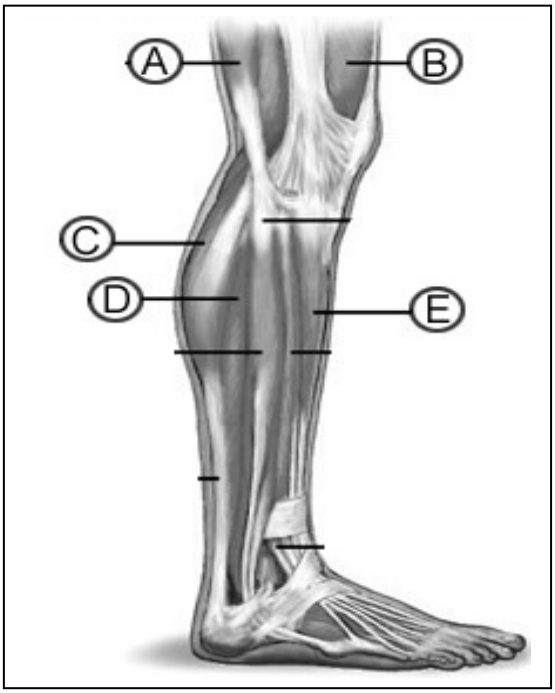

A. _____

B. _____

C. _____

D. _____

E. _____

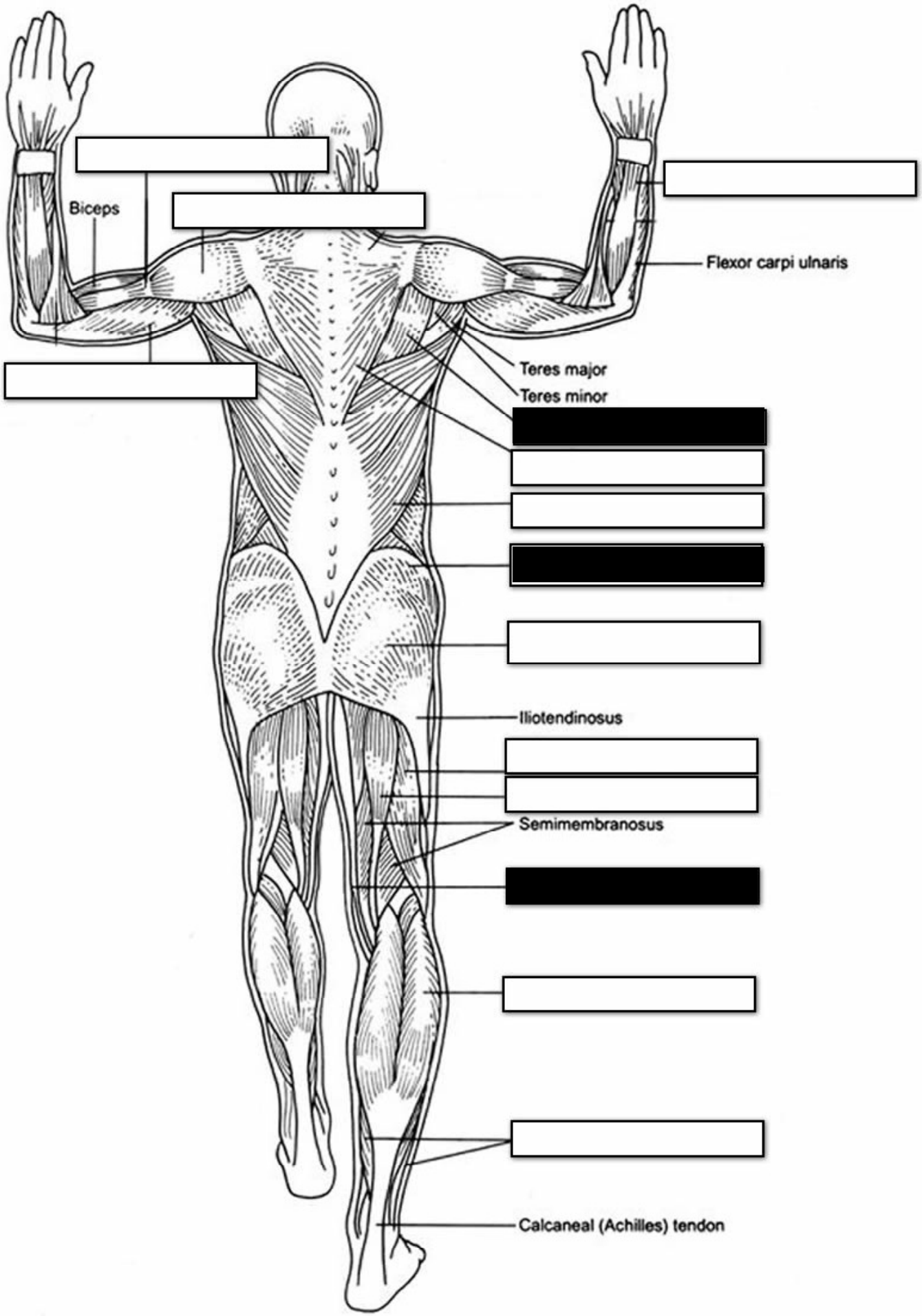
Biceps
Flexor carpi ulnaris
Teres major
Teres minor
Iliotendinosus
Semimembranosus
Calcaneal (Achilles) tendon

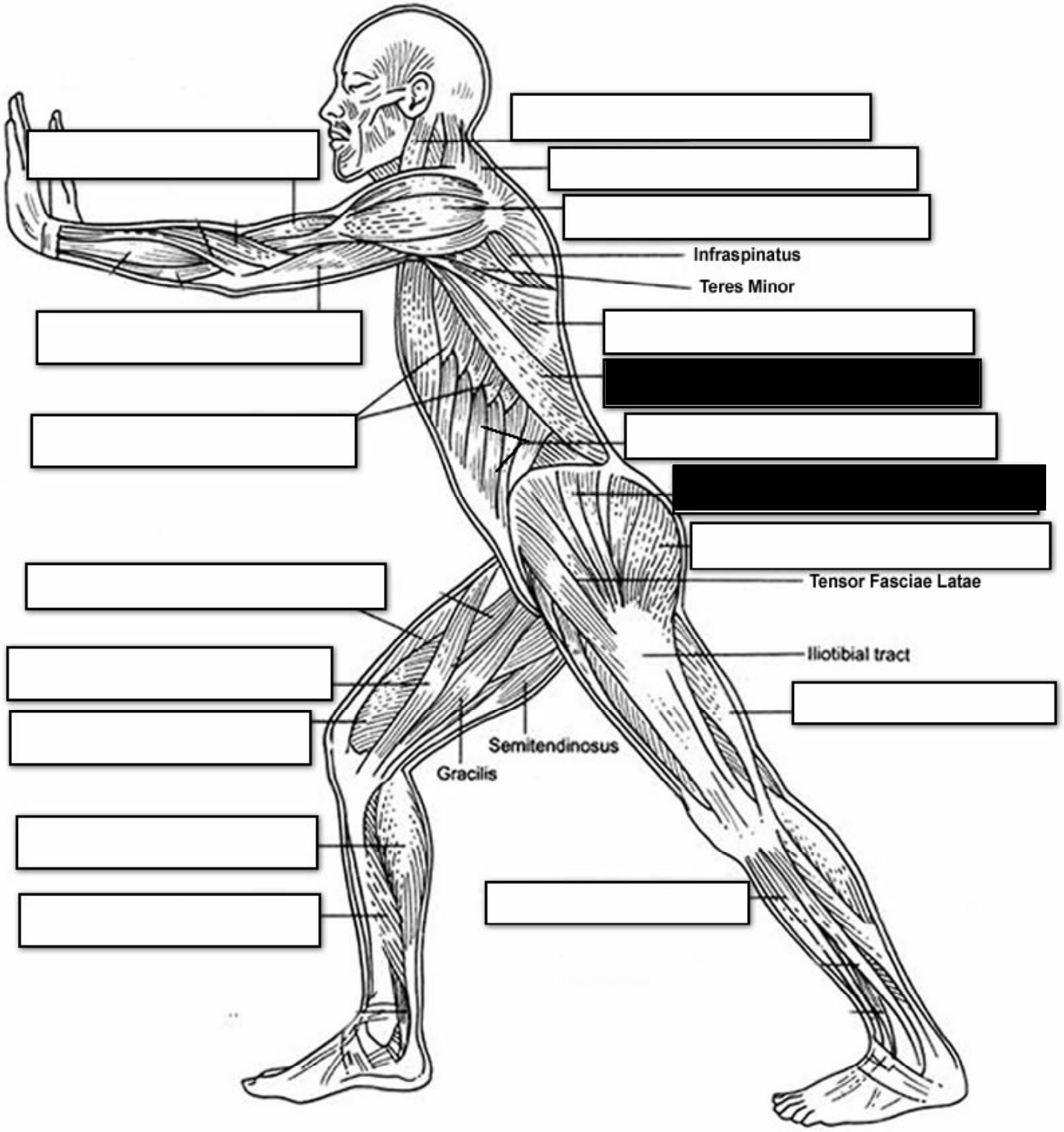
Infraspinatus
Teres Minor
Tensor Fasciae Latae
Iliotibial tract
Semitendinosus
Gracilis

Muscle Identification Activity

Name: _____ Period:_____ Date: _____

Directions: Identify and label the following muscles

A. _____

C. _____

D. _____

G. _____

H. _____

I. _____

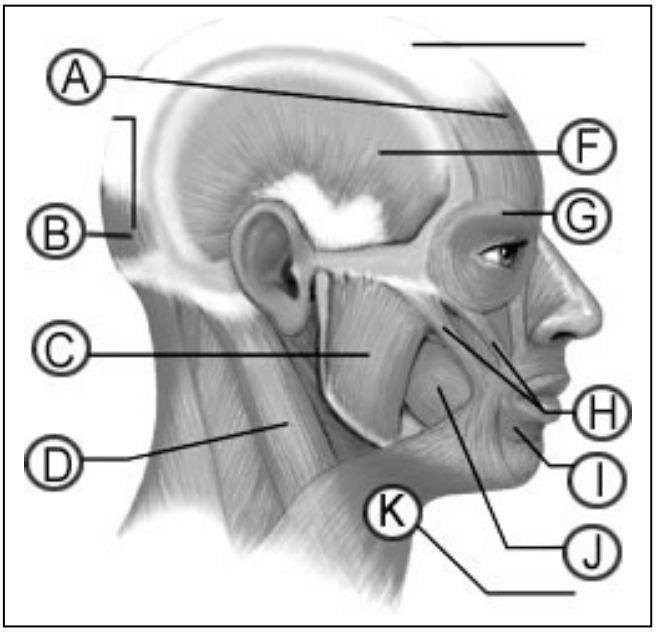

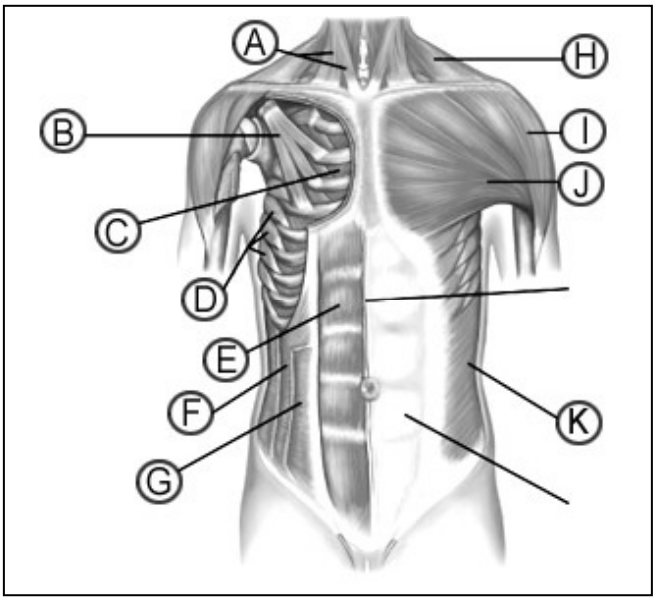

On the picture, circle where the *orbicularis oris* is located.

A. _____

C. _____

D. _____

E. _____

F. _____

G. _____

H. _____

I. _____

J. _____

K. _____

A. _____

B. _____

C. _____

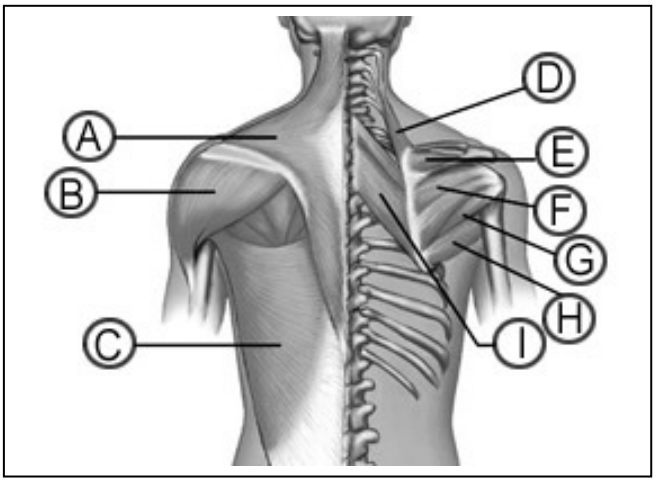

A. _____

C. _____

D. _____

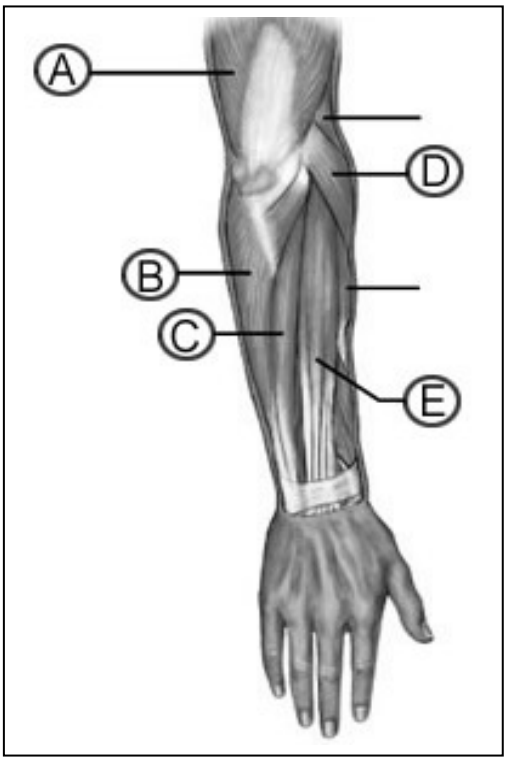

B. _____

C. _____

D. _____

G. _____

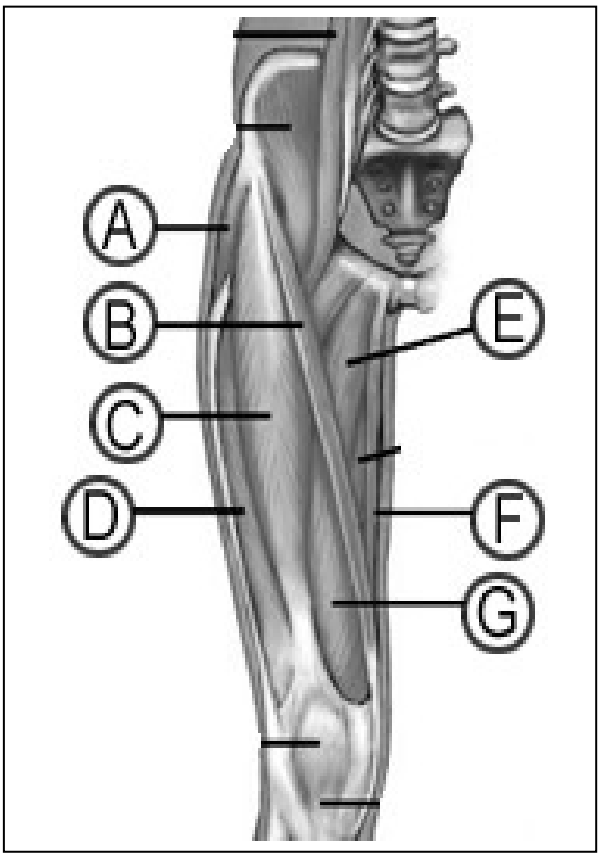

Describe where the vastus intermedius is located.

A. _____

E. _____

F. _____

G. _____

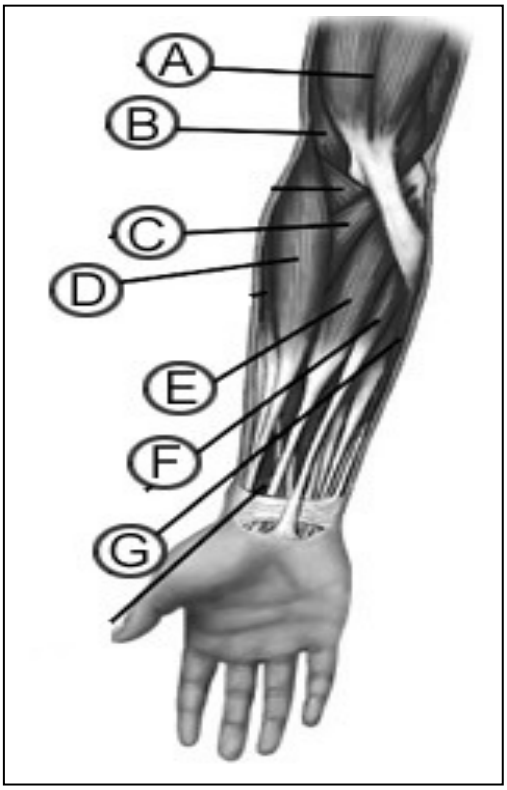

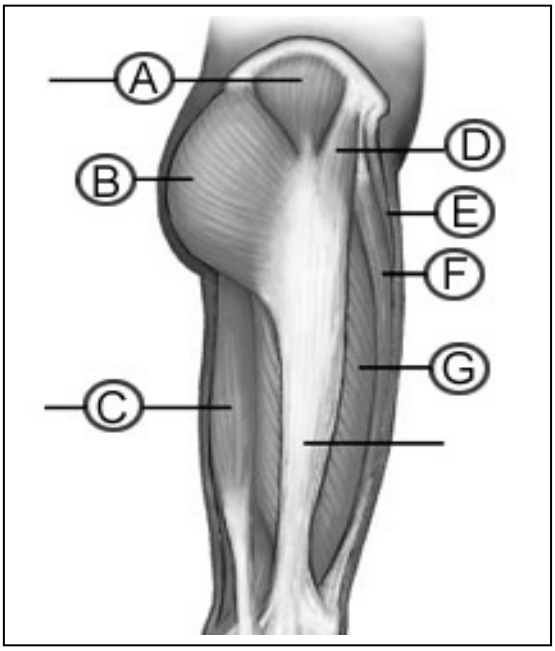

B. _____

C. _____

F. _____

G. _____

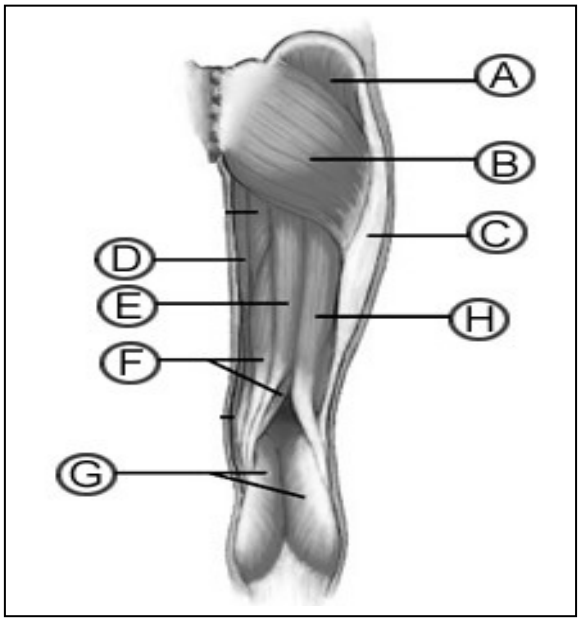

B. _____

E. _____

F. _____

G. _____

H. _____

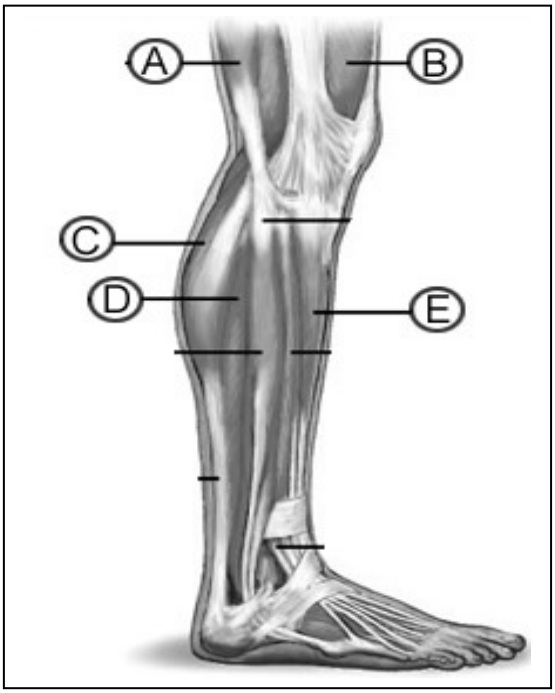

A. _____

B. _____

C. _____

D. _____

E. _____

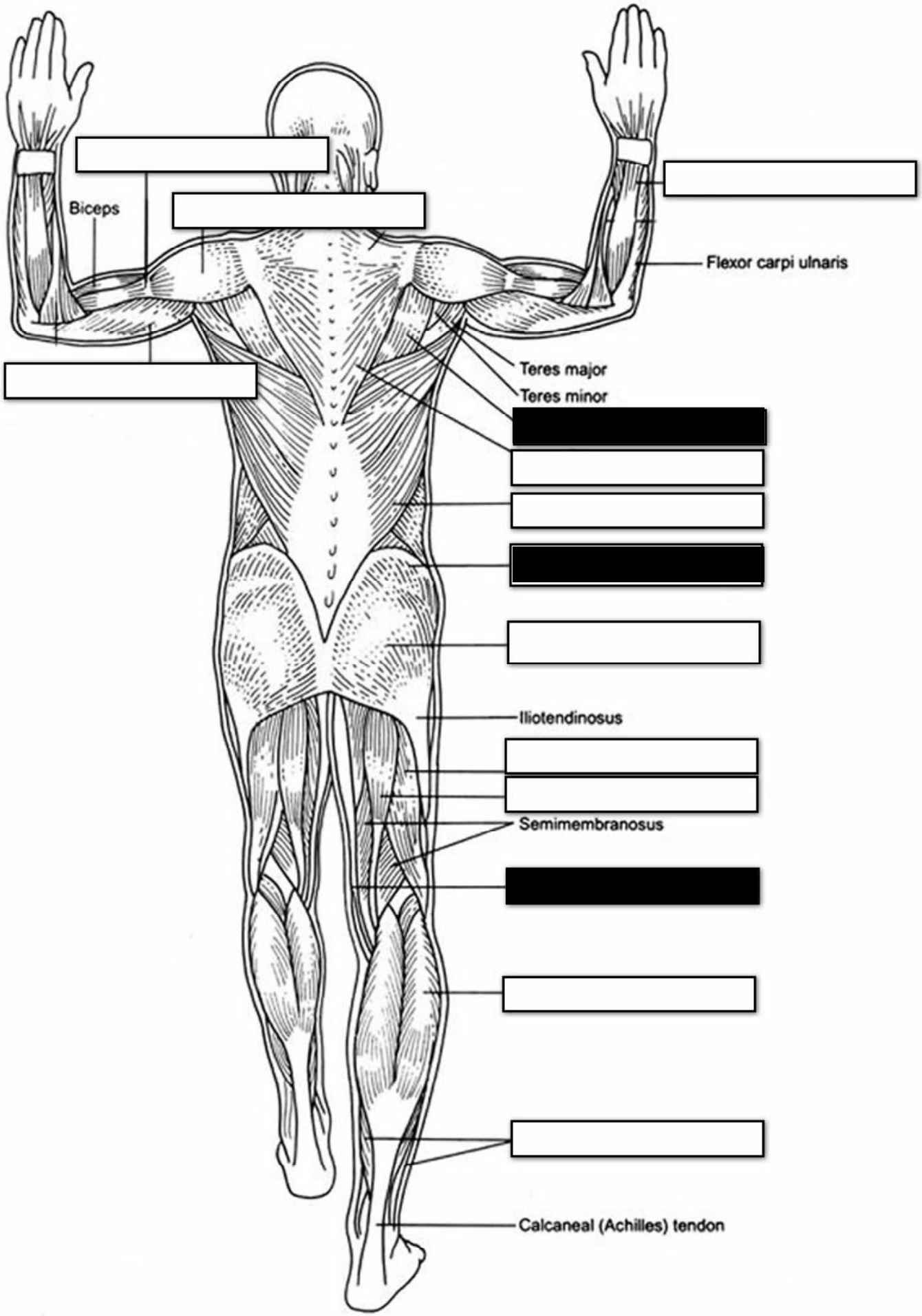
Biceps
Flexor carpi ulnaris
Teres major
Teres minor
Iliotendinosus
Semimembranosus
Calcaneal (Achilles) tendon

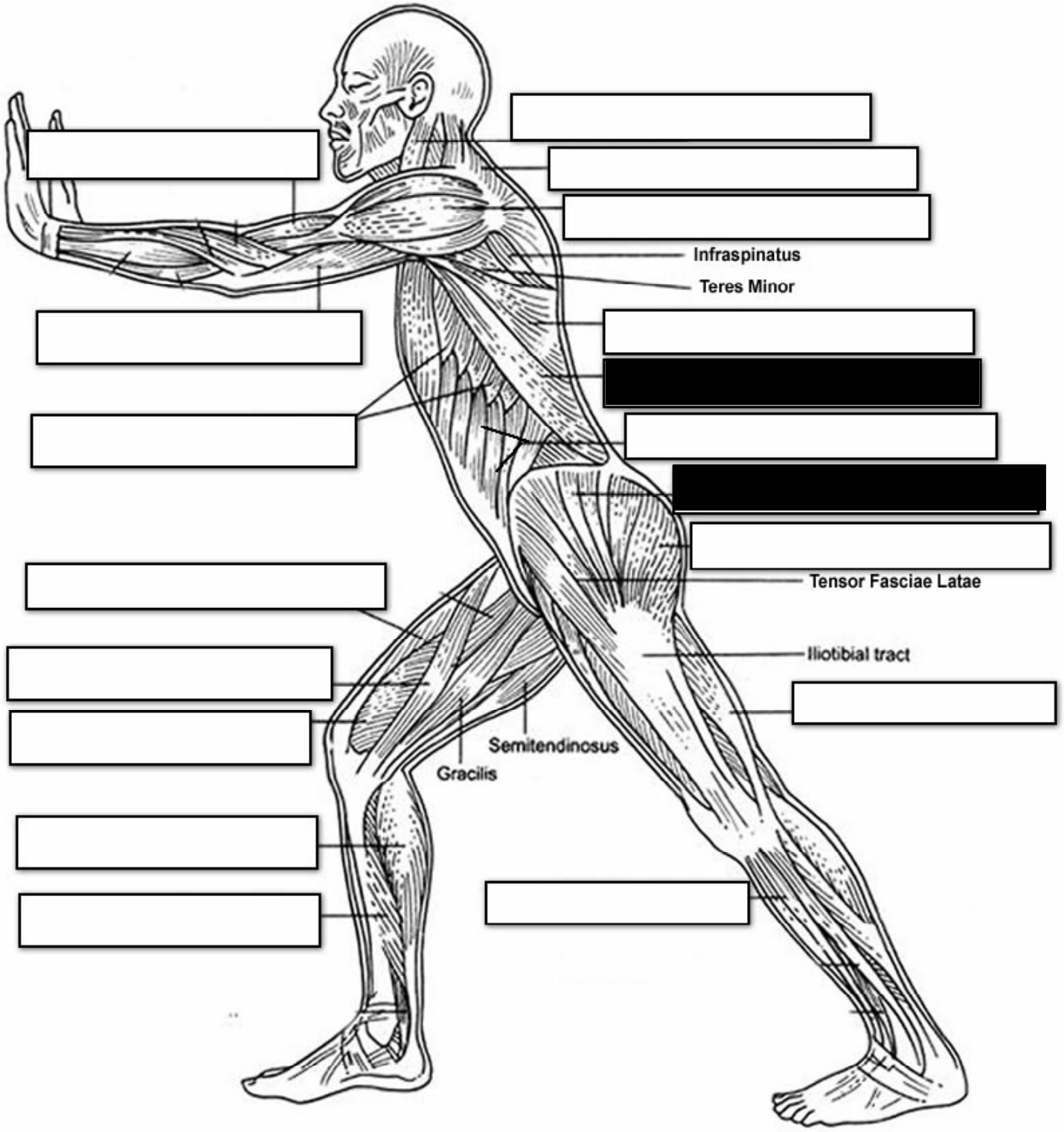
Infraspinatus
Teres Minor
Tensor Fasciae Latae
Iliotibial tract
Semitendinosus
Gracilis

Muscle Identification Activity

Name: _____ Period:_____ Date: _____

Directions: Identify and label the following muscles

A. _____

C. _____

D. _____

G. _____

H. _____

I. _____

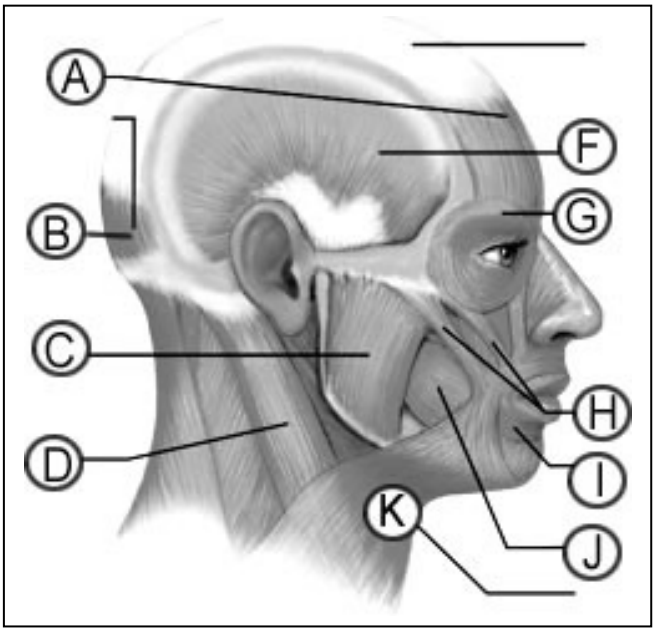

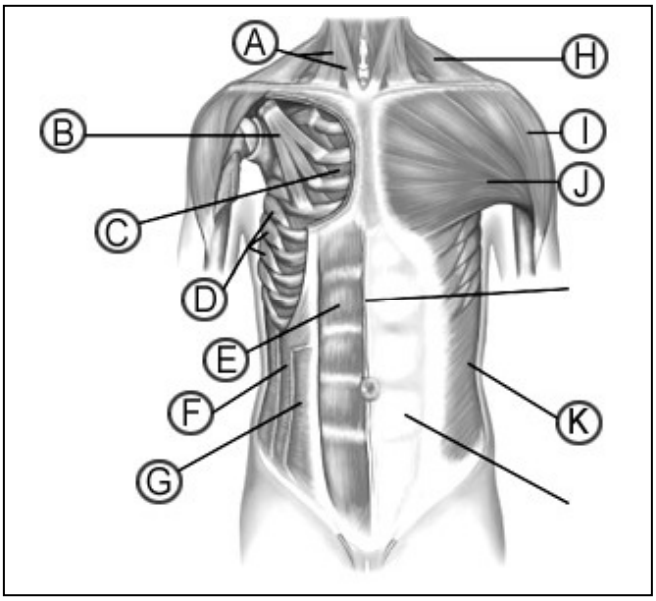

On the picture, circle where the *orbicularis oris* is located.

A. _____

C. _____

D. _____

E. _____

F. _____

G. _____

H. _____

I. _____

J. _____

K. _____

A. _____

B. _____

C. _____

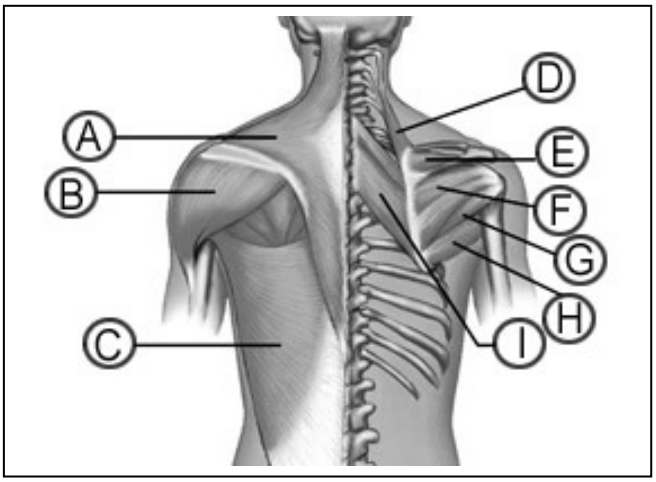

A. _____

C. _____

D. _____

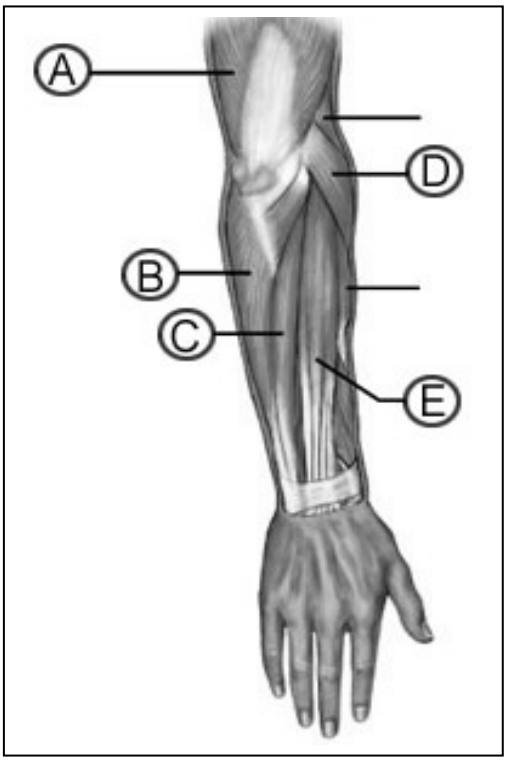

B. _____

C. _____

D. _____

G. _____

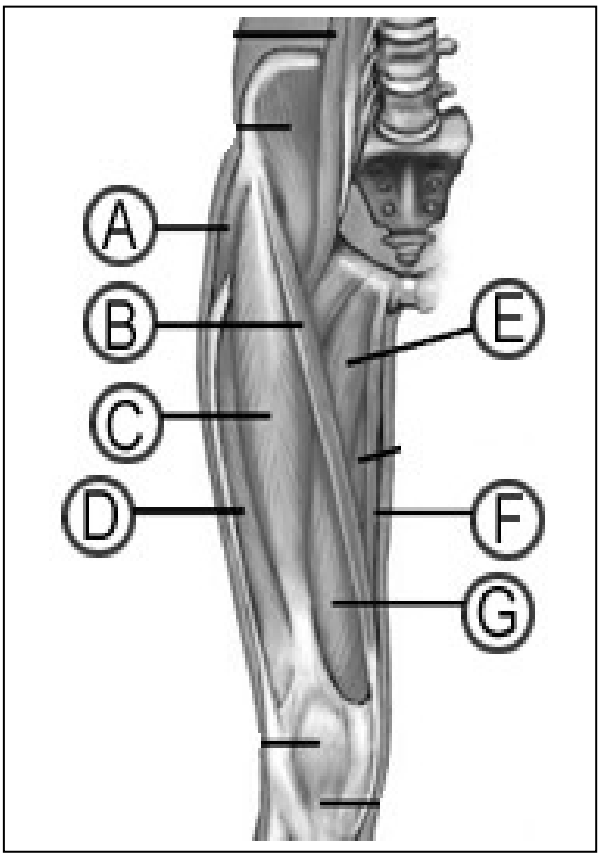

Describe where the vastus intermedius is located.

A. _____

E. _____

F. _____

G. _____

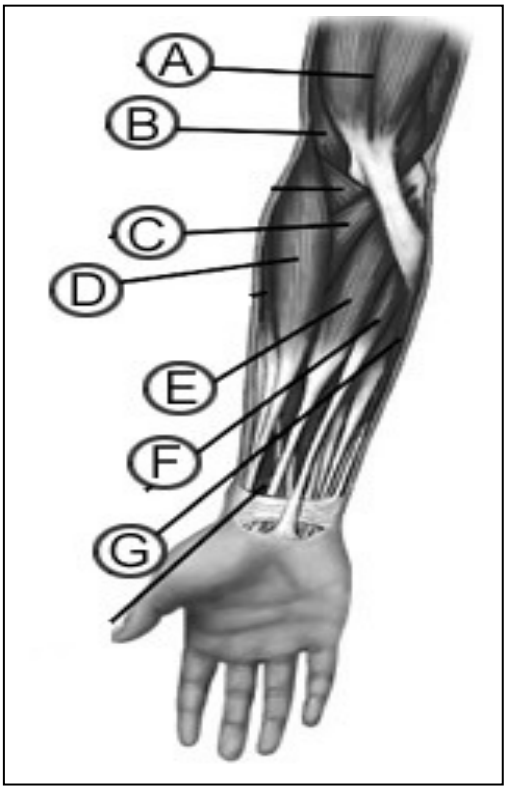

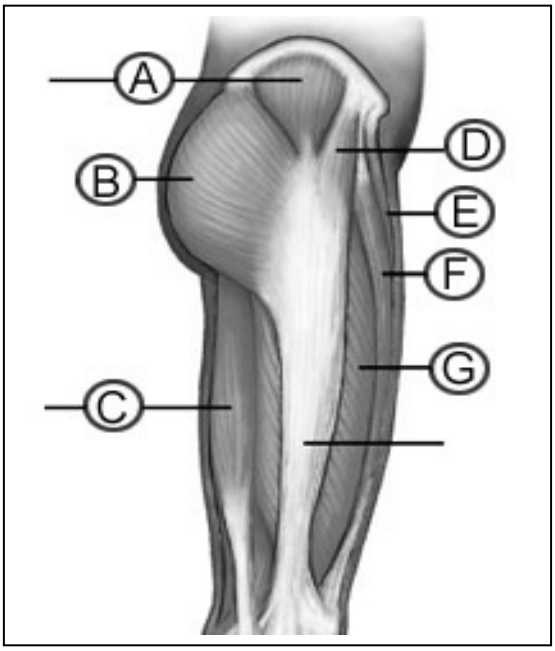

B. _____

C. _____

F. _____

G. _____

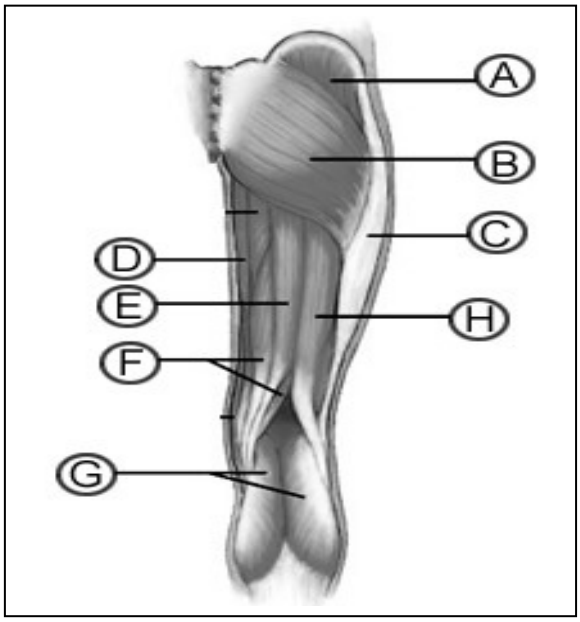

B. _____

E. _____

F. _____

G. _____

H. _____

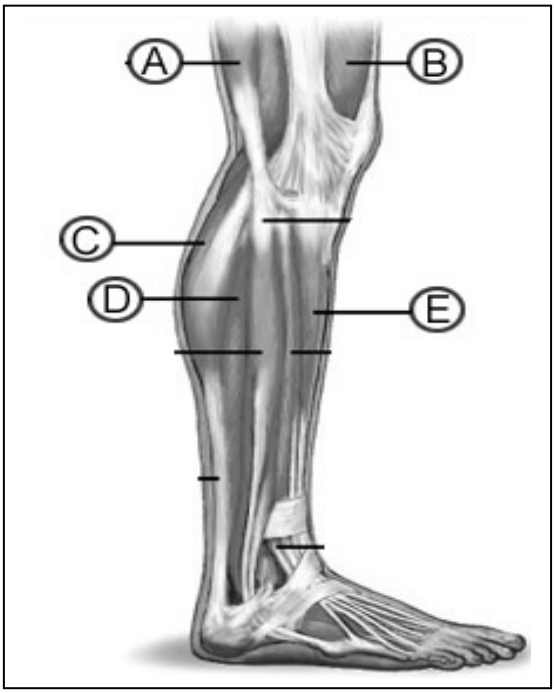

A. _____

B. _____

C. _____

D. _____

E. _____

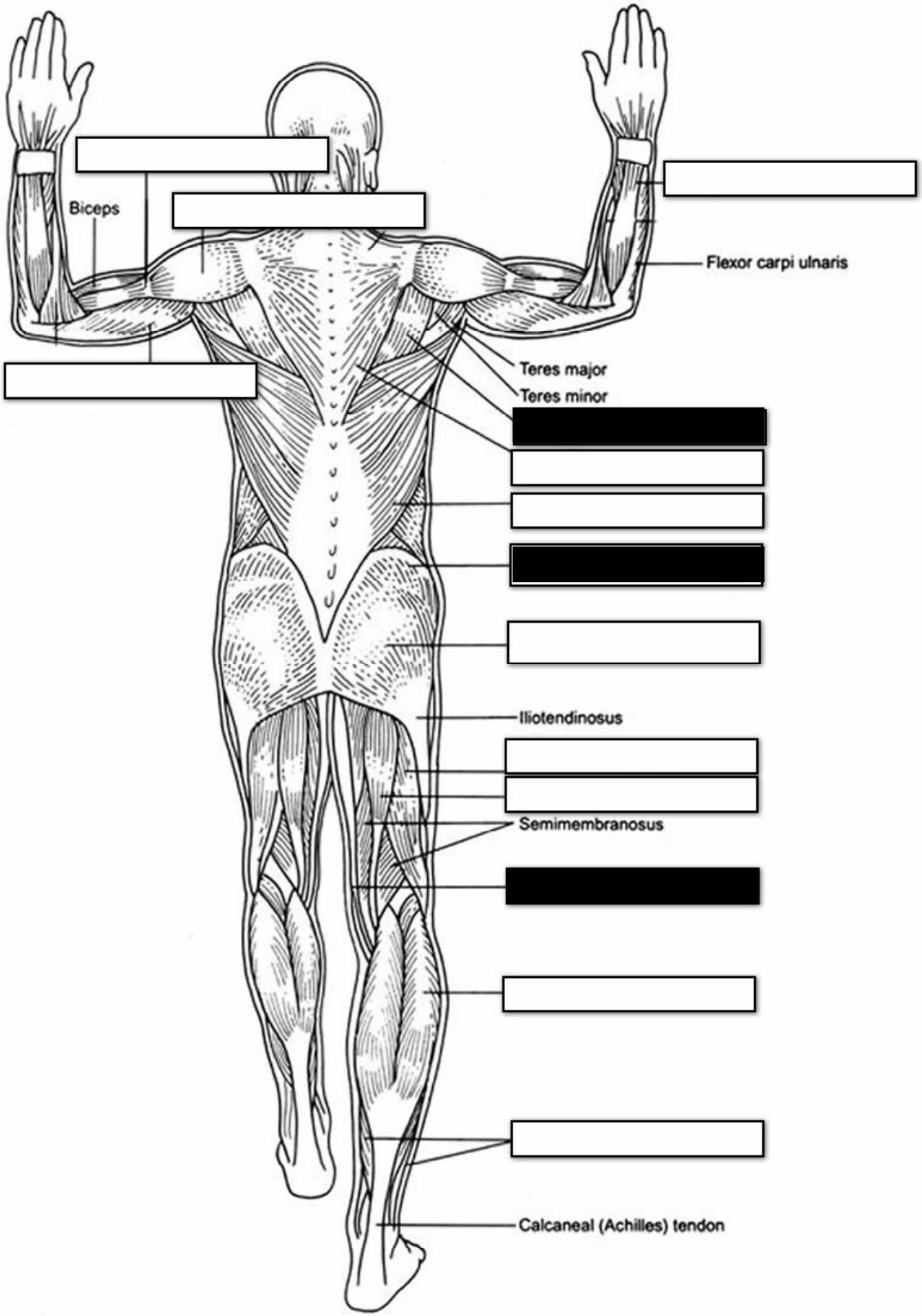
Biceps
Flexor carpi ulnaris
Teres major
Teres minor
Iliotendinosus
Semimembranosus
Calcaneal (Achilles) tendon

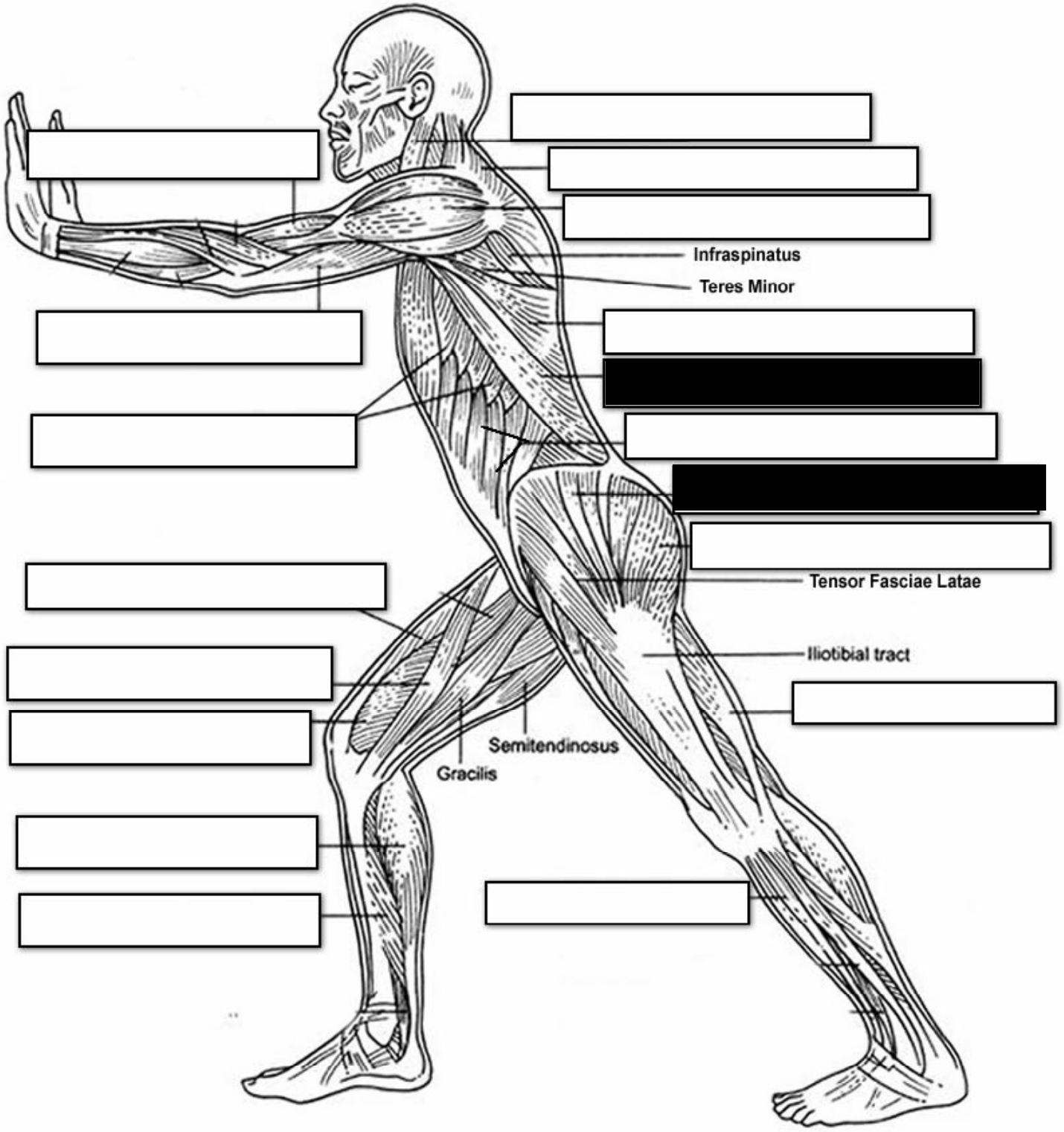
Infraspinatus
Teres Minor
Tensor Fasciae Latae
Iliotibial tract
Semitendinosus
Gracilis

Muscle Identification Activity

Name: _____ Period:_____ Date: _____

Directions: Identify and label the following muscles

A. _____

C. _____

D. _____

G. _____

H. _____

I. _____

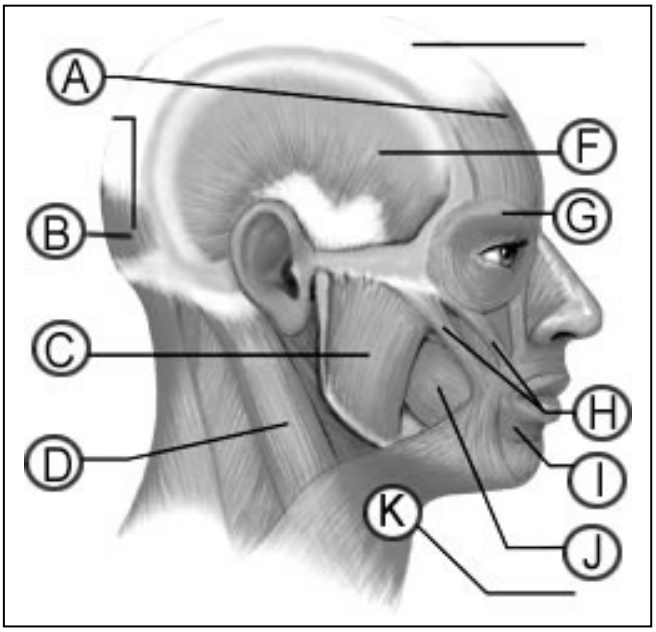

On the picture, circle where the *orbicularis oris* is located.

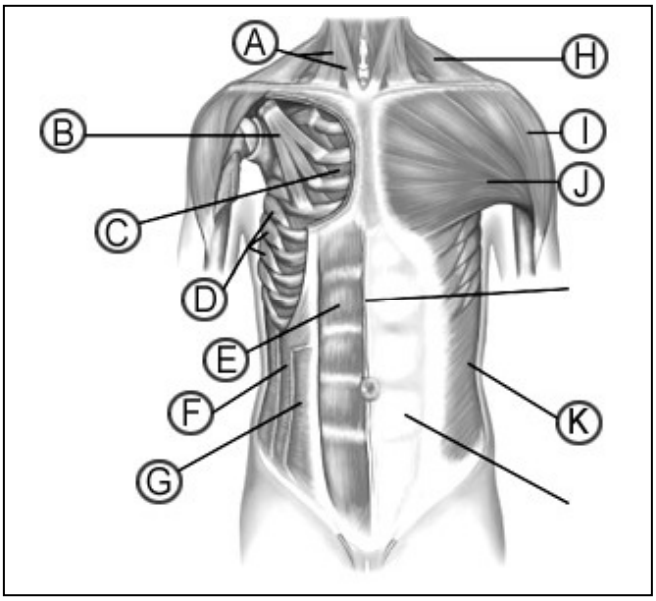

A. _____

C. _____

D. _____

E. _____

F. _____

G. _____

H. _____

I. _____

J. _____

K. _____

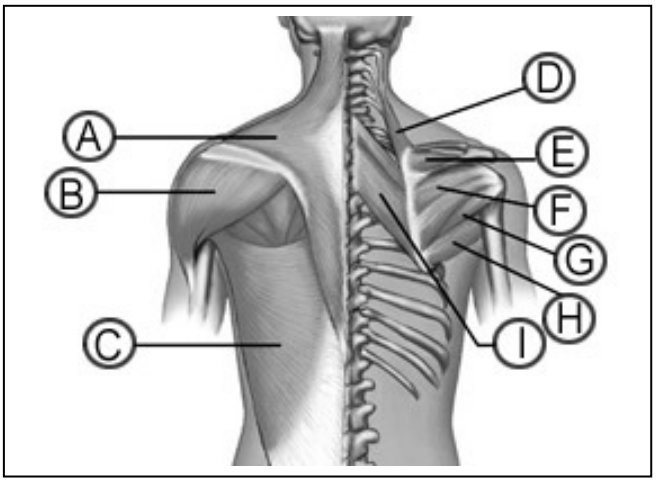

A. _____

B. _____

C. _____

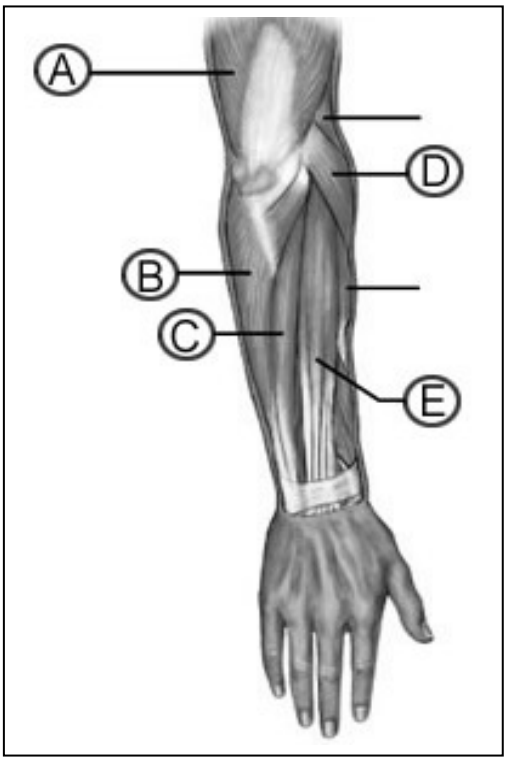

A. _____

C. _____

D. _____

B. _____

C. _____

D. _____

G. _____

Describe where the vastus intermedius is located.

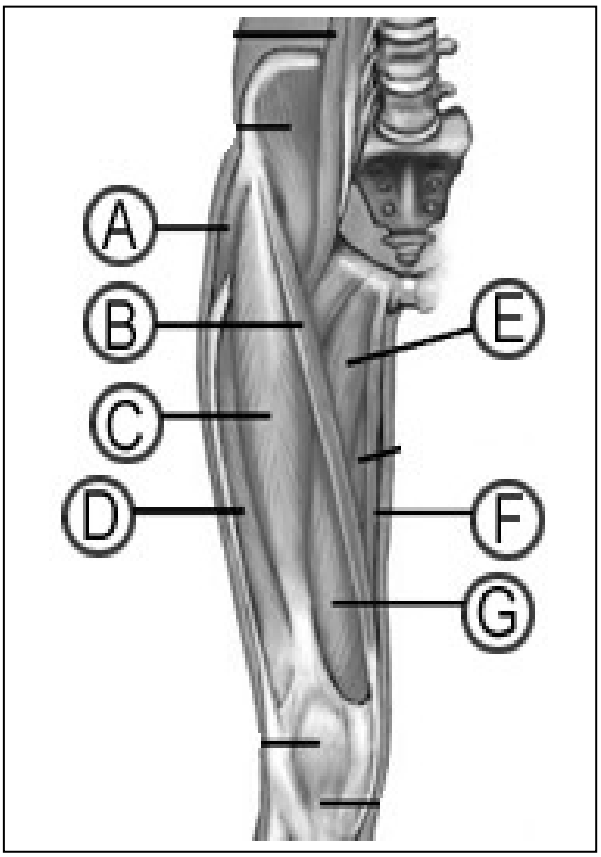

A. _____

E. _____

F. _____

G. _____

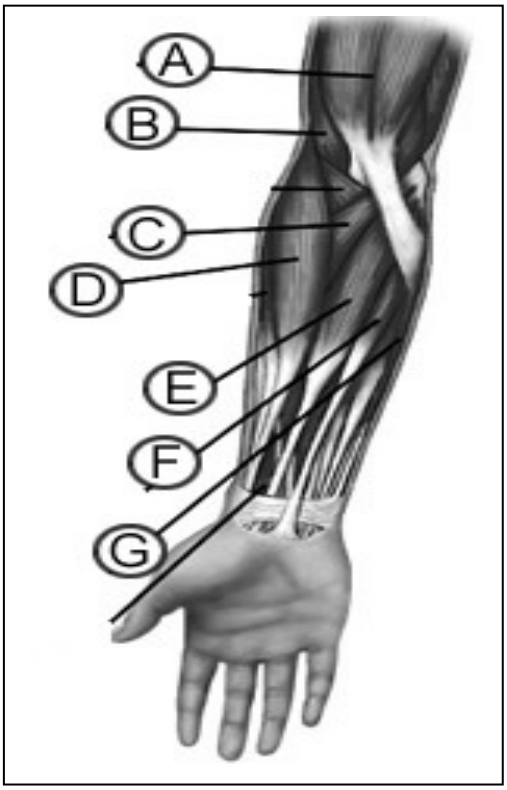

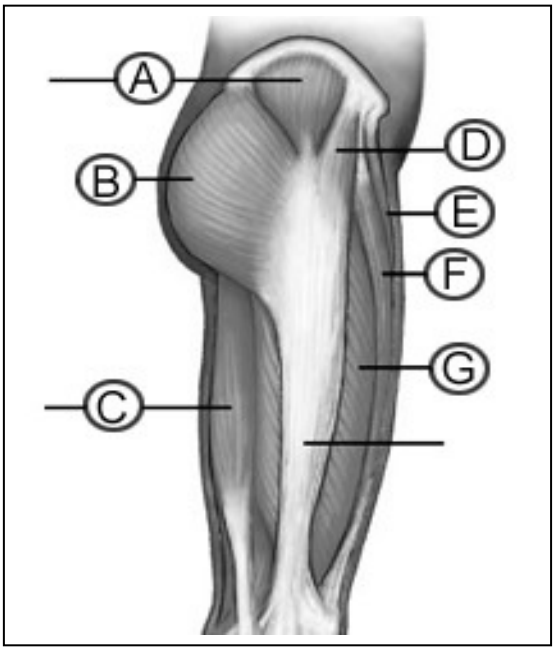

B. _____

C. _____

F. _____

G. _____

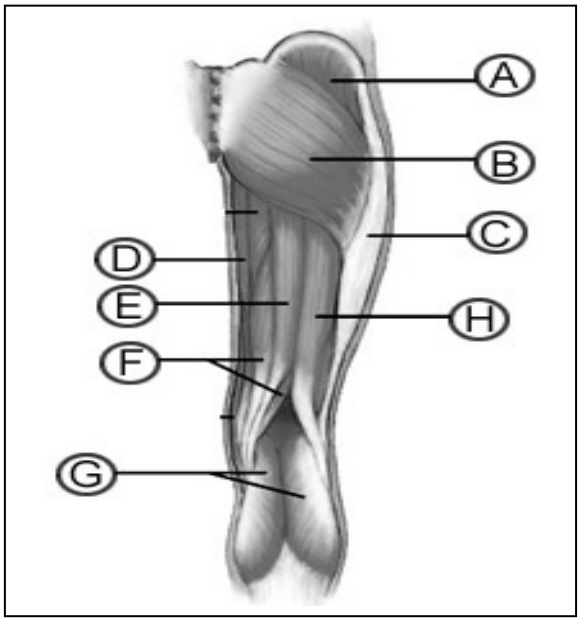

B. _____

E. _____

F. _____

G. _____

H. _____

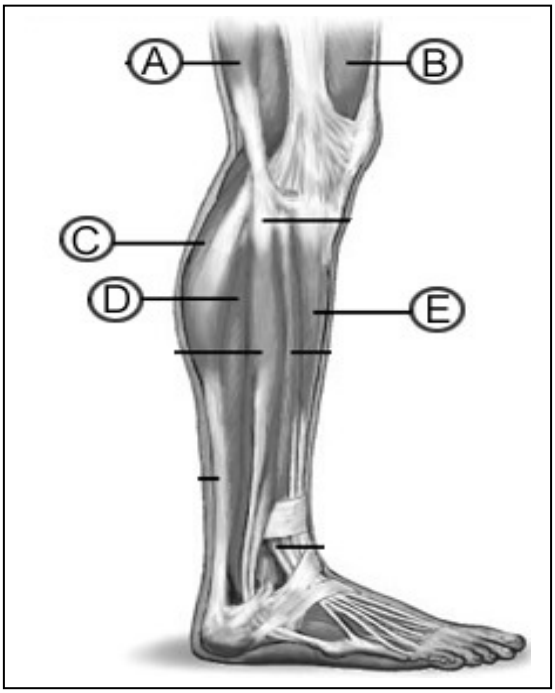

A. _____

B. _____

C. _____

D. _____

E. _____

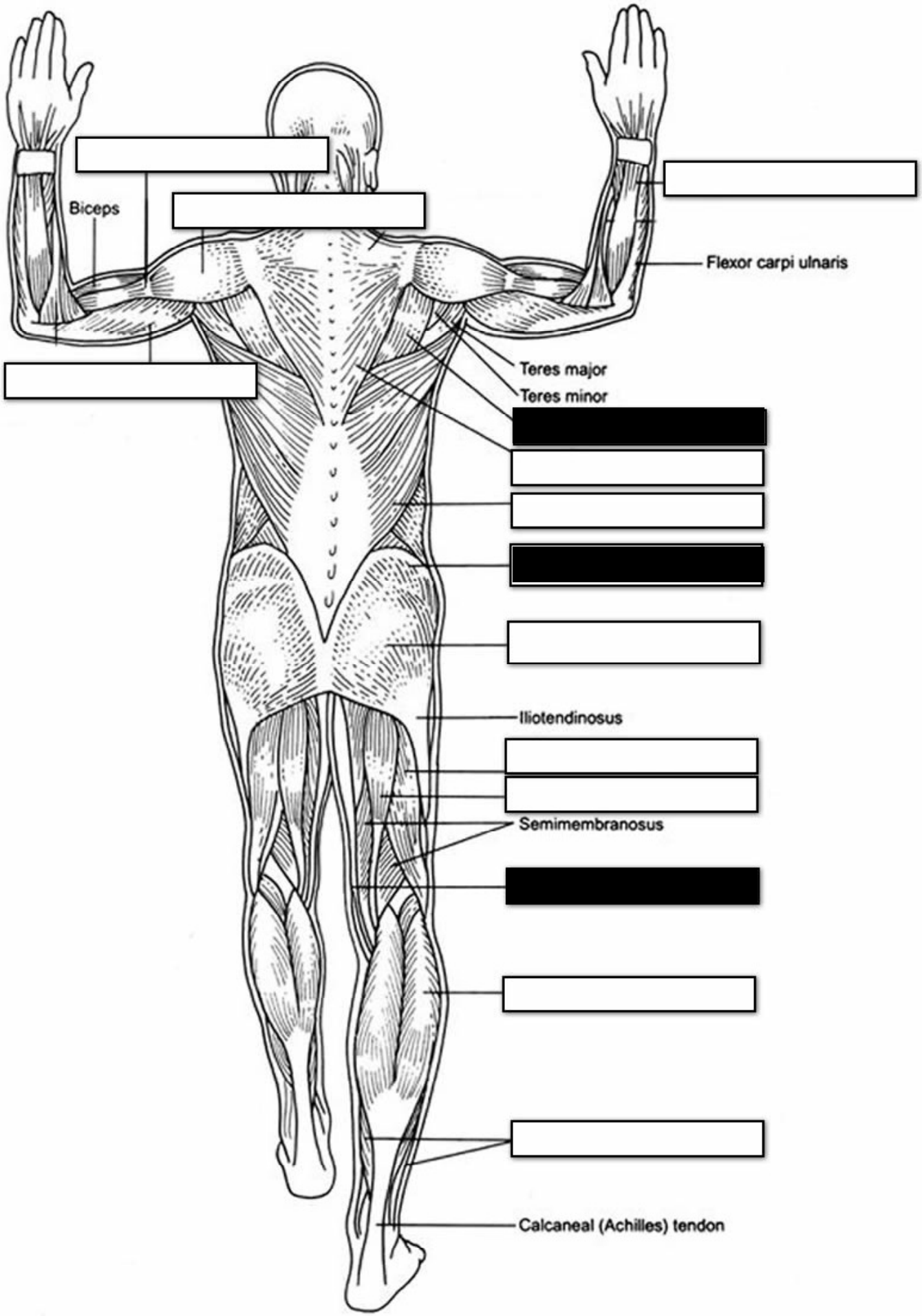
Biceps
Flexor carpi ulnaris
Teres major
Teres minor
Iliotendinosus
Semimembranosus
Calcaneal (Achilles) tendon

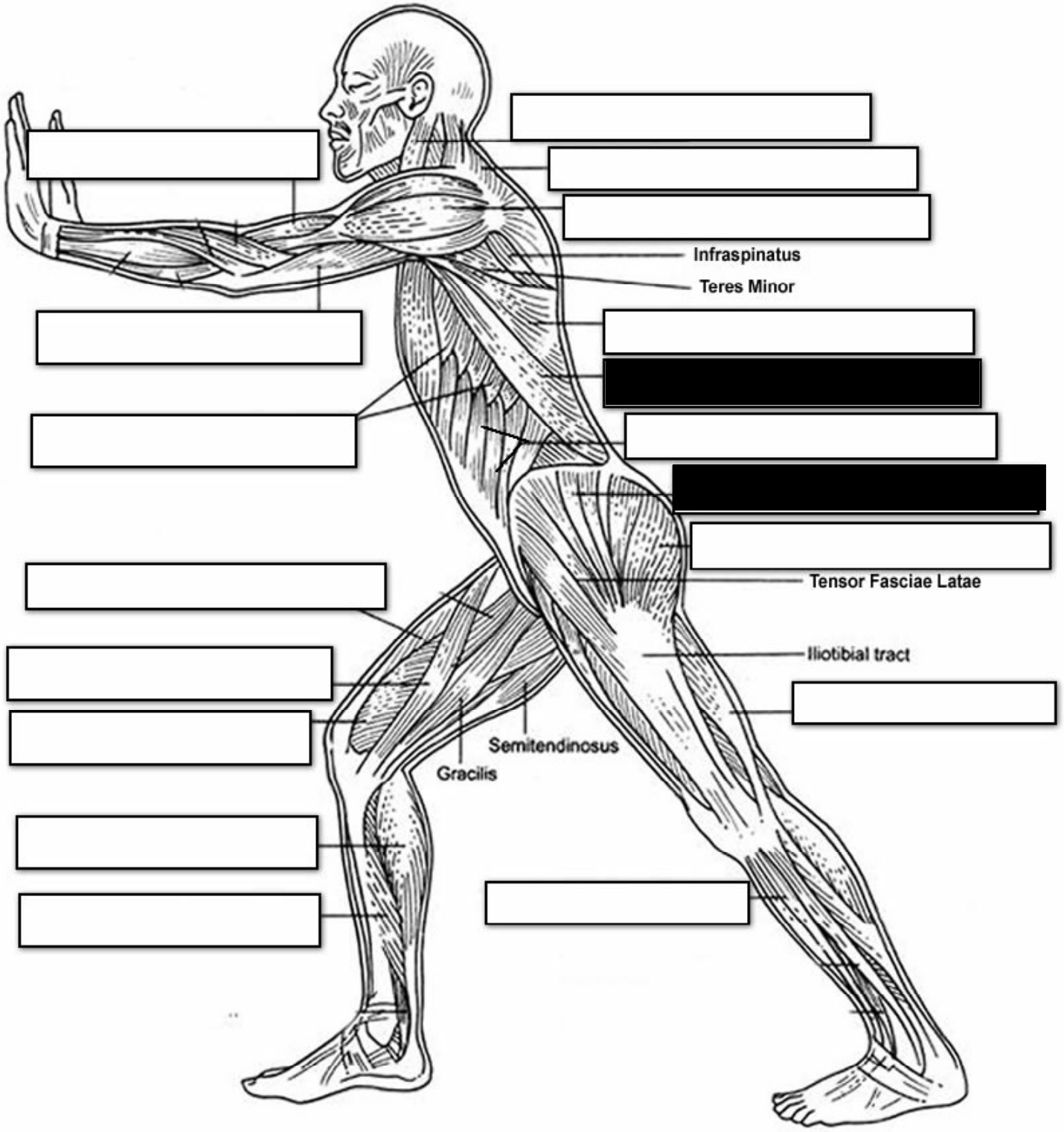
Infraspinatus
Teres Minor
Tensor Fasciae Latae
Iliotibial tract
Semitendinosus
Gracilis

Muscle Identification Activity

Name: _____ Period:_____ Date: _____

Directions: Identify and label the following muscles

A. _____

C. _____

D. _____

G. _____

H. _____

I. _____

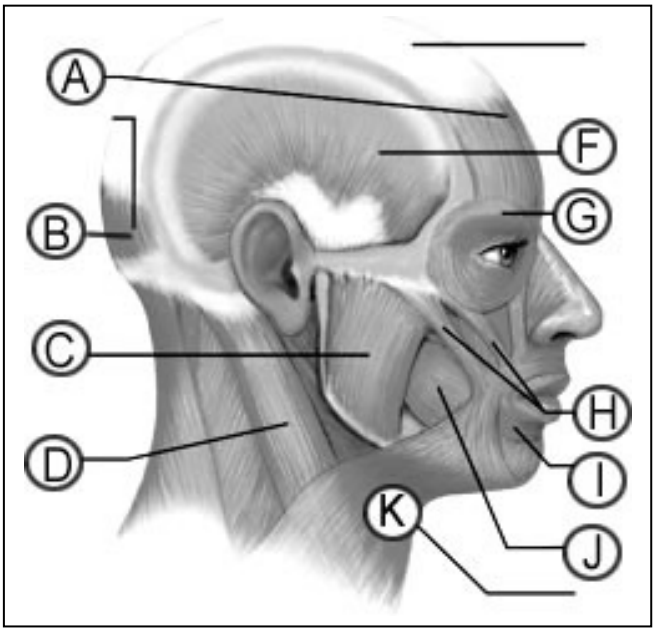

On the picture, circle where the *orbicularis oris* is located.

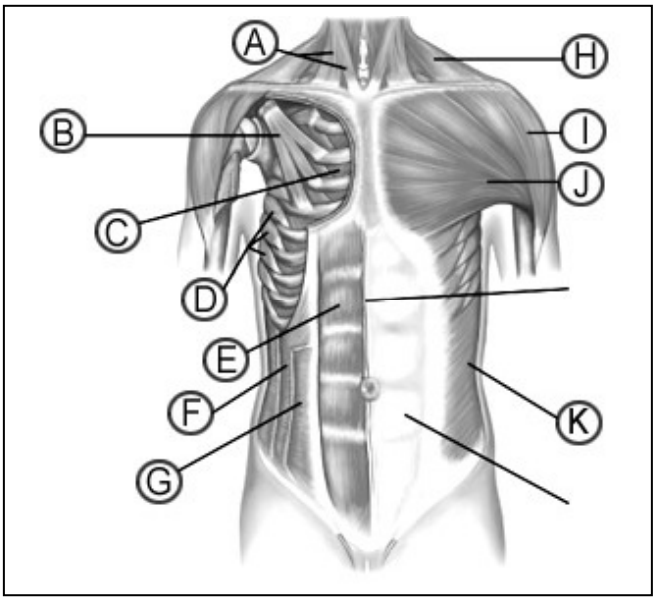

A. _____

C. _____

D. _____

E. _____

F. _____

G. _____

H. _____

I. _____

J. _____

K. _____

A. _____

B. _____

C. _____

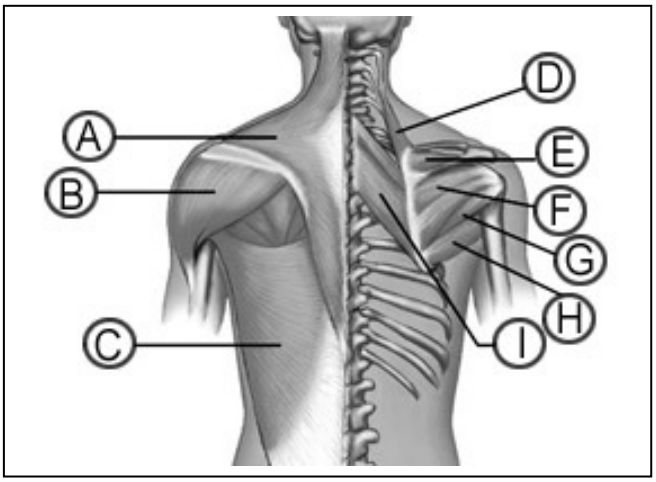

A. _____

C. _____

D. _____

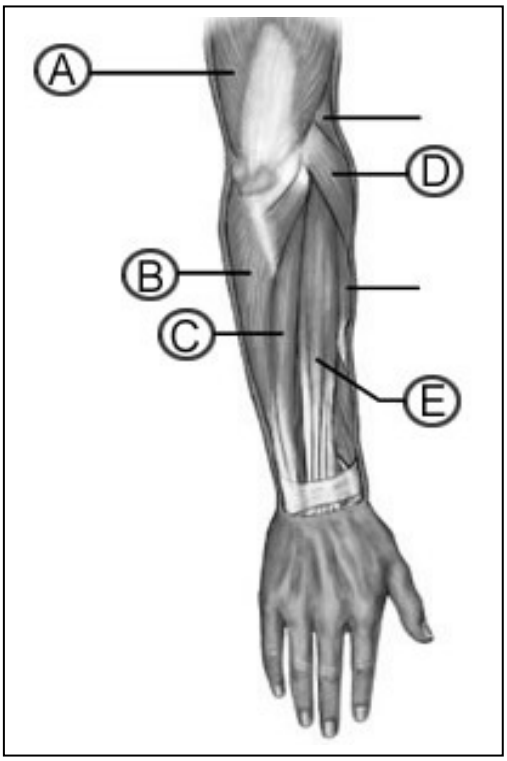

B. _____

C. _____

D. _____

G. _____

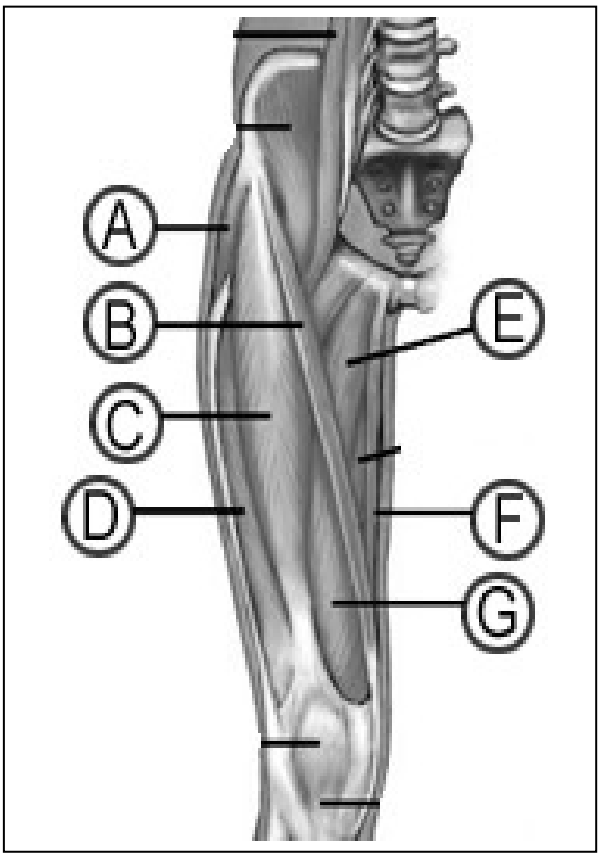

Describe where the vastus intermedius is located.

A. _____

E. _____

F. _____

G. _____

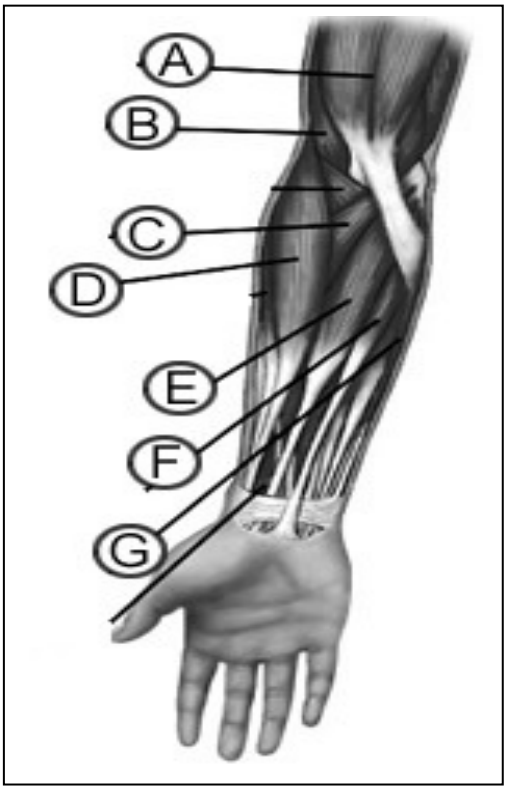

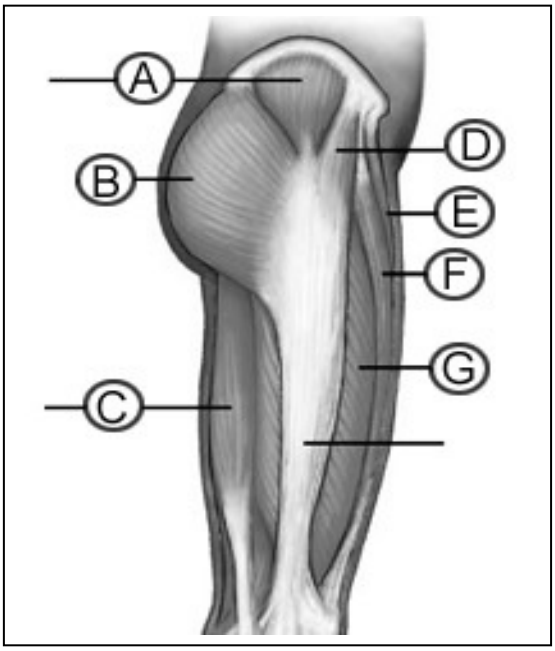

B. _____

C. _____

F. _____

G. _____

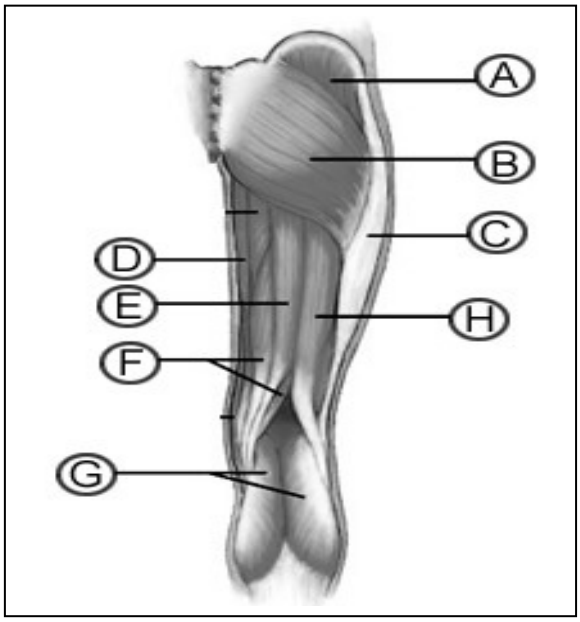

B. _____

E. _____

F. _____

G. _____

H. _____

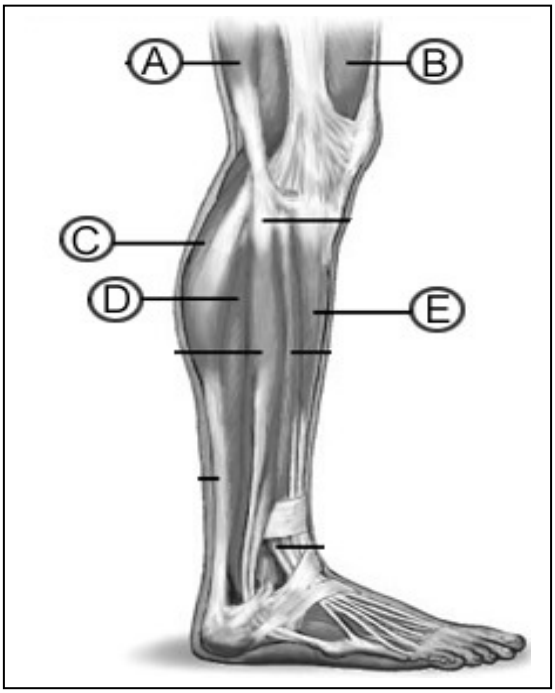

A. _____

B. _____

C. _____

D. _____

E. _____

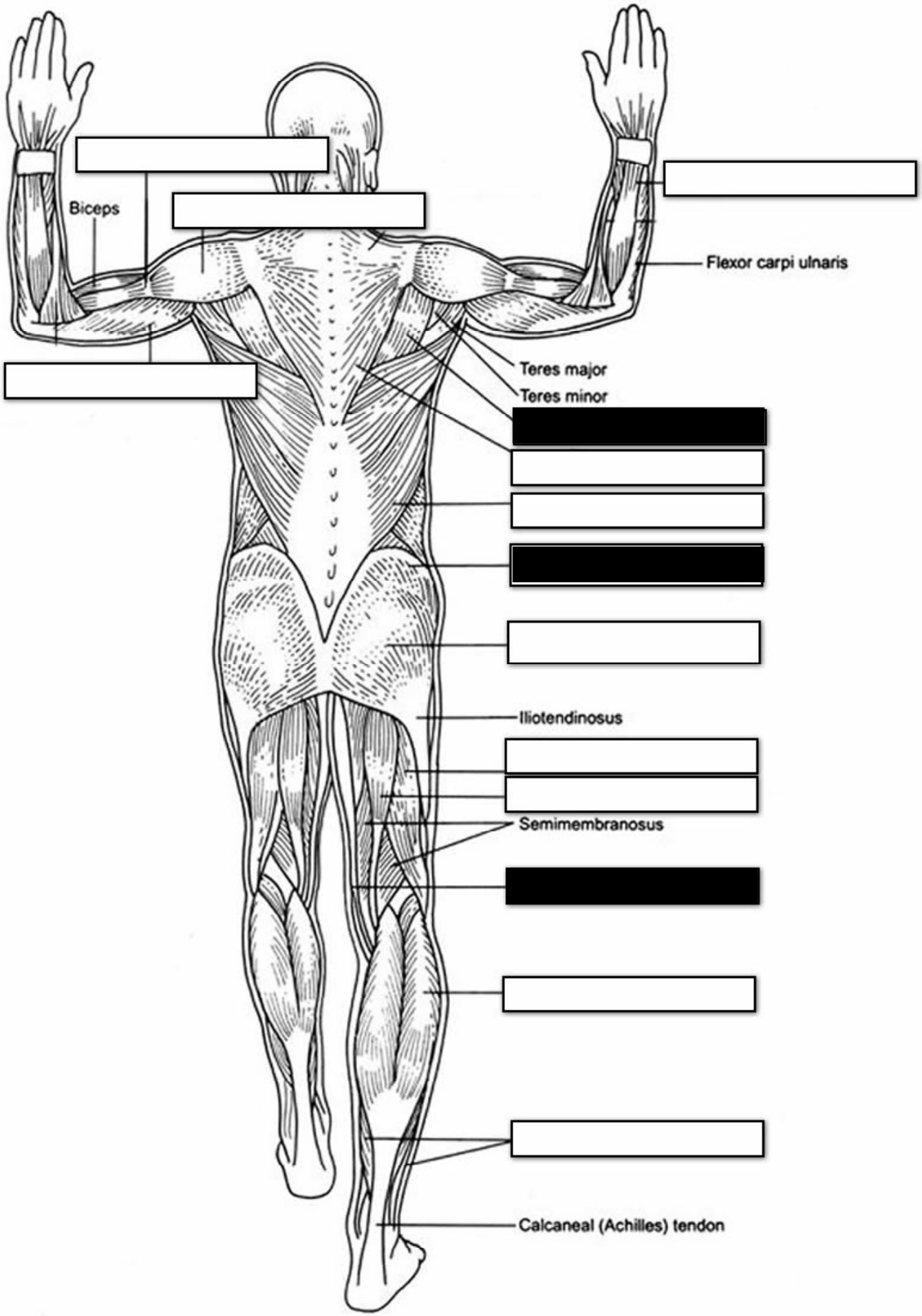
Biceps
Flexor carpi ulnaris
Teres major
Teres minor
Iliotendinosus
Semimembranosus
Calcaneal (Achilles) tendon

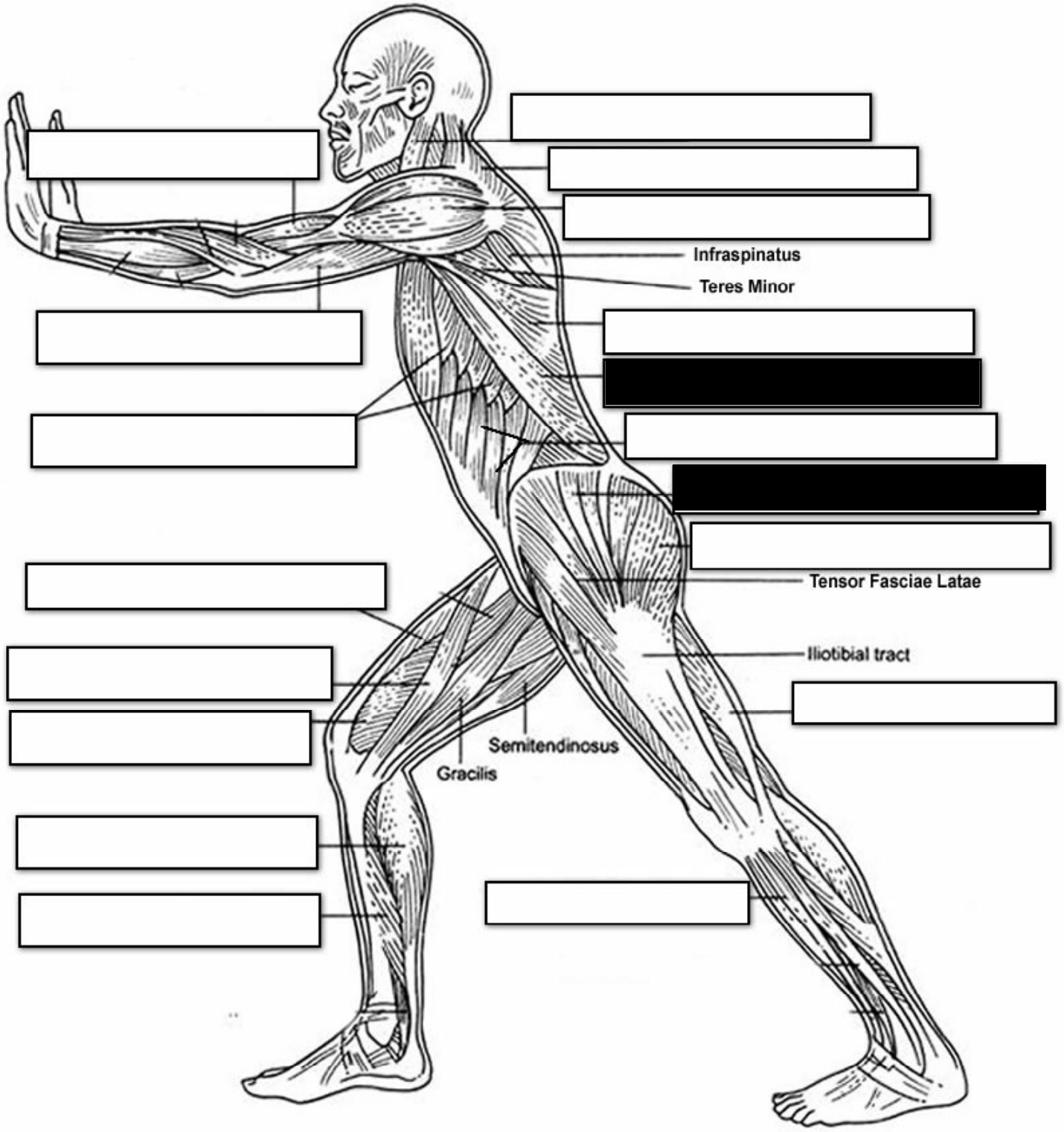
Infraspinatus
Teres Minor
Tensor Fasciae Latae
Iliotibial tract
Semitendinosus
Gracilis

Muscle Identification Activity

Name: _____ Period:_____ Date: _____

Directions: Identify and label the following muscles

A. _____

C. _____

D. _____

G. _____

H. _____

I. _____

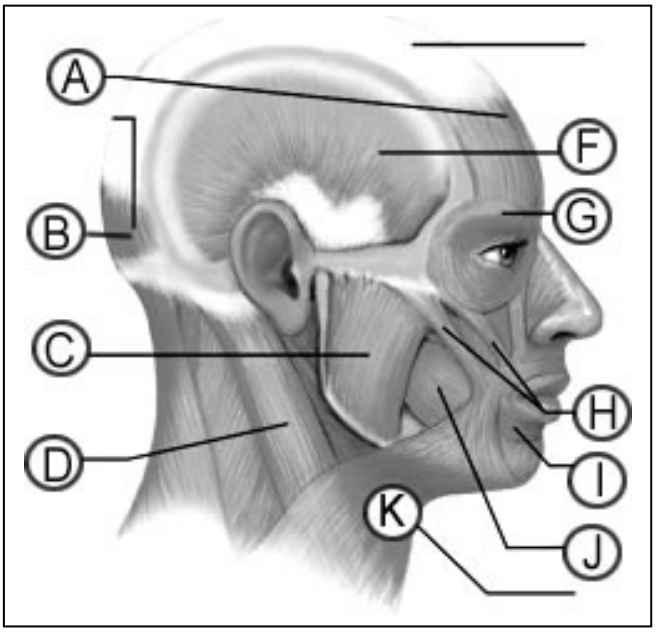

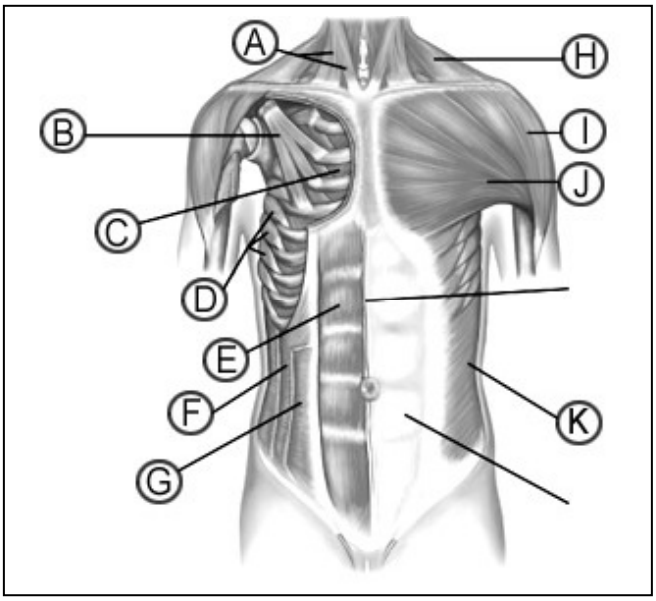

On the picture, circle where the *orbicularis oris* is located.

A. _____

C. _____

D. _____

E. _____

F. _____

G. _____

H. _____

I. _____

J. _____

K. _____

A. _____

B. _____

C. _____

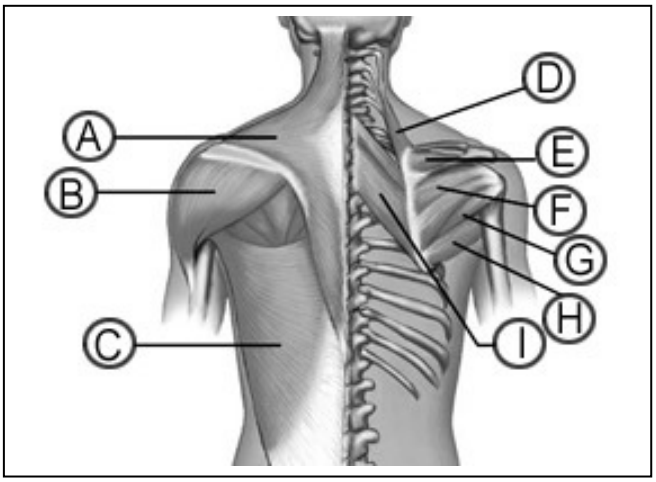

A. _____

C. _____

D. _____

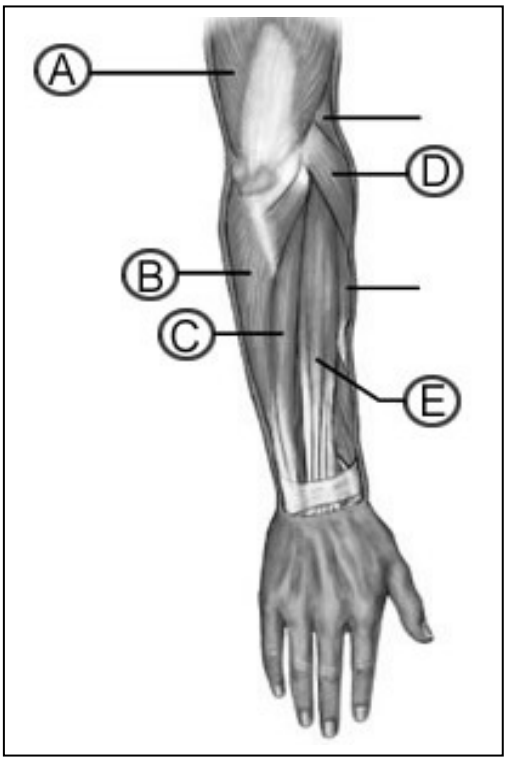

B. _____

C. _____

D. _____

G. _____

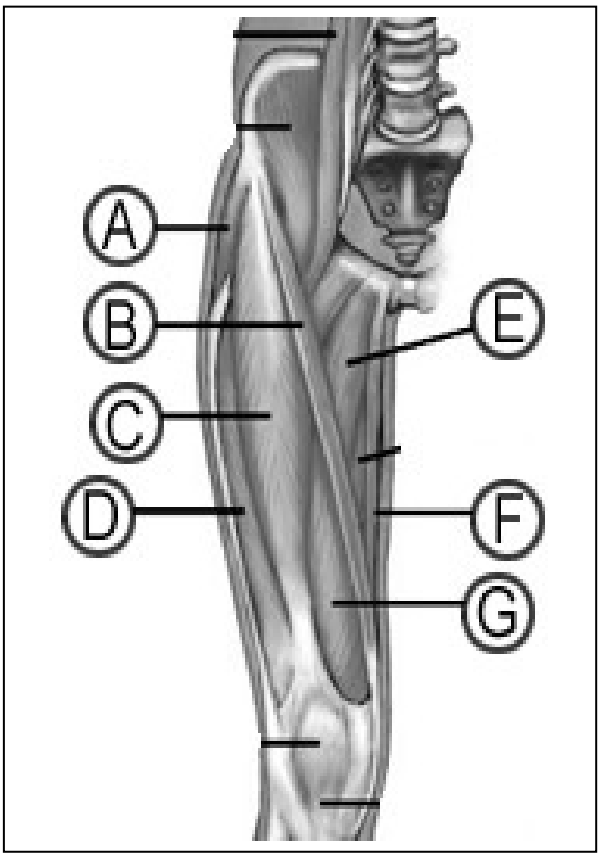

Describe where the vastus intermedius is located.

A. _____

E. _____

F. _____

G. _____

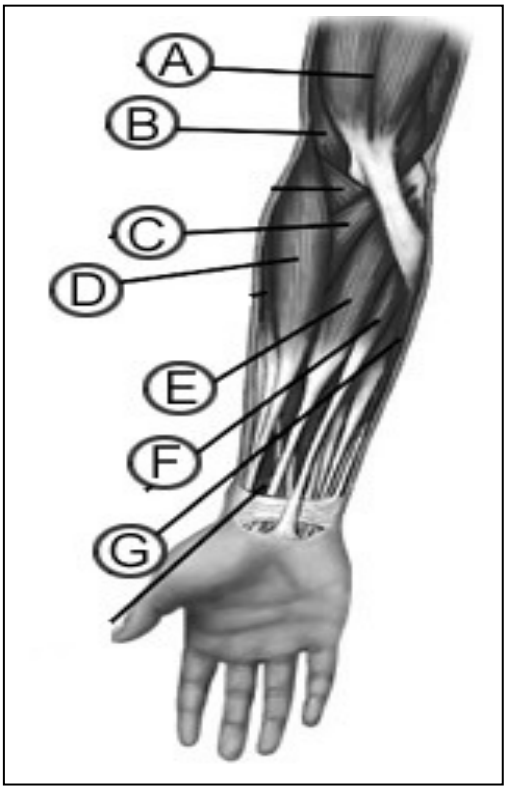

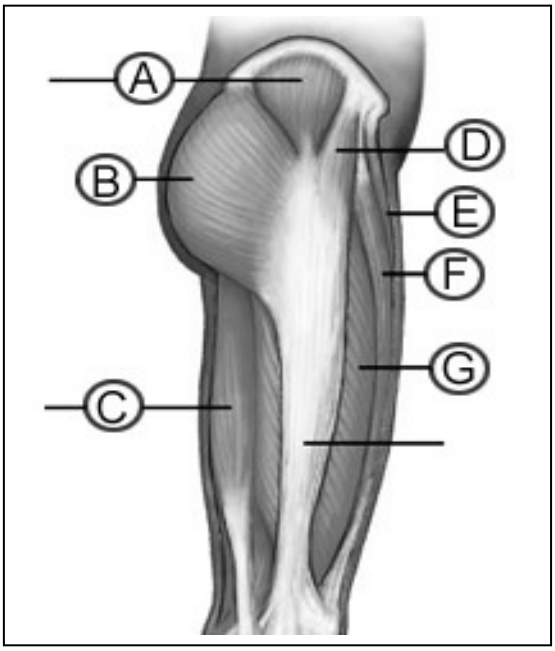

B. _____

C. _____

F. _____

G. _____

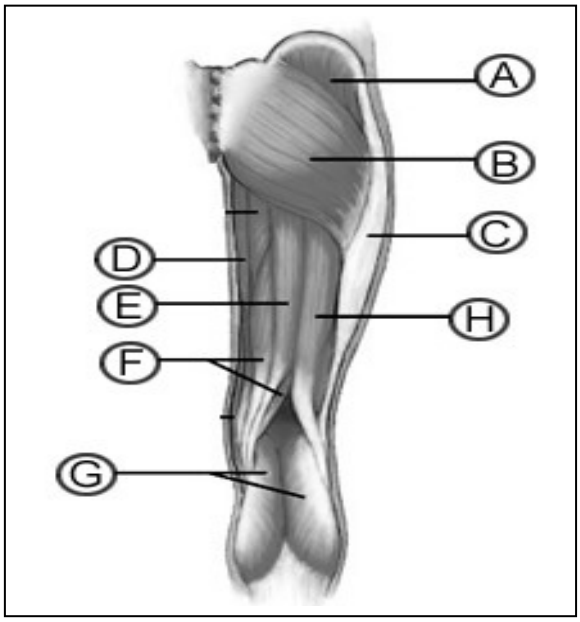

B. _____

E. _____

F. _____

G. _____

H. _____

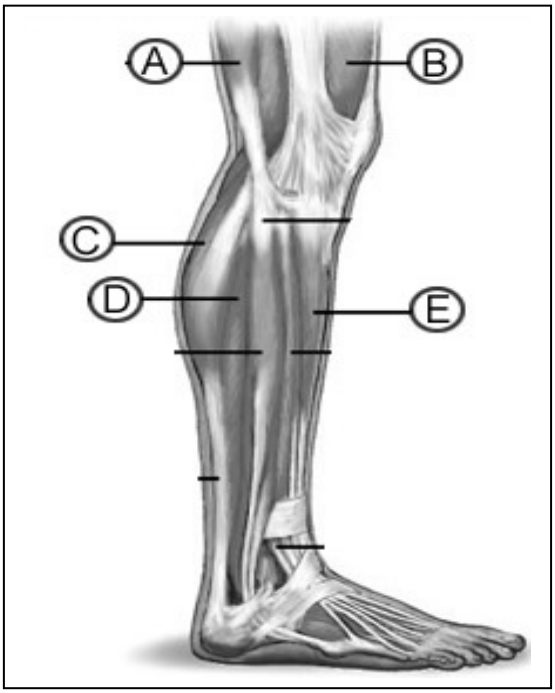

A. _____

B. _____

C. _____

D. _____

E. _____

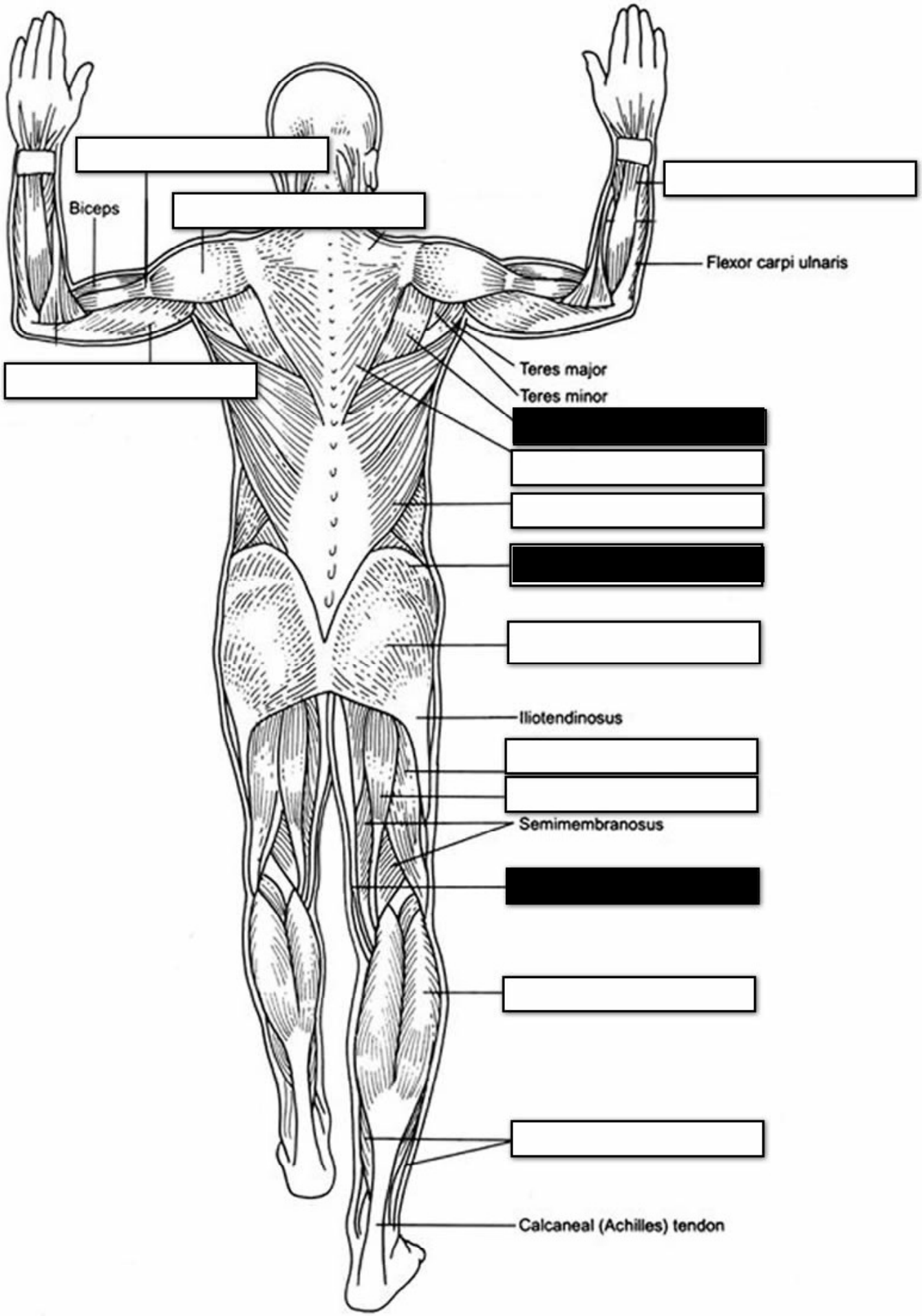
Biceps
Flexor carpi ulnaris
Teres major
Teres minor
Iliotendinosus
Semimembranosus
Calcaneal (Achilles) tendon

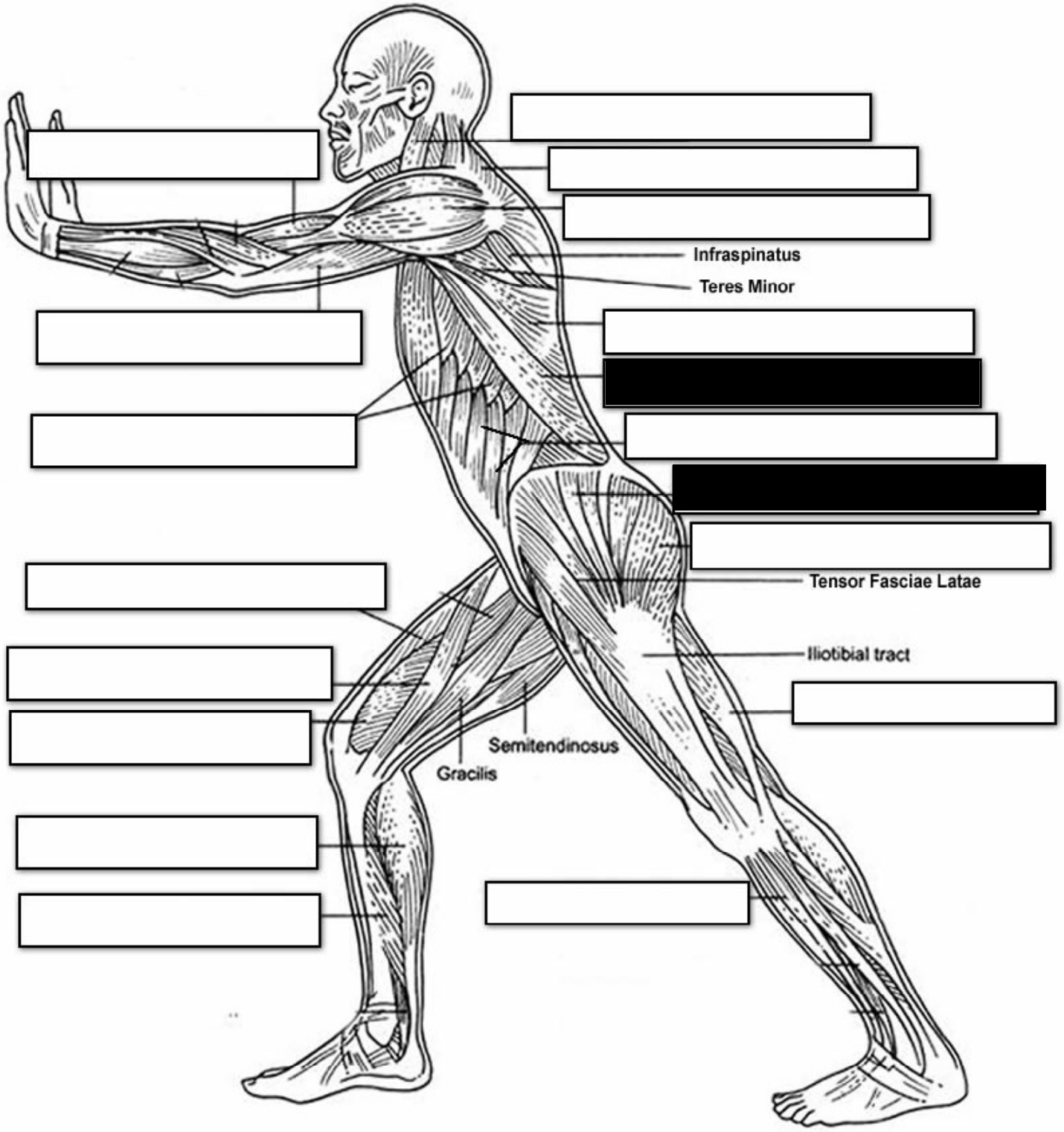
Infraspinatus
Teres Minor
Tensor Fasciae Latae
Iliotibial tract
Semitendinosus
Gracilis

Muscle Identification Activity

Name: _____ Period:_____ Date: _____

Directions: Identify and label the following muscles

A. _____

C. _____

D. _____

G. _____

H. _____

I. _____

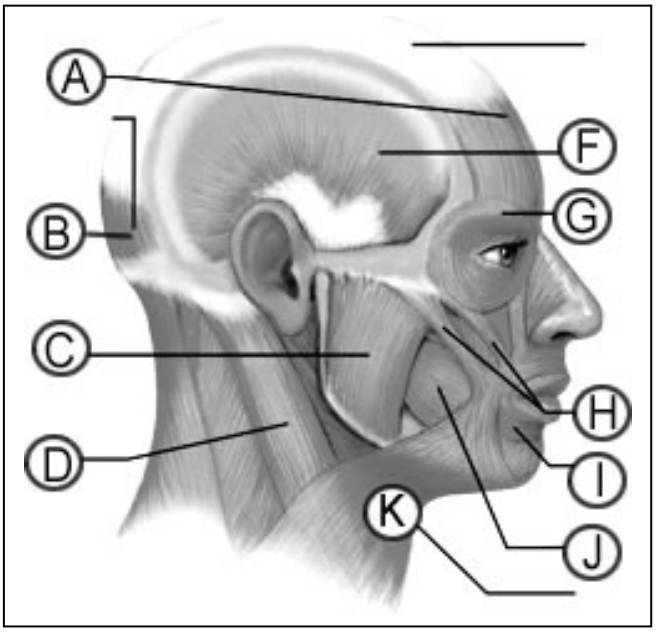

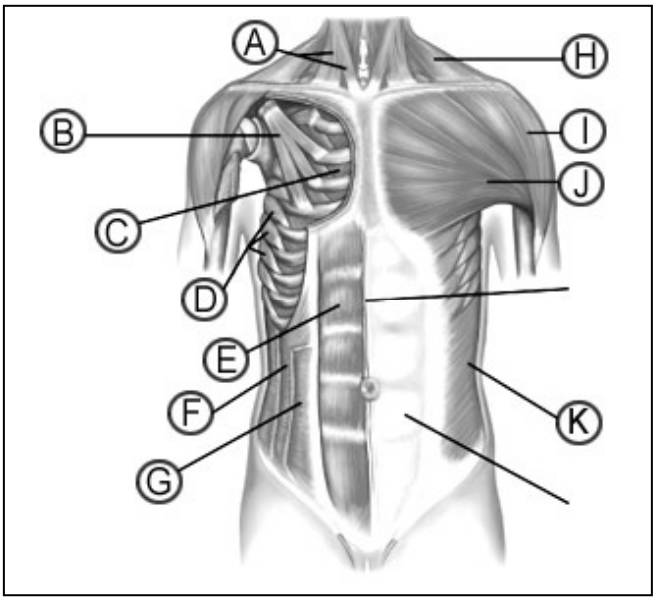

On the picture, circle where the *orbicularis oris* is located.

A. _____

C. _____

D. _____

E. _____

F. _____

G. _____

H. _____

I. _____

J. _____

K. _____

A. _____

B. _____

C. _____

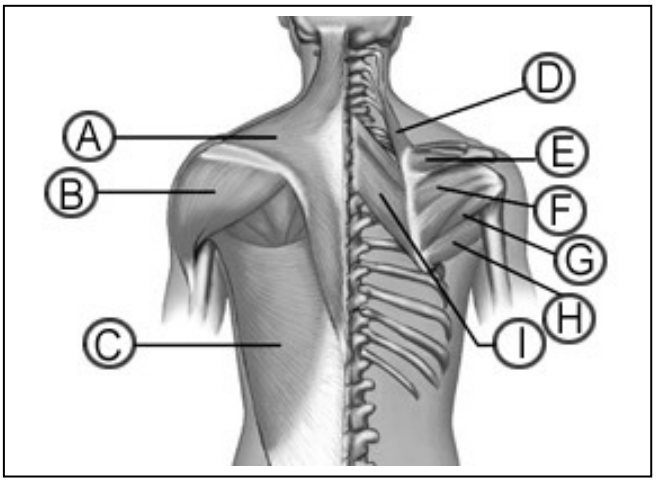

A. _____

C. _____

D. _____

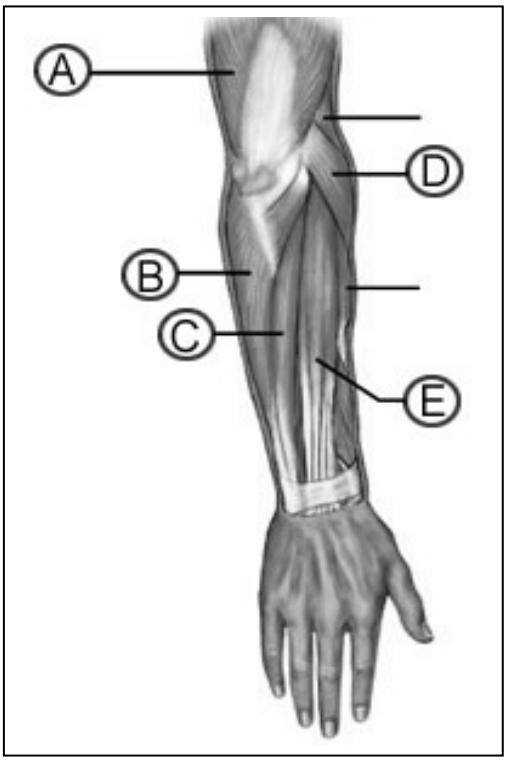

B. _____

C. _____

D. _____

G. _____

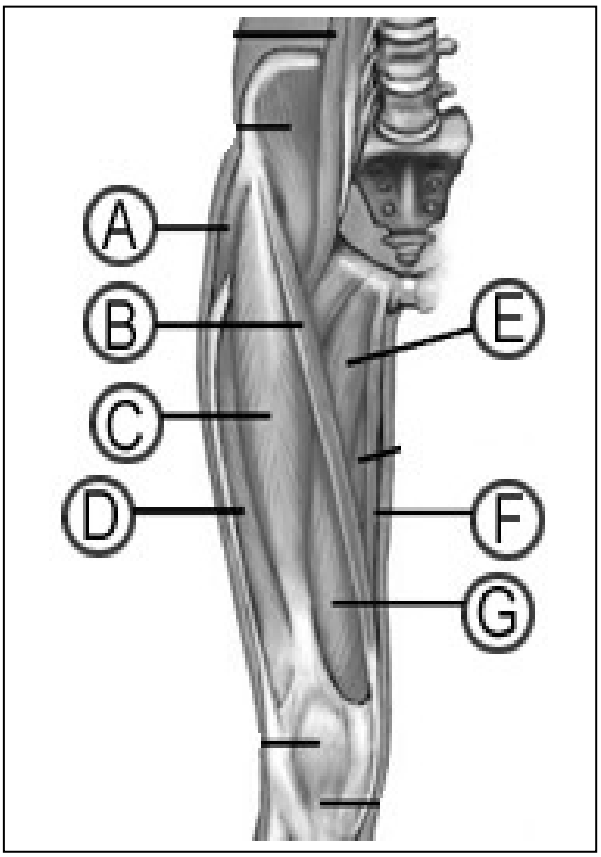

Describe where the vastus intermedius is located.

A. _____

E. _____

F. _____

G. _____

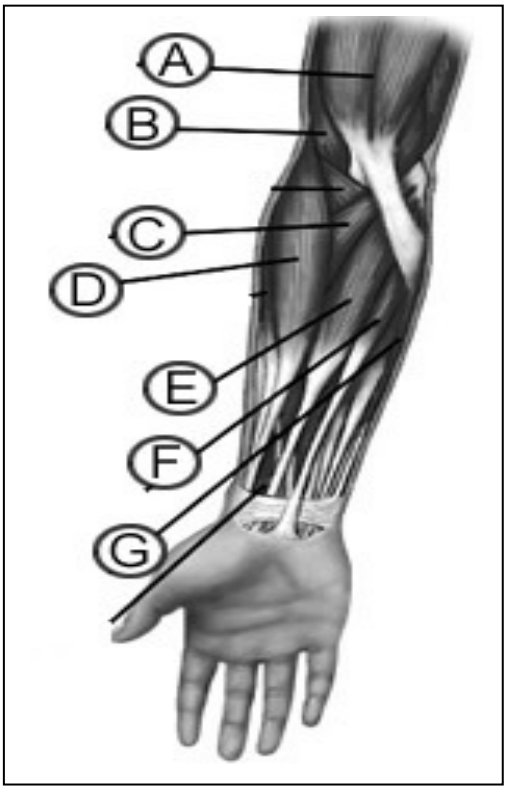

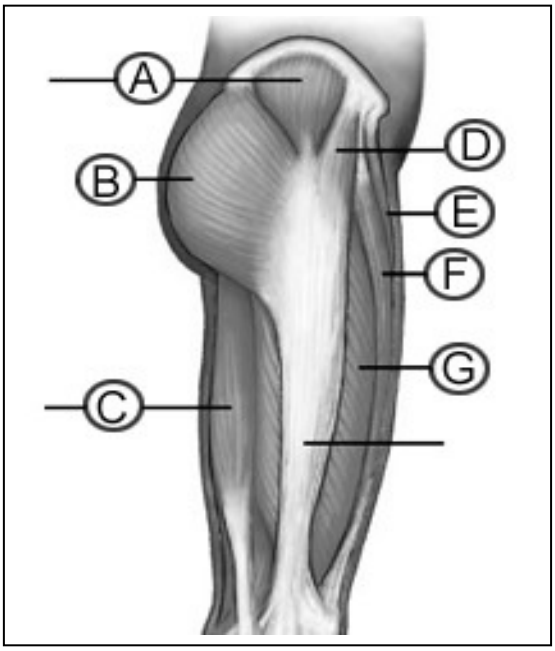

B. _____

C. _____

F. _____

G. _____

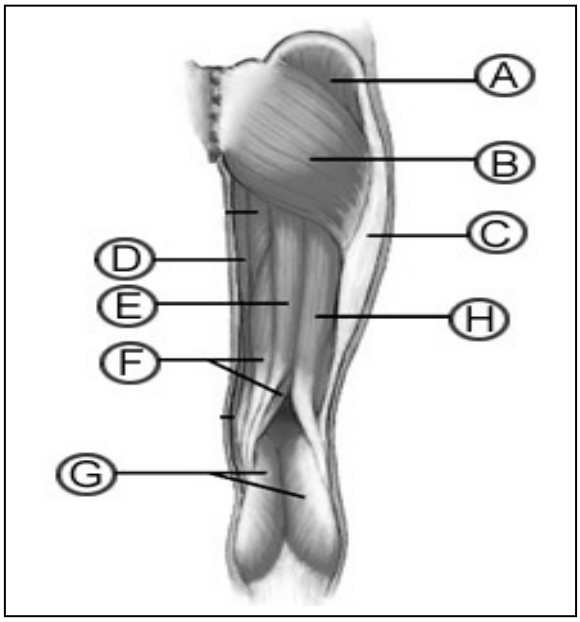

B. _____

E. _____

F. _____

G. _____

H. _____

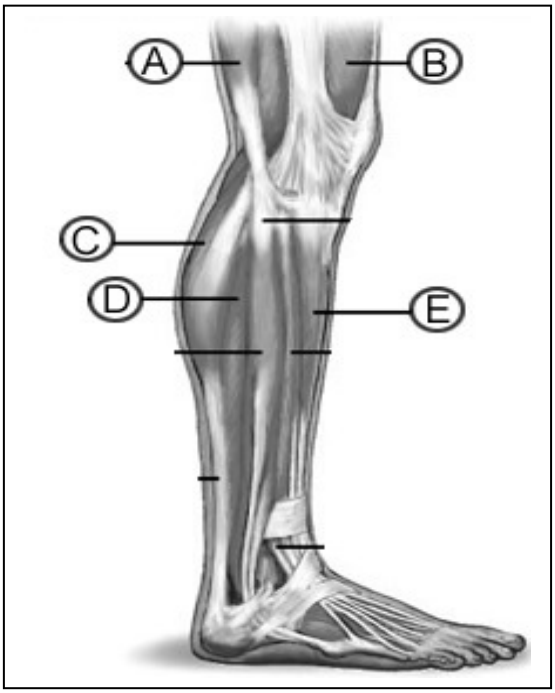

A. _____

B. _____

C. _____

D. _____

E. _____

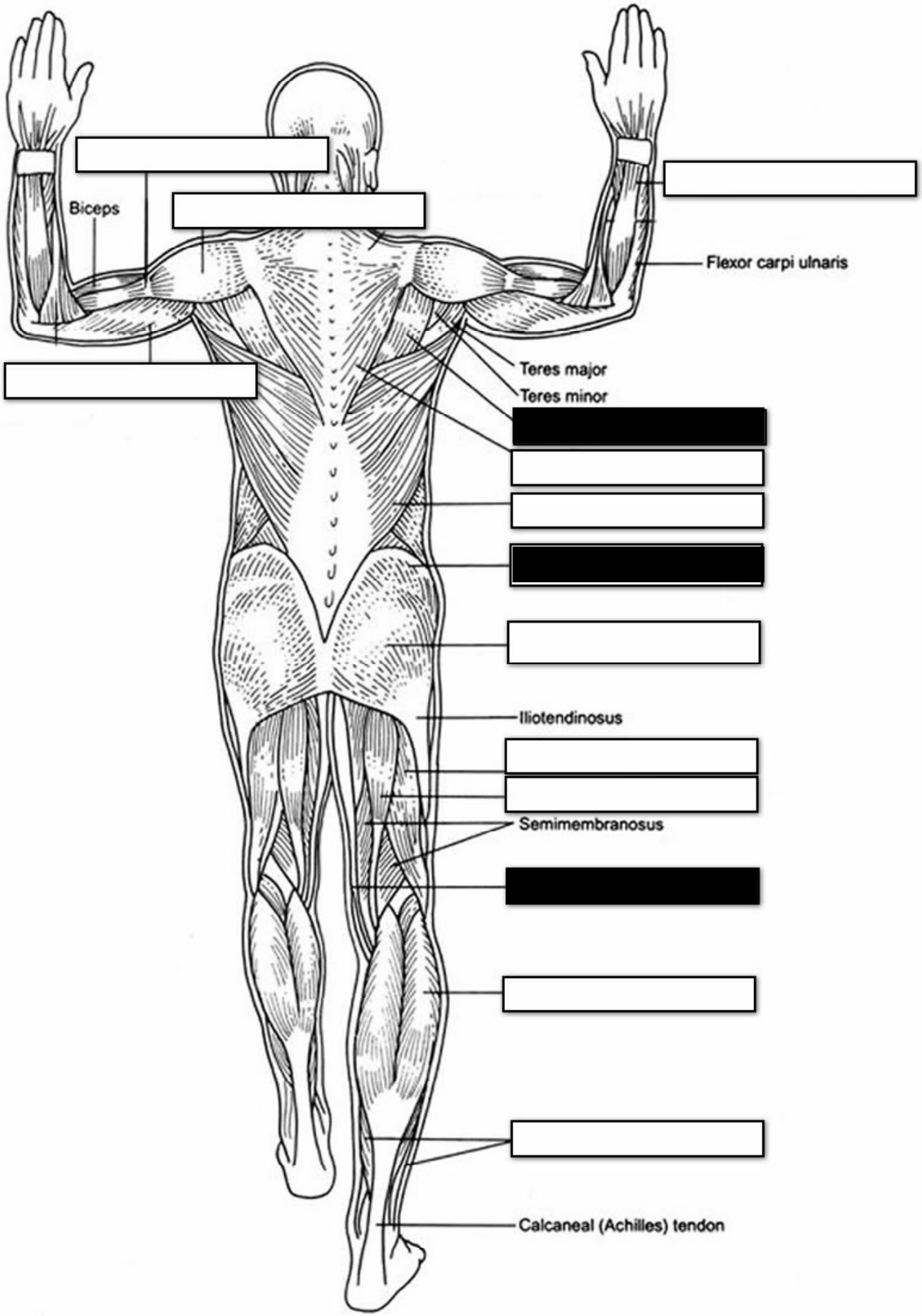
Biceps
Flexor carpi ulnaris
Teres major
Teres minor
Iliotendinosus
Semimembranosus
Calcaneal (Achilles) tendon

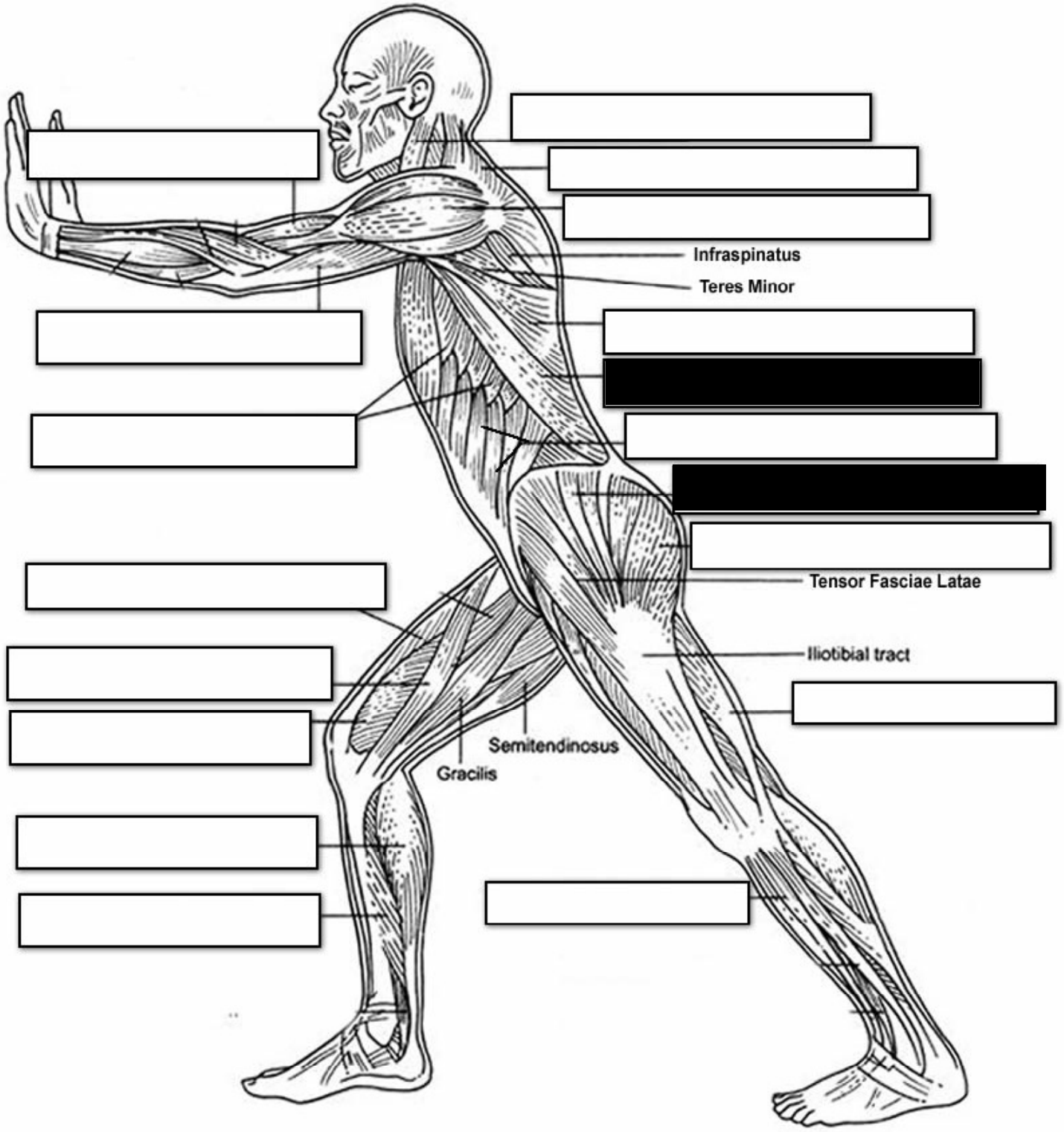
Infraspinatus
Teres Minor
Tensor Fasciae Latae
Iliotibial tract
Semitendinosus
Gracilis

Muscle Identification Activity

Name: _____ Period:_____ Date: _____

Directions: Identify and label the following muscles

A. _____

C. _____

D. _____

G. _____

H. _____

I. _____

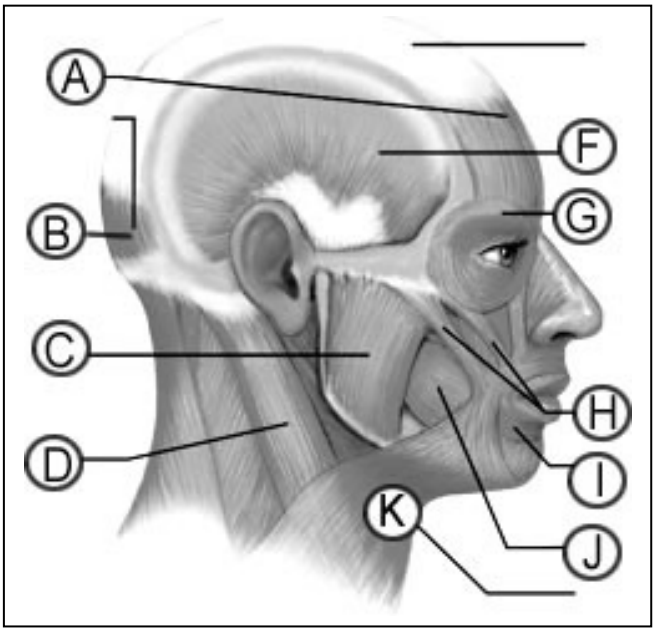

On the picture, circle where the *orbicularis oris* is located.

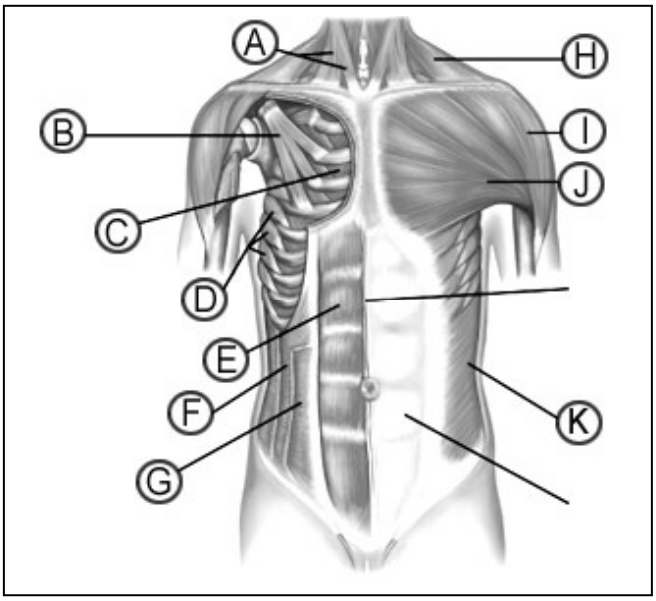

A. _____

C. _____

D. _____

E. _____

F. _____

G. _____

H. _____

I. _____

J. _____

K. _____

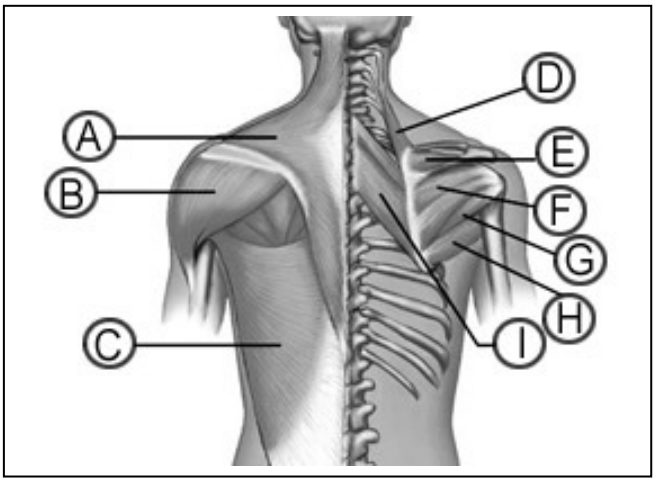

A. _____

B. _____

C. _____

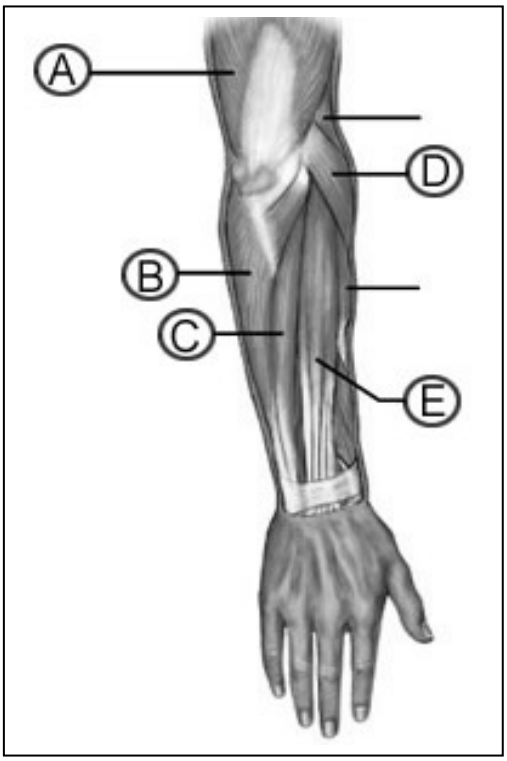

A. _____

C. _____

D. _____

B. _____

C. _____

D. _____

G. _____

Describe where the vastus intermedius is located.

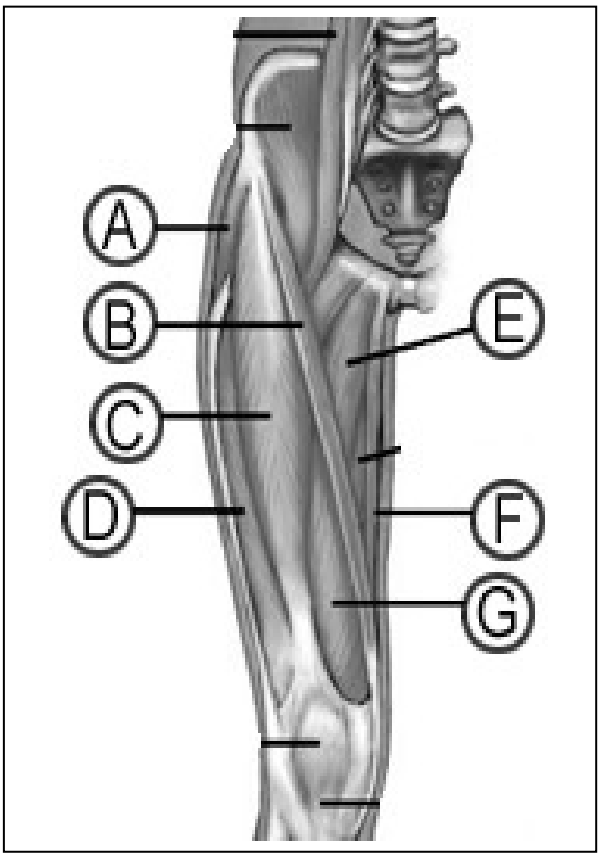

A. _____

E. _____

F. _____

G. _____

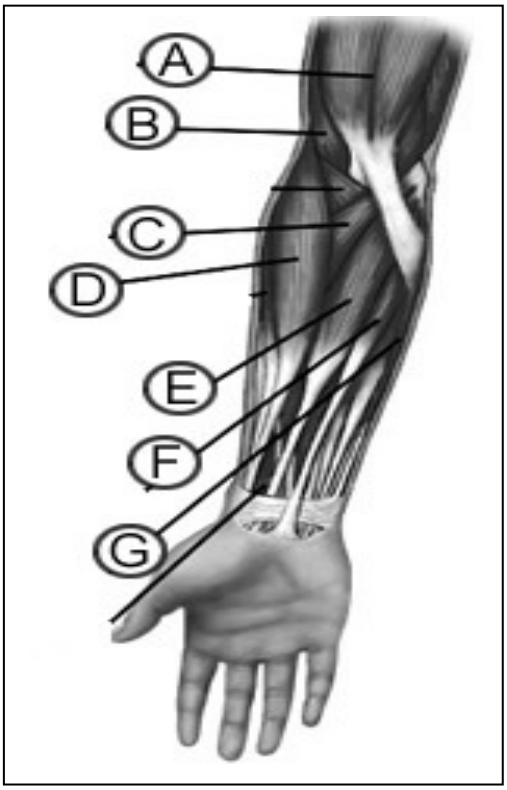

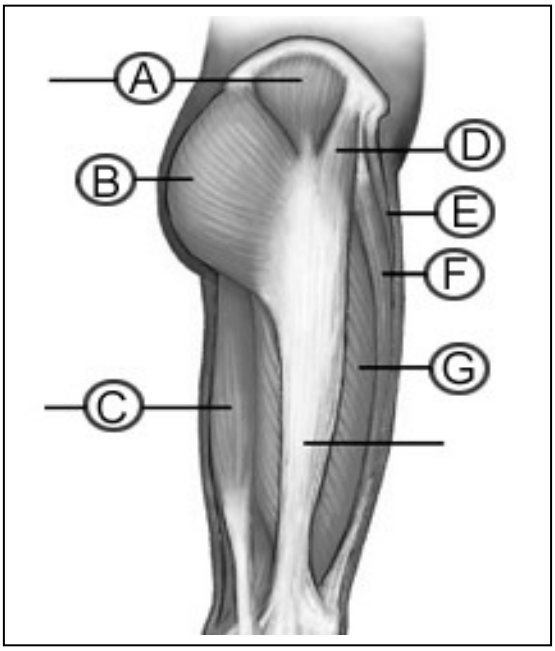

B. _____

C. _____

F. _____

G. _____

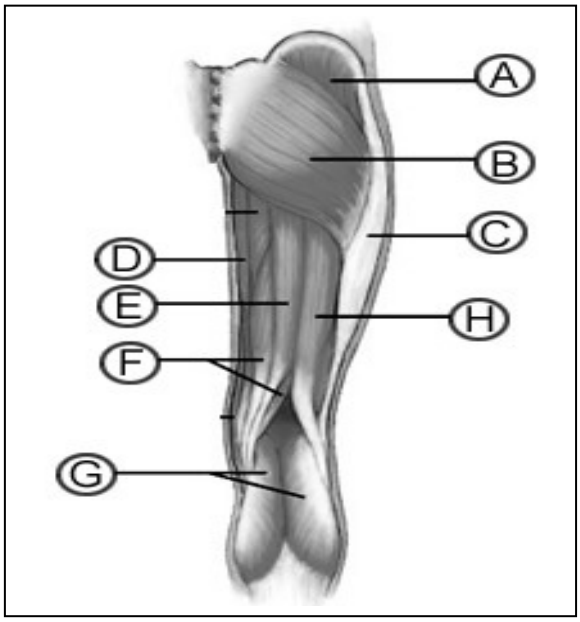

B. _____

E. _____

F. _____

G. _____

H. _____

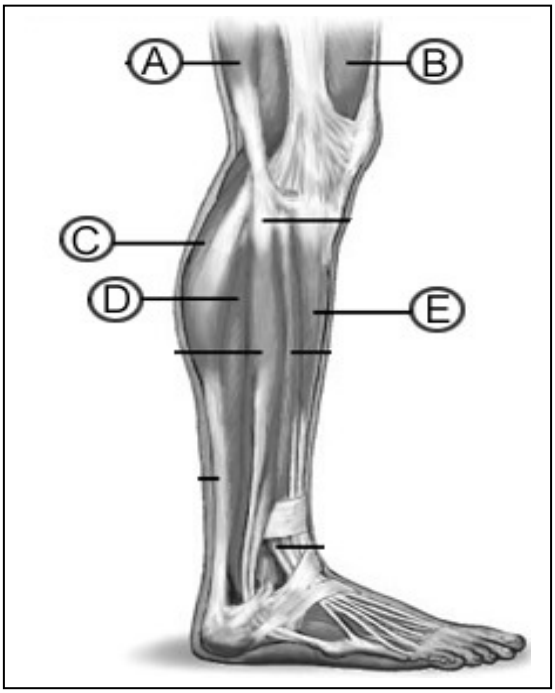

A. _____

B. _____

C. _____

D. _____

E. _____

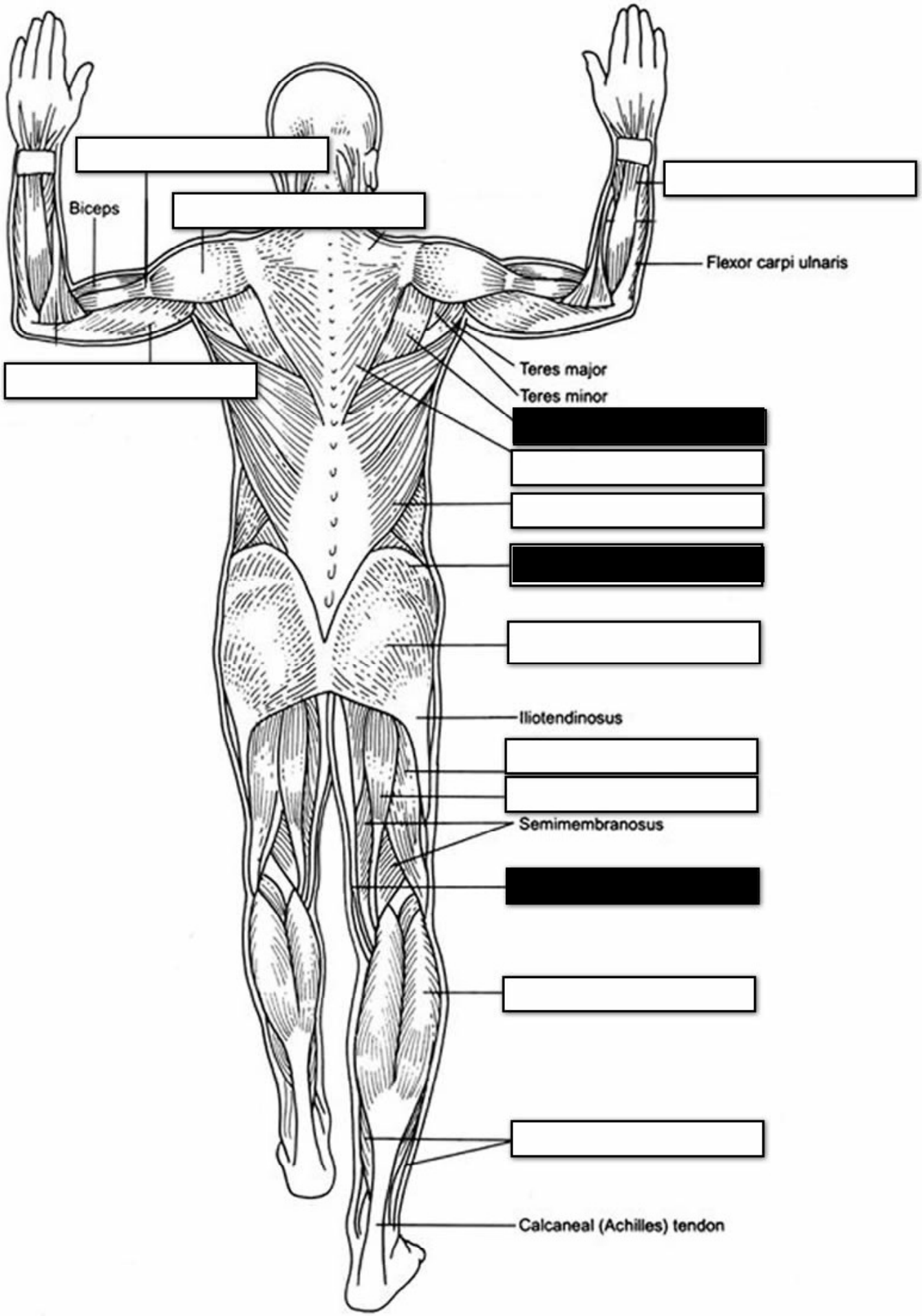
Biceps
Flexor carpi ulnaris
Teres major
Teres minor
Iliotendinosus
Semimembranosus
Calcaneal (Achilles) tendon

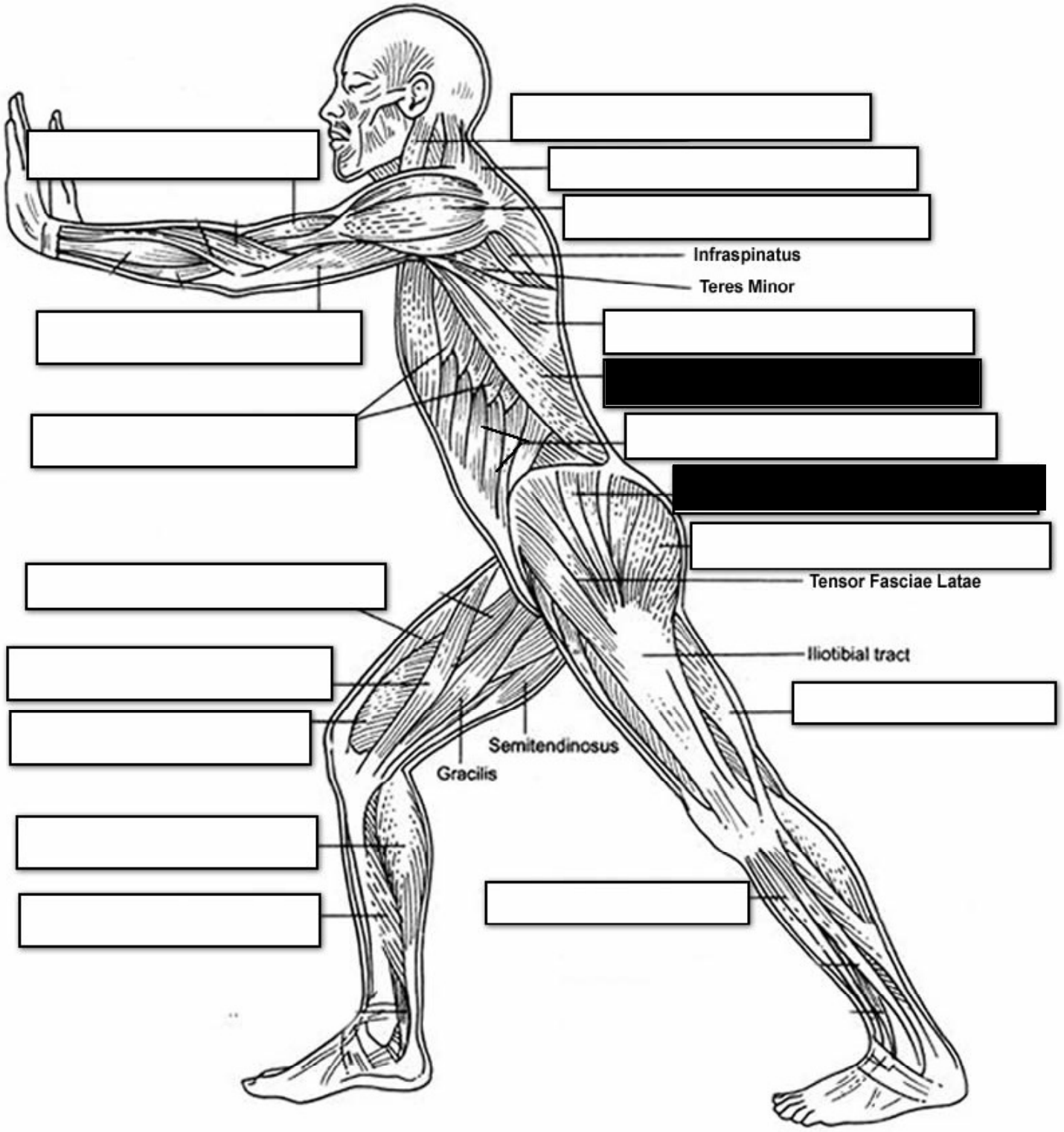
Infraspinatus
Teres Minor
Tensor Fasciae Latae
Iliotibial tract
Semitendinosus
Gracilis

Muscle Identification Activity

Name: _____ Period:_____ Date: _____

Directions: Identify and label the following muscles

A. _____

C. _____

D. _____

G. _____

H. _____

I. _____

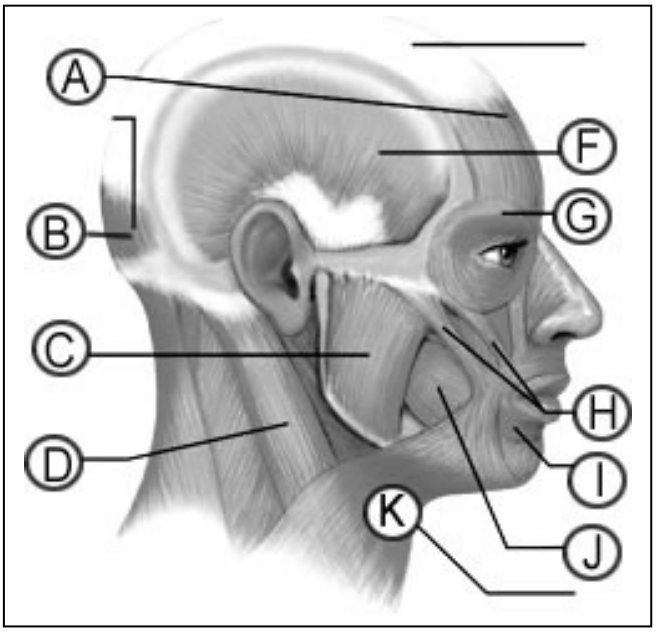

On the picture, circle where the *orbicularis oris* is located.

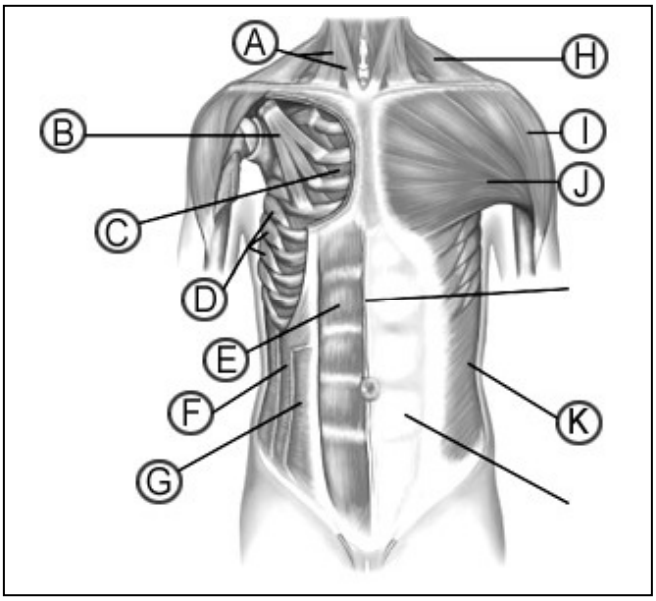

A. _____

C. _____

D. _____

E. _____

F. _____

G. _____

H. _____

I. _____

J. _____

K. _____

A. _____

B. _____

C. _____

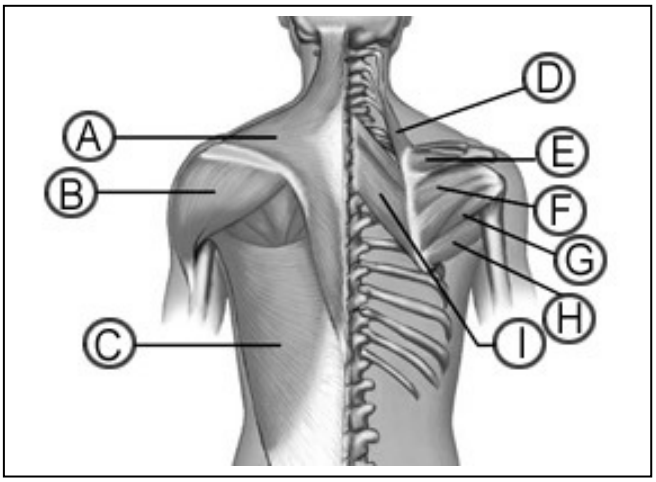

A. _____

C. _____

D. _____

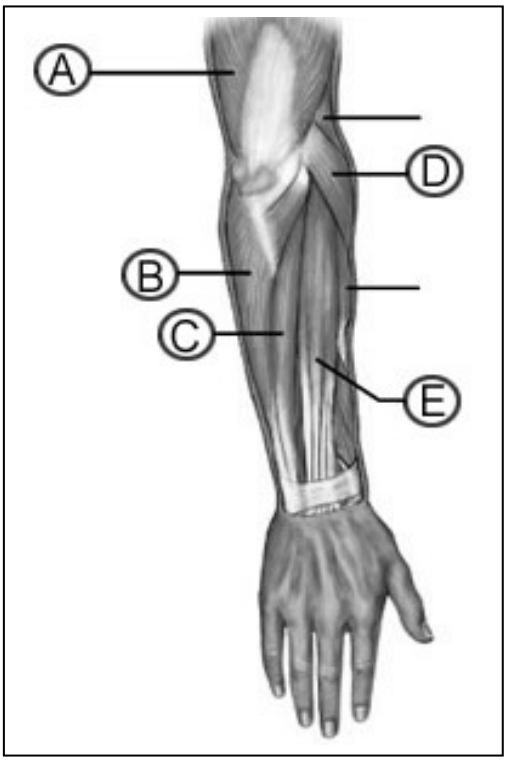

B. _____

C. _____

D. _____

G. _____

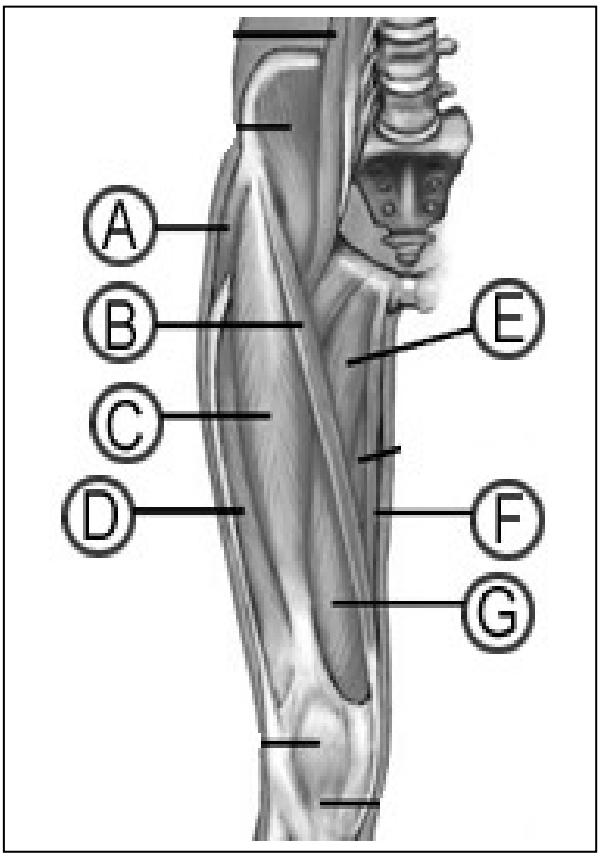

Describe where the vastus intermedius is located.

A. _____

E. _____

F. _____

G. _____

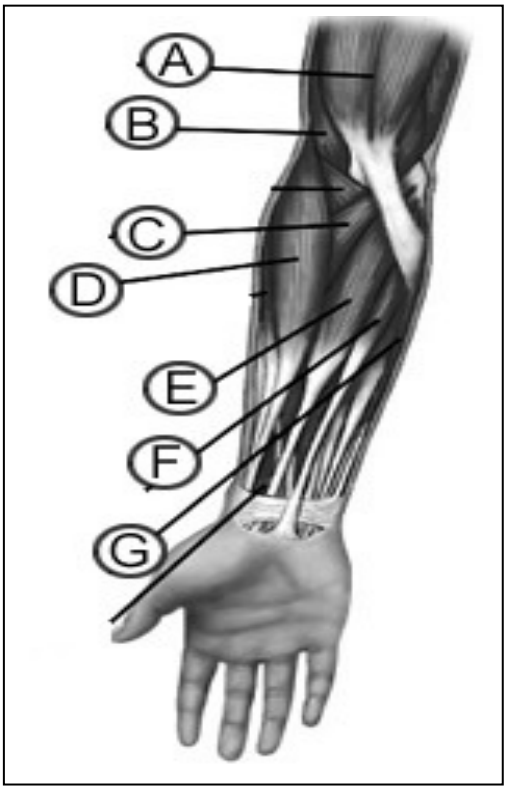

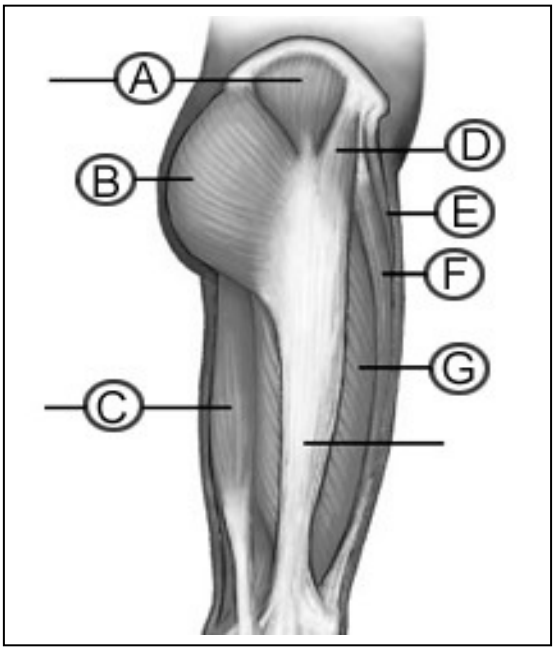

B. _____

C. _____

F. _____

G. _____

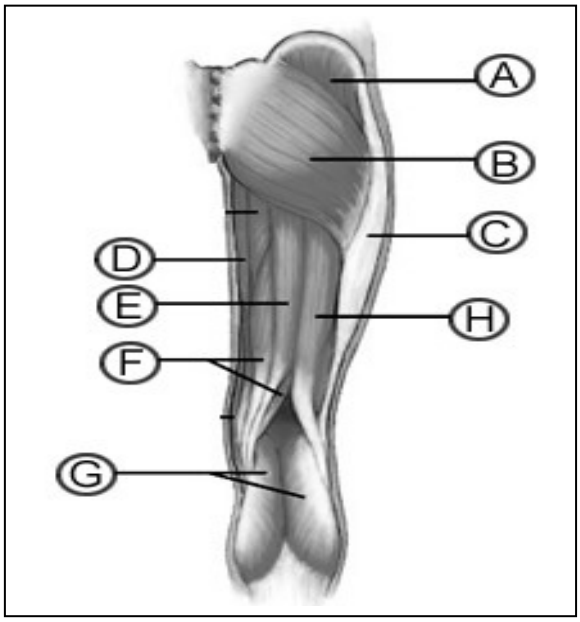

B. _____

E. _____

F. _____

G. _____

H. _____

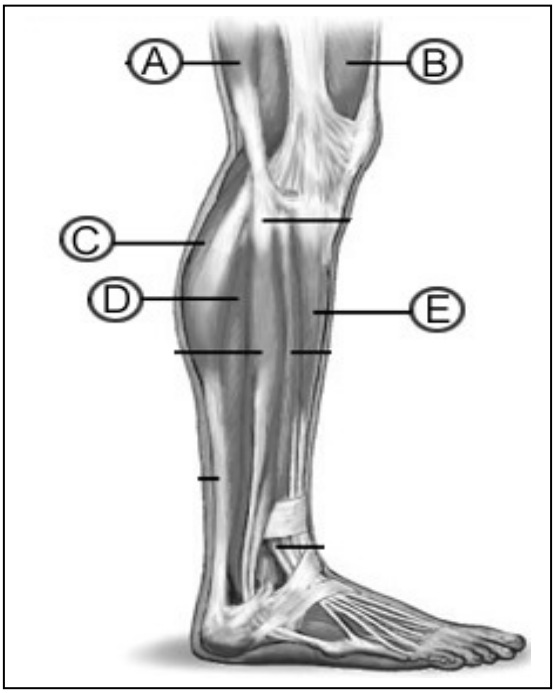

A. _____

B. _____

C. _____

D. _____

E. _____

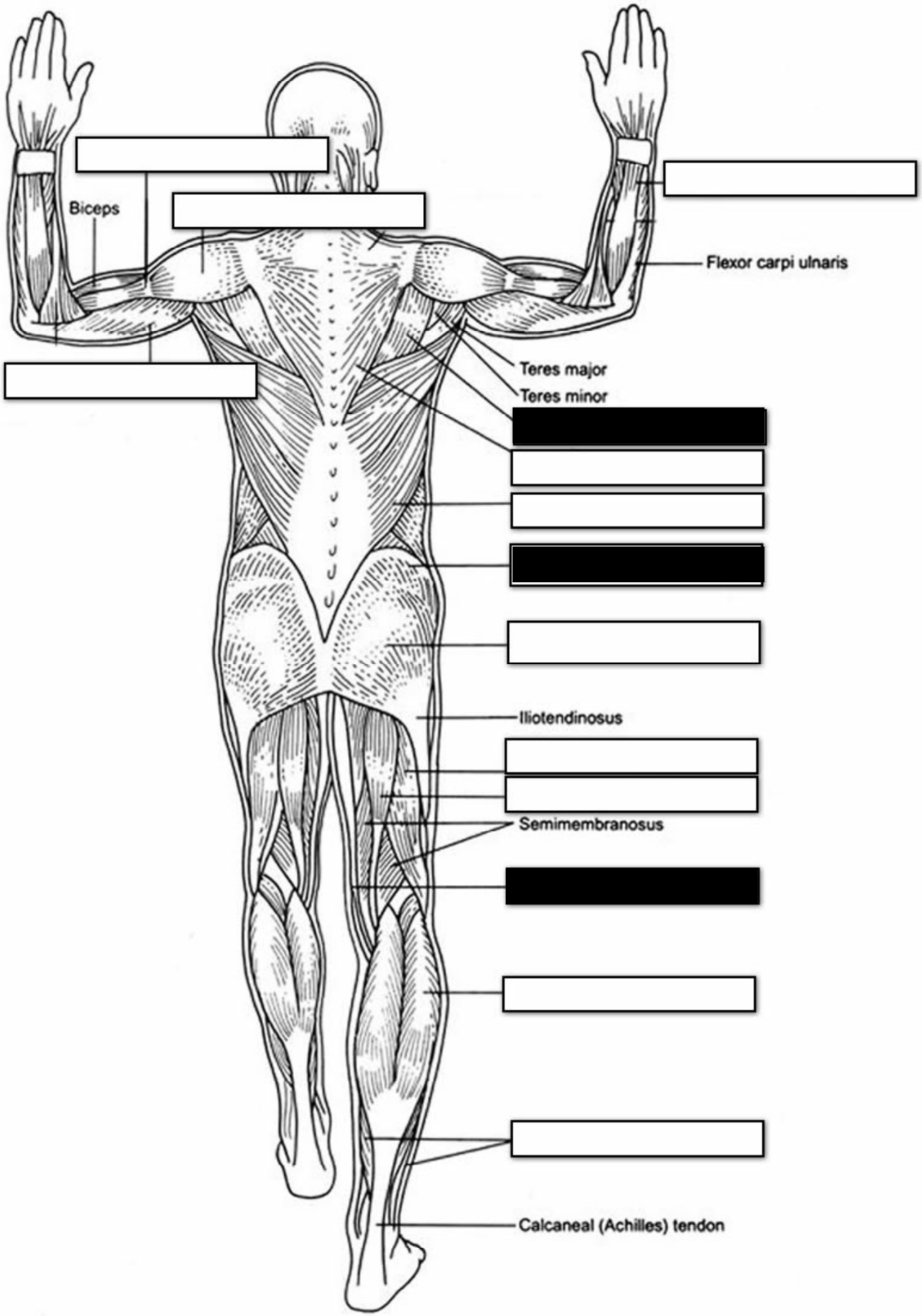
Biceps
Flexor carpi ulnaris
Teres major
Teres minor
Iliotendinosus
Semimembranosus
Calcaneal (Achilles) tendon

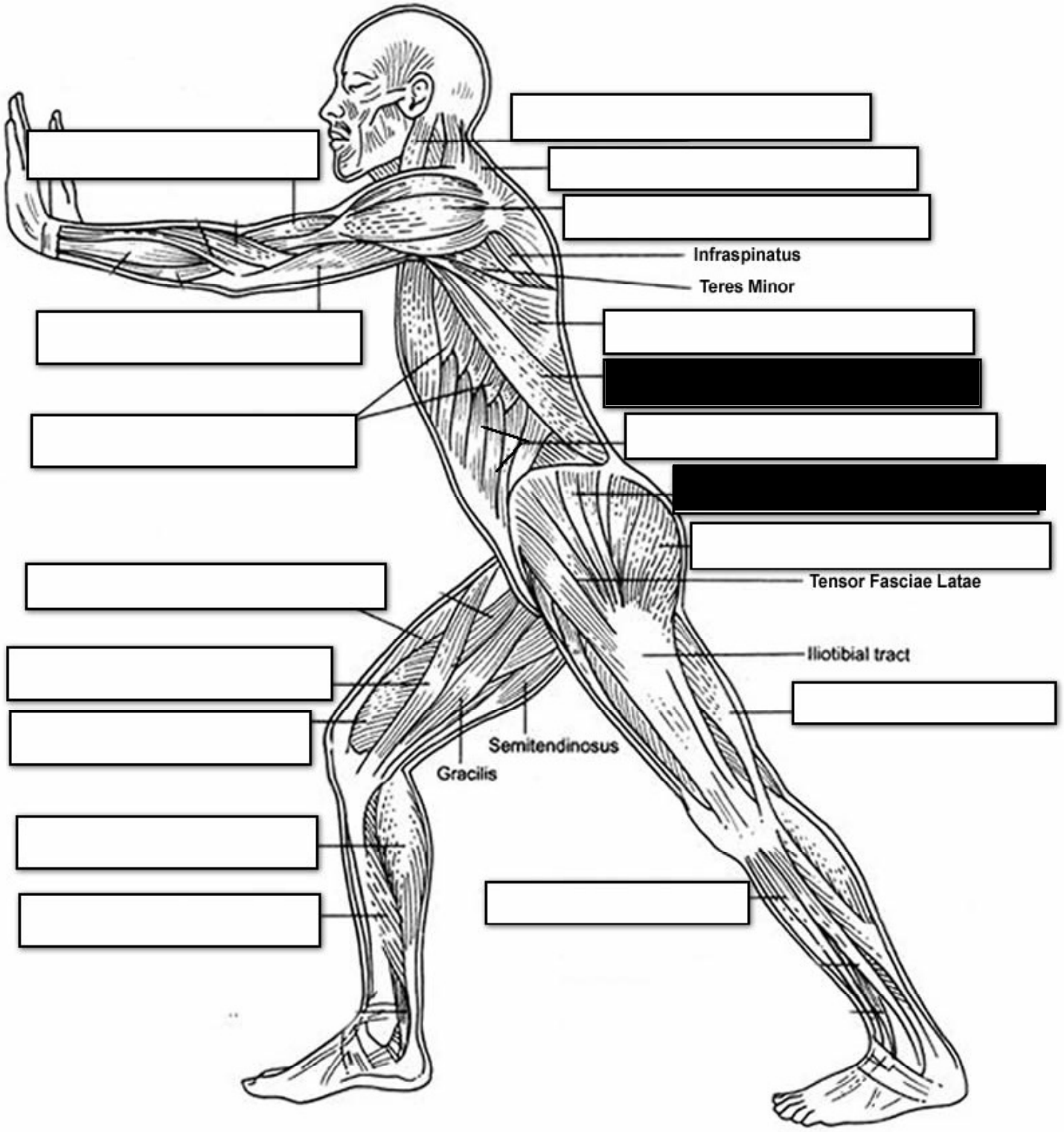
Infraspinatus
Teres Minor
Tensor Fasciae Latae
Iliotibial tract
Semitendinosus
Gracilis

Muscle Identification Activity

Name: _____ Period:_____ Date: _____

Directions: Identify and label the following muscles

A. _____

C. _____

D. _____

G. _____

H. _____

I. _____

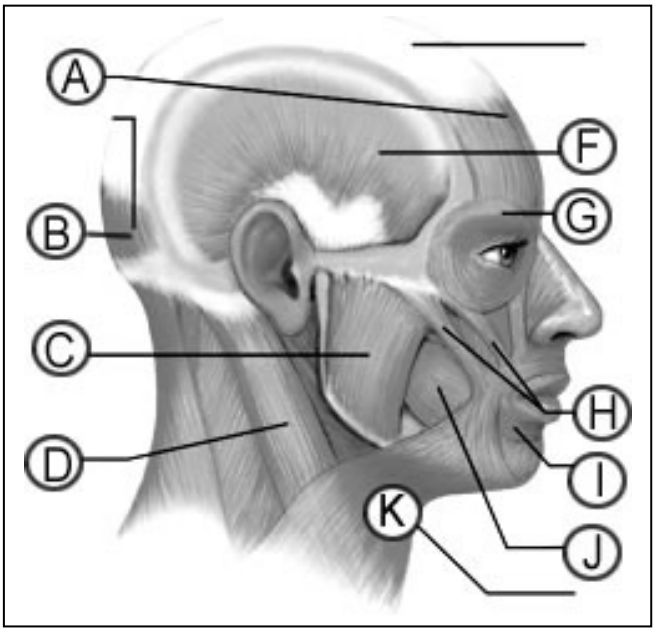

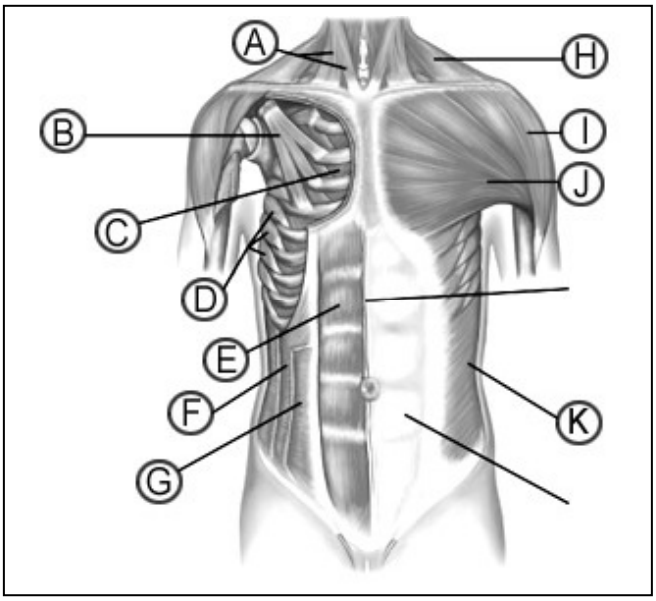

On the picture, circle where the *orbicularis oris* is located.

A. _____

C. _____

D. _____

E. _____

F. _____

G. _____

H. _____

I. _____

J. _____

K. _____

A. _____

B. _____

C. _____

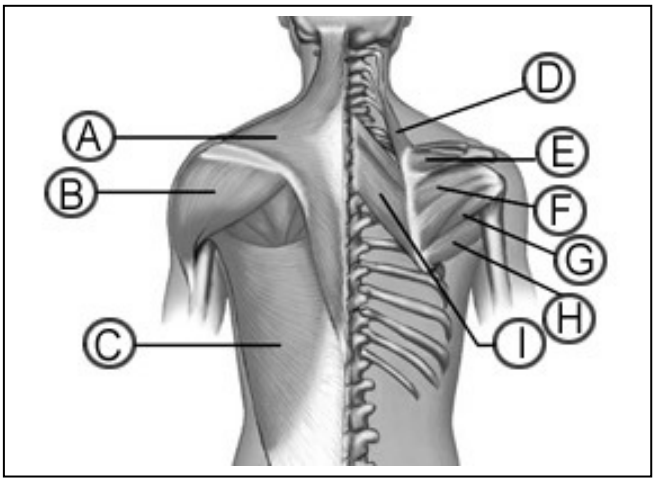

A. _____

C. _____

D. _____

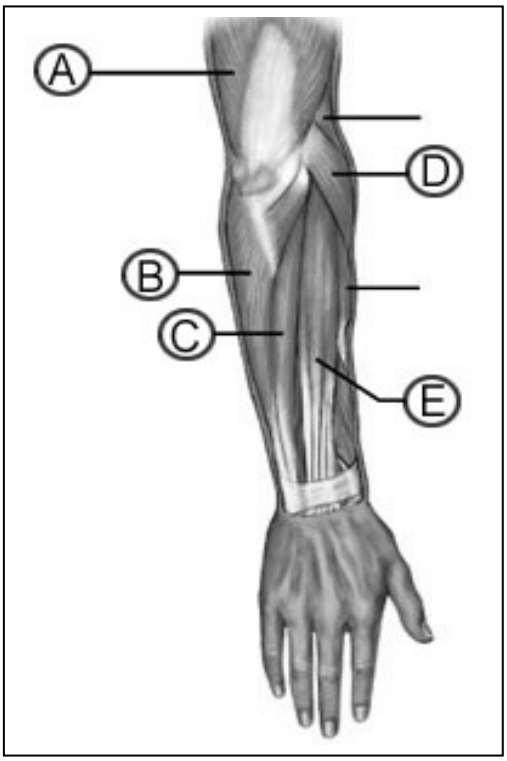

B. _____

C. _____

D. _____

G. _____

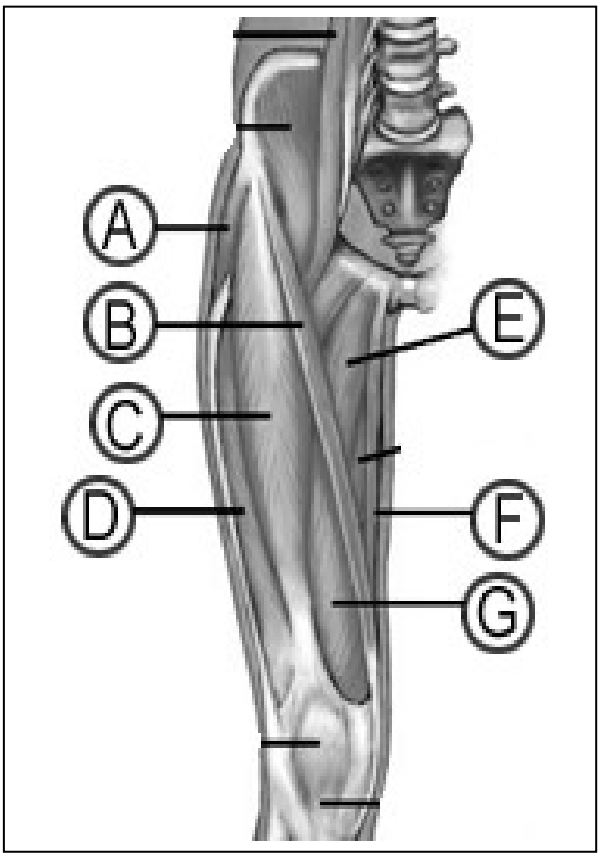

Describe where the vastus intermedius is located.

A. _____

E. _____

F. _____

G. _____

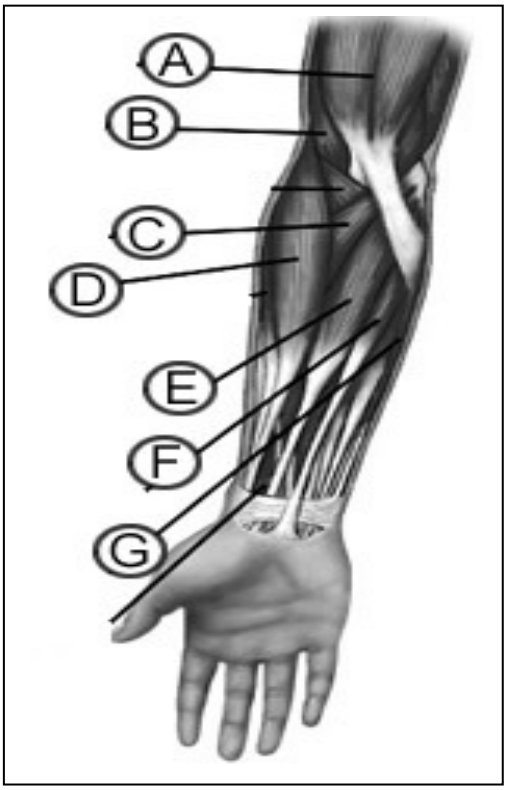

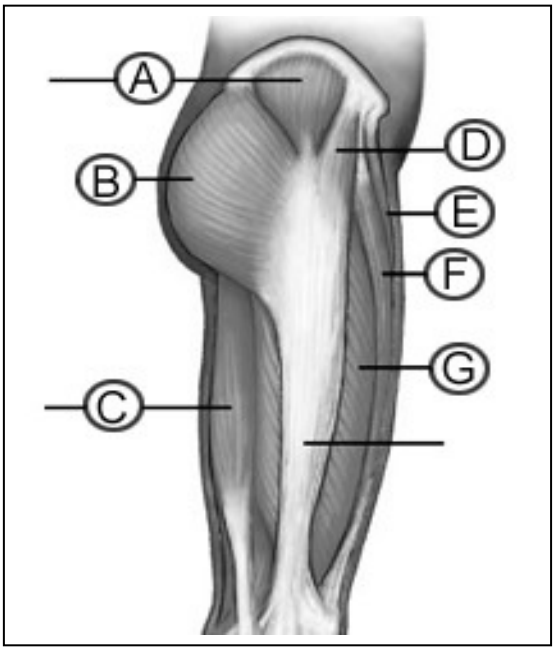

B. _____

C. _____

F. _____

G. _____

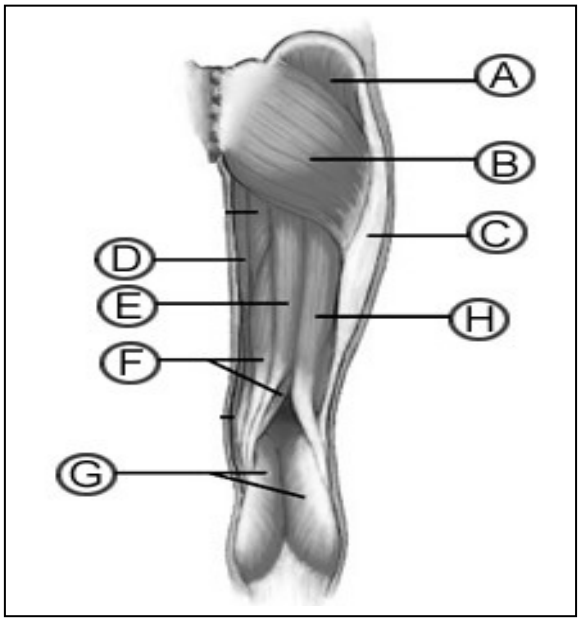

B. _____

E. _____

F. _____

G. _____

H. _____

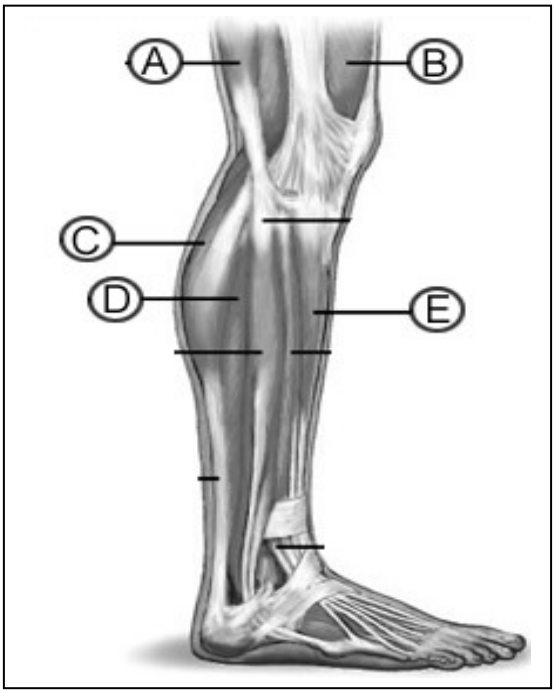

A. _____

B. _____

C. _____

D. _____

E. _____

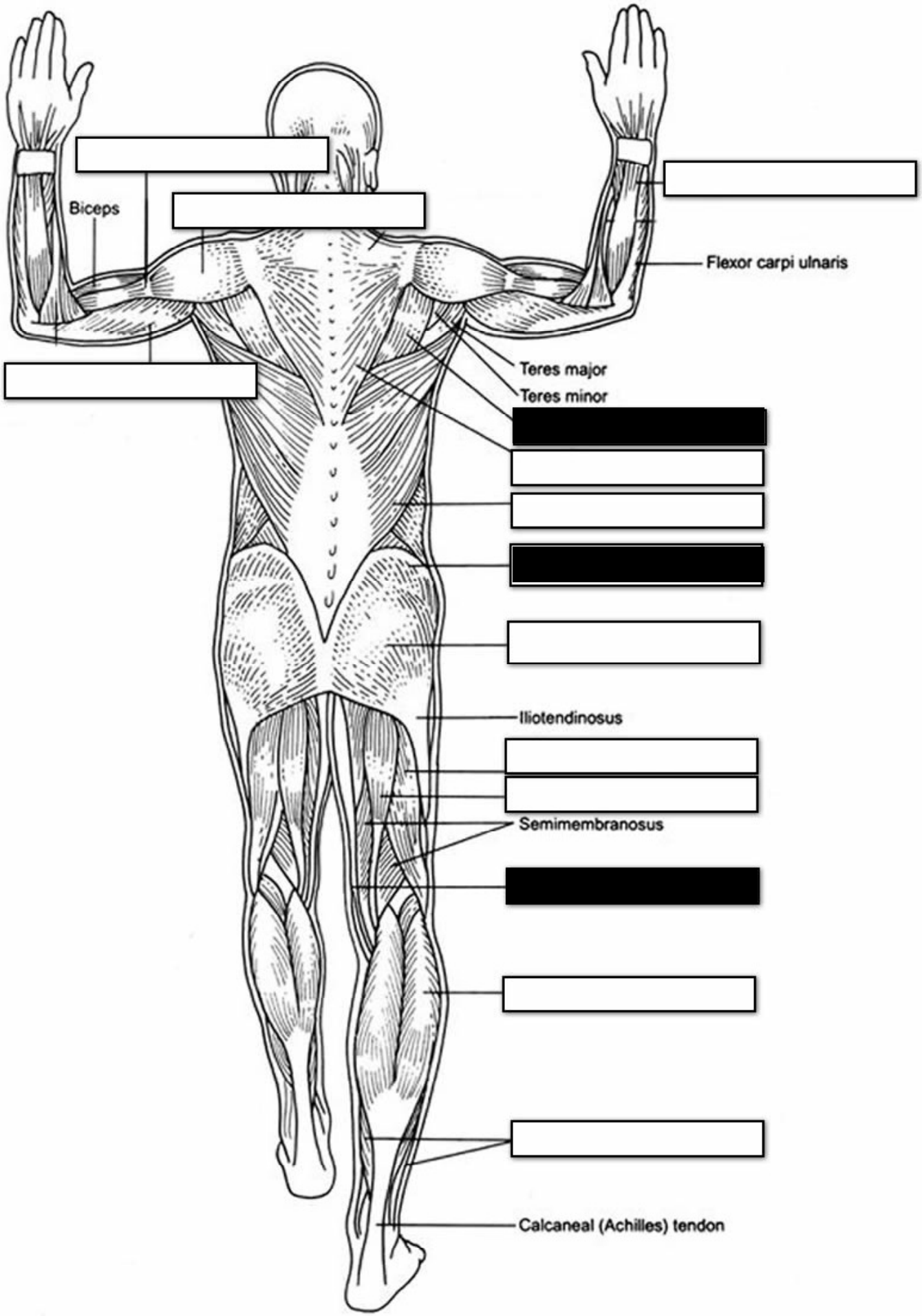
Biceps
Flexor carpi ulnaris
Teres major
Teres minor
Iliotendinosus
Semimembranosus
Calcaneal (Achilles) tendon

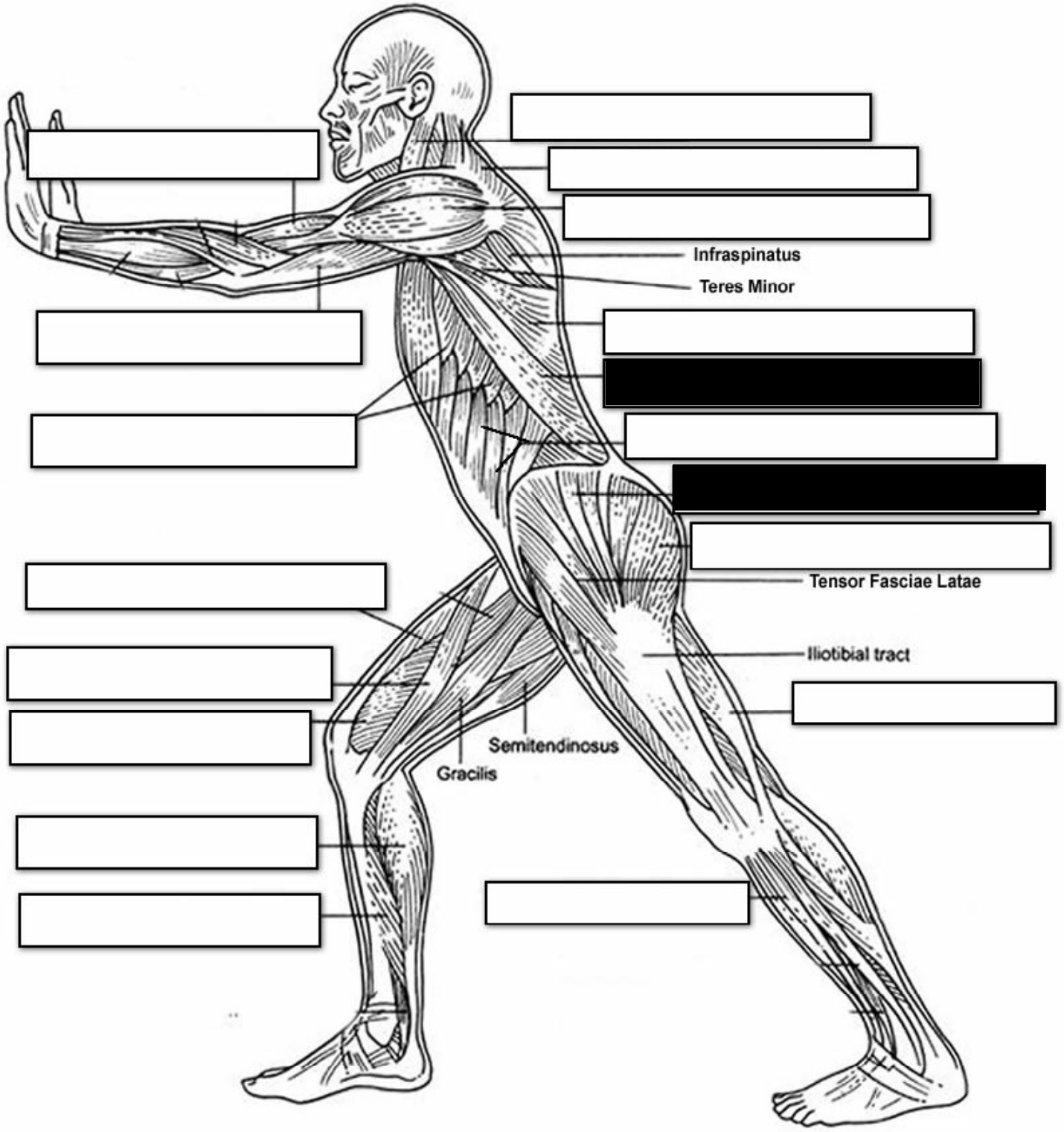
Infraspinatus
Teres Minor
Tensor Fasciae Latae
Iliotibial tract
Semitendinosus
Gracilis

Muscle Identification Activity

Name: _____ Period:_____ Date: _____

Directions: Identify and label the following muscles

A. _____

C. _____

D. _____

G. _____

H. _____

I. _____

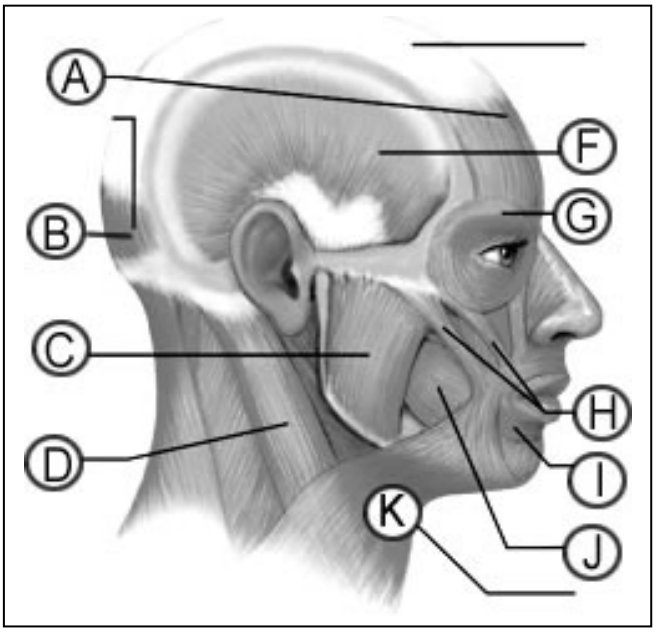

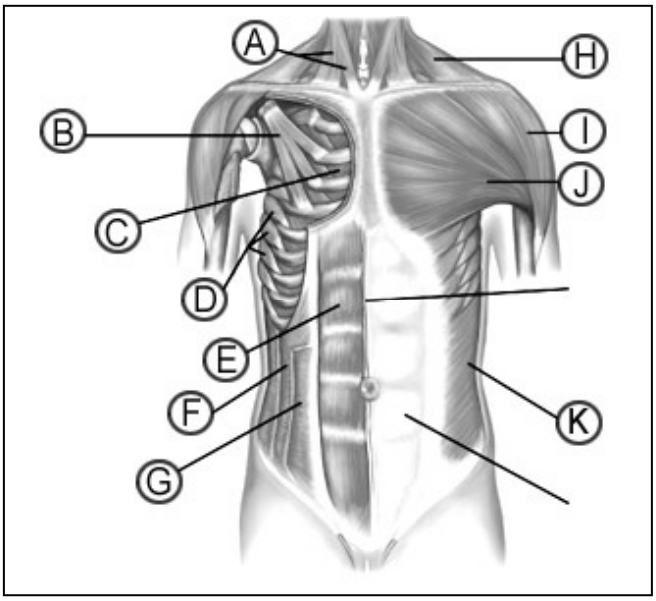

On the picture, circle where the *orbicularis oris* is located.

A. _____

C. _____

D. _____

E. _____

F. _____

G. _____

H. _____

I. _____

J. _____

K. _____

A. _____

B. _____

C. _____

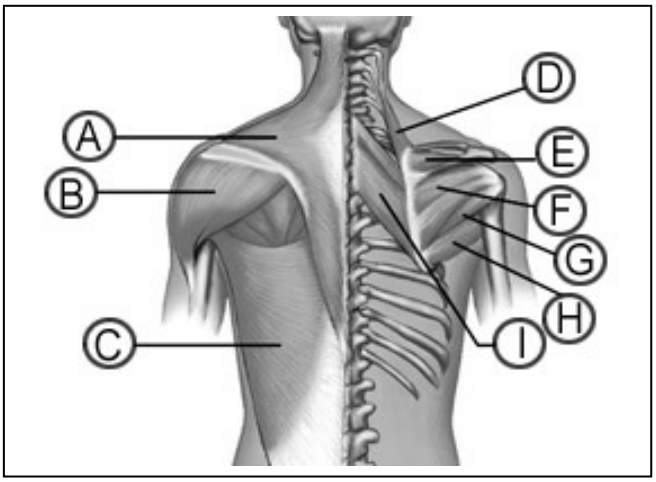

A. _____

C. _____

D. _____

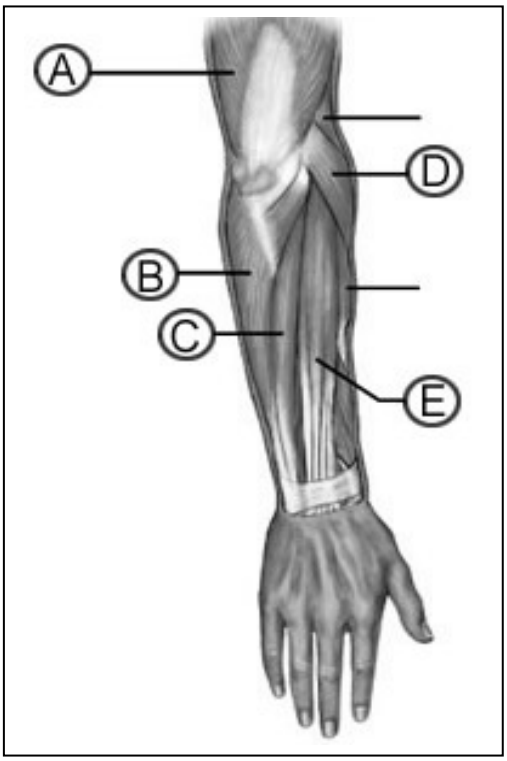

B. _____

C. _____

D. _____

G. _____

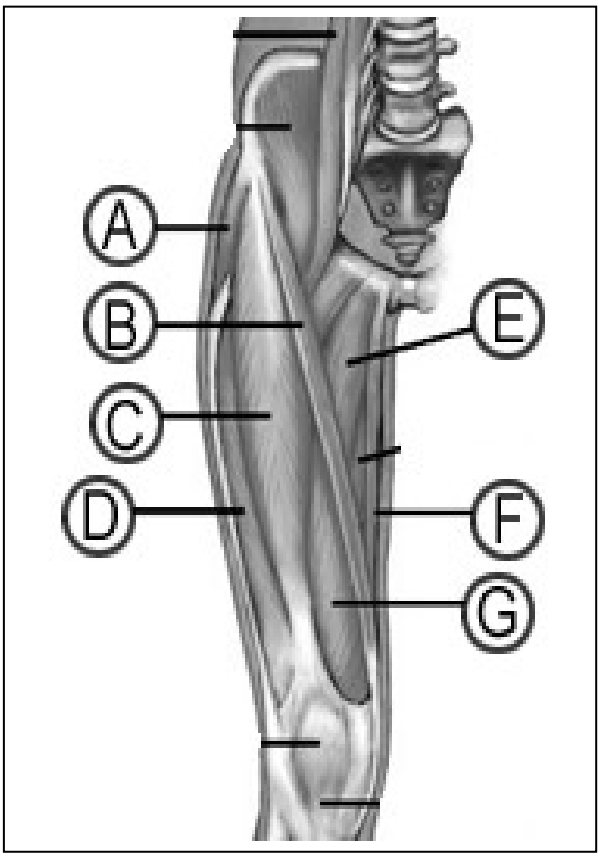

Describe where the vastus intermedius is located.

A. _____

E. _____

F. _____

G. _____

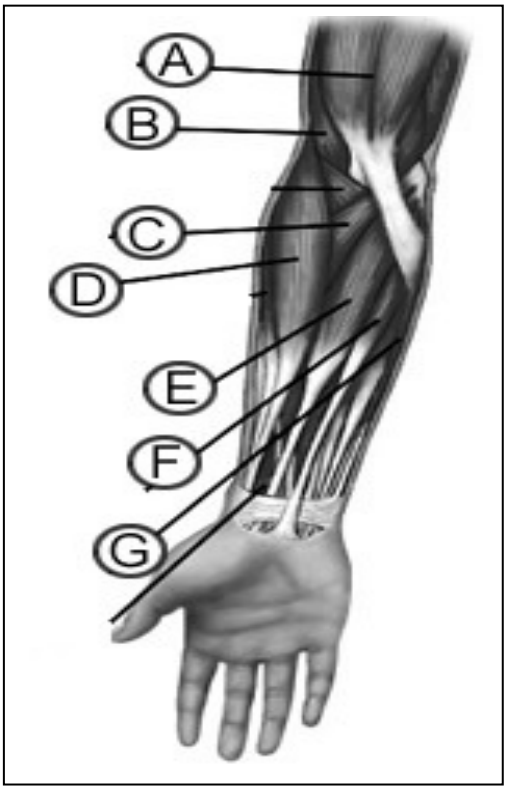

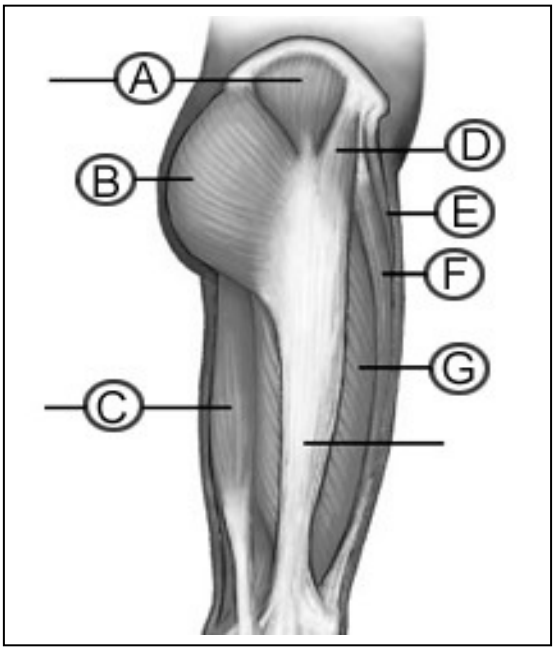

B. _____

C. _____

F. _____

G. _____

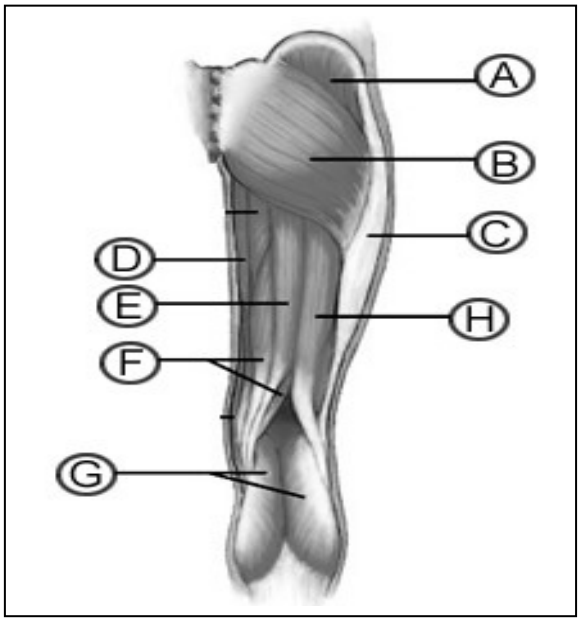

B. _____

E. _____

F. _____

G. _____

H. _____

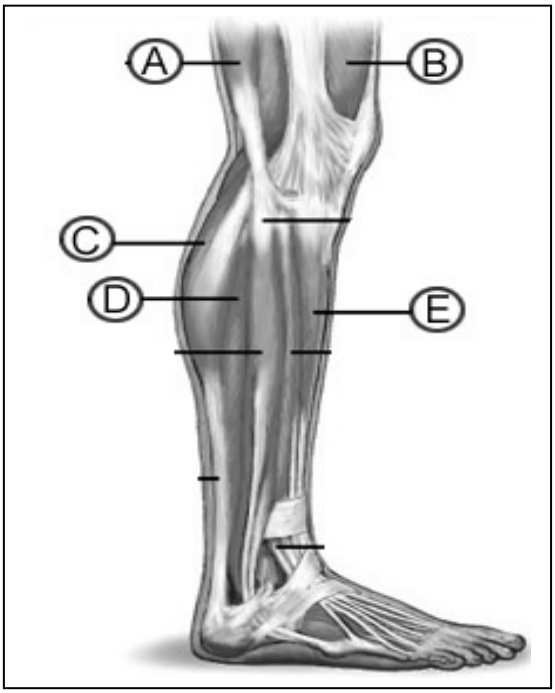

A. _____

B. _____

C. _____

D. _____

E. _____

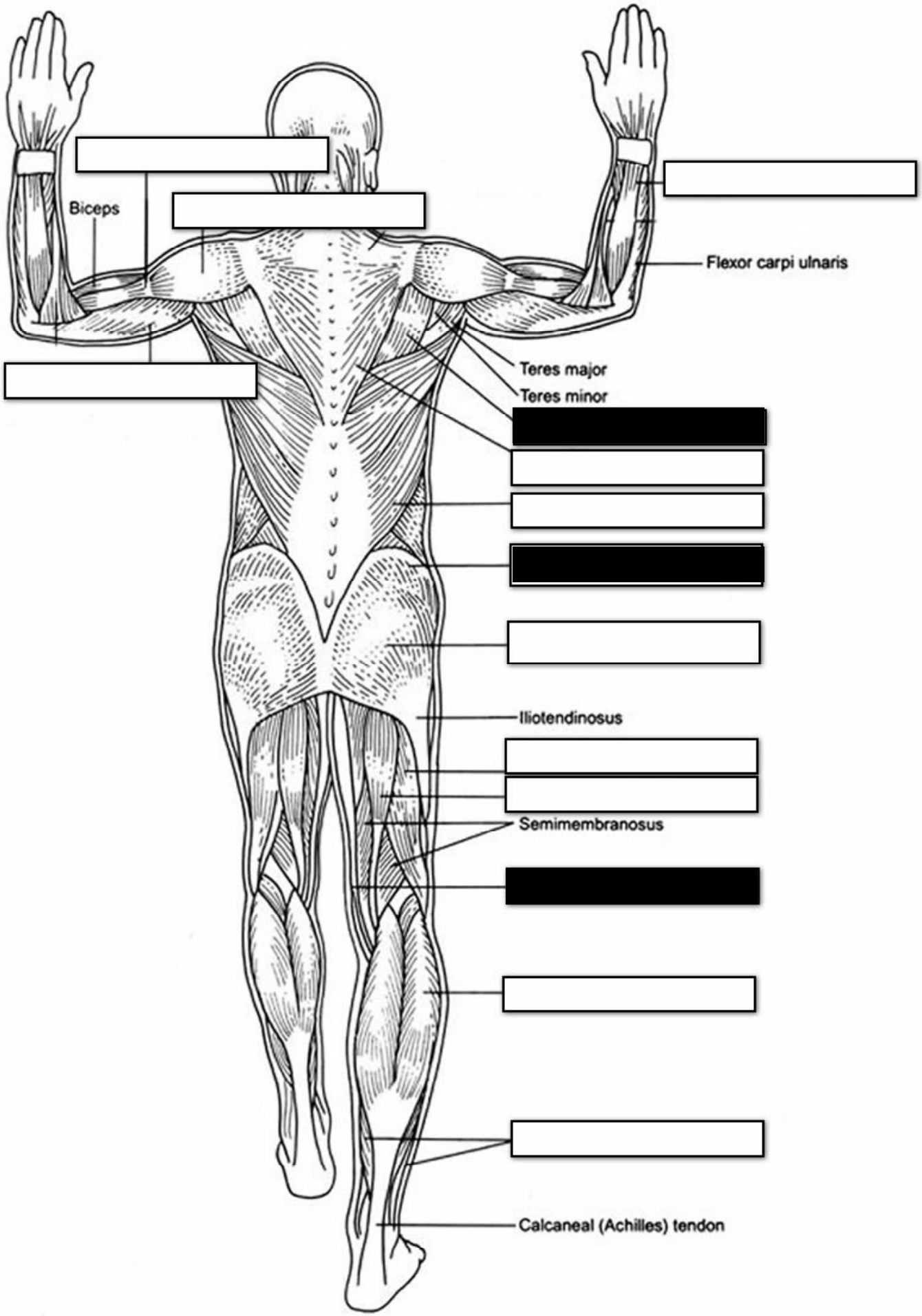
Biceps
Flexor carpi ulnaris
Teres major
Teres minor
Iliotendinosus
Semimembranosus
Calcaneal (Achilles) tendon

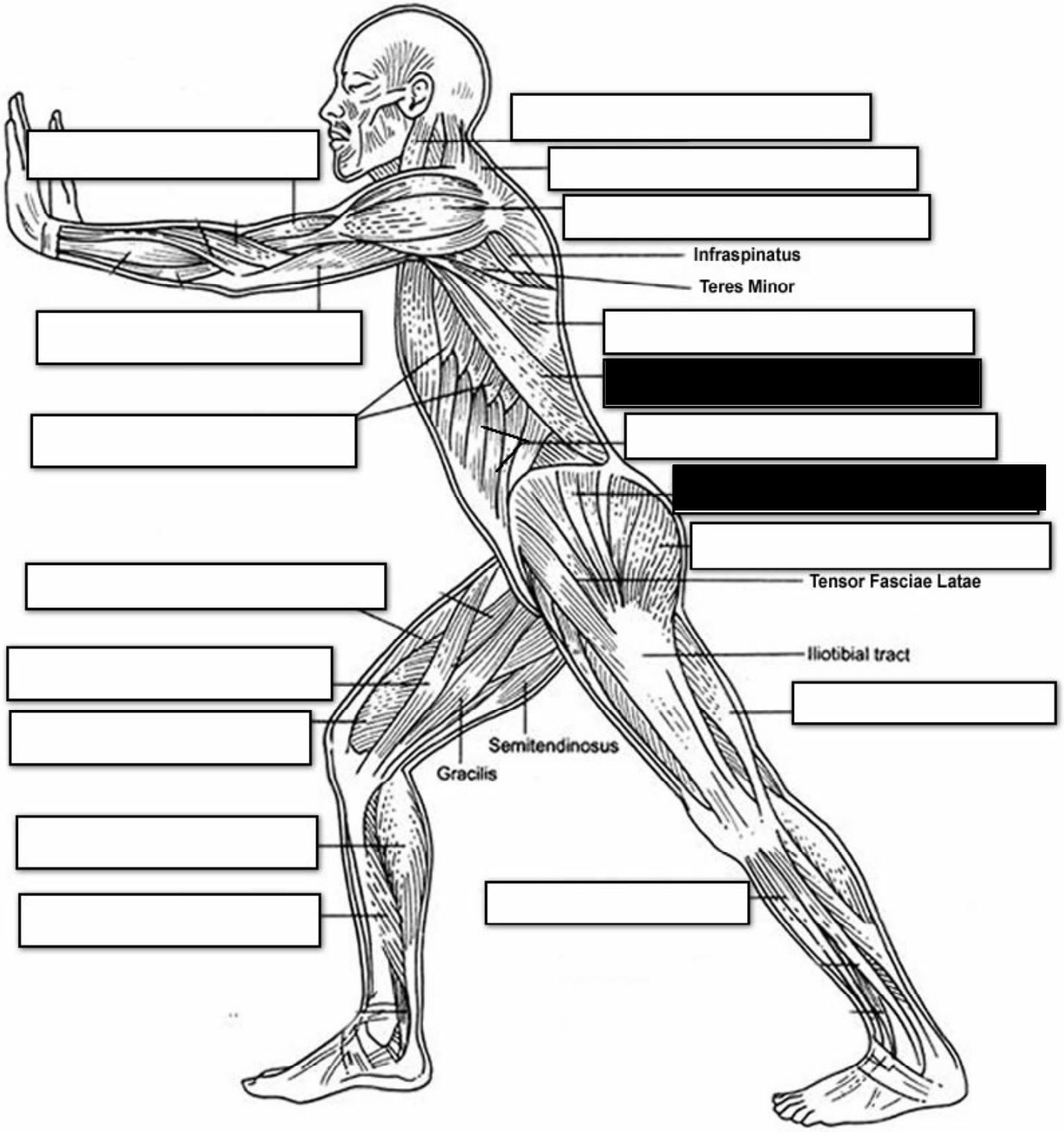
Infraspinatus
Teres Minor
Tensor Fasciae Latae
Iliotibial tract
Semitendinosus
Gracilis

Muscle Identification Activity

Name: _____ Period:_____ Date: _____

Directions: Identify and label the following muscles

A. _____

C. _____

D. _____

G. _____

H. _____

I. _____

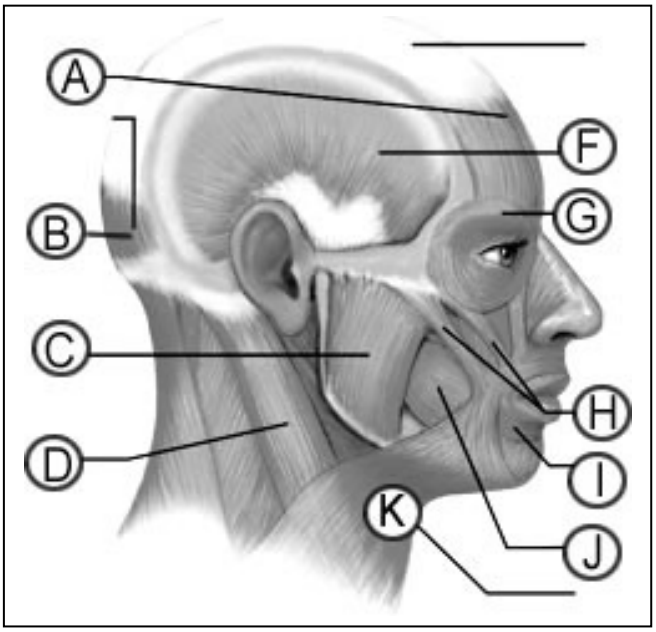

On the picture, circle where the *orbicularis oris* is located.

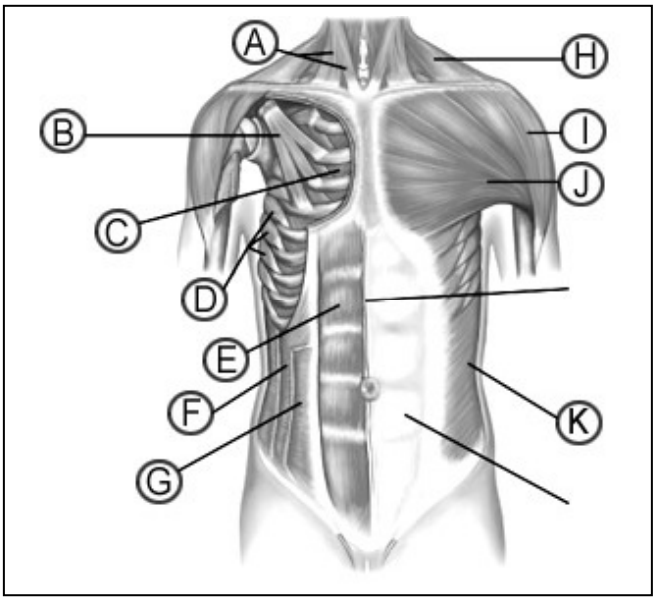

A. _____

C. _____

D. _____

E. _____

F. _____

G. _____

H. _____

I. _____

J. _____

K. _____

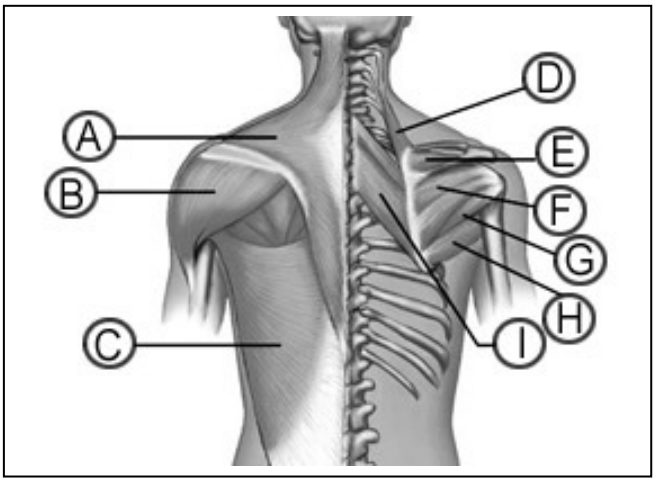

A. _____

B. _____

C. _____

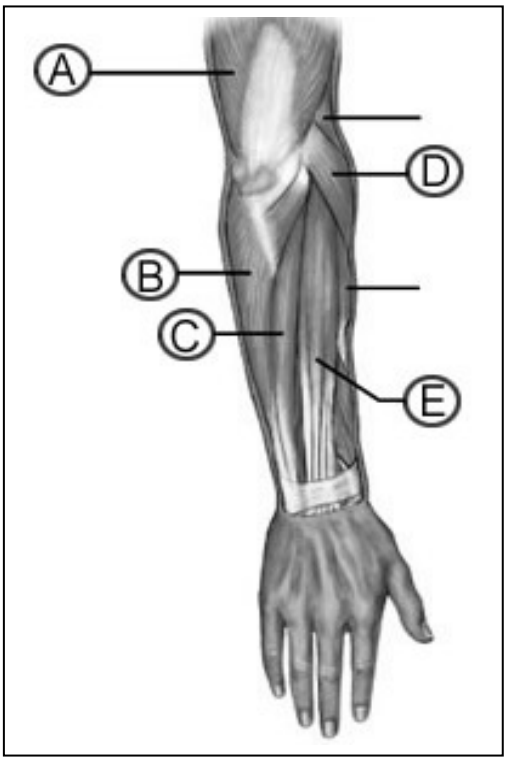

A. _____

C. _____

D. _____

B. _____

C. _____

D. _____

G. _____

Describe where the vastus intermedius is located.

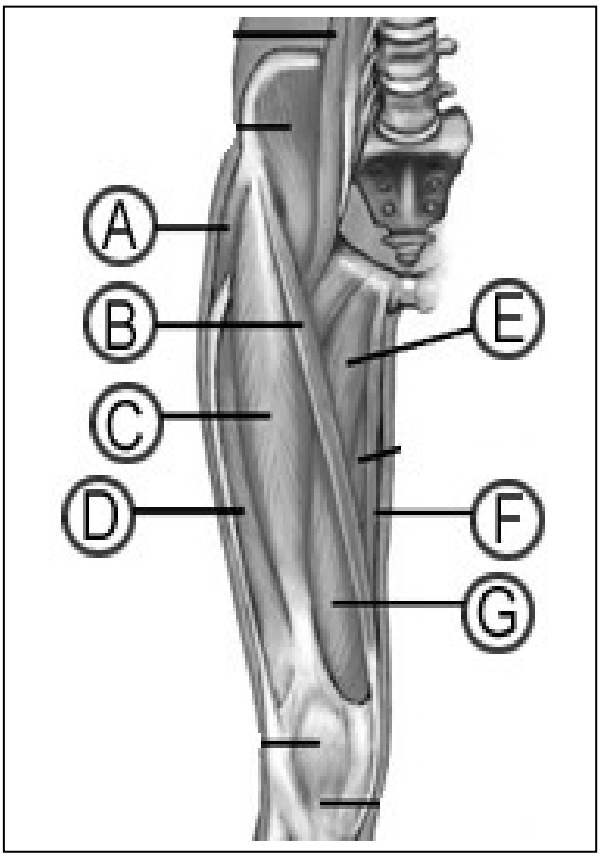

A. _____

E. _____

F. _____

G. _____

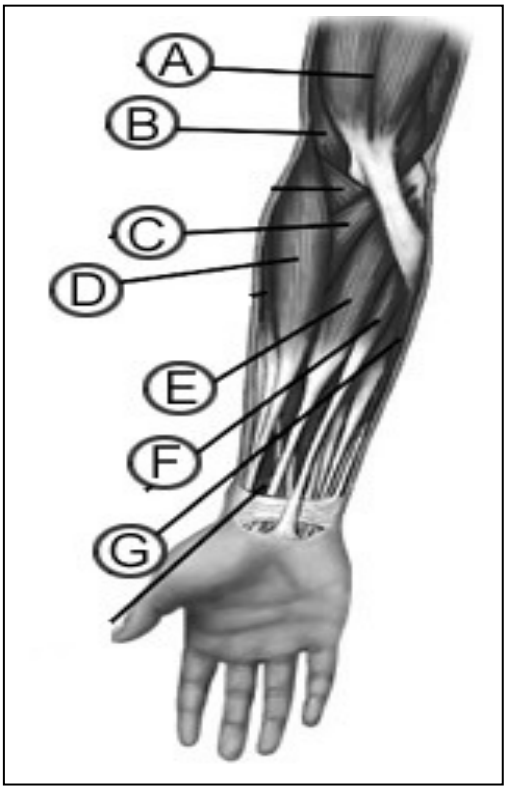

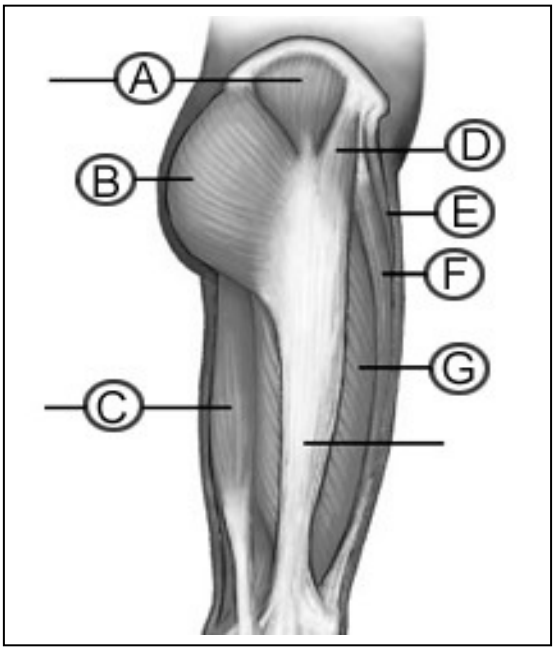

B. _____

C. _____

F. _____

G. _____

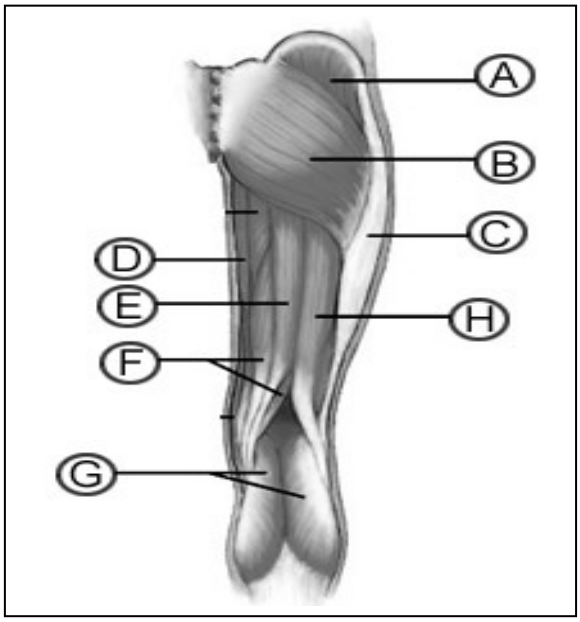

B. _____

E. _____

F. _____

G. _____

H. _____

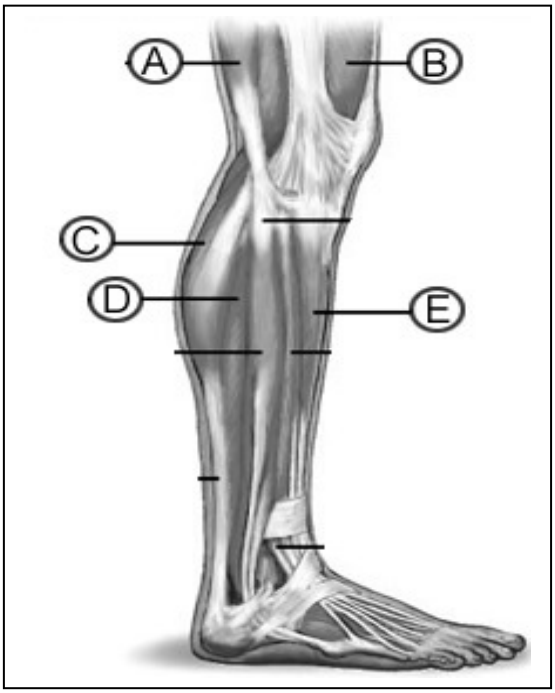

A. _____

B. _____

C. _____

D. _____

E. _____

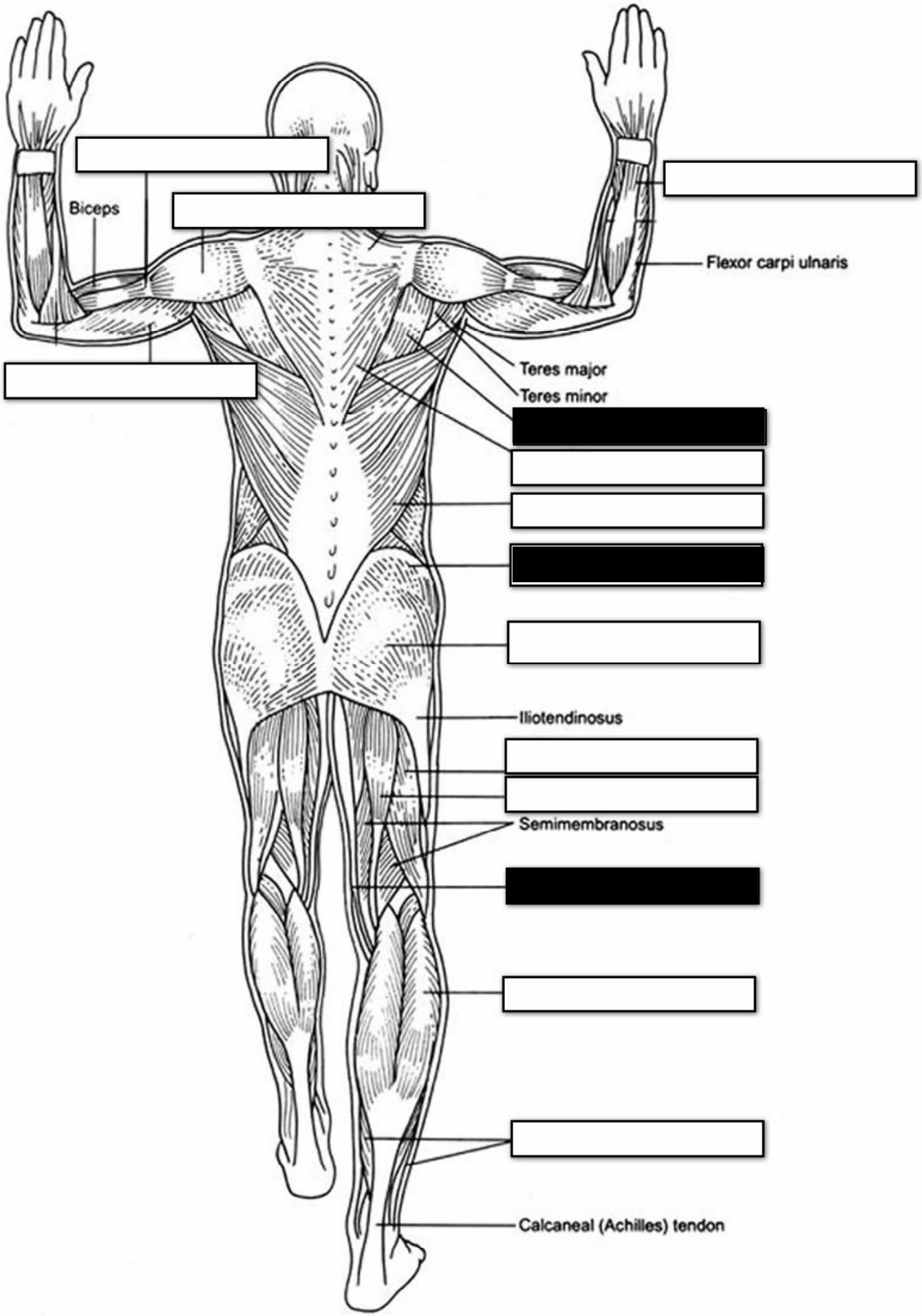
Biceps
Flexor carpi ulnaris
Teres major
Teres minor
Iliotendinosus
Semimembranosus
Calcaneal (Achilles) tendon

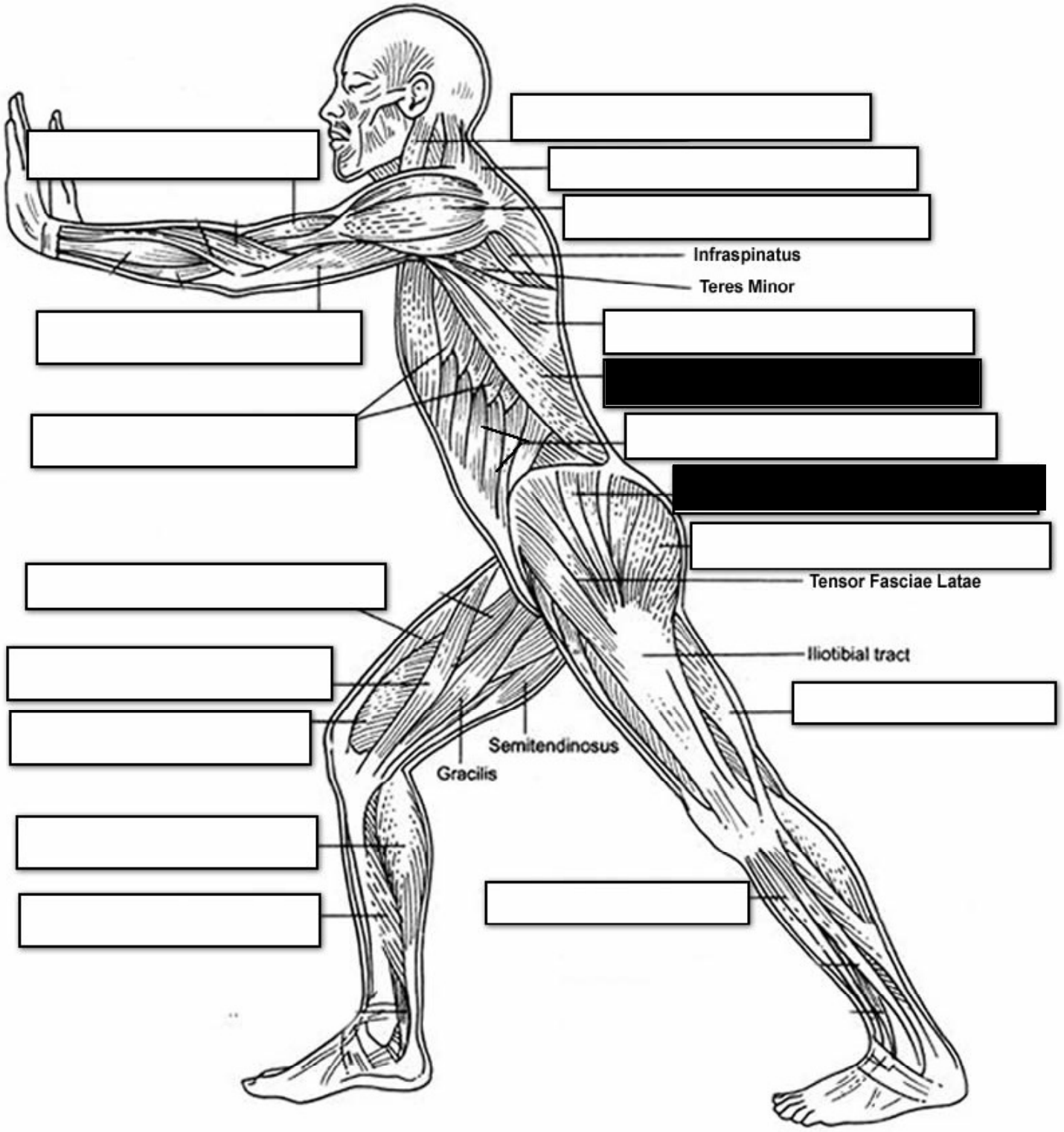
Infraspinatus
Teres Minor
Tensor Fasciae Latae
Iliotibial tract
Semitendinosus
Gracilis

Muscle Identification Activity

Name: _____ Period:_____ Date: _____

Directions: Identify and label the following muscles

A. _____

C. _____

D. _____

G. _____

H. _____

I. _____

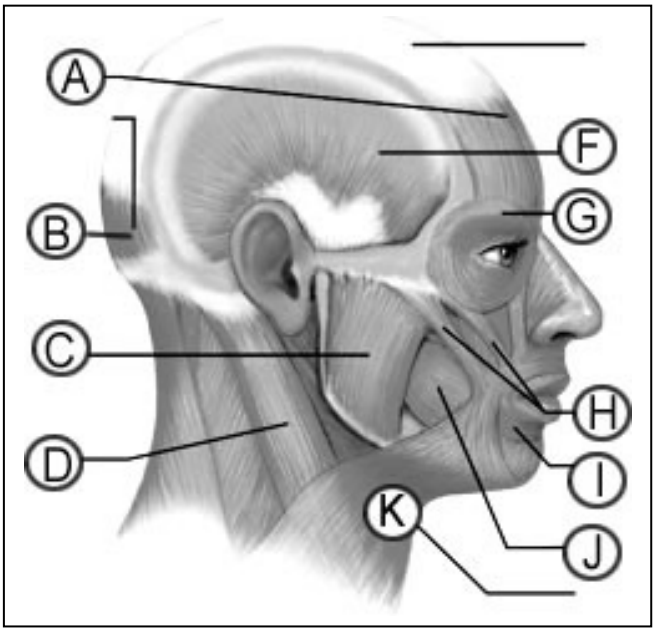

On the picture, circle where the *orbicularis oris* is located.

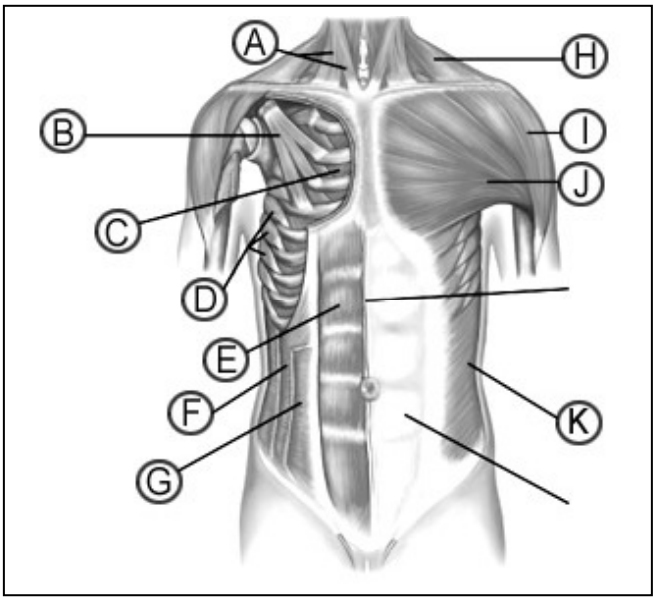

A. _____

C. _____

D. _____

E. _____

F. _____

G. _____

H. _____

I. _____

J. _____

K. _____

A. _____

B. _____

C. _____

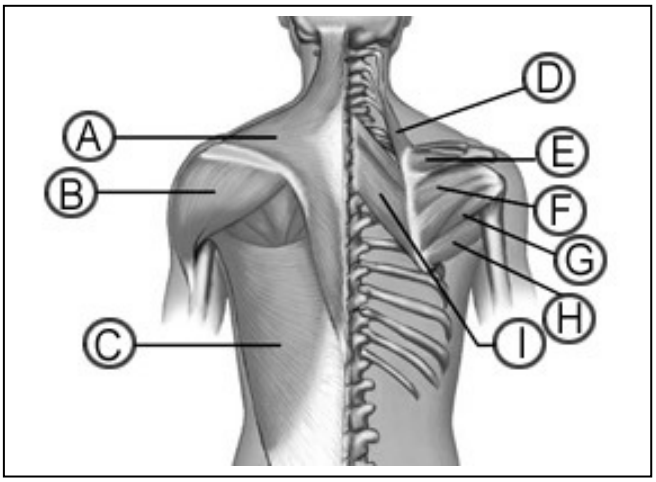

A. _____

C. _____

D. _____

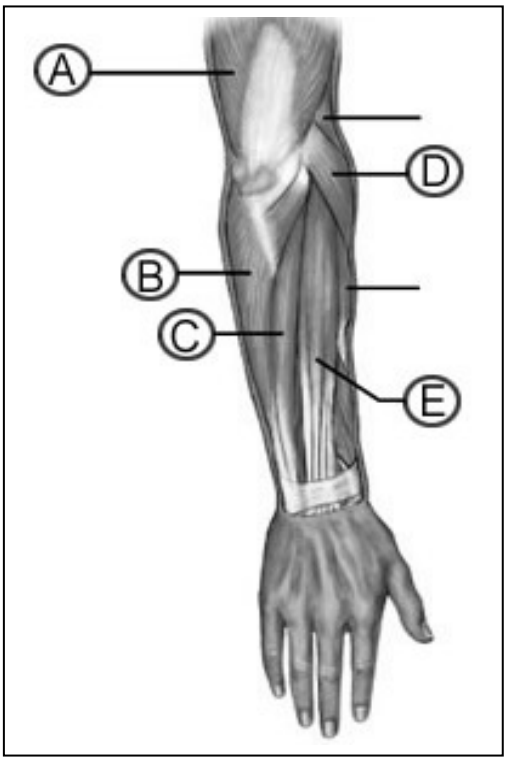

B. _____

C. _____

D. _____

G. _____

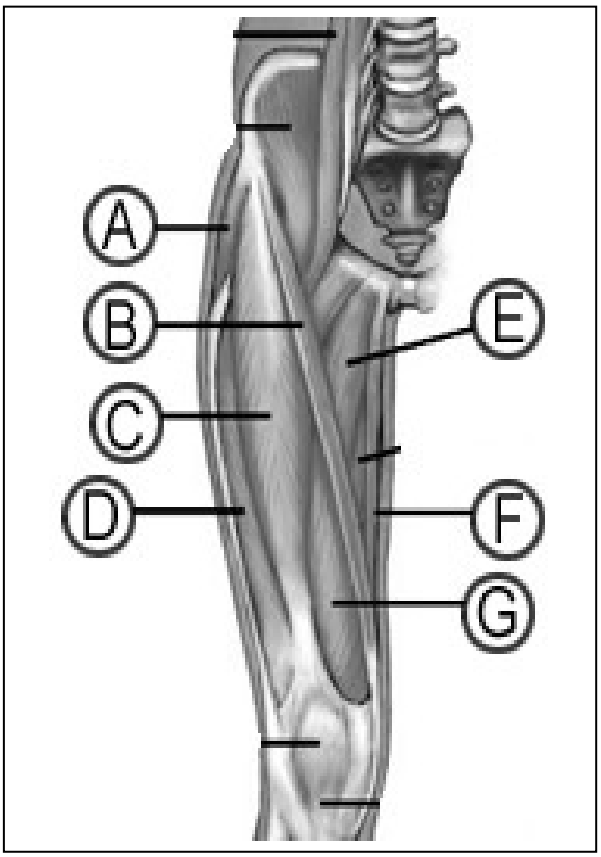

Describe where the vastus intermedius is located.

A. _____

E. _____

F. _____

G. _____

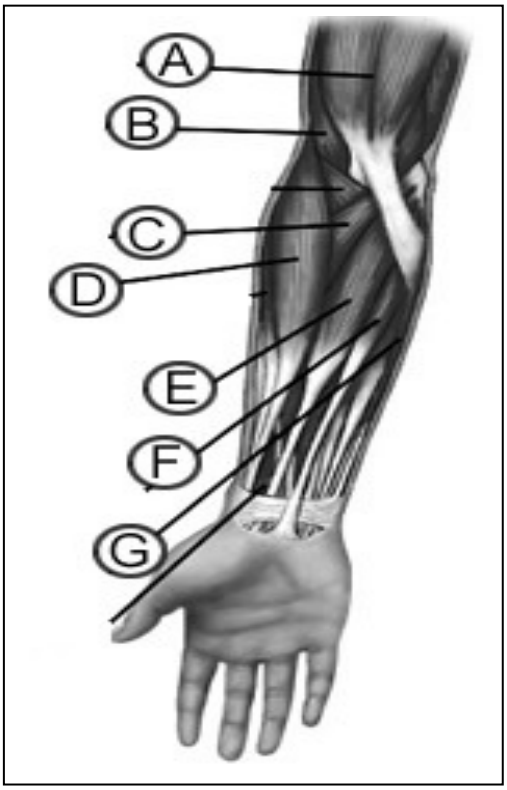

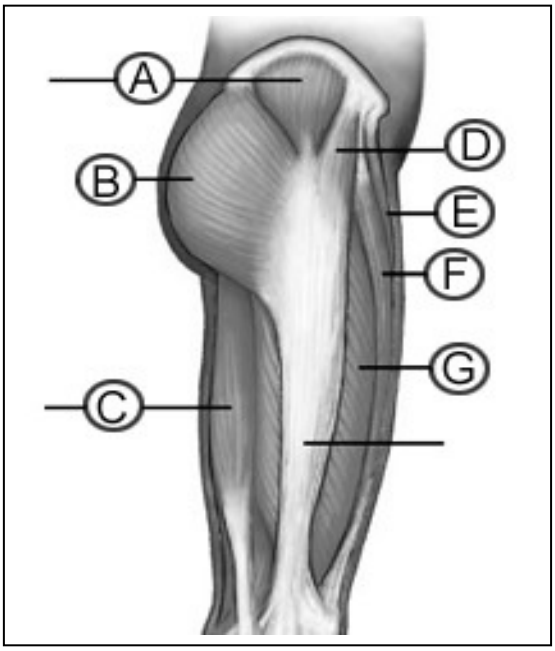

B. _____

C. _____

F. _____

G. _____

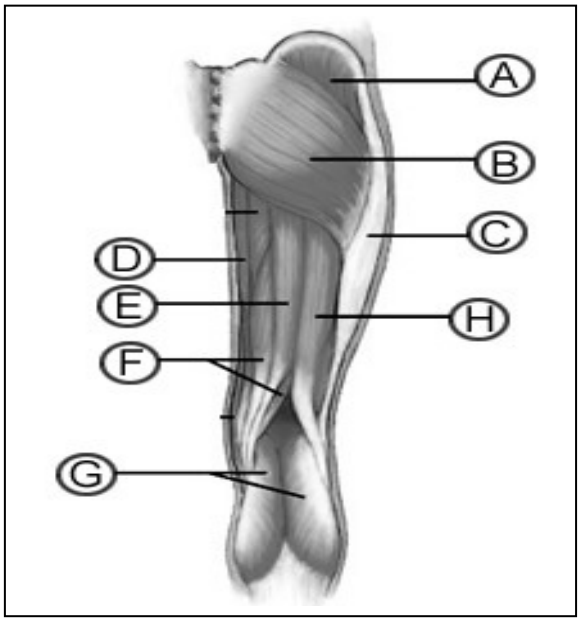

B. _____

E. _____

F. _____

G. _____

H. _____

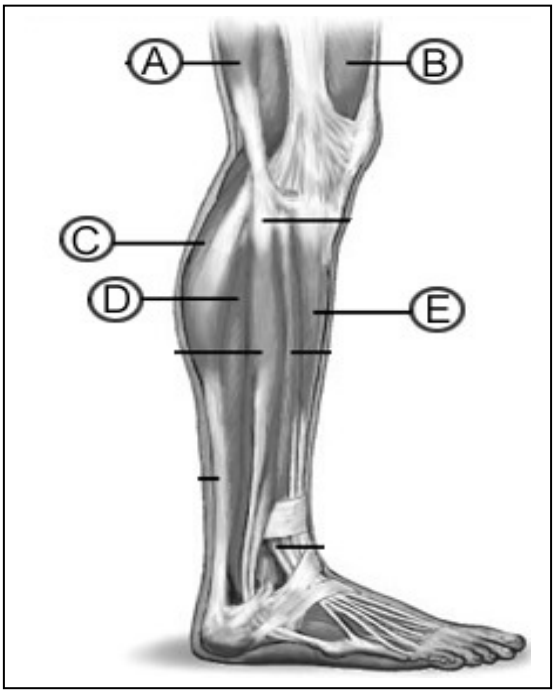

A. _____

B. _____

C. _____

D. _____

E. _____

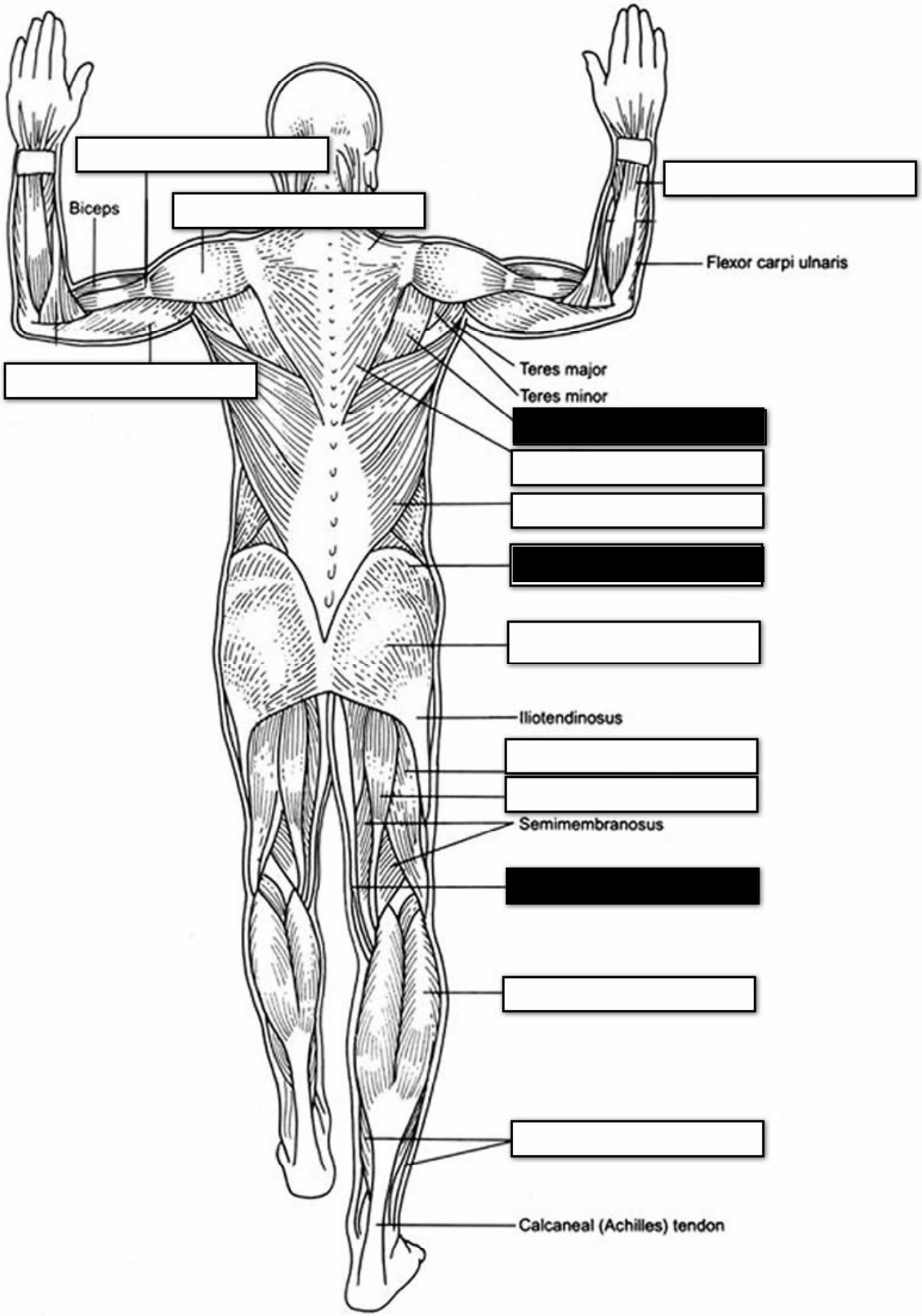
Biceps
Flexor carpi ulnaris
Teres major
Teres minor
Iliotendinosus
Semimembranosus
Calcaneal (Achilles) tendon

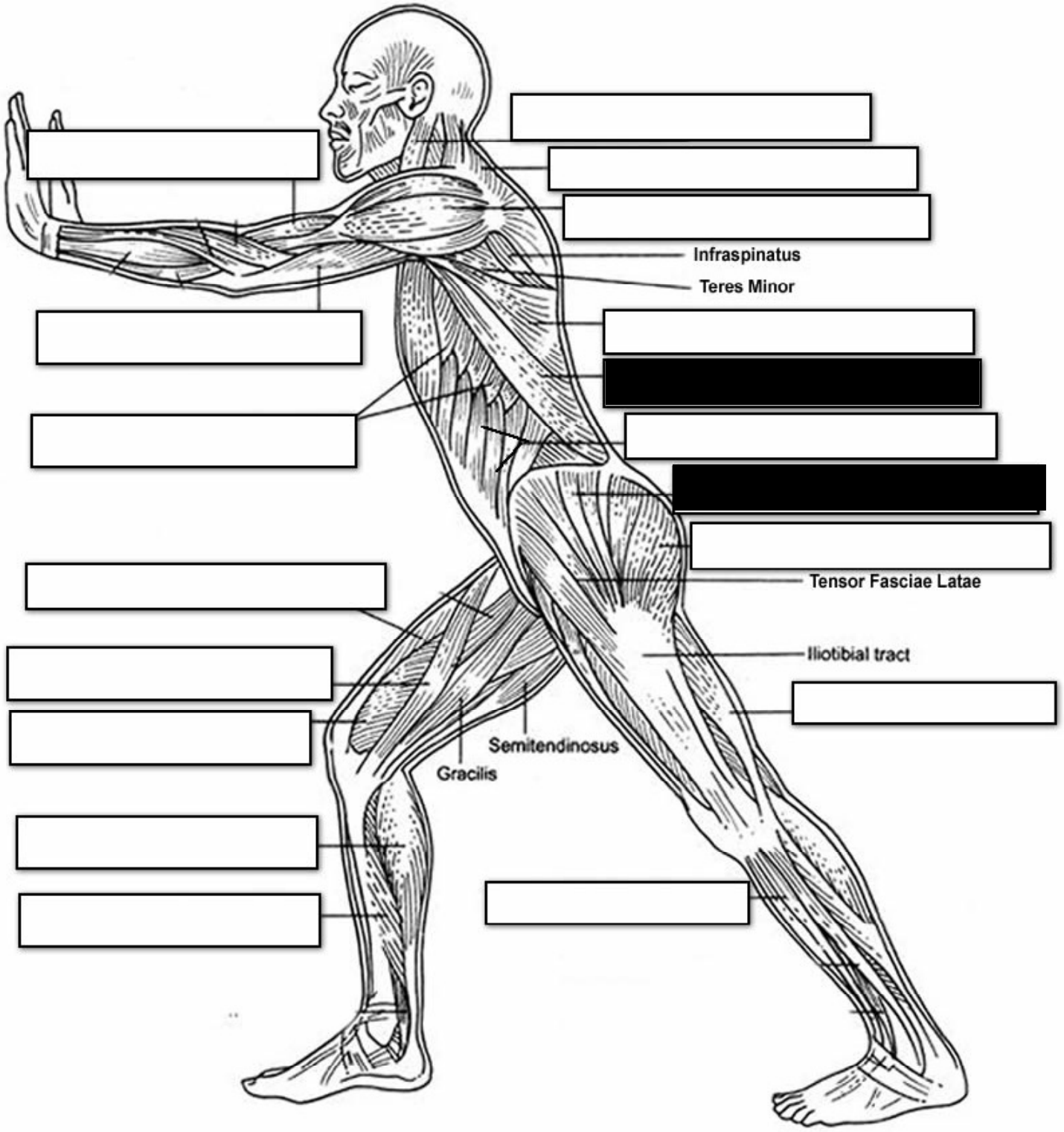
Infraspinatus
Teres Minor
Tensor Fasciae Latae
Iliotibial tract
Semitendinosus
Gracilis

Muscle Identification Activity

Name: _____ Period:_____ Date: _____

Directions: Identify and label the following muscles

A. _____

C. _____

D. _____

G. _____

H. _____

I. _____

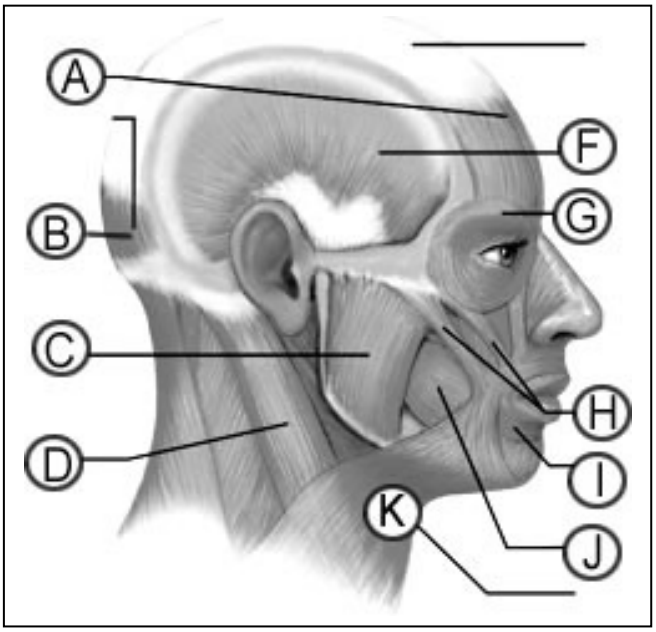

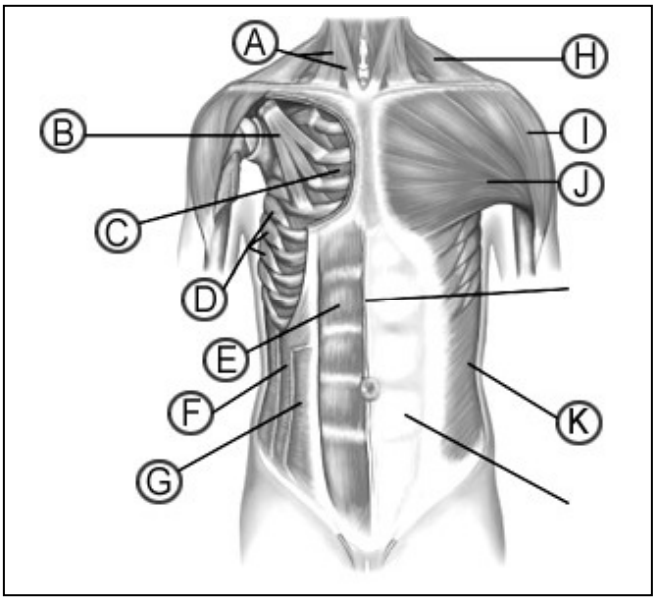

On the picture, circle where the *orbicularis oris* is located.

A. _____

C. _____

D. _____

E. _____

F. _____

G. _____

H. _____

I. _____

J. _____

K. _____

A. _____

B. _____

C. _____

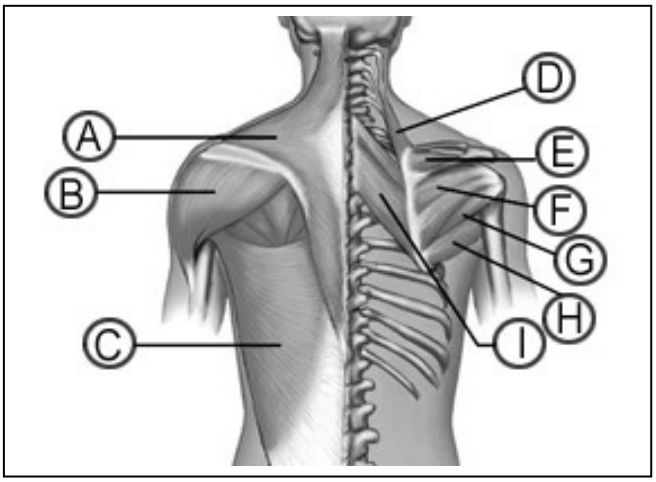

A. _____

C. _____

D. _____

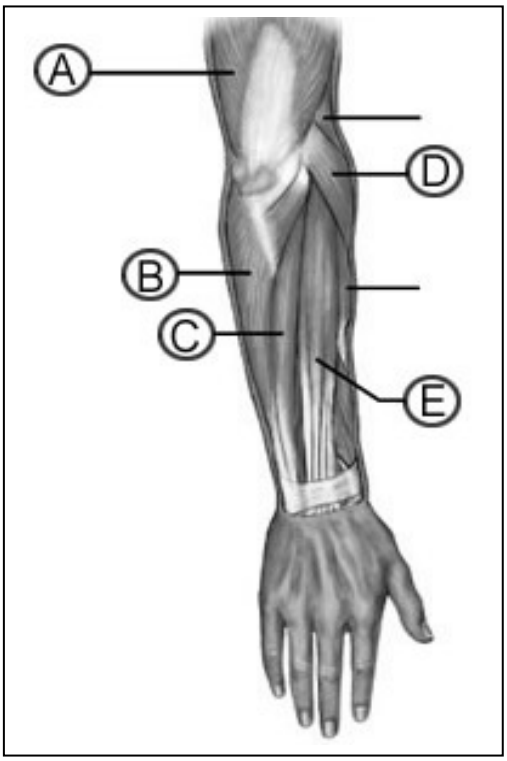

B. _____

C. _____

D. _____

G. _____

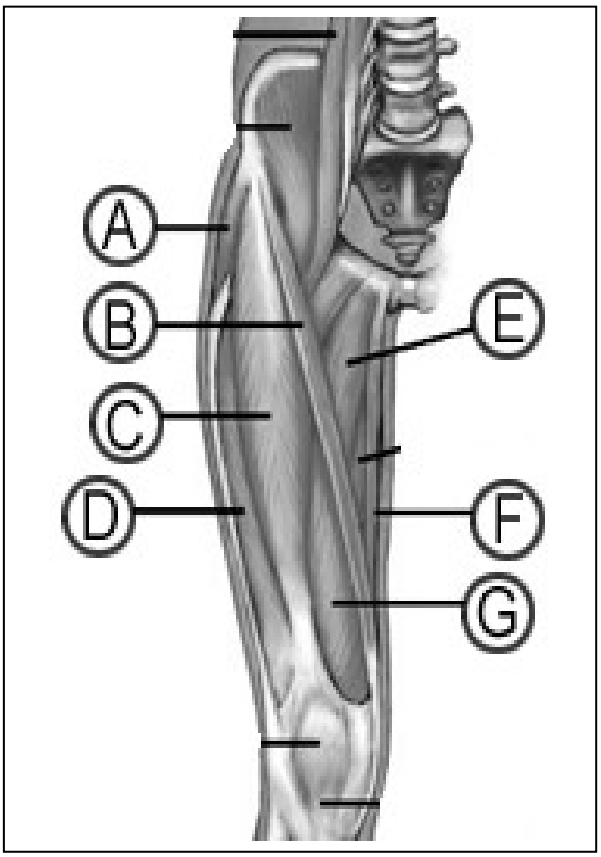

Describe where the vastus intermedius is located.

A. _____

E. _____

F. _____

G. _____

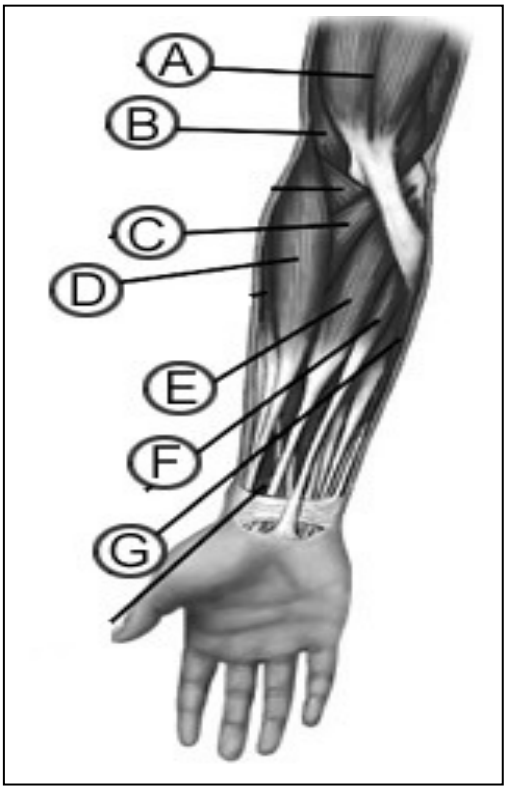

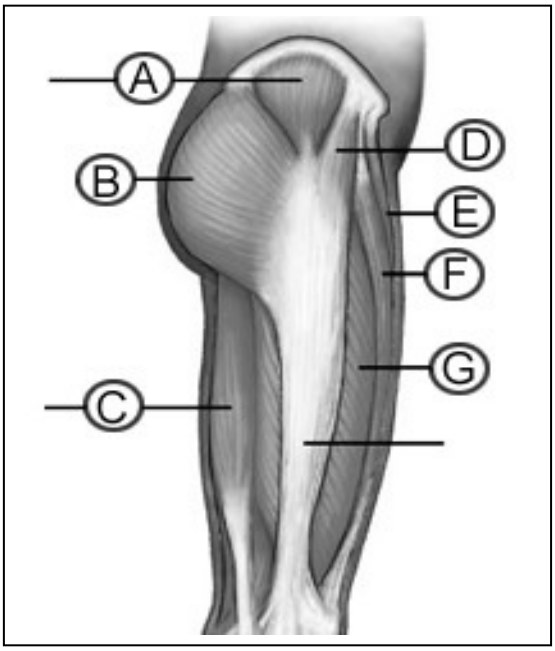

B. _____

C. _____

F. _____

G. _____

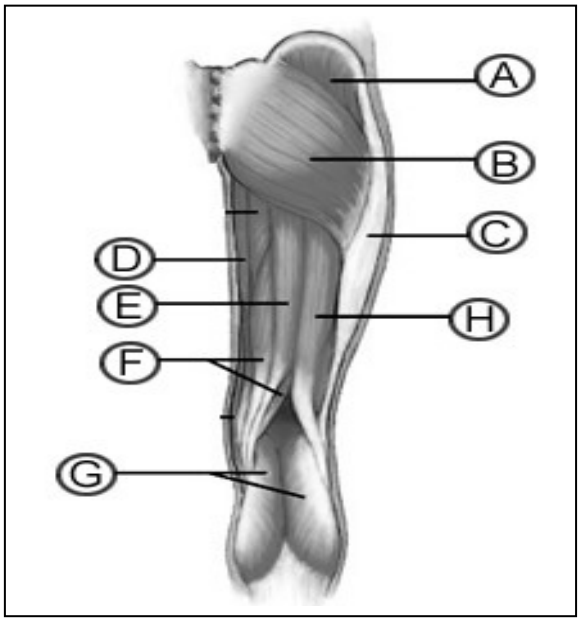

B. _____

E. _____

F. _____

G. _____

H. _____

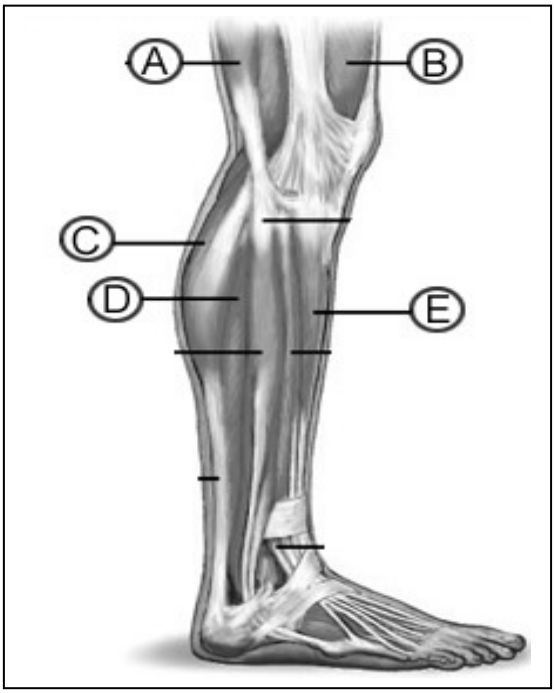

A. _____

B. _____

C. _____

D. _____

E. _____

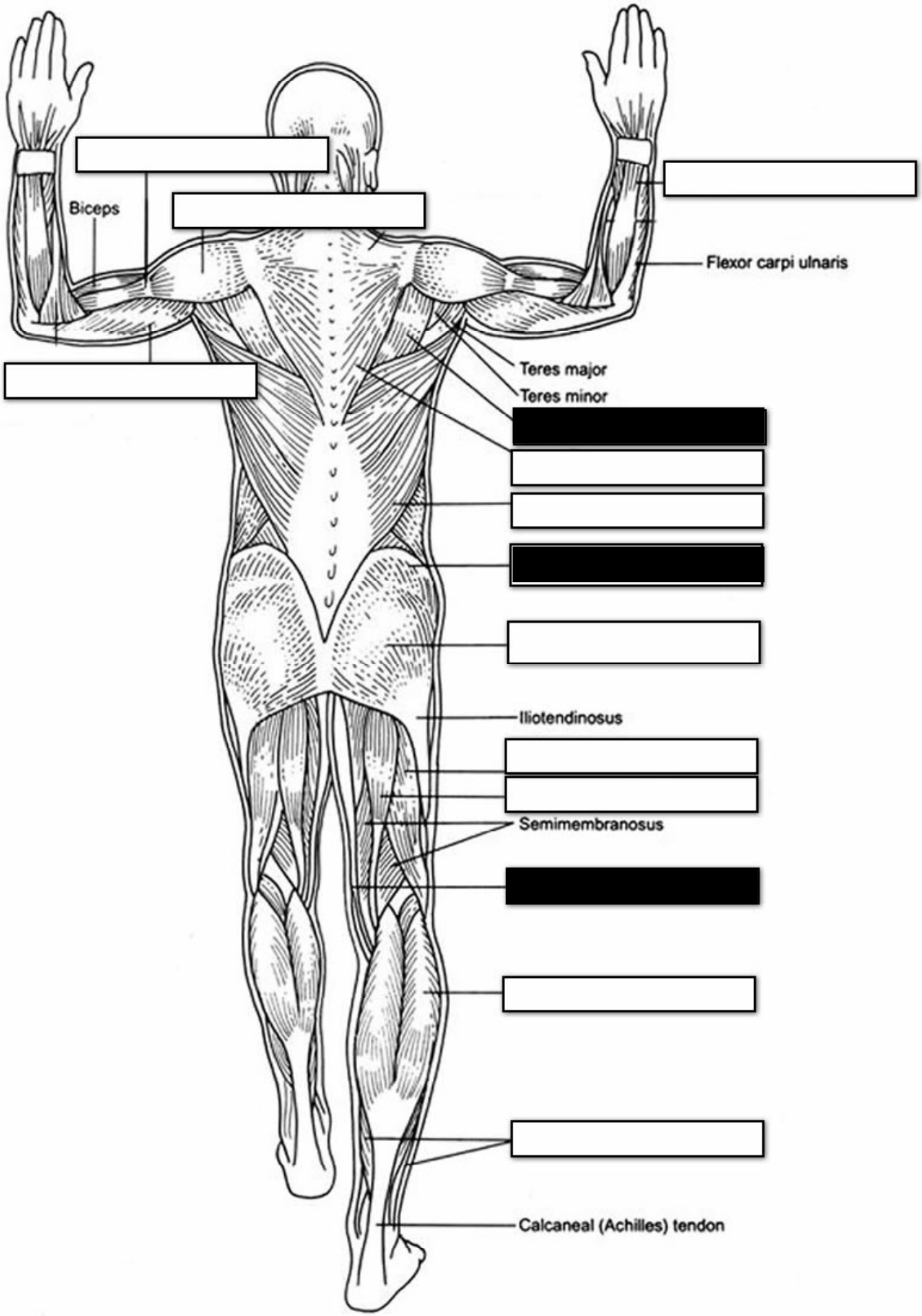
Biceps
Flexor carpi ulnaris
Teres major
Teres minor
Iliotendinosus
Semimembranosus
Calcaneal (Achilles) tendon

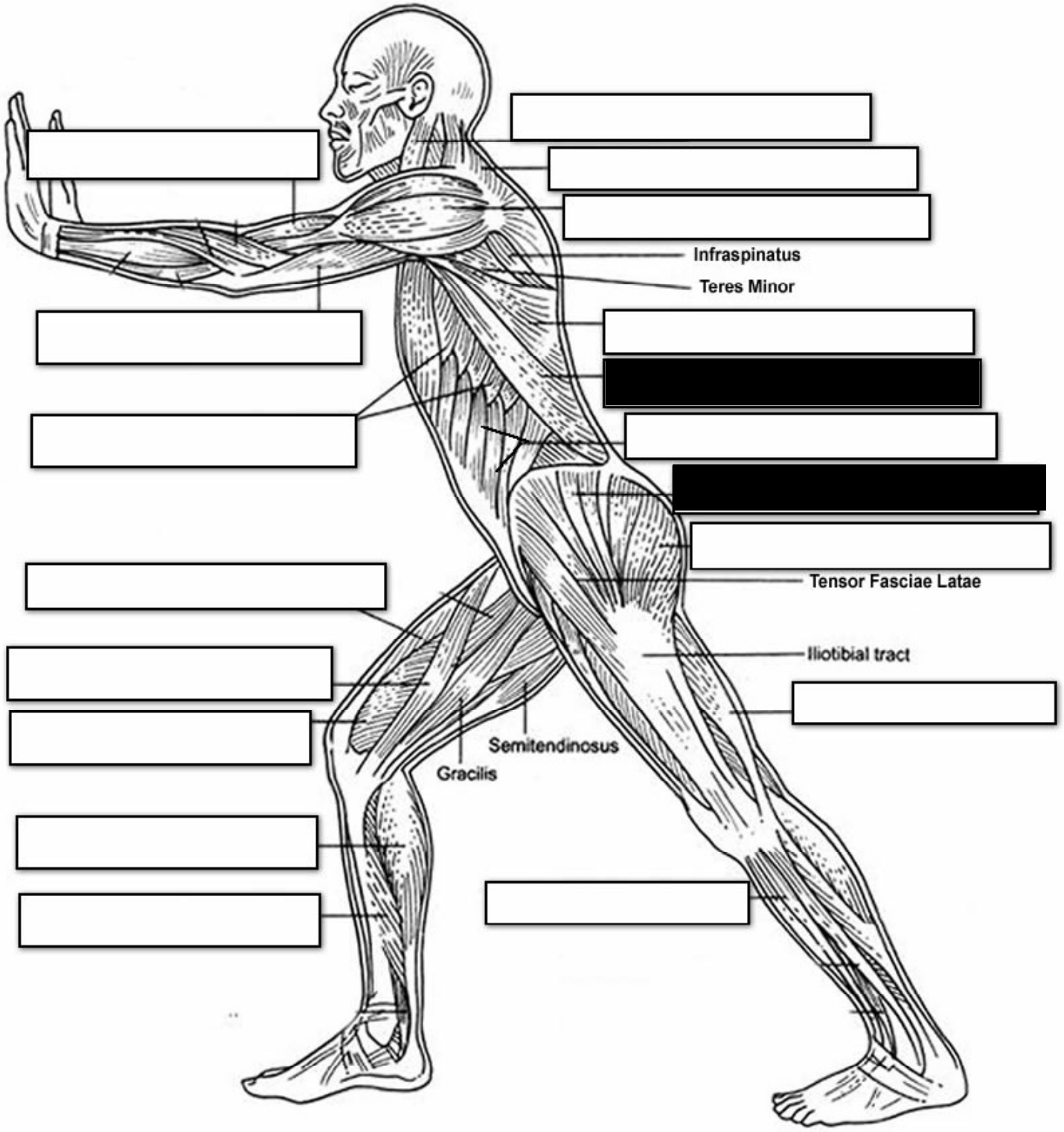
Infraspinatus
Teres Minor
Tensor Fasciae Latae
Iliotibial tract
Semitendinosus
Gracilis

Muscle Identification Activity

Name: _____ Period:_____ Date: _____

Directions: Identify and label the following muscles

A. _____

C. _____

D. _____

G. _____

H. _____

I. _____

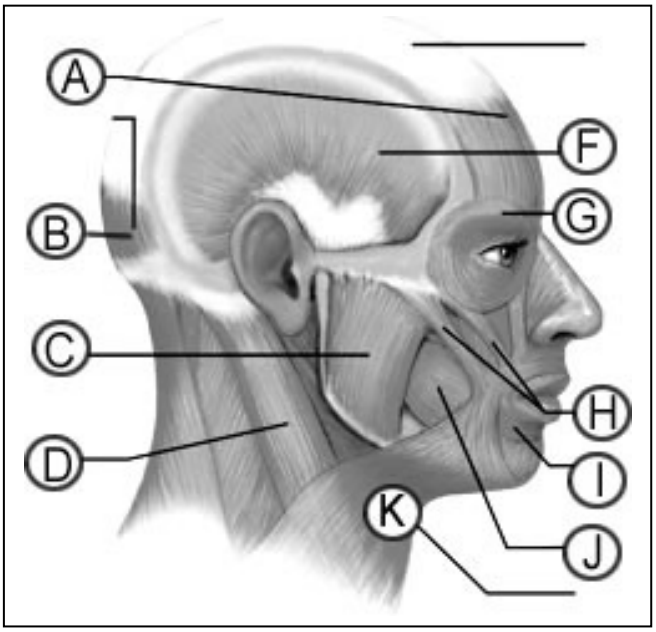

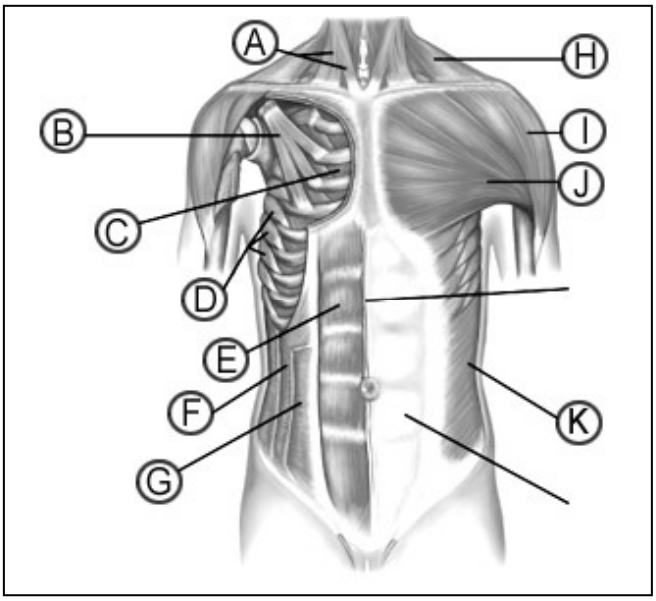

On the picture, circle where the *orbicularis oris* is located.

A. _____

C. _____

D. _____

E. _____

F. _____

G. _____

H. _____

I. _____

J. _____

K. _____

A. _____

B. _____

C. _____

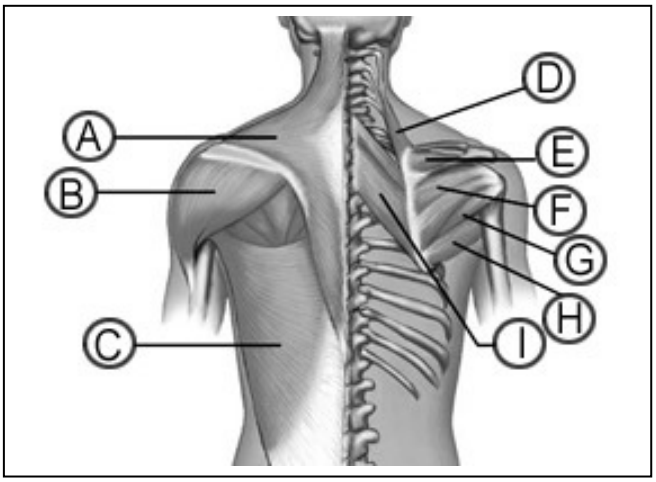

A. _____

C. _____

D. _____

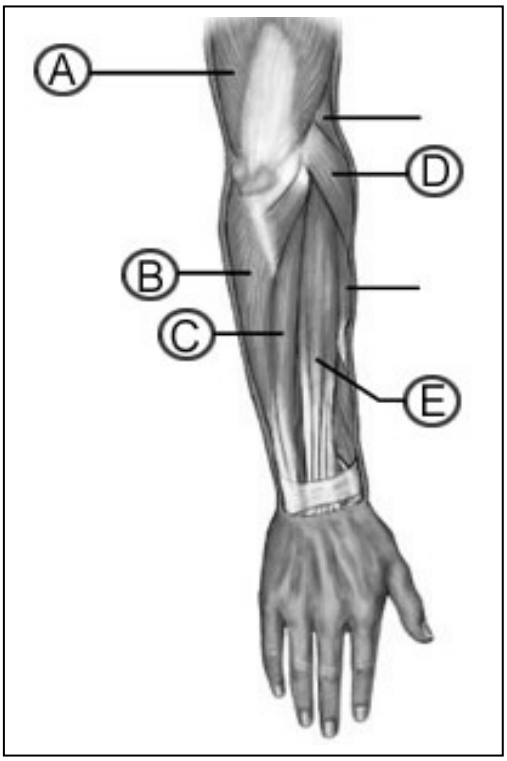

B. _____

C. _____

D. _____

G. _____

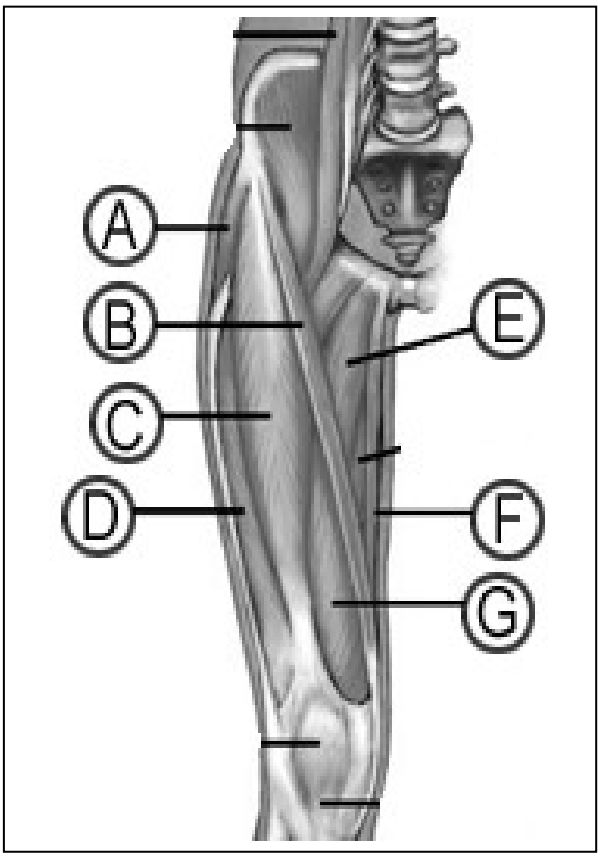

Describe where the vastus intermedius is located.

A. _____

E. _____

F. _____

G. _____

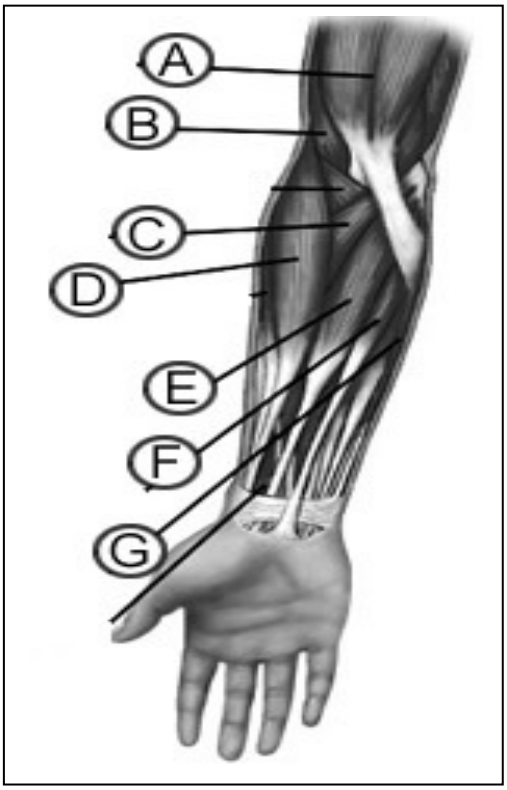

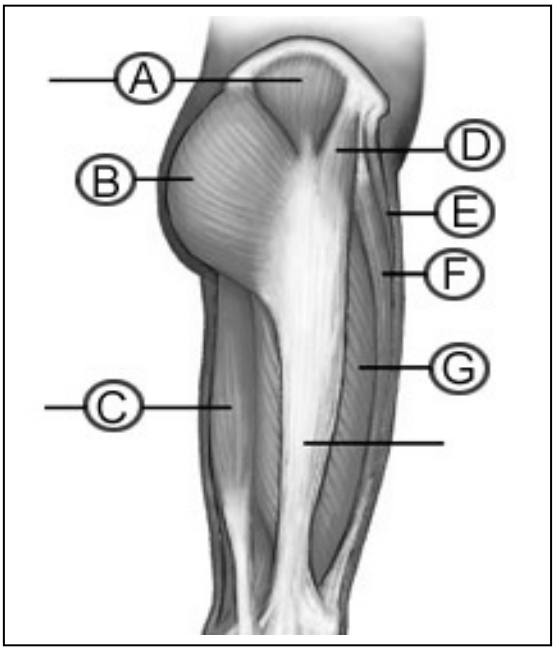

B. _____

C. _____

F. _____

G. _____

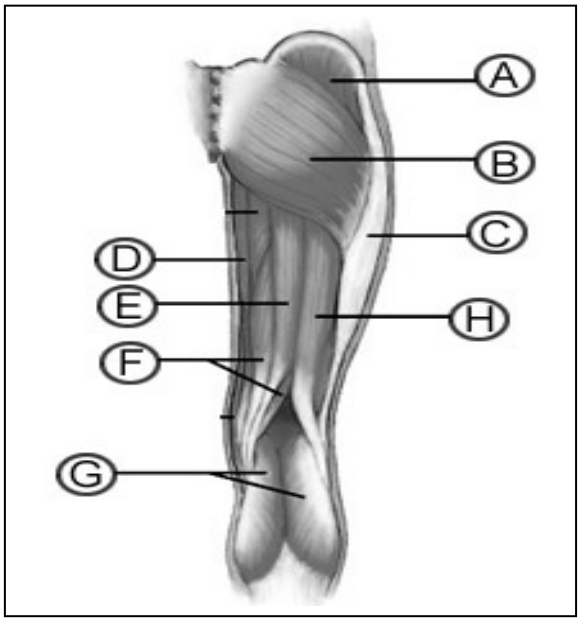

B. _____

E. _____

F. _____

G. _____

H. _____

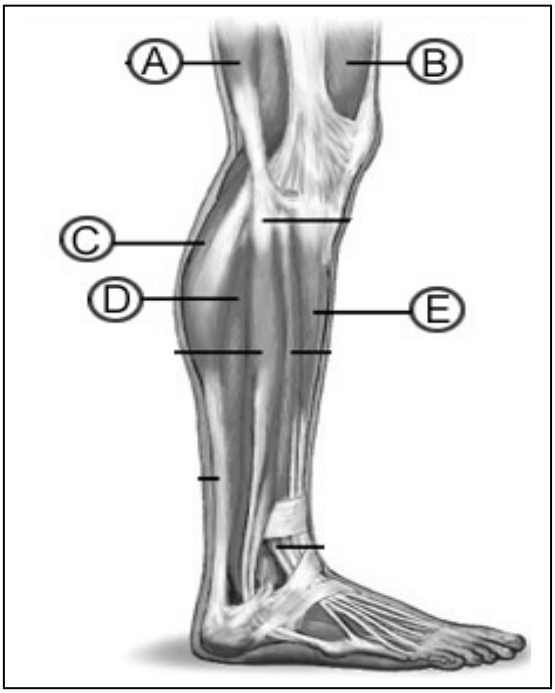

A. _____

B. _____

C. _____

D. _____

E. _____

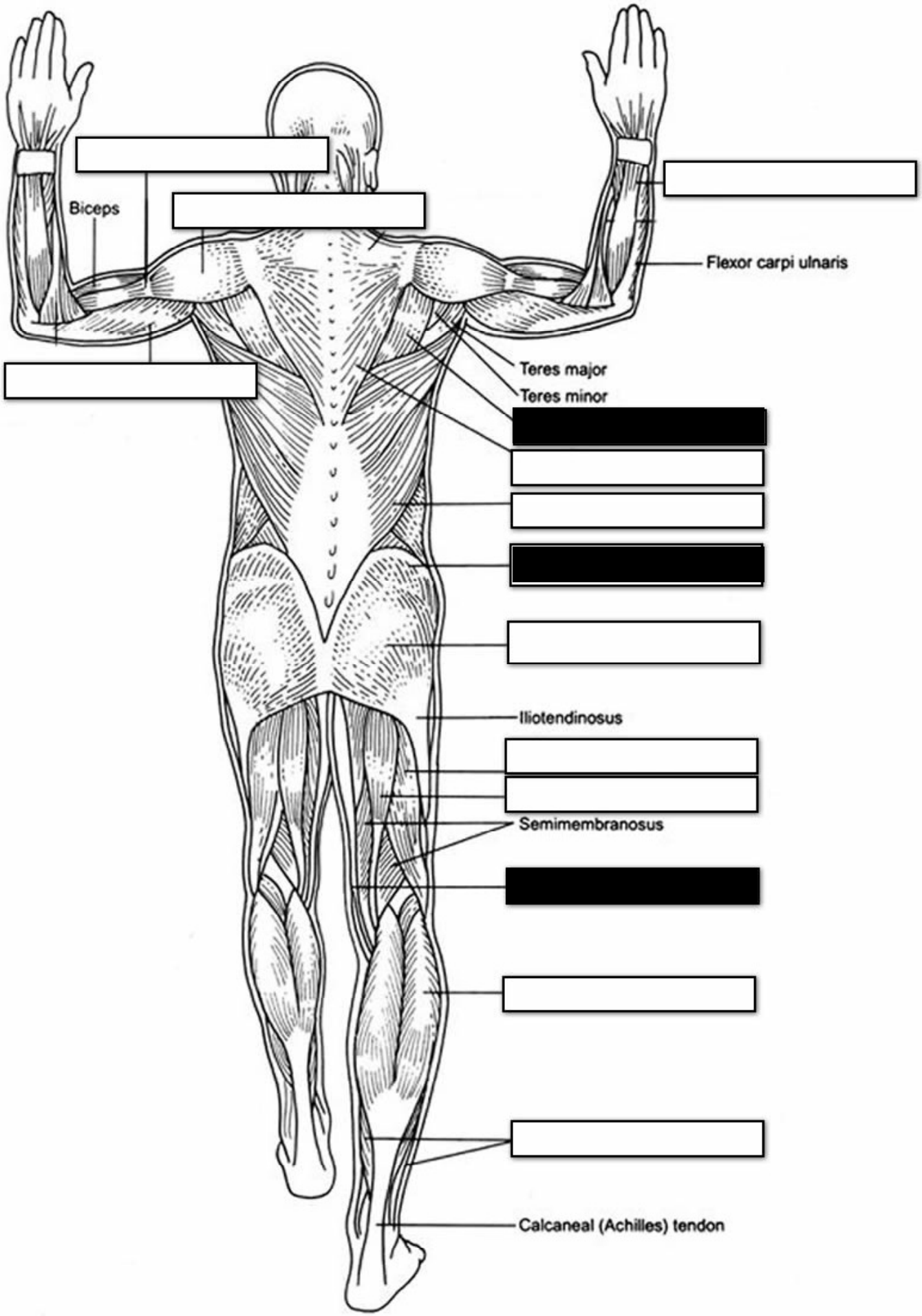
Biceps
Flexor carpi ulnaris
Teres major
Teres minor
Iliotendinosus
Semimembranosus
Calcaneal (Achilles) tendon

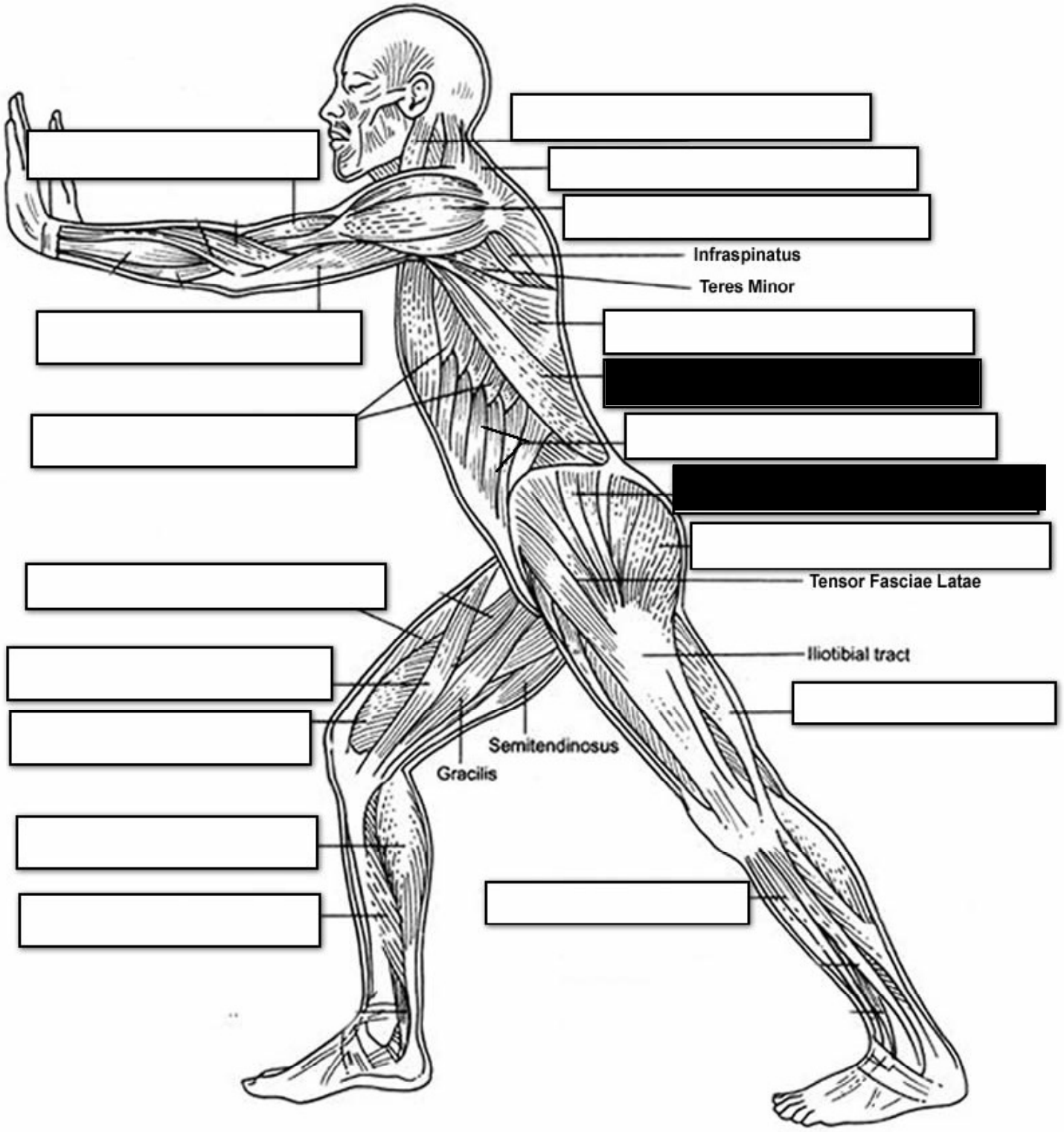
Infraspinatus
Teres Minor
Tensor Fasciae Latae
Iliotibial tract
Semitendinosus
Gracilis